Name: _____

# Mitten Math Facts

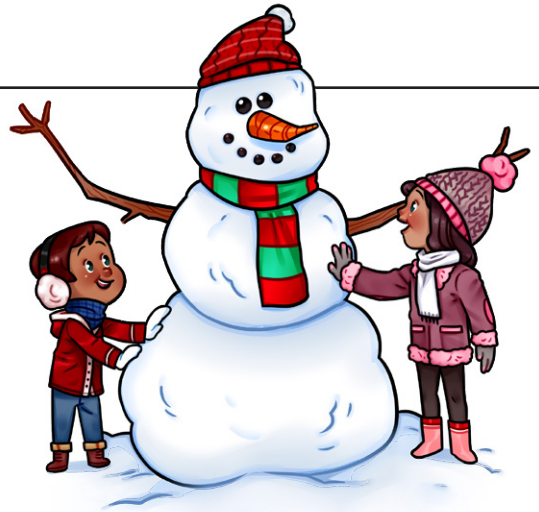

**Write a complete addition or subtraction fact for each pair of mittens.**

**example:** 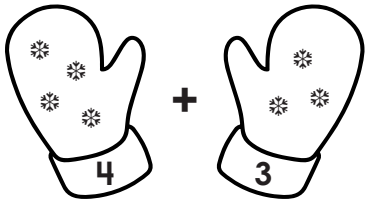

= **4 + 3 = 7**

1. 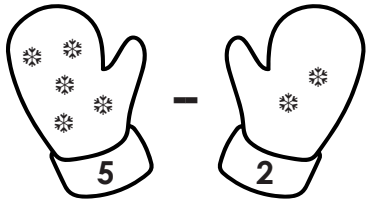

= _____

2. 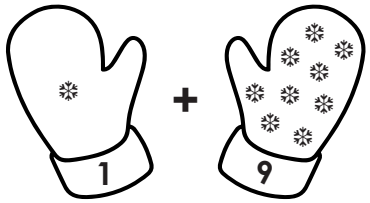

= _____

3. 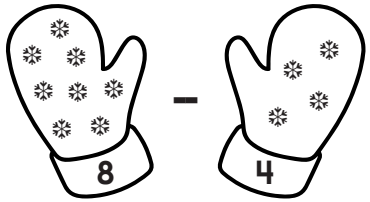

= _____

4. 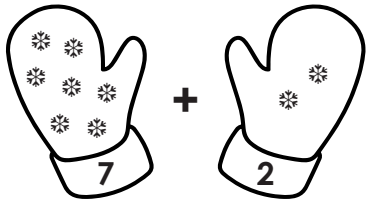

= _____

5. 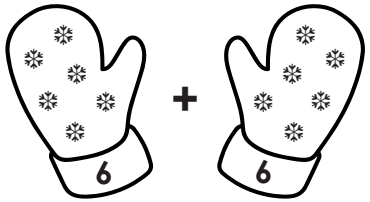

= _____

6. 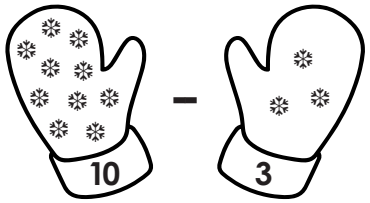

= _____

7. 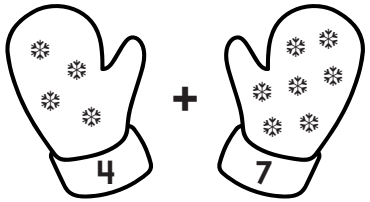

= _____

8. 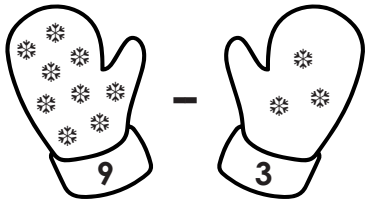

= _____

ANSWER KEY

# Mitten Math Facts

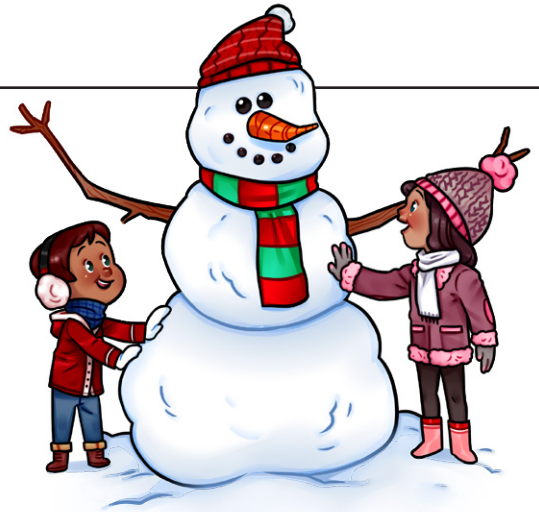

Write a complete addition or subtraction fact for each pair of mittens.

example: 4 + 3 = 7 — **4 + 3 = 7**

1. 5 − 2 = **5 − 2 = 3**
2. 1 + 9 = **1 + 9 = 10**
3. 8 − 4 = **8 − 4 = 4**
4. 7 + 2 = **7 + 2 = 9**
5. 6 + 6 = **6 + 6 = 12**
6. 10 − 3 = **10 − 3 = 7**
7. 4 + 7 = **4 + 7 = 11**
8. 9 − 3 = **9 − 3 = 6**