1.

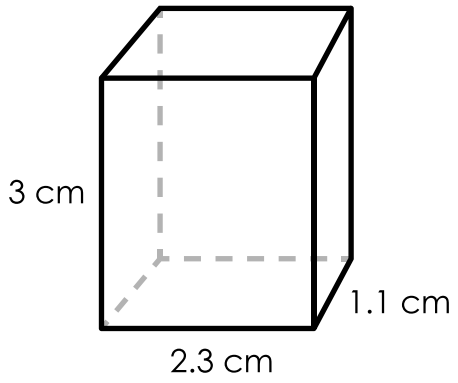

Volume of Rectangular Prisms

Find the volume of the rectangular prism.

2.

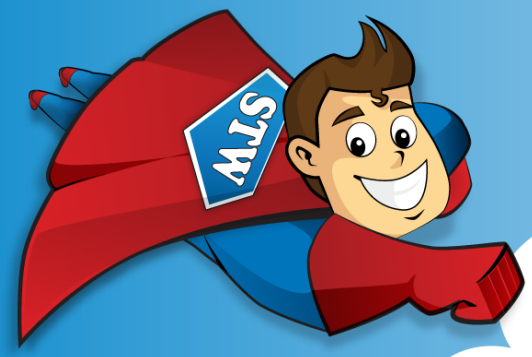

Volume of Rectangular Prisms

A rectangular prism has a length of 1.7 m, a width of 0.2 m, and a height of 1.2 m.

What is the volume?

Preview

Please log in to download the printable version of this worksheet.

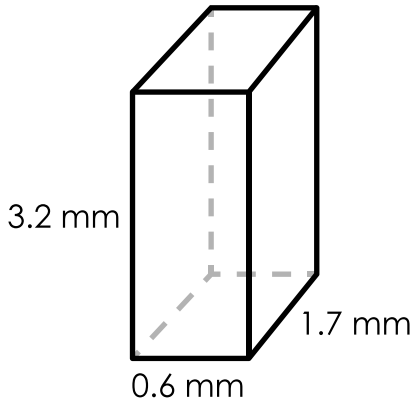

length = 3.9 cm

width = 5.5 cm

height = 4 cm

What is the volume?

Remember to include the units in your answer.

Find the volume of the rectangular prism.

Remember to include the units in your answer.

5.

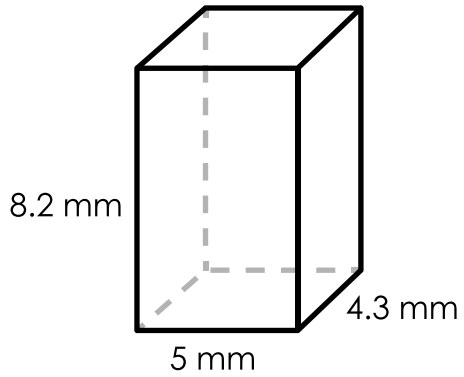

Volume of Rectangular Prisms

Find the volume of the rectangular prism.

6.

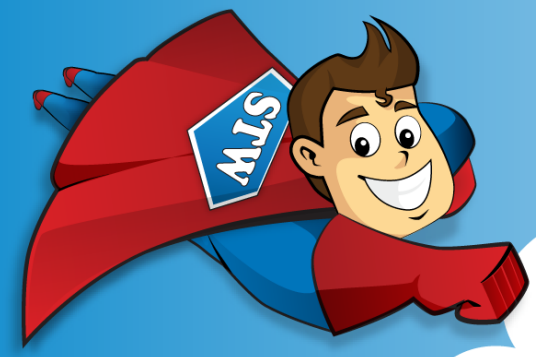

Volume of Rectangular Prisms

length = 6.2 cm

width = 2 cm

height = 1.3 cm

What is the volume?

Preview

Please log in to download the printable version of this worksheet.

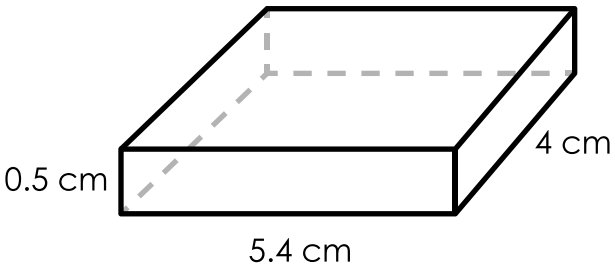

A rectangular prism has a length of 3.2 m, a width of 7.2 m, and a height of 0.2 m.

What is the volume?

Remember to include the units in your answer.

Find the volume of the rectangular prism.

Remember to include the units in your answer.

9.

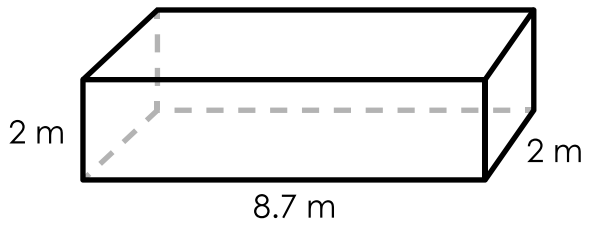

Volume of Rectangular Prisms

Find the volume of the rectangular prism.

10.

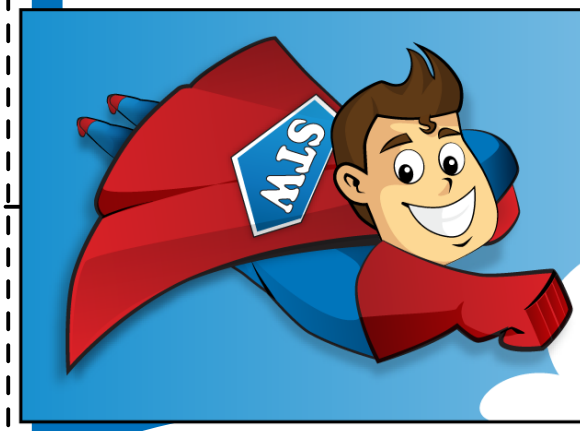

Volume of Rectangular Prisms

A rectangular prism has a length of 2.9 cm, a width of 0.9 cm, and a height of 0.7 cm.

What is the volume?

Preview

Please log in to download the printable version of this worksheet.

length = 3.1 mm

width = 2.3 mm

height = 6 mm

What is the volume?

Remember to include the units in your answer.

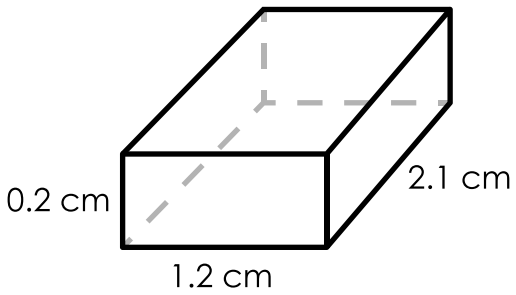

Find the volume of the rectangular prism.

Remember to include the units in your answer.

13.

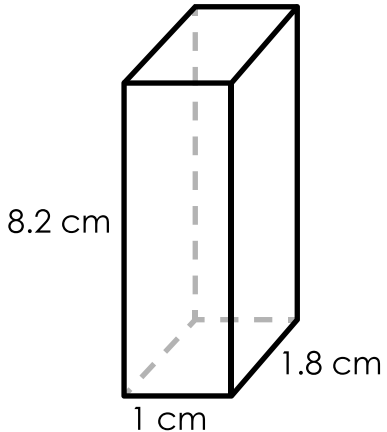

Volume of Rectangular Prisms

Find the volume of the rectangular prism.

14.

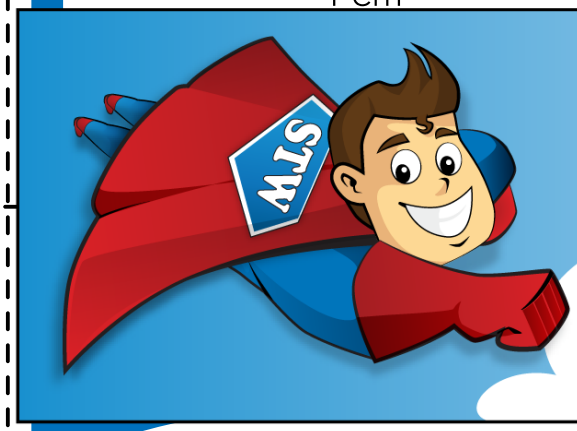

Volume of Rectangular Prisms

length = 7.7 m

width = 1.1 m

height = 1.4 m

What is the volume?

Preview

Please log in to download the printable version of this worksheet.

A rectangular prism has a length of 4 cm, a width of 0.25 cm, and a height of 18 cm.

What is the volume?

Remember to include the units in your answer.

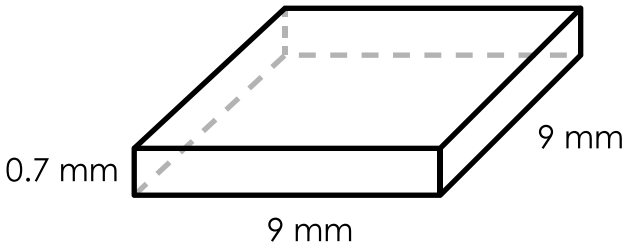

Find the volume of the rectangular prism.

Remember to include the units in your answer.

17.

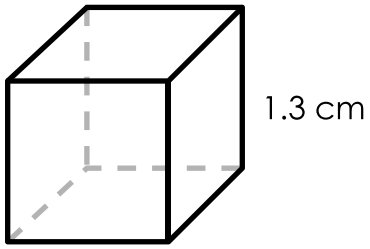

Volume of Rectangular Prisms

Find the volume of the cube.

18.

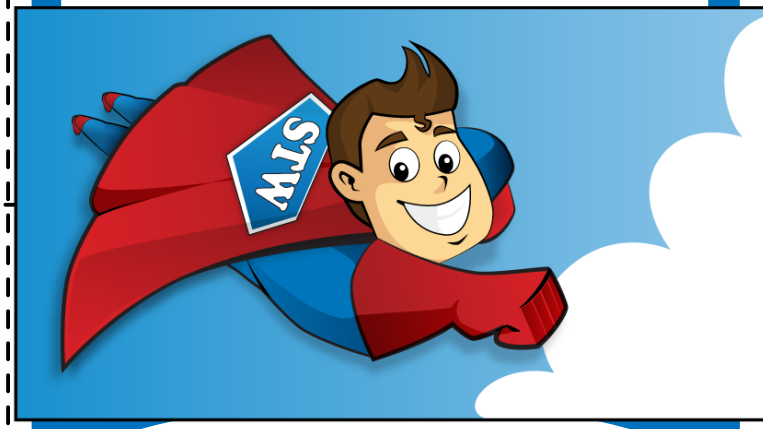

Volume of Rectangular Prisms

A rectangular prism has a length of 4.2 mm, a width of 3.9 mm, and a height of 7 mm.

What is the volume?

Preview

Please log in to download the printable version of this worksheet.

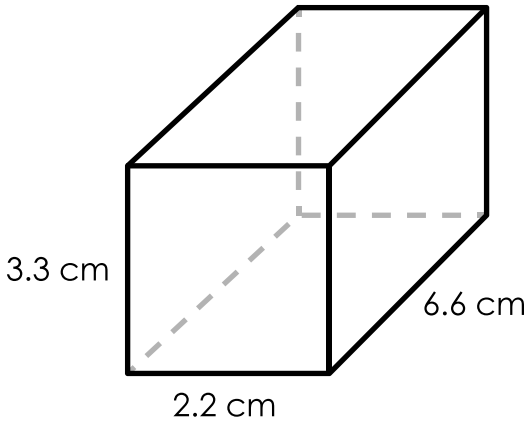

length = 0.6 m

width = 0.5 m

height = 0.4 m

What is the volume?

Remember to include the units in your answer.

Find the volume of the rectangular prism.

Remember to include the units in your answer.

21.

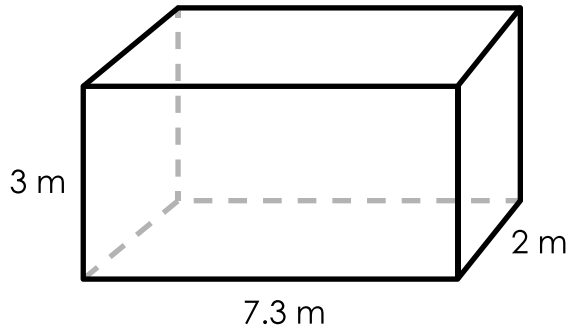

Volume of Rectangular Prisms

Find the volume of the rectangular prism.

22.

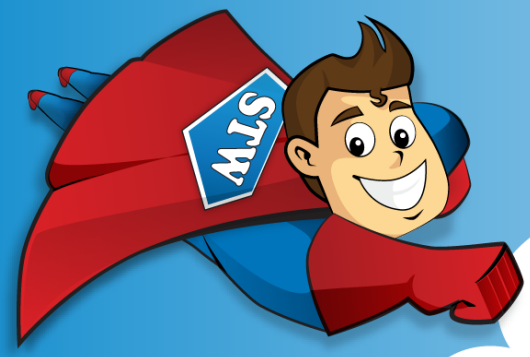

Volume of Rectangular Prisms

length = 3.5 mm

width = 2.5 mm

height = 1.5 mm

What is the volume?

Preview

Please log in to download the printable version of this worksheet.

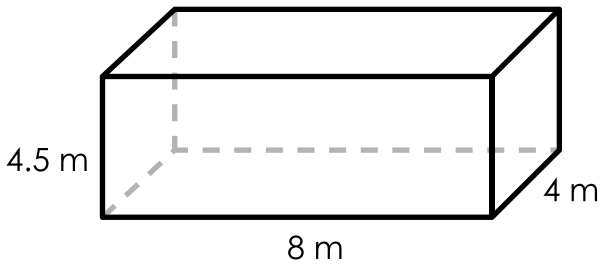

A rectangular prism has a length of 1.6 m, a width of 6.2 m, and a height of 0.1 m.

What is the volume?

Remember to include the units in your answer.

Find the volume of the rectangular prism.

Remember to include the units in your answer.

25.

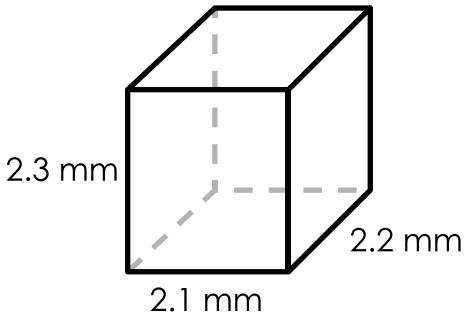

Volume of Rectangular Prisms

Find the volume of the rectangular prism.

26.

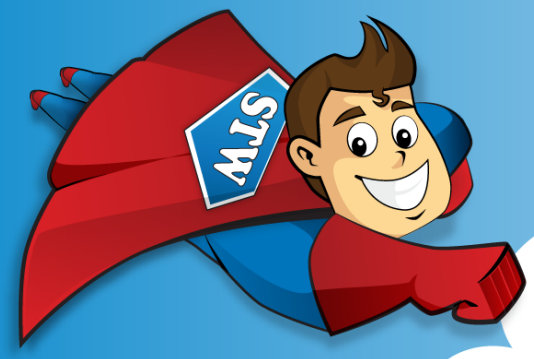

Volume of Rectangular Prisms

A rectangular prism has a length of 4.5 cm, a width of 5.4 cm, and a height of 1.2 cm.

What is the volume?

Preview

Please log in to download the printable version of this worksheet.

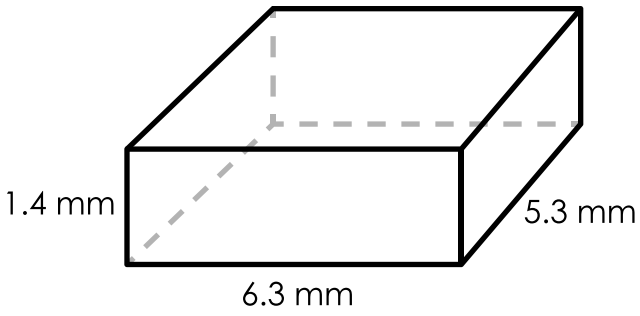

length = 0.2 m

width = 0.7 m

height = 10 m

What is the volume?

Remember to include the units in your answer.

Find the volume of the rectangular prism.

Remember to include the units in your answer.

29. Volume of Rectangular Prisms

Find the volume of the rectangular prism.

Remember to include the units in your answer.

30.

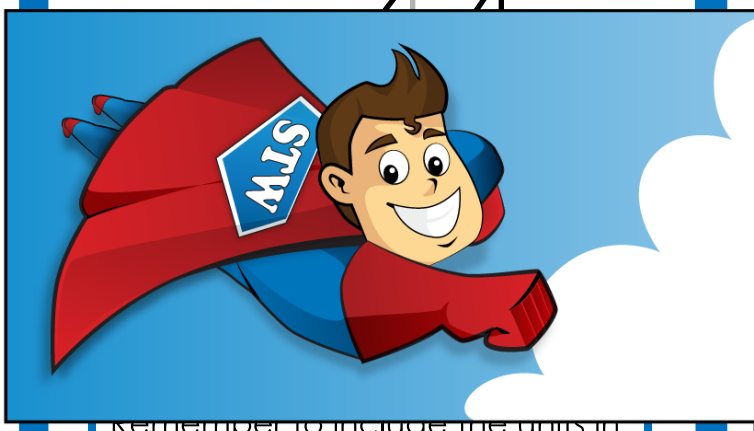

Volume of Rectangular Prisms

length = 1.8 m

width = 1.9 m

Remember to include the units in your answer.

Preview

Please log in to download the printable version of this worksheet.

Name: _____

Task Cards: Volume of Rectangular Prisms

1.	2.	3.	4.	5.

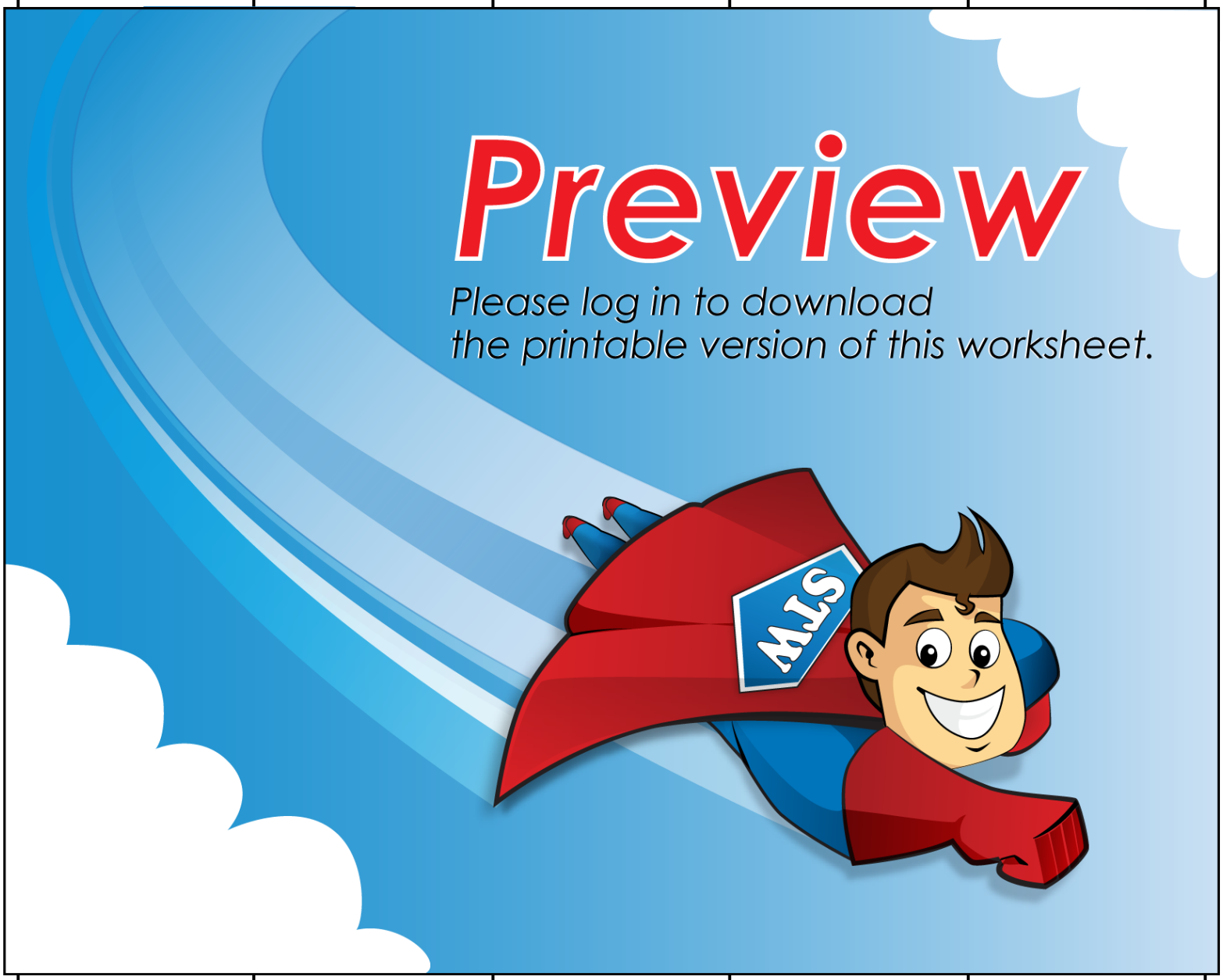

ANSWER KEY

Task Cards: Volume of Rectangular Prisms

1.	2.	3.	4.	5.

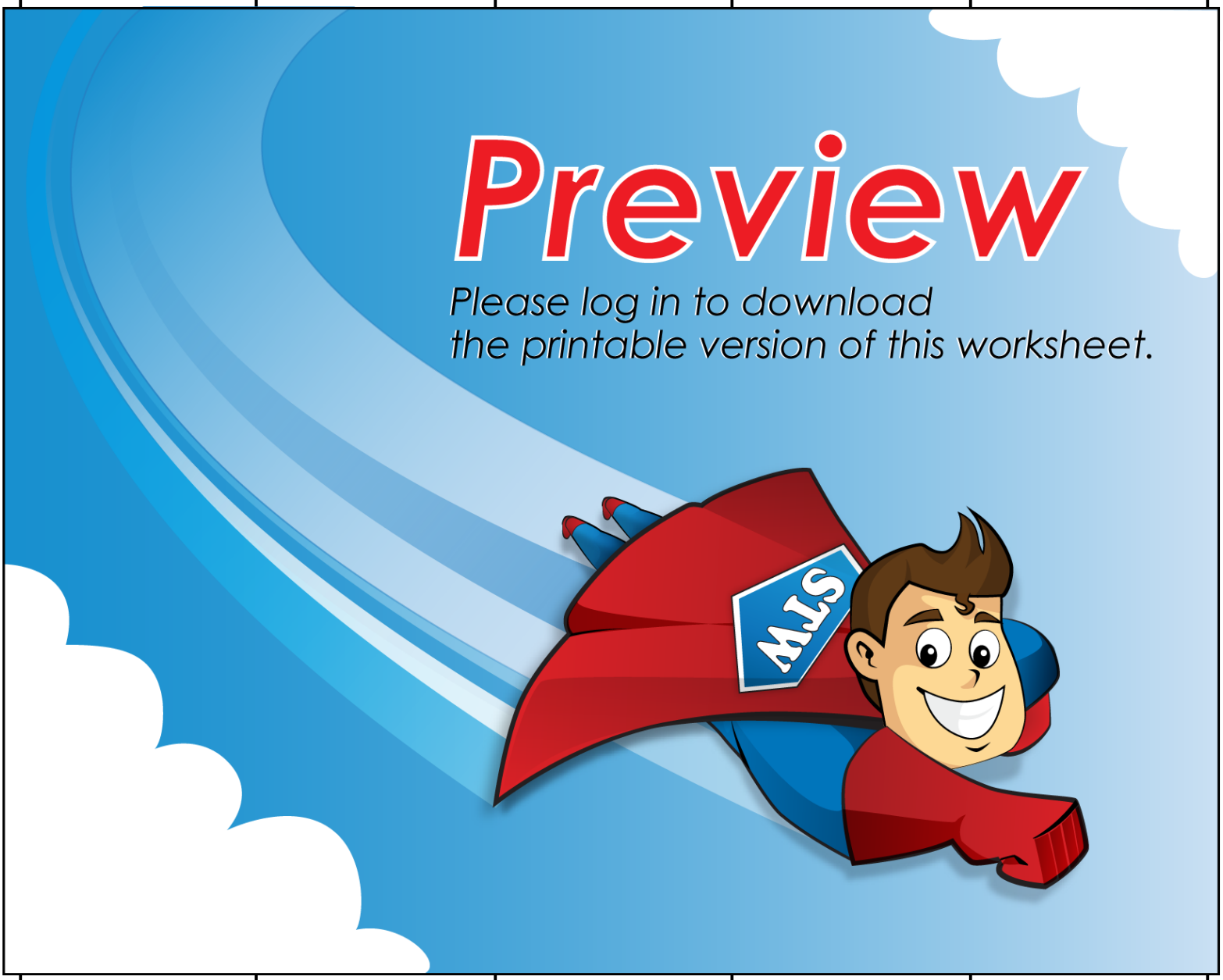

Task Cards: Volume of Rectangular Prisms

This file contains 30 task cards.

There are countless ways to use task cards in your classroom.
Here are a few ideas:

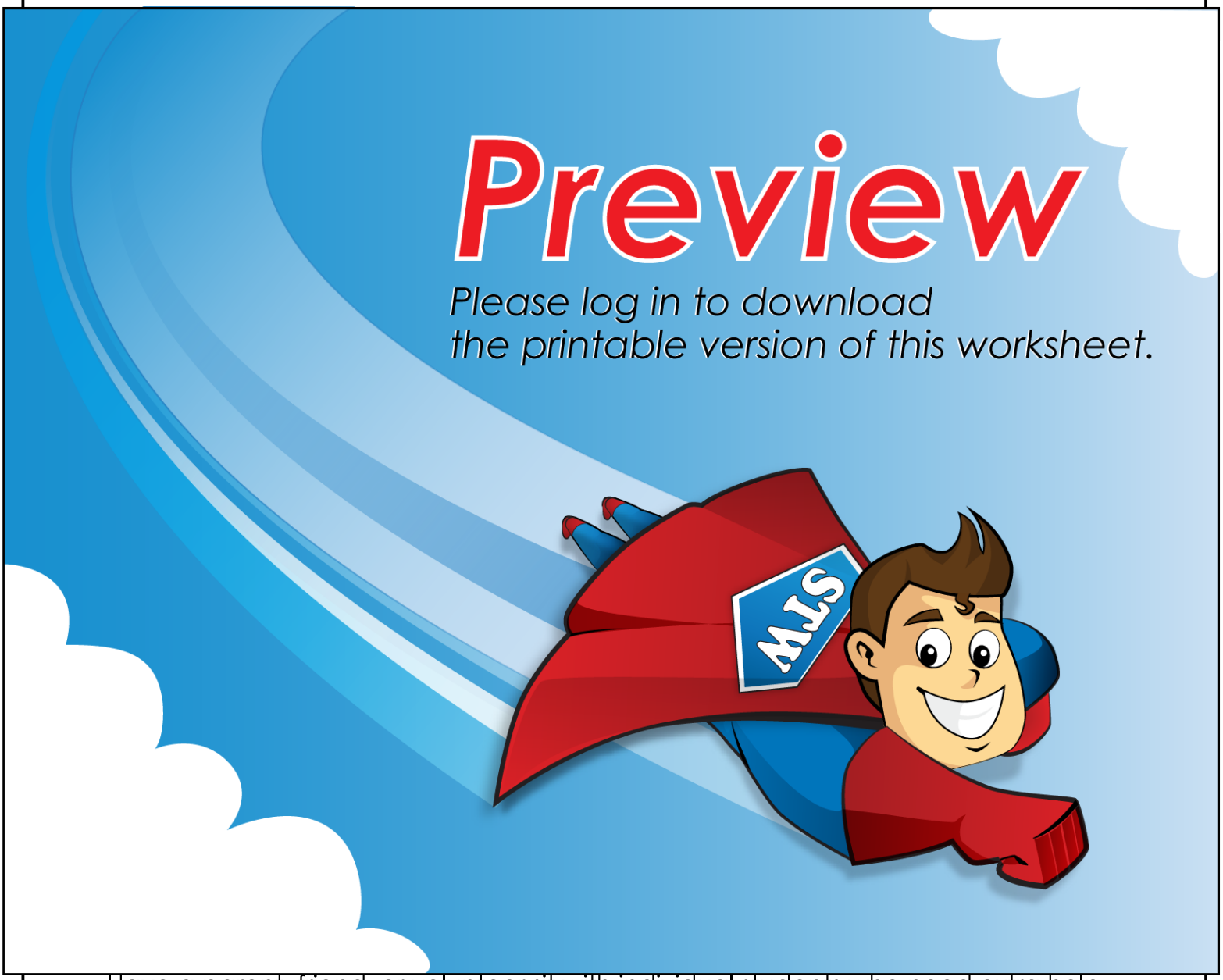

Have a parent, friend, or volunteer sit with individual students who need extra help.
They can practice by solving the problems on the task cards together.

RB

ANSWER KEY

Task Cards: Volume of Rectangular Prisms

16.	17.	18.	19.	20.

Preview

Please log in to download
the printable version of this worksheet.

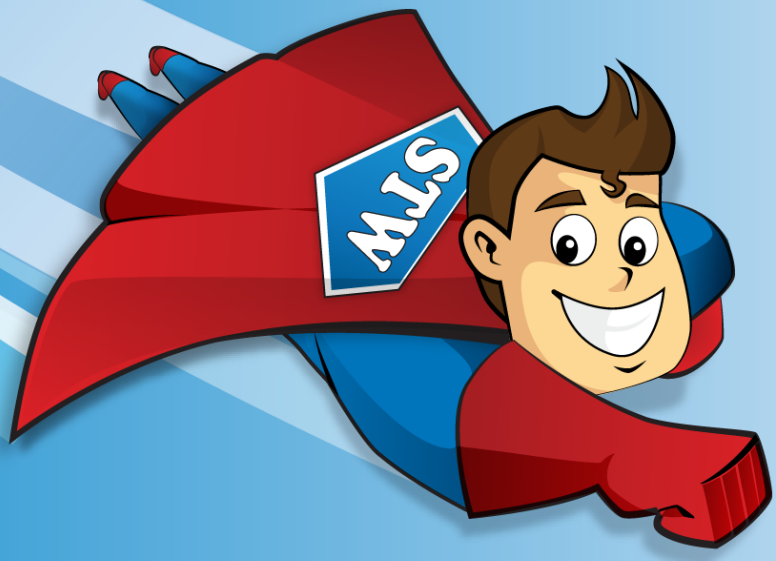

Task Cards: Volume of Rectangular Prisms

16.	17.	18.	19.	20.

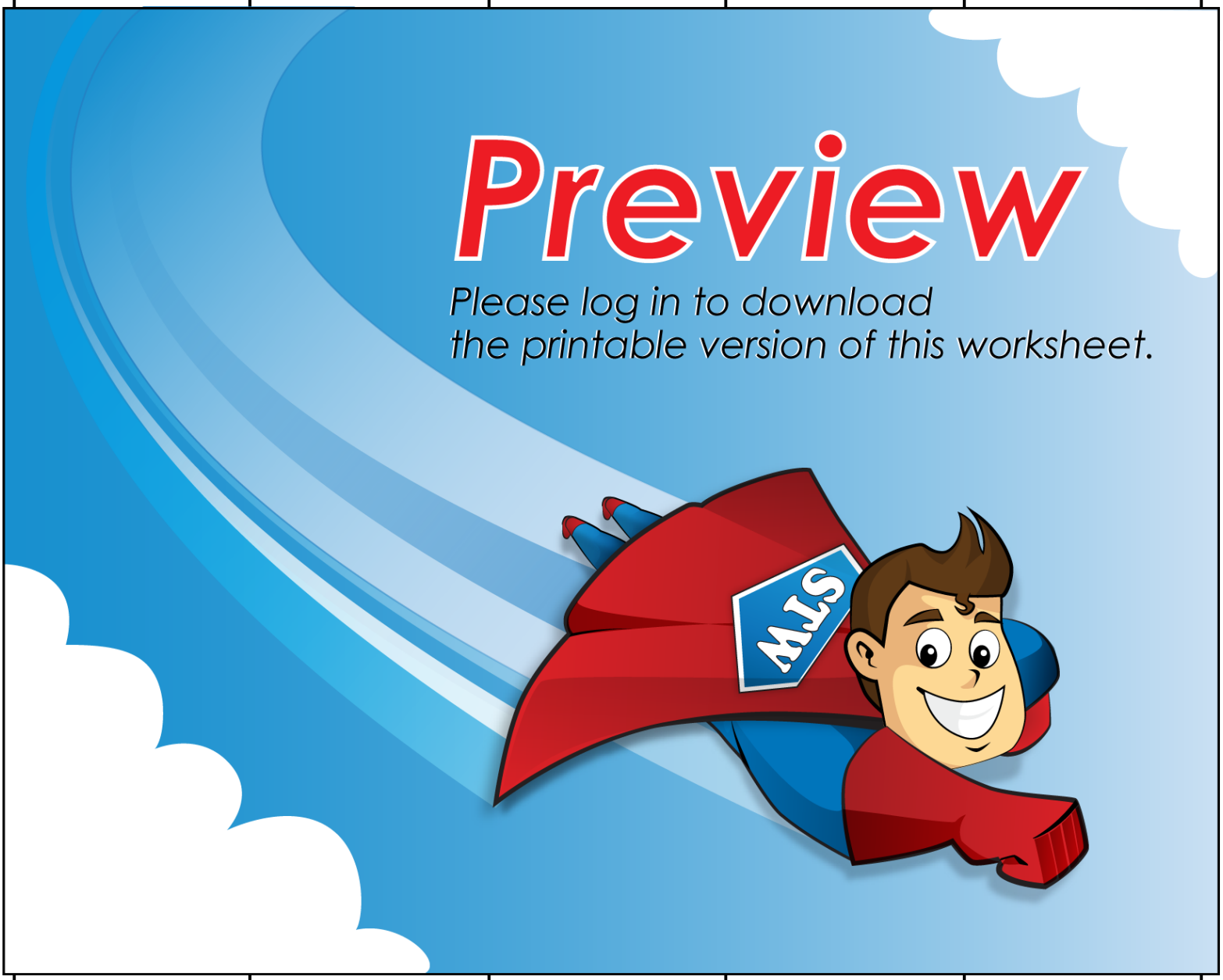