1.

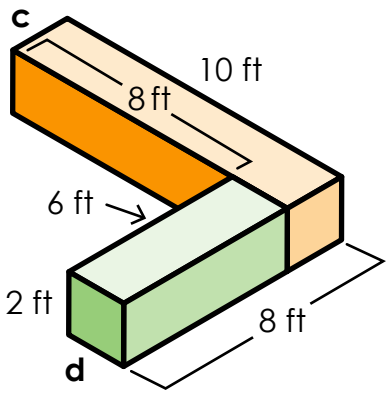

Volume of Composite Figures

Find the missing lengths and volume of each rectangular prism. Then add to find the volume of the entire figure.

2.

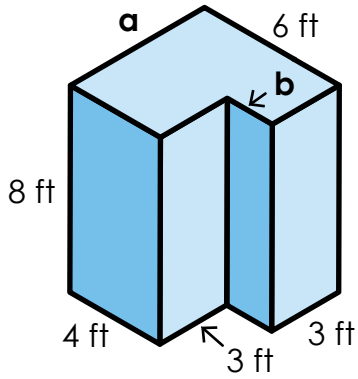

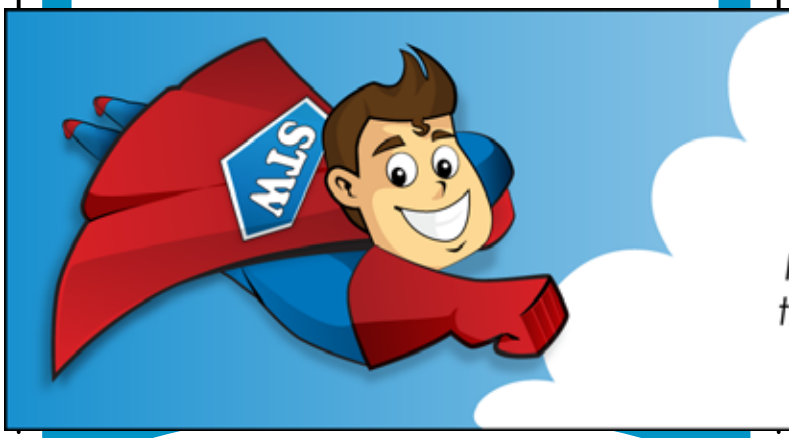

Volume of Composite Figures

Find the missing lengths and the volume of each solid figure.

Preview

Please log in to download the printable version of this worksheet.

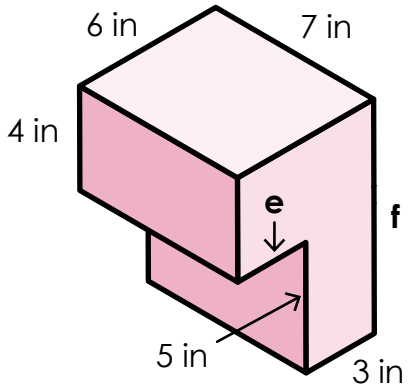

Find the missing lengths and the volume of each solid figure.

Remember to include the units in your answer.

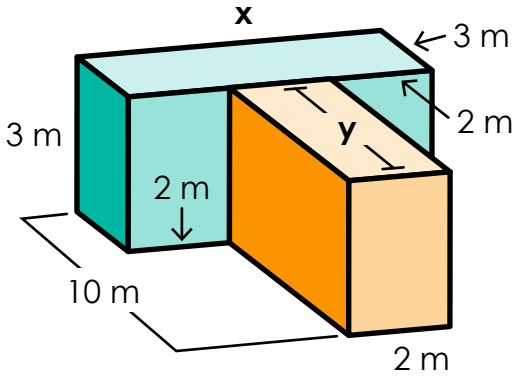

Find the missing lengths and volume of each rectangular prism. Then add to find the volume of the entire figure.

Remember to include the units in your answer.

5.

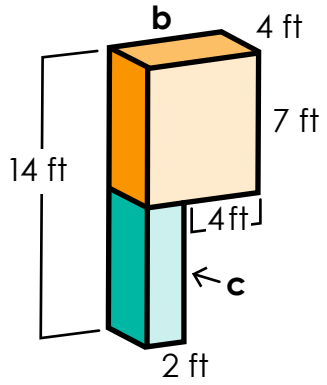

Volume of Composite Figures

Find the missing lengths and volume of each rectangular prism. Then add to find the volume of the entire figure.

6.

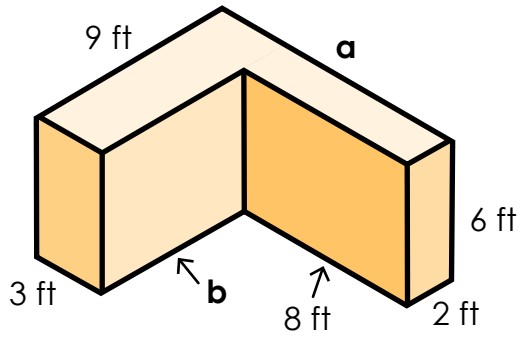

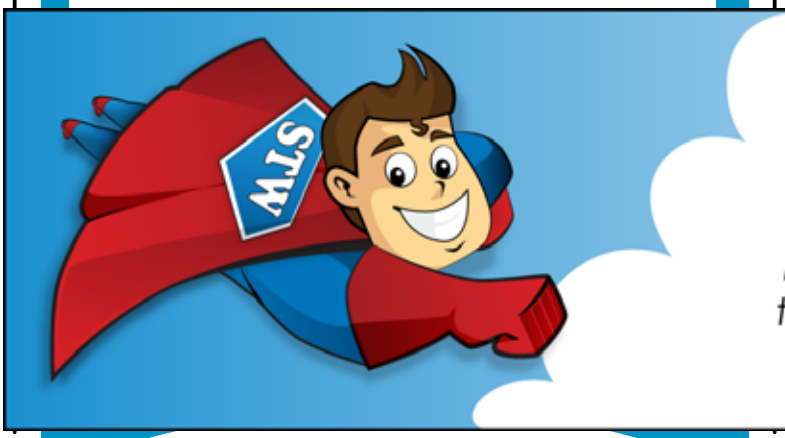

Volume of Composite Figures

Find the missing lengths and the volume of each solid figure.

Preview

Please log in to download the printable version of this worksheet.

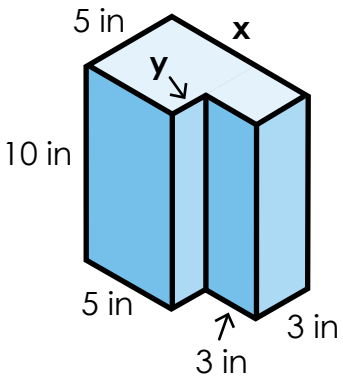

Find the missing lengths and the volume of each solid figure.

Remember to include the units in your answer.

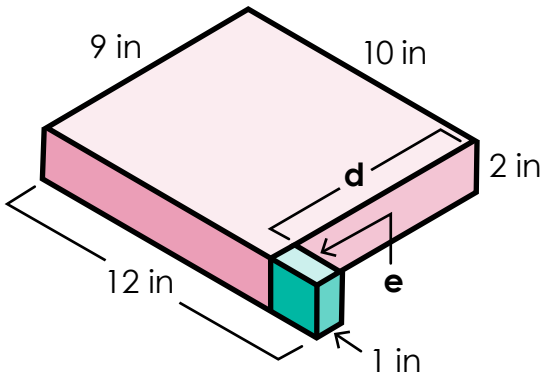

Find the missing lengths and volume of each rectangular prism. Then add to find the volume of the entire figure.

Remember to include the units in your answer.

9.

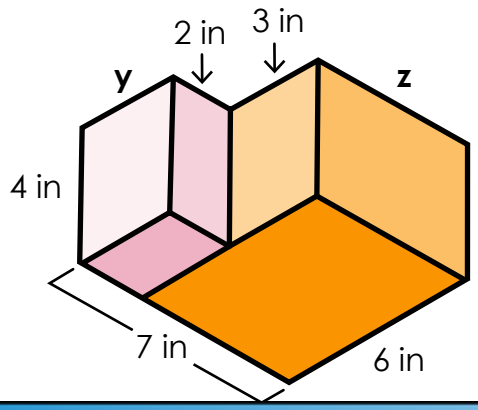

Volume of Composite Figures

Find the missing lengths and volume of each rectangular prism. Then add to find the volume of the entire figure.

10.

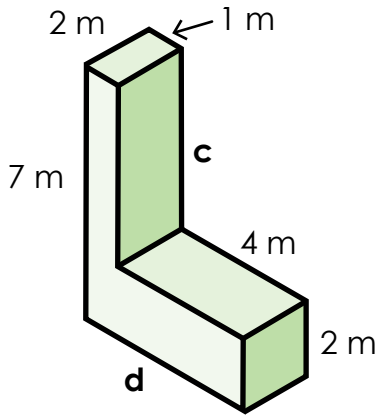

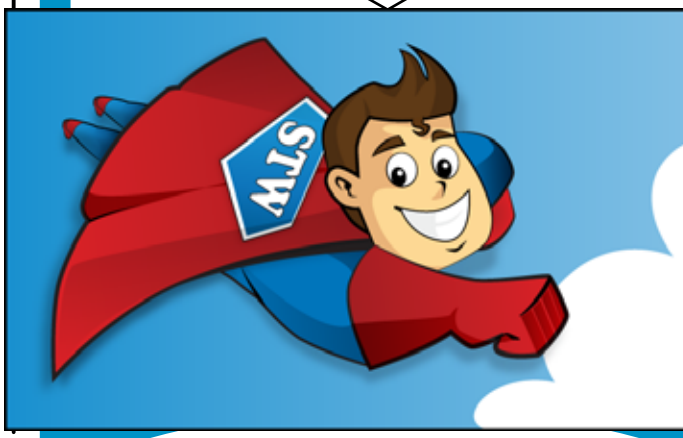

Volume of Composite Figures

Find the missing lengths and the volume of each solid figure.

Preview

Please log in to download the printable version of this worksheet.

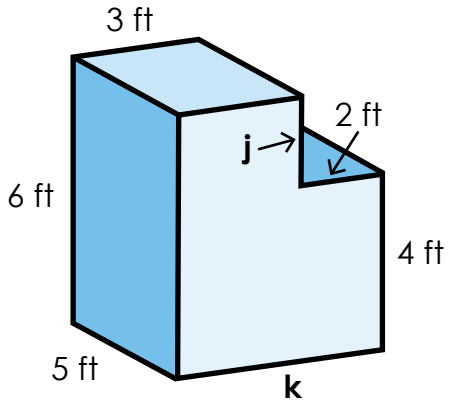

Find the missing lengths and the volume of each solid figure.

Remember to include the units in your answer.

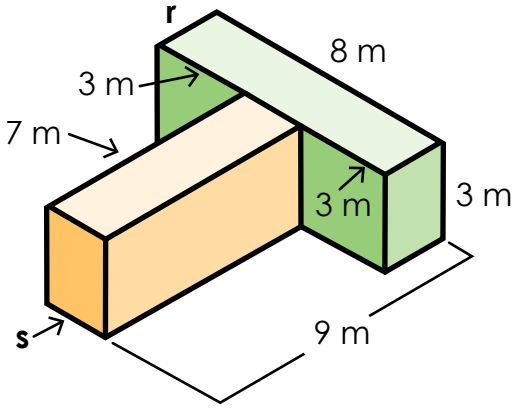

Find the missing lengths and volume of each rectangular prism. Then add to find the volume of the entire figure.

Remember to include the units in your answer.

13.

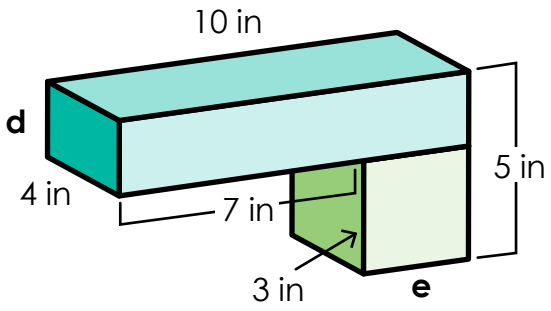

Volume of Composite Figures

Find the missing lengths and volume of each rectangular prism. Then add to find the volume of the entire figure.

14.

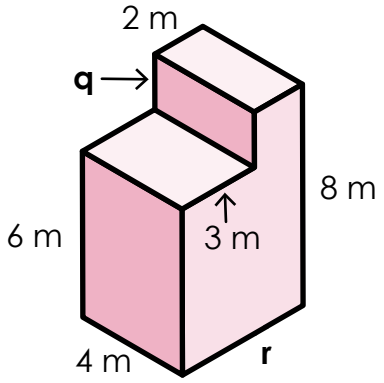

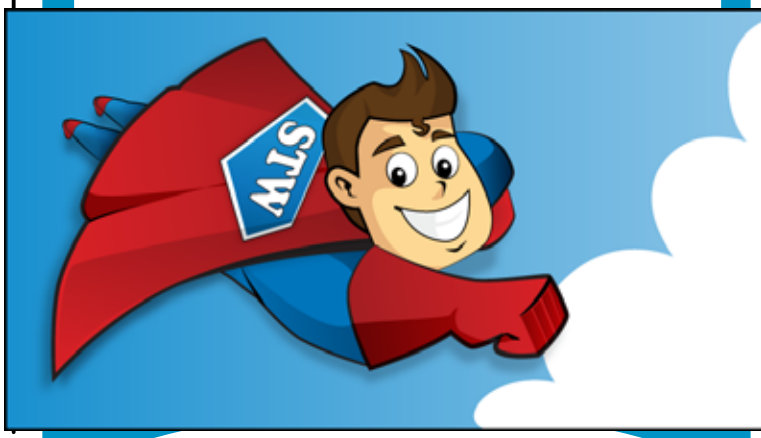

Volume of Composite Figures

Find the missing lengths and the volume of each solid figure.

Preview

Please log in to download the printable version of this worksheet.

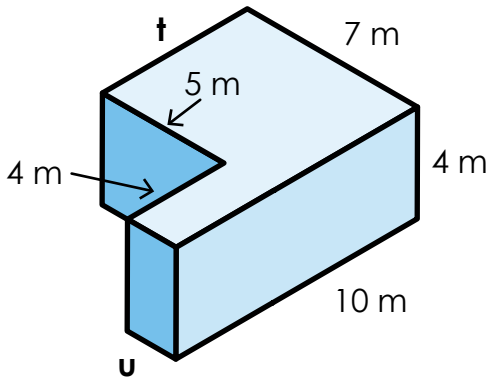

Find the missing lengths and the volume of each solid figure.

Remember to include the units in your answer.

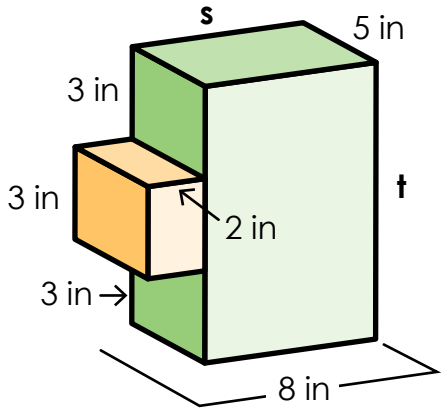

Find the missing lengths and volume of each rectangular prism. Then add to find the volume of the entire figure.

Remember to include the units in your answer.

17.

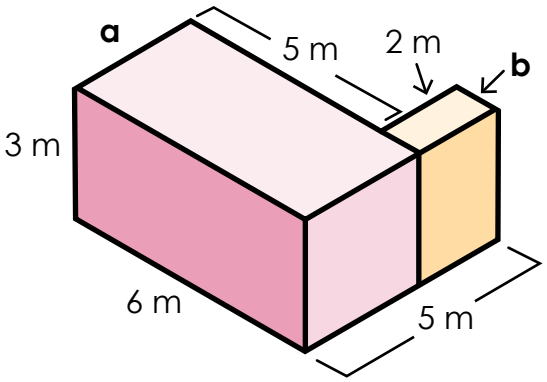

Volume of Composite Figures

Find the missing lengths and volume of each rectangular prism. Then add to find the volume of the entire figure.

18.

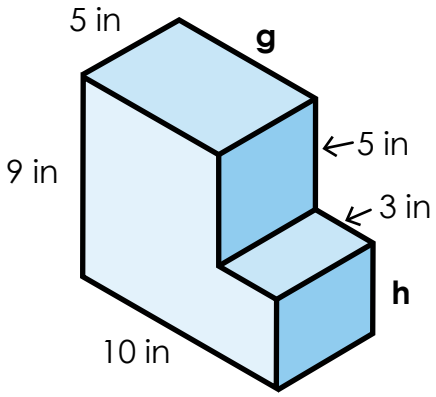

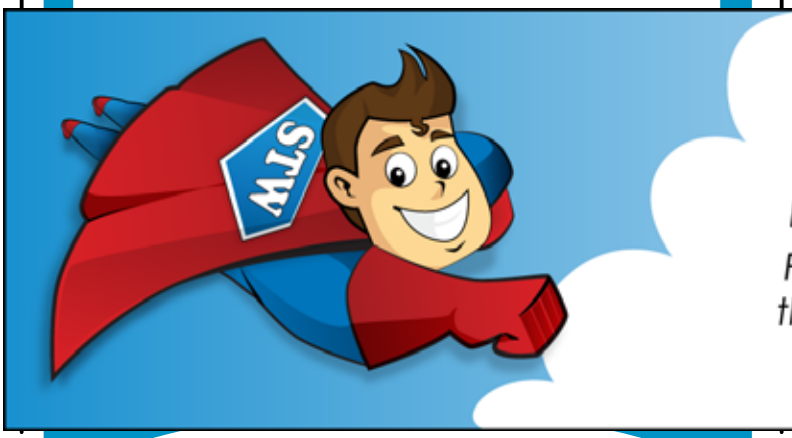

Volume of Composite Figures

Find the missing lengths and the volume of each solid figure.

Preview

Please log in to download the printable version of this worksheet.

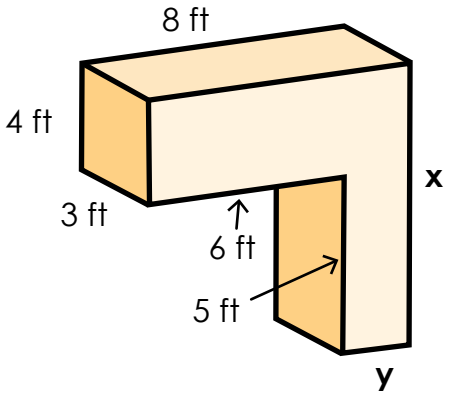

Find the missing lengths and the volume of each solid figure.

Remember to include the units in your answer.

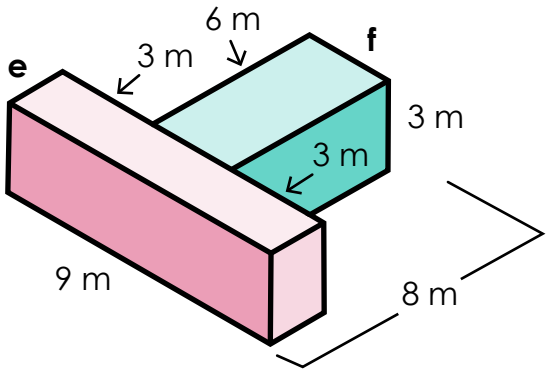

Find the missing lengths and volume of each rectangular prism. Then add to find the volume of the entire figure.

Remember to include the units in your answer.

21.

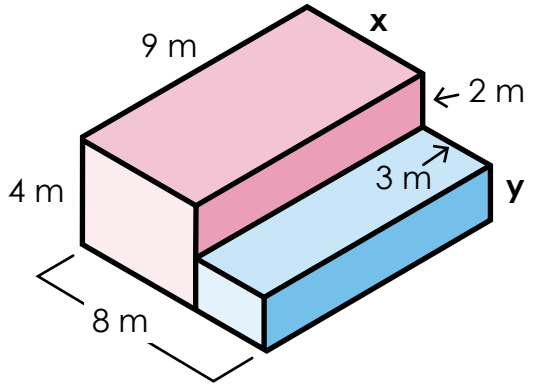

Volume of Composite Figures

Find the missing lengths and volume of each rectangular prism. Then add to find the volume of the entire figure.

22.

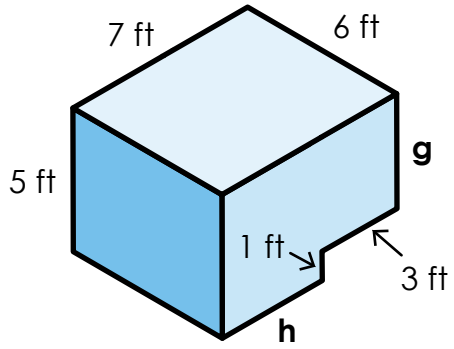

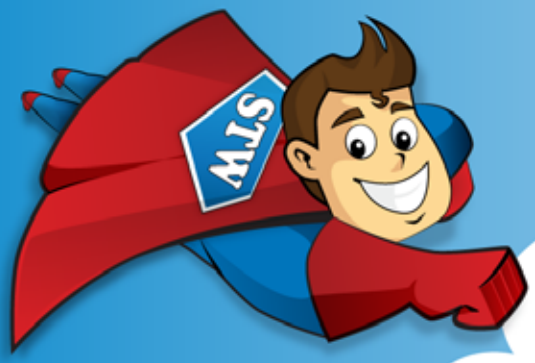

Volume of Composite Figures

Find the missing lengths and the volume of each solid figure.

Preview

Please log in to download the printable version of this worksheet.

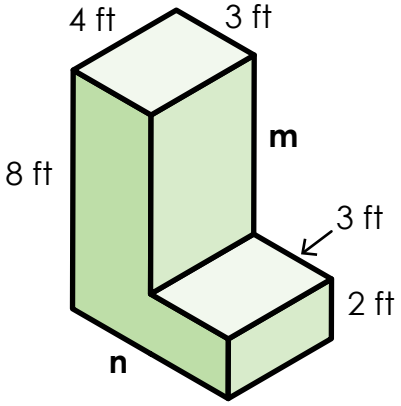

Find the missing lengths and the volume of each solid figure.

Remember to include the units in your answer.

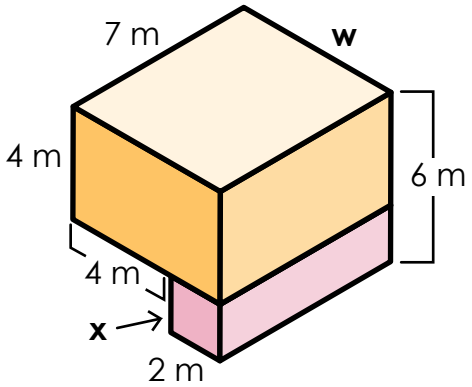

Find the missing lengths and volume of each rectangular prism. Then add to find the volume of the entire figure.

Remember to include the units in your answer.

25.

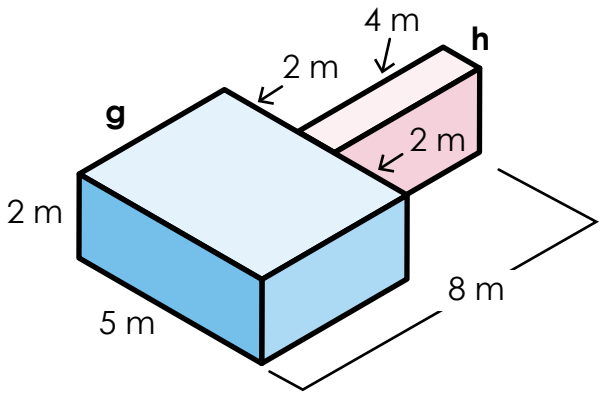

Volume of Composite Figures

Find the missing lengths and volume of each rectangular prism. Then add to find the volume of the entire figure.

26.

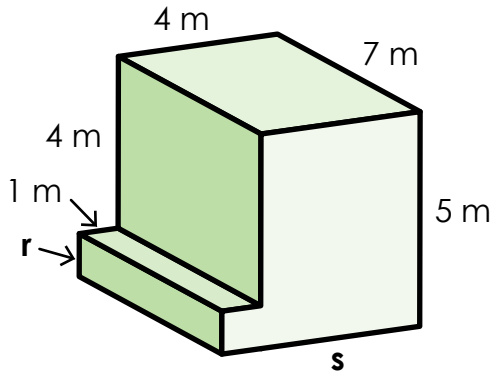

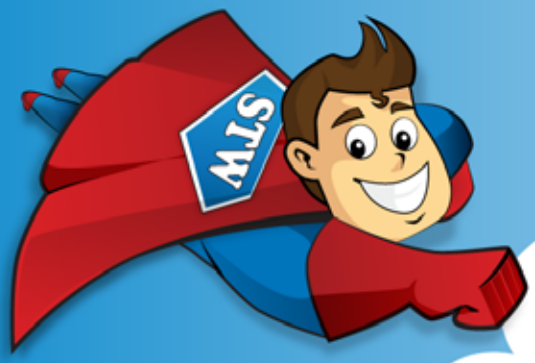

Volume of Composite Figures

Find the missing lengths and the volume of each solid figure.

Preview

Please log in to download the printable version of this worksheet.

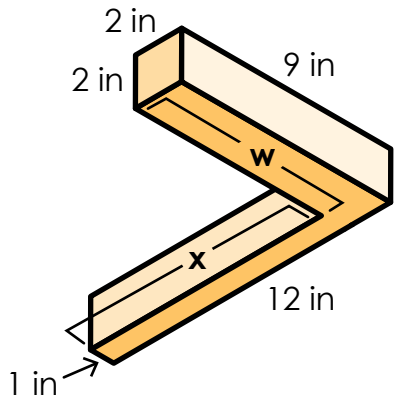

Find the missing lengths and the volume of each solid figure.

Remember to include the units in your answer.

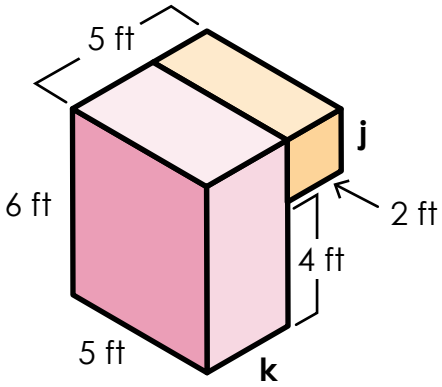

Find the missing lengths and volume of each rectangular prism. Then add to find the volume of the entire figure.

Remember to include the units in your answer.

29.

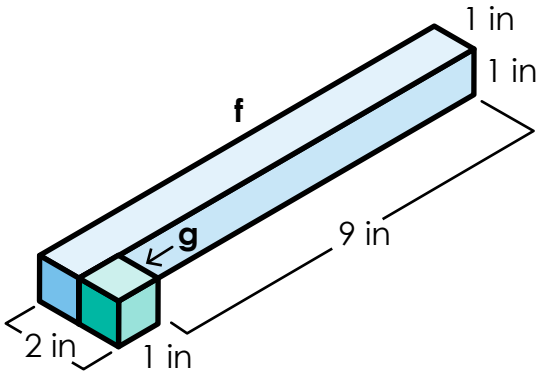

Volume of Composite Figures

Find the missing lengths and volume of each rectangular prism. Then add to find the volume of the entire figure.

30.

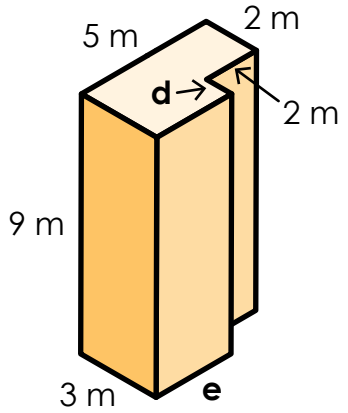

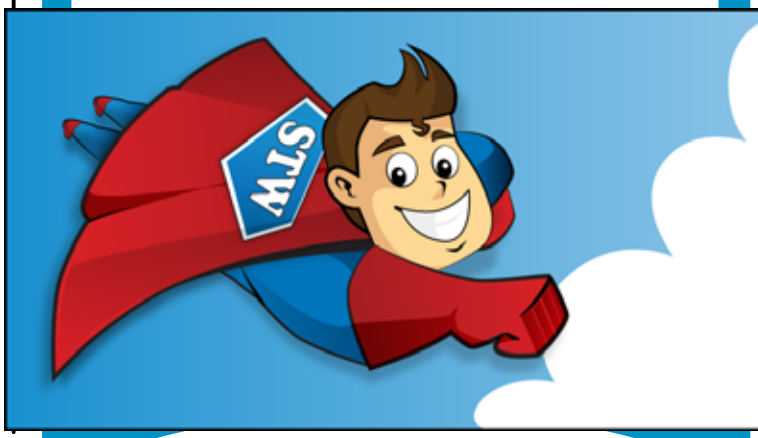

Volume of Composite Figures

Find the missing lengths and the volume of each solid figure.

Preview

Please log in to download the printable version of this worksheet.

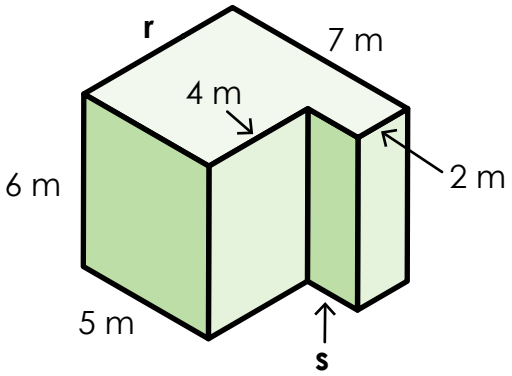

Find the missing lengths and the volume of each solid figure.

Remember to include the units in your answer.

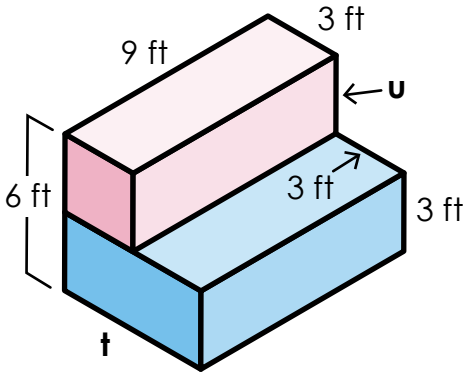

Find the missing lengths and volume of each rectangular prism. Then add to find the volume of the entire figure.

Remember to include the units in your answer.

Name: _____

Task Cards: Volume of Composite Figures

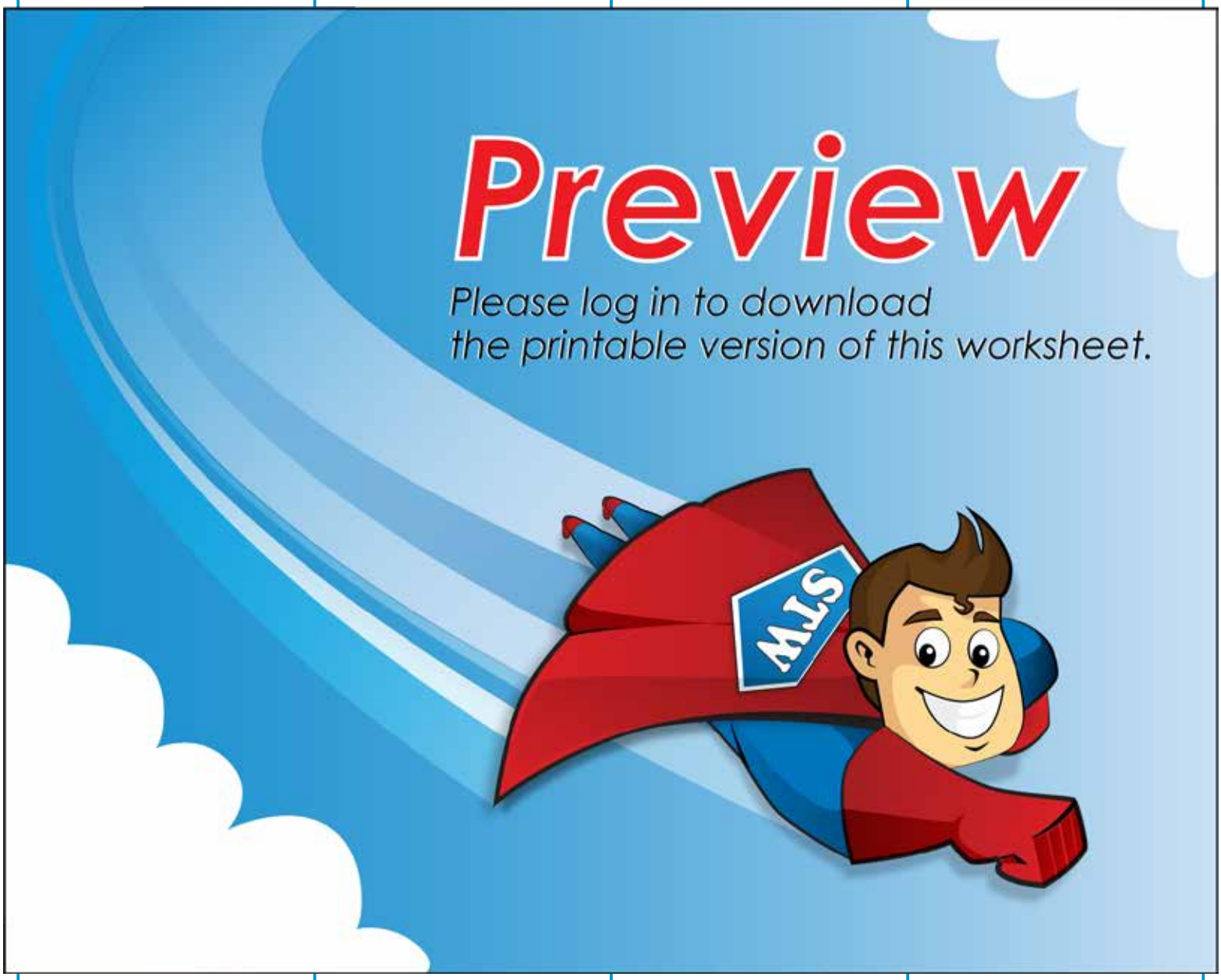

1. c = ____ d = ____	**2.** a = ____ b = ____	**3.** e = ____ f = ____	**4.** x = ____ y = ____

Task Cards: Volume of Composite Figures

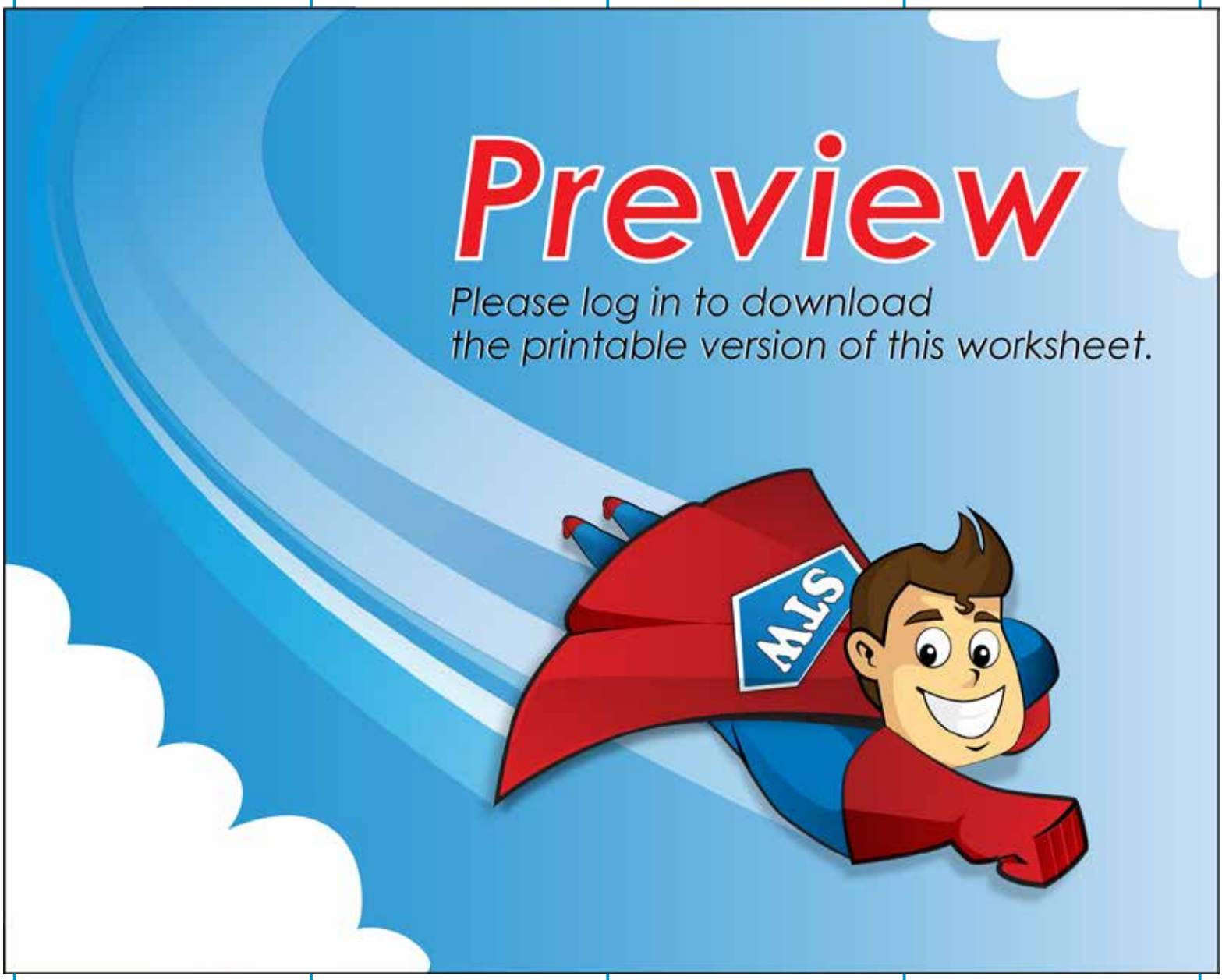

17. a = ____ b = ____	**18.** g = ____ h = ____	**19.** x = ____ y = ____	**20.** e = ____ f = ____

ANSWER KEY

Task Cards: Volume of Composite Figures

1. c = 2 d = 2

$2 \times 2 \times 10 = 40\ ft^3$

$2 \times 2 \times 6 = 24\ ft^3$

$40 + 24 = 64\ ft^3$

2. a = 6 b = 2

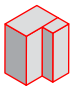

$4 \times 6 \times 8 = 192\ ft^3$

$2 \times 3 \times 8 = 48\ ft^3$

$192 + 48 = 240\ ft^3$

3. e = 3 f = 9

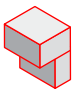

$4 \times 6 \times 7 = 168\ in^3$

$3 \times 5 \times 7 = 105\ in^3$

$168 + 105 = 273\ in^3$

4. x = 6 y = 7

$3 \times 3 \times 6 = 54\ m^3$

$2 \times 3 \times 7 = 42\ m^3$

$54 + 42 = 96\ m^3$

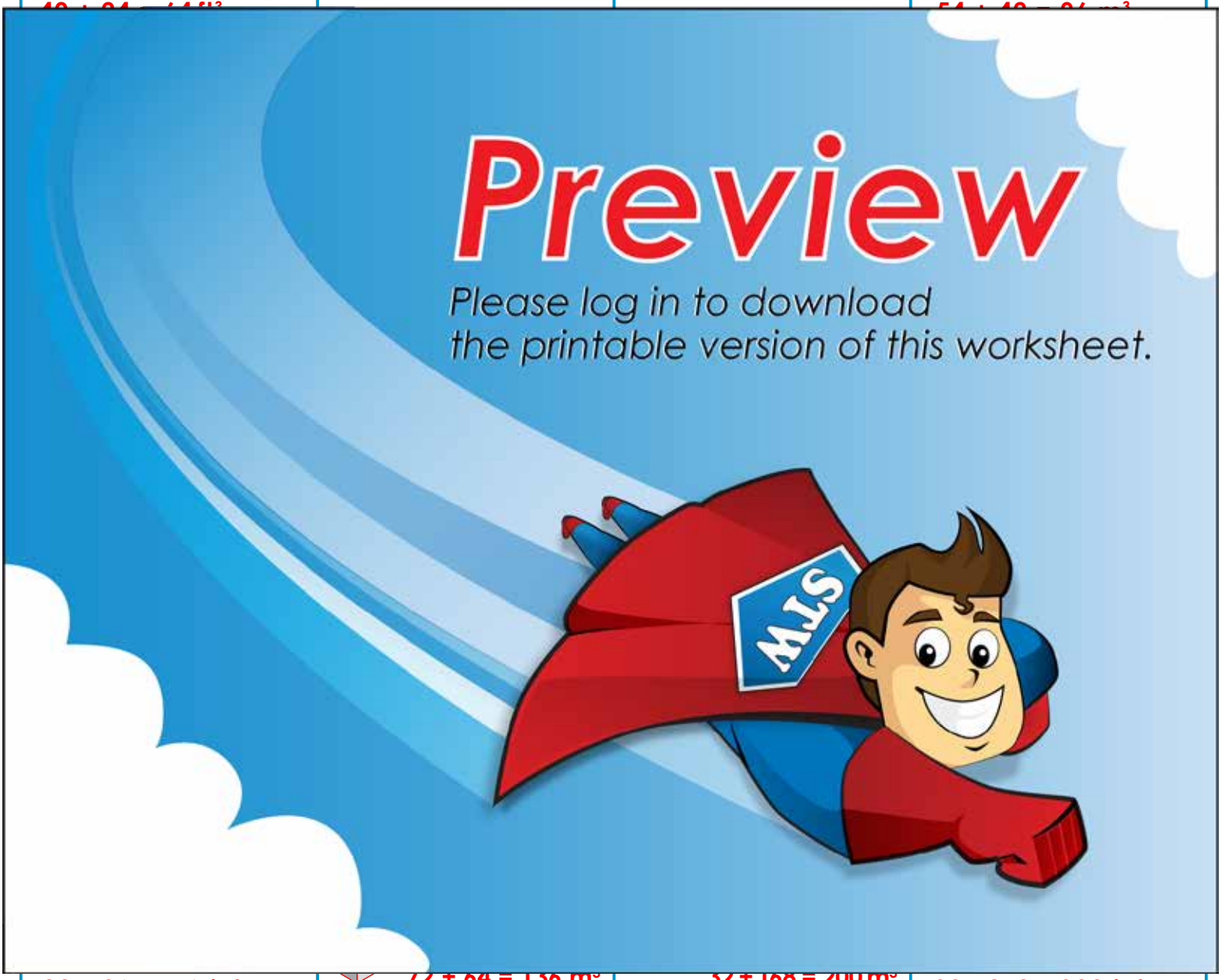

$80 + 36 = 116\ in^3$

$72 + 64 = 136\ m^3$

or

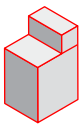

$2 \times 2 \times 4 = 16\ m^3$

$4 \times 5 \times 6 = 120\ m^3$

$16 + 120 = 136\ m^3$

$32 + 168 = 200\ m^3$

or

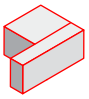

$2 \times 4 \times 10 = 80\ m^3$

$4 \times 5 \times 6 = 120\ m^3$

$80 + 120 = 200\ m^3$

$30 + 270 = 300\ in^3$

ANSWER KEY

Task Cards: Volume of Composite Figures

17. a = 3 b = 1

$3 \times 3 \times 6 = 54\ m^3$

$1 \times 2 \times 3 = 6\ m^3$

$54 + 6 = 60\ m^3$

18. g = 7 h = 4

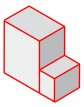

$5 \times 7 \times 9 = 315\ in^3$

$3 \times 4 \times 5 = 60\ in^3$

$315 + 60 = 375\ in^3$

19. x = 9 y = 2

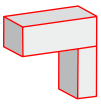

$3 \times 4 \times 8 = 96\ ft^3$

$2 \times 3 \times 5 = 30\ ft^3$

$96 + 30 = 126\ ft^3$

20. e = 2 f = 3

$2 \times 3 \times 9 = 54\ m^3$

$3 \times 3 \times 6 = 54\ m^3$

$54 + 54 = 108\ m^3$

Preview

Please log in to download the printable version of this worksheet.

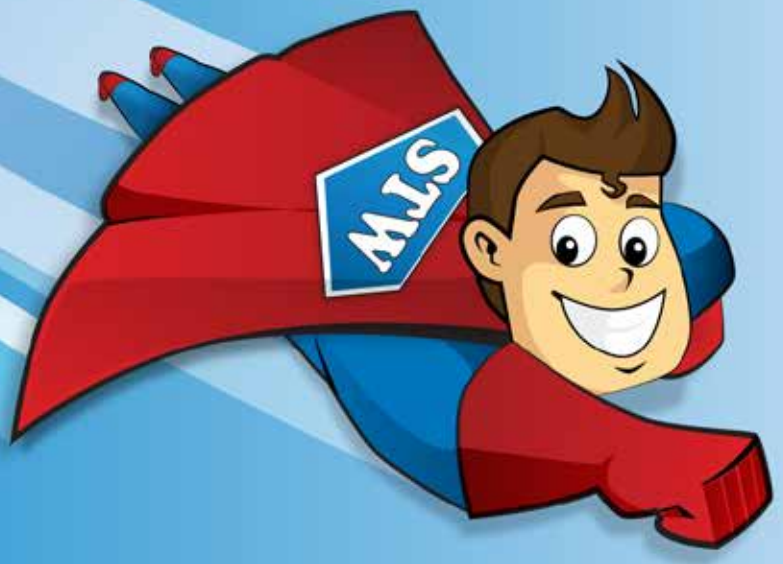

$10 + 1 = 11\ in^3$

or

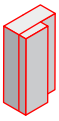

$2 \times 5 \times 9 = 90\ m^3$

$1 \times 3 \times 9 = 27\ m^3$

$90 + 27 = 117\ m^3$

or

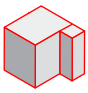

$5 \times 6 \times 6 = 180\ m^3$

$2 \times 2 \times 6 = 24\ m^3$

$180 + 24 = 204\ m^3$

$81 + 162 = 243\ ft^3$

TL