Name:_____

Time: Nearest Minute
(no Numbers on the Clock Face)

Telling Time

Write the time shown on each clock.

a.

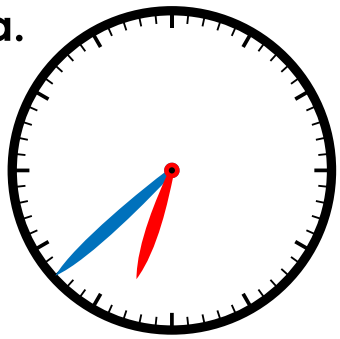

_____ : _____

b.

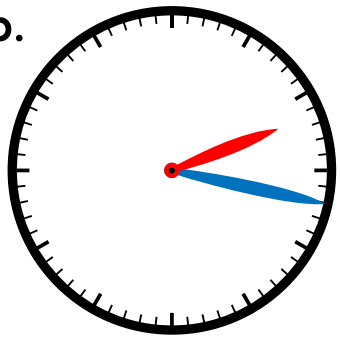

_____ : _____

c.

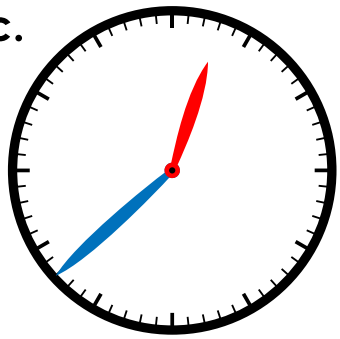

_____ : _____

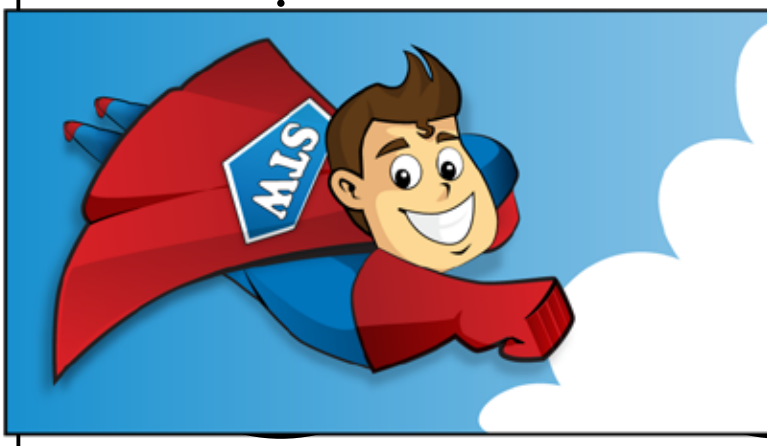

Preview

Please log in to download the printable version of this worksheet.

g.

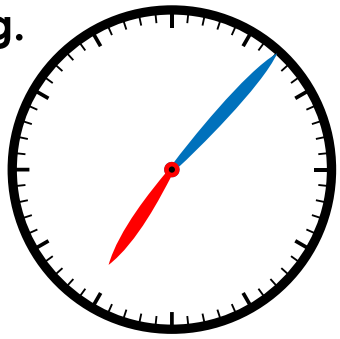

_____ : _____

h.

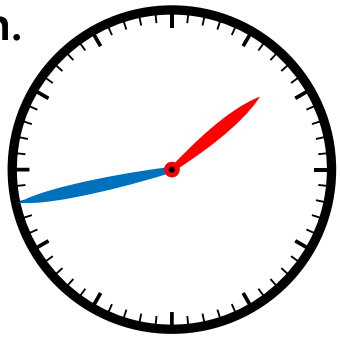

_____ : _____

i.

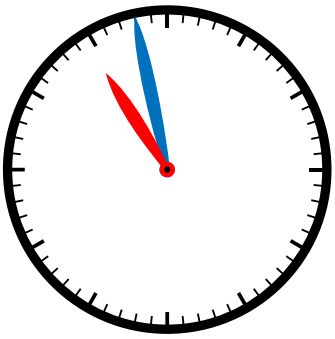

_____ : _____

ANSWER KEY

Time: Nearest Minute
(no Numbers on the Clock Face)

Telling Time

Write the time shown on each clock.

a.

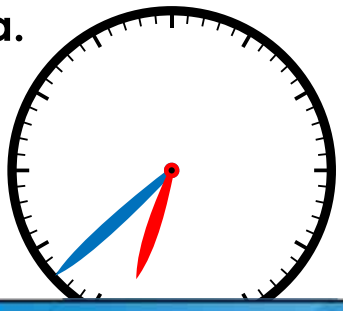

b.

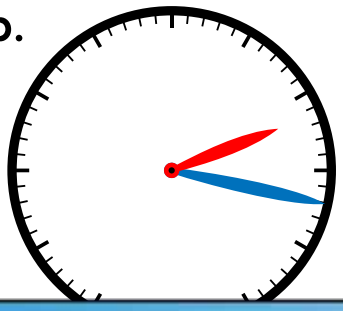

c.

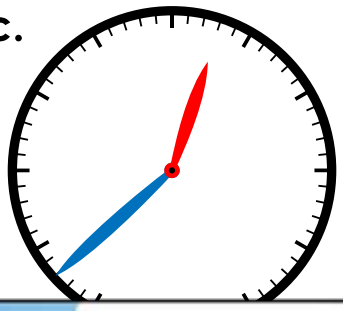

Preview

Please log in to download
the printable version of this worksheet.

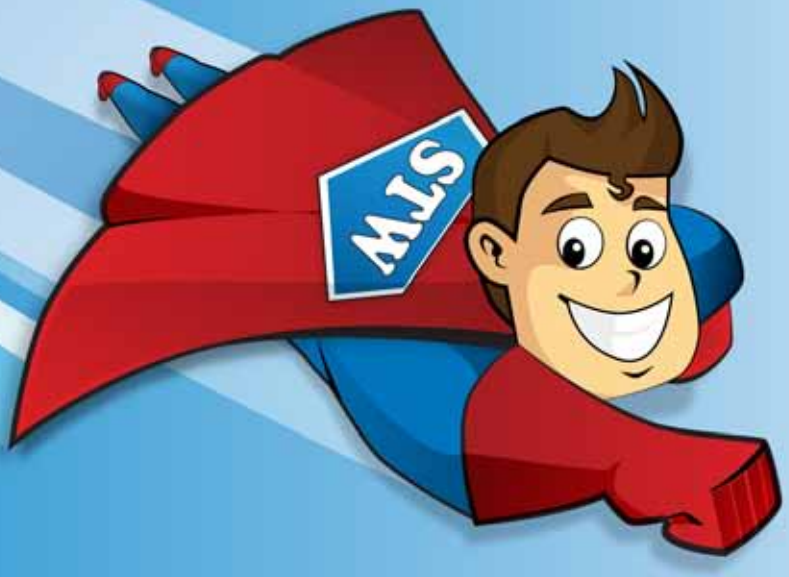