Name: _____

Telling Time

To the Nearest Quarter Hour

Write the time shown on each clock. Write it the "regular way" and using the phrases ***quarter to***, ***quarter after***, ***half past***, or ***o'clock***. The first one has been done for you.

a.

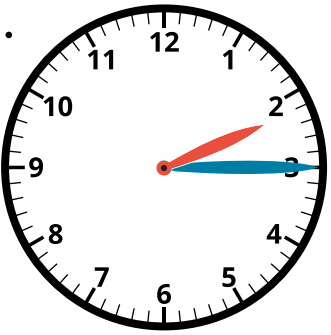

2:15

quarter after two

b.

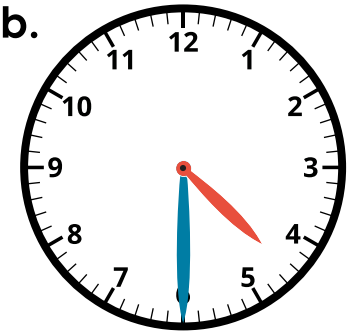

_____ : _____

_____

c.

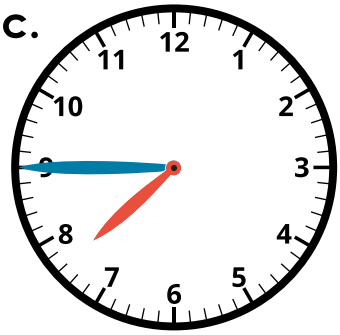

_____ : _____

_____

d.

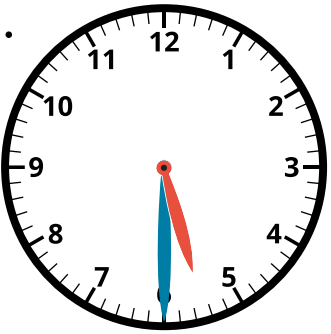

_____ : _____

_____

e.

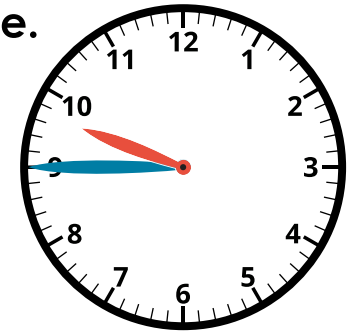

_____ : _____

_____

f.

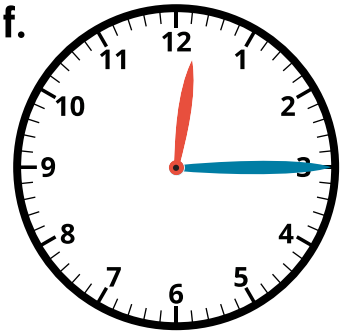

_____ : _____

_____

g.

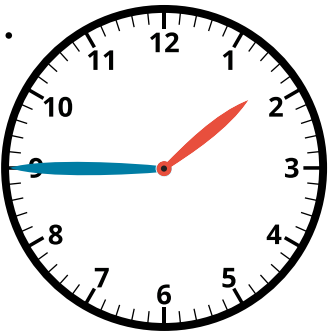

_____ : _____

_____

h.

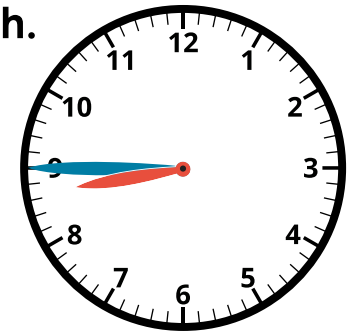

_____ : _____

_____

i.

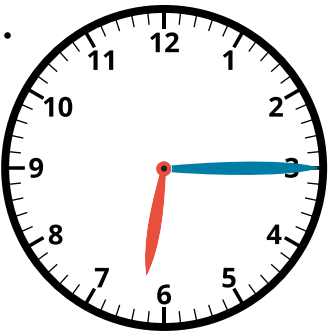

_____ : _____

_____

ANSWER KEY

Telling Time

To the Nearest Quarter Hour

Write the time shown on each clock. Write it the "regular way" and using the phrases ***quarter to***, ***quarter after***, ***half past***, or ***o'clock***. The first one has been done for you.

a.

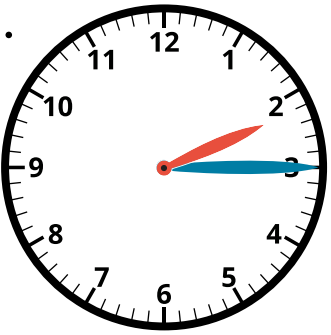

2:15

quarter after two

b.

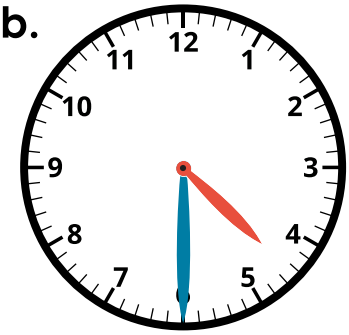

4:30

half past four

c.

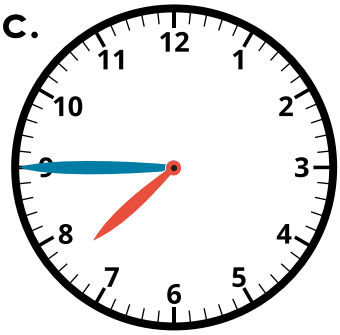

7:45

quarter to eight

d.

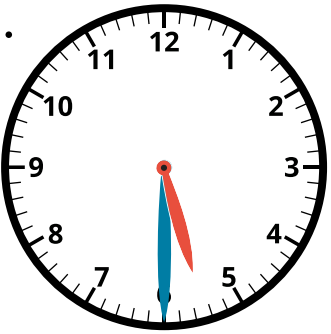

5:30

half past five

e.

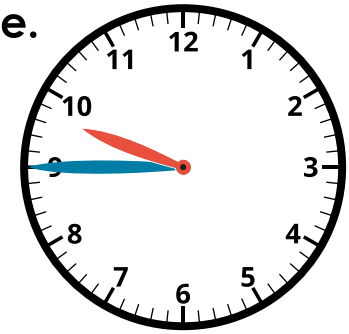

9:45

quarter to ten

f.

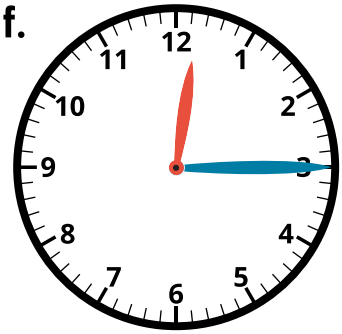

12:15

quarter after twelve

g.

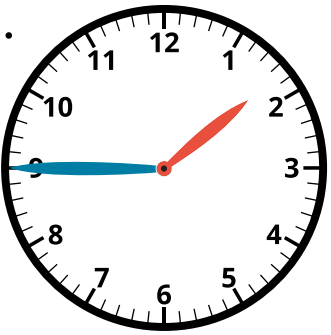

1:45

quarter to two

h.

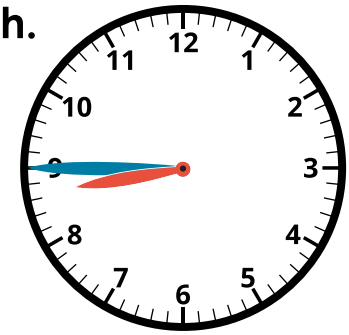

8:45

quarter to nine

i.

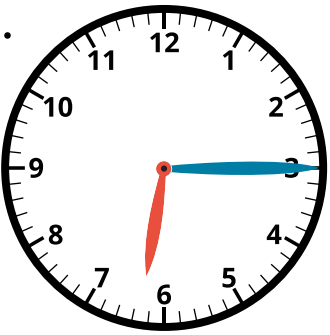

6:15

quarter after six