Name: _____

Elapsed Time

Complete the table by writing the time shown on the clocks and filling in the elapsed time.

Start Time	End Time	Elapsed Time
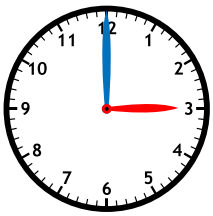 3:00	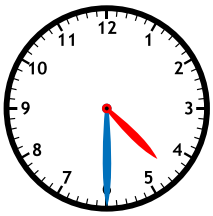 4:30	1 hour and 30 minutes
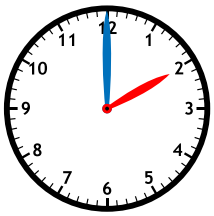 _____	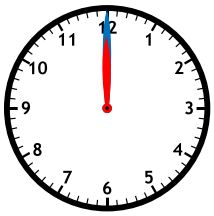 _____	_____
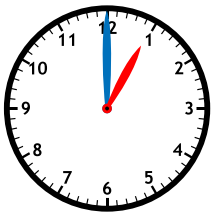 _____	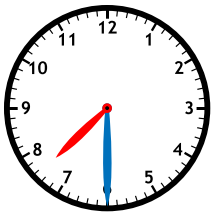 _____	_____

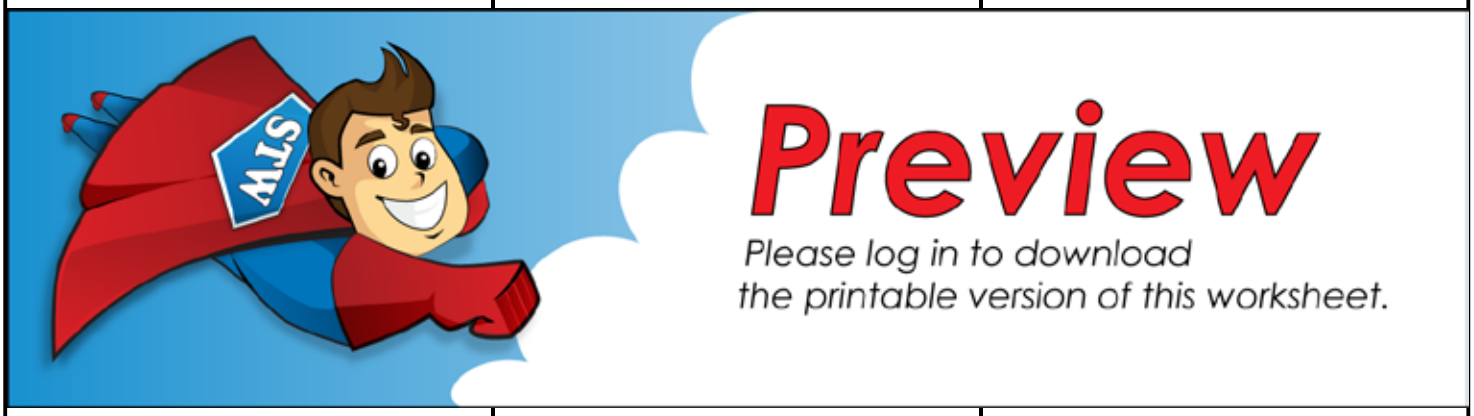

ANSWER KEY

Elapsed Time

Complete the table by writing the time shown on the clocks and filling in the elapsed time.

Start Time	End Time	Elapsed Time
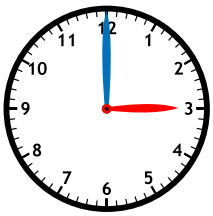 3:00	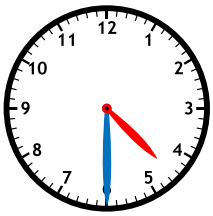 4:30	1 hour and 30 minutes
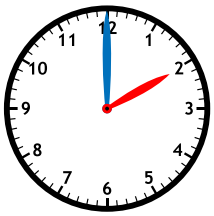 2:00	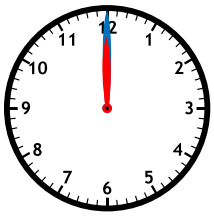 12:00	10 hours
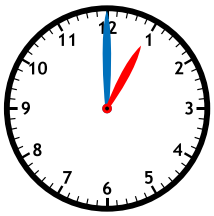 1:00	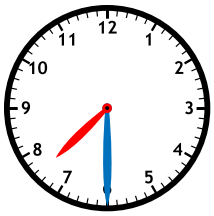 7:30	6 hours and 30 minutes

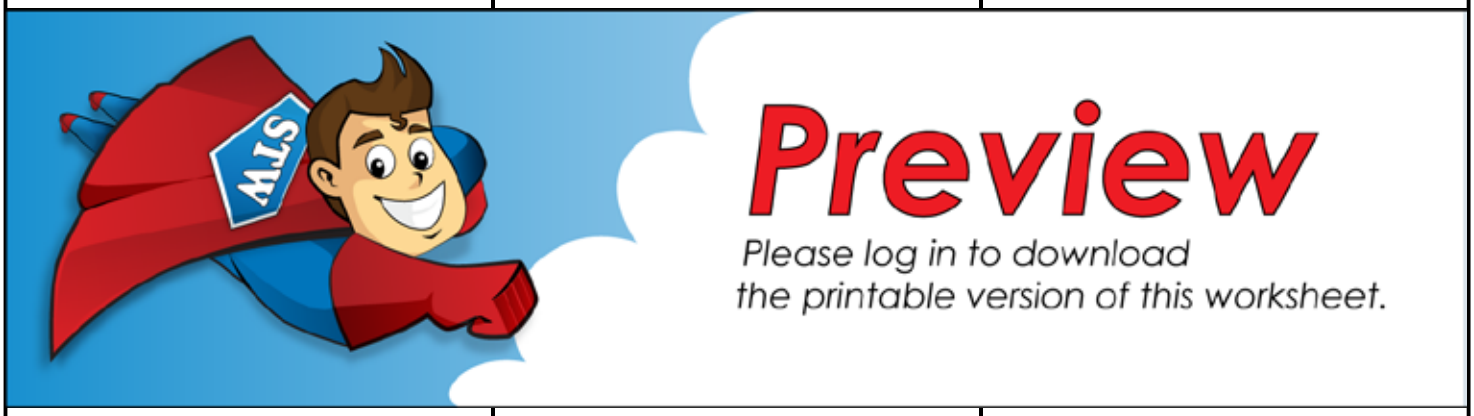