Name: _____

Counting Tally Marks

Count the tally marks. Write the value of each set.

a. _____ 𝍸 𝍸 𝍷

b. _____ 𝍸 𝍸 𝍸 𝍷

c. _____ 𝍸 𝍷𝍷

d. _____ 𝍸 𝍸 𝍸 𝍸 𝍷𝍷

e. _____ 𝍷𝍷

f. _____ 𝍸 𝍸

g. _____ 𝍸 𝍸 𝍸 𝍸 𝍸

h. _____ 𝍸 𝍷𝍷

ANSWER KEY

Counting Tally Marks

Count the tally marks. Write the value of each set.

a. 13 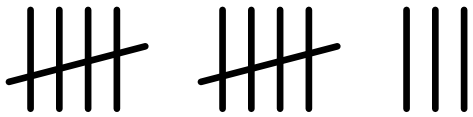

b. 16 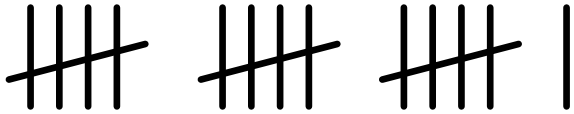

c. 7 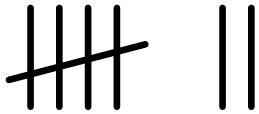

d. 23 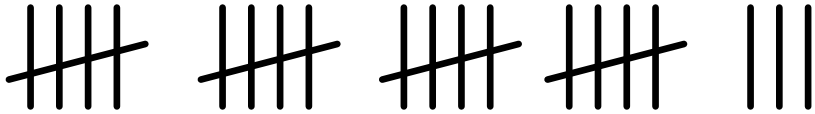

e. 2 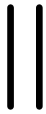

f. 10 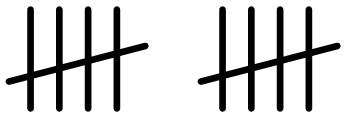

g. 25 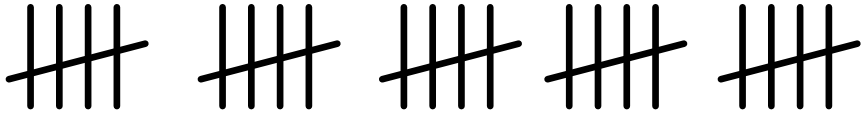

h. 7 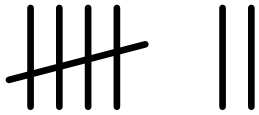