Name: _____

Nearest Hour

St. Patrick's Day Clocks

Write the time shown on the St. Patrick's Day clocks.

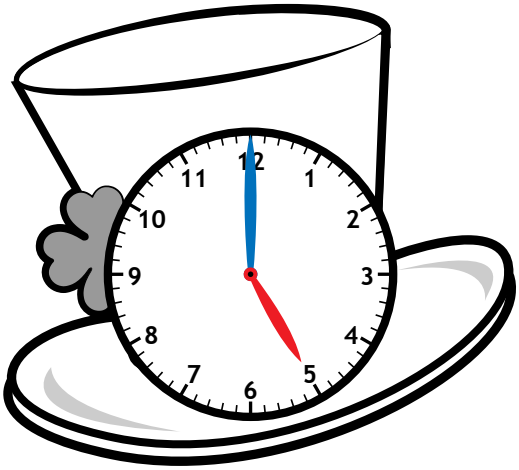

_____

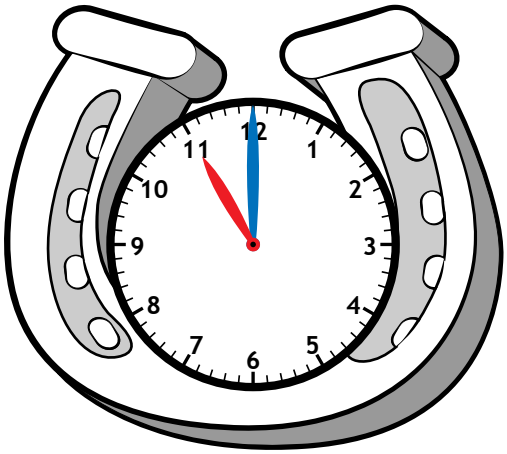

_____

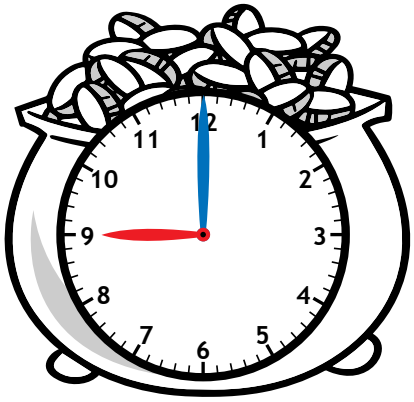

_____

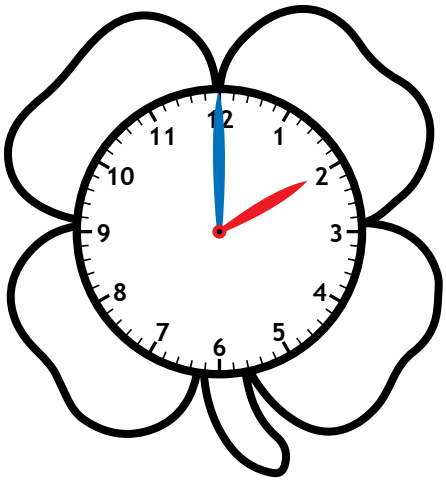

_____

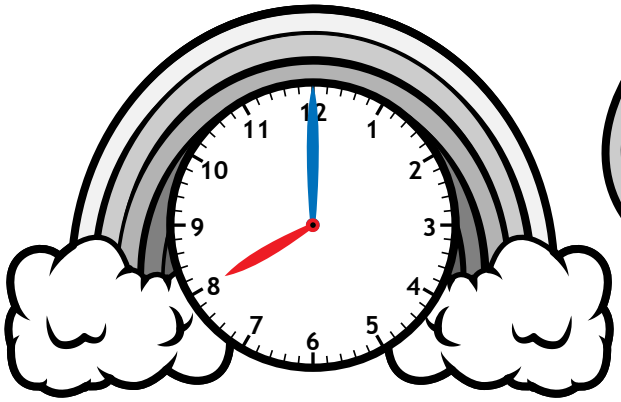

_____

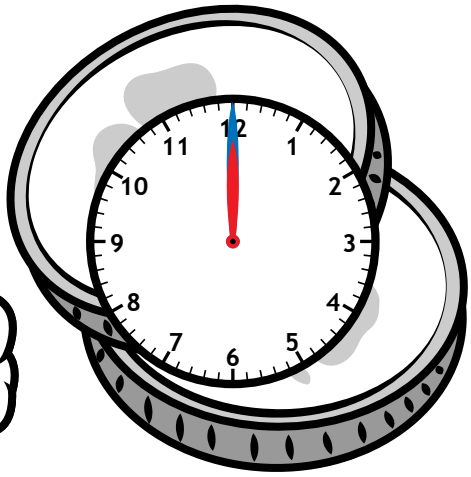

_____

ANSWER KEY

Nearest Hour

St. Patrick's Day Clocks

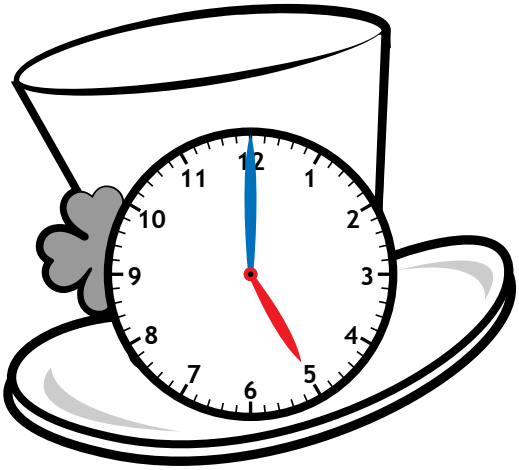

Write the time shown on the St. Patrick's Day clocks.

5:00

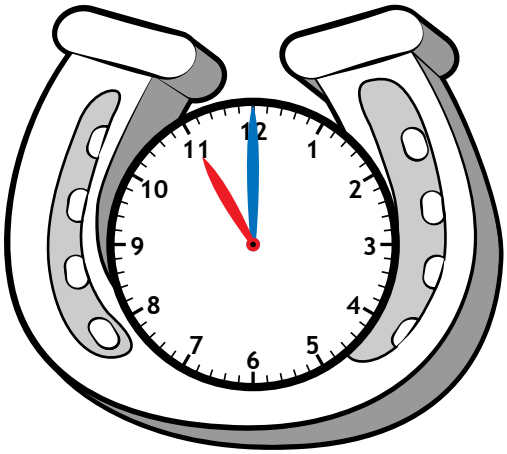

11:00

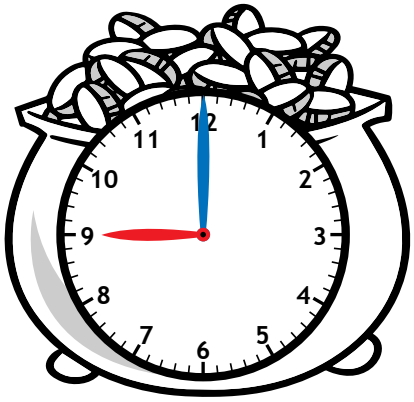

9:00

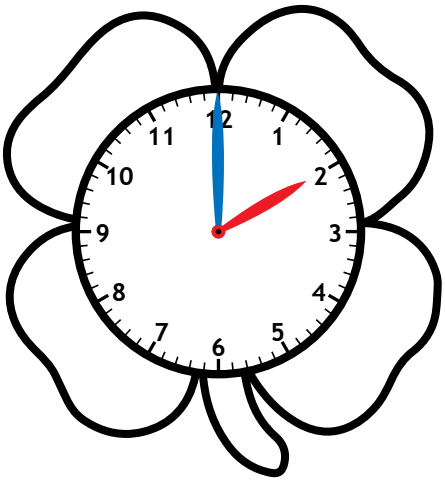

2:00

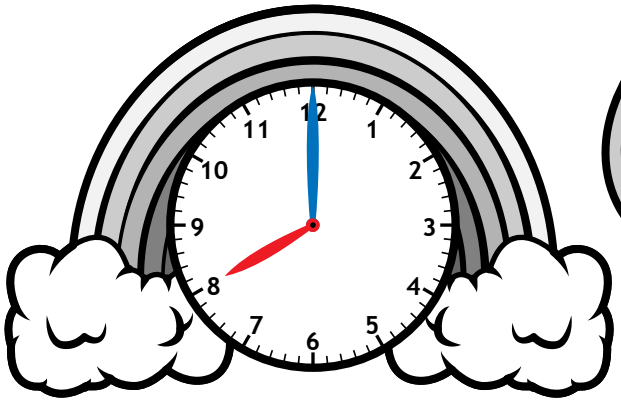

8:00

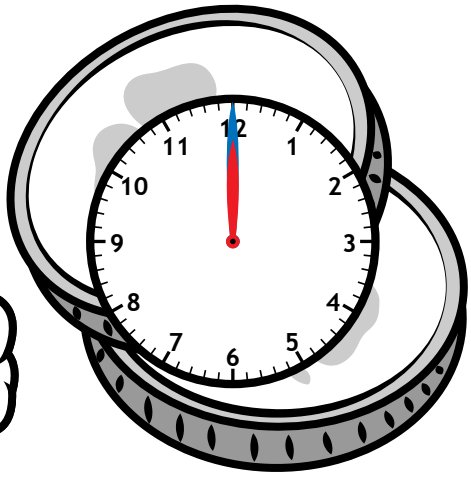

12:00