Name: _____

# Measures of Center and Variability

Measures of center summarize all data points with a single number. Measures of variability summarize how much data points vary from one another.

Write **C** (center) or ***V*** (variability) to identify each statistical measure.

_____ mode _____ mean _____ range _____ median

Calculate the requested statistical measure for each data set.

**1.** Find the mode.

**2.** Find the range.

32, 36, 63, 39, 46, 32, 23, 35, 53

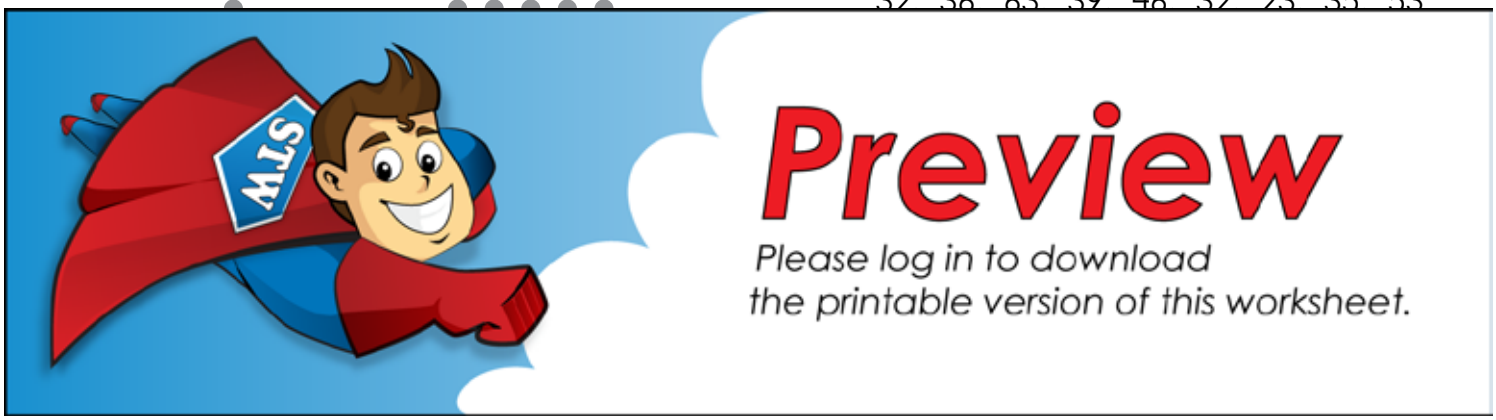


**mean:** _____

**mode:** _____

**5.**

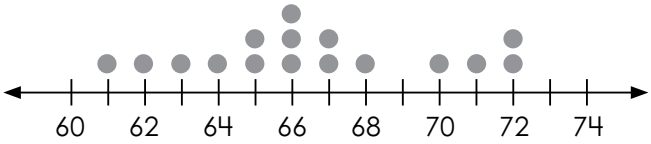

Find the median.

**median:** _____

**6.**

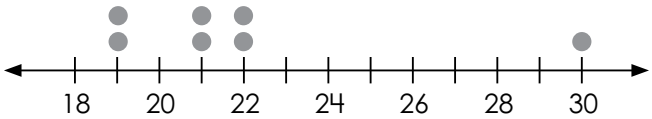

Find the mean.

**mean:** _____

**7.**

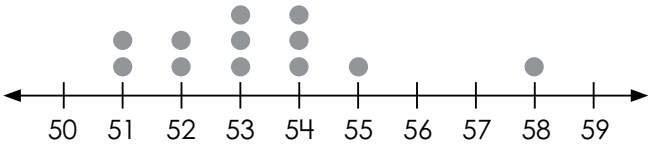

Find the range.

**range:** _____

**8.** Find the median.

18, 11, 7, 4, 11, 15, 19, 25

**median:** _____

ANSWER KEY

# Measures of Center and Variability

Measures of center summarize all data points with a single number. Measures of variability summarize how much data points vary from one another.

Write **C** (center) or ***V*** (variability) to identify each statistical measure.

___C___ mode ___C___ mean ___V___ range ___C___ median

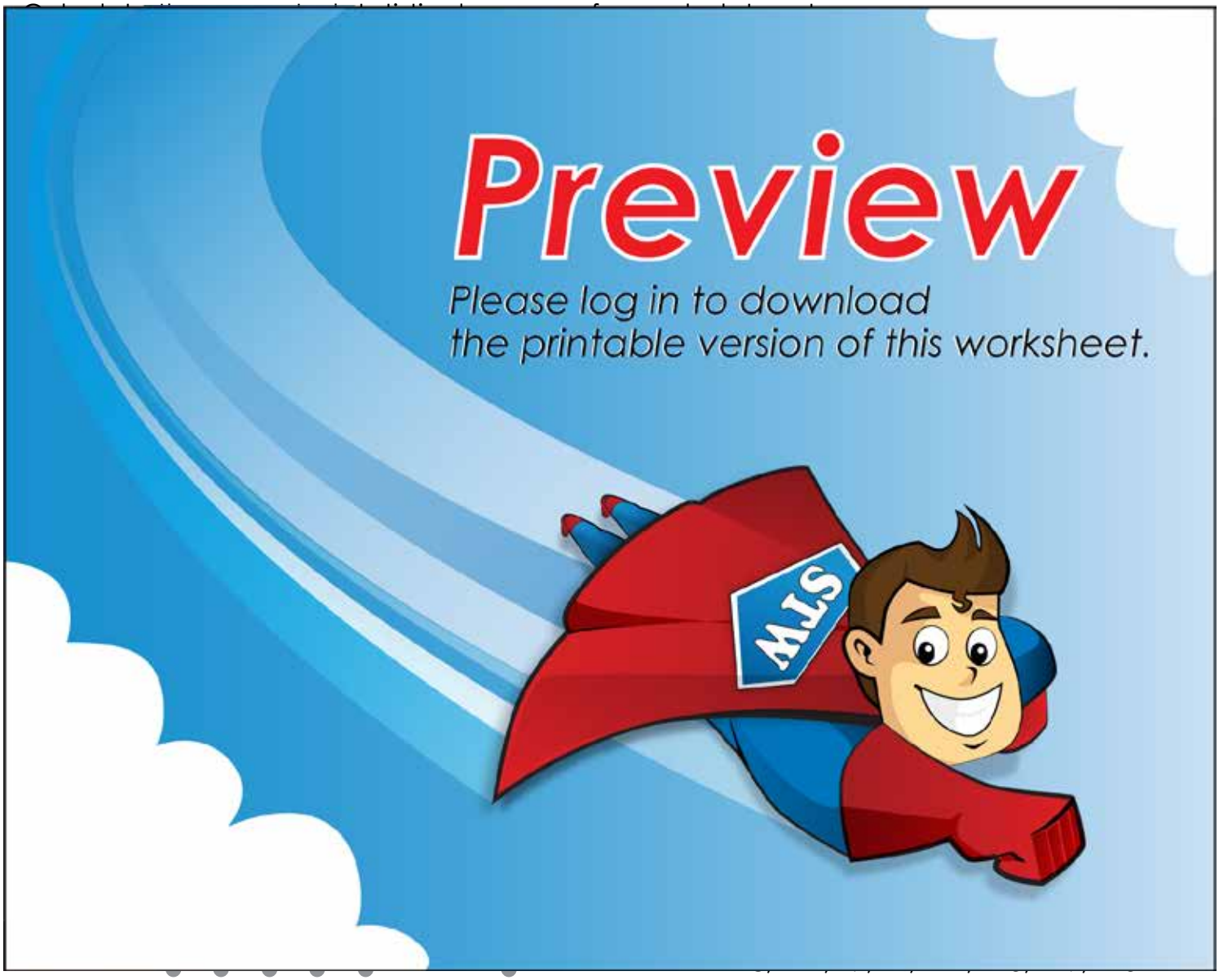


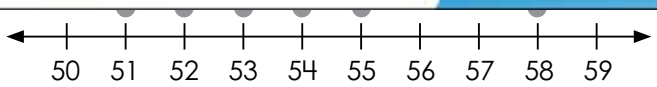


**range:** ___7___ **median:** ___13___