Name: _____

The Prize Wheel & The Letter Cube

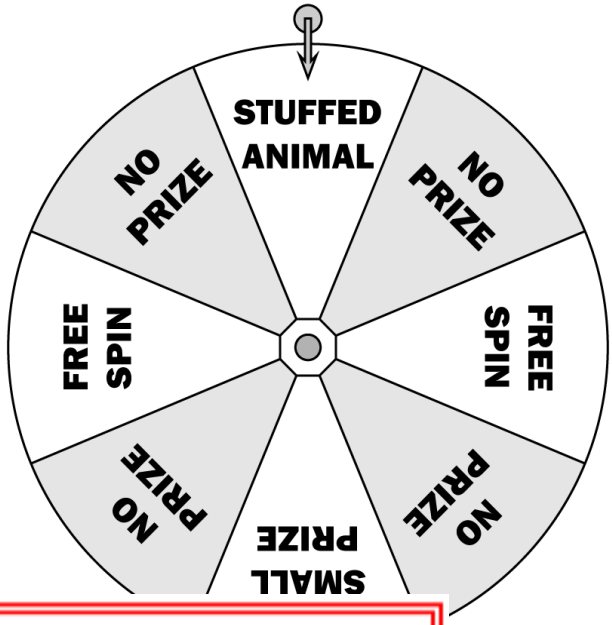

1. If you spin the wheel, what is the probability that the arrow will point to "stuffed animal"? _____

2. What is the probability that the arrow will point to "no prize"? _____

3. What is the probability that the arrow will point to "free spin"?

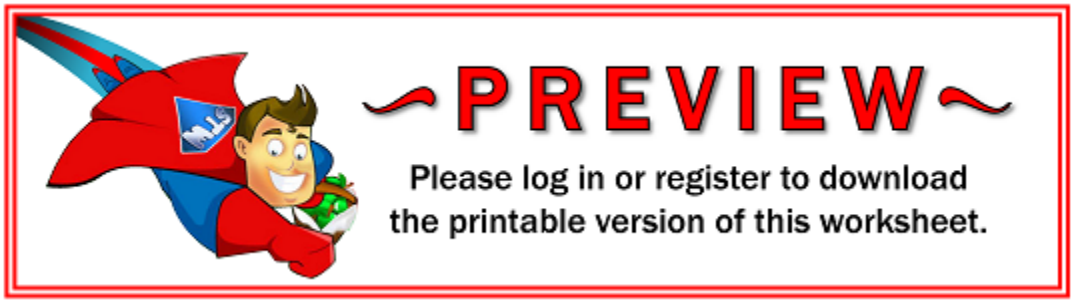

4.

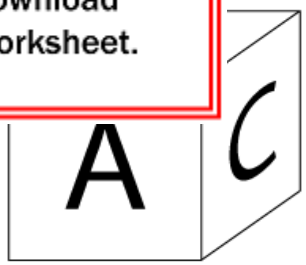

What is tl
rolling a

This cube has the letters A through F printed on it.

5. What is the probability of rolling rolling a consonant? _____

6. What is the probability of rolling one of the first three letters of the alphabet? _____

7. What is the probability of rolling the letter B or D? _____

Name: _____

The Prize Wheel & The Letter Cube

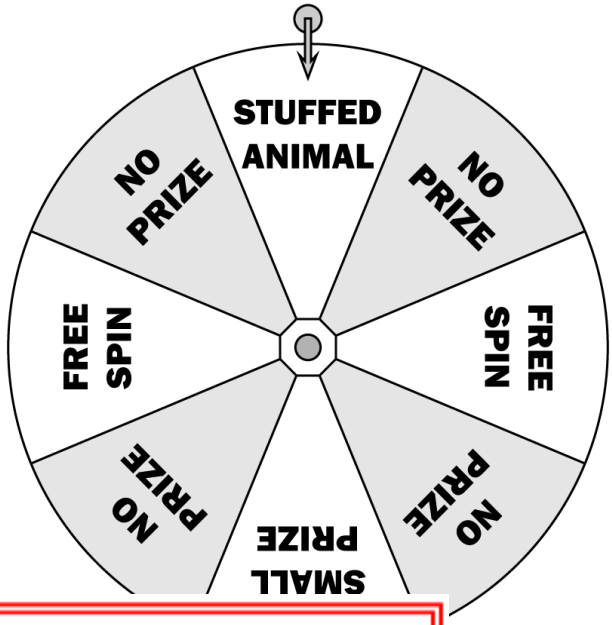

1. If you spin the wheel, what is the probability that the arrow will point to "stuffed animal"? 1 out of 8

2. What is the probability that the arrow will point to "no prize"? 4 out of 8

3. What is the probability that the arrow will point to "free spin"? 2 out of 8

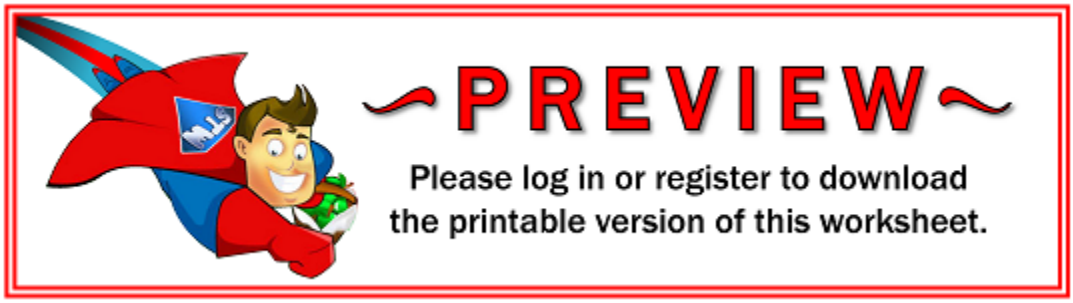

4.

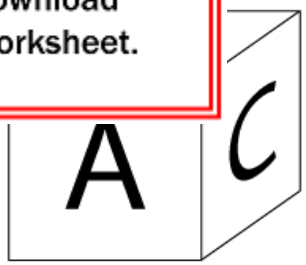

What is tl
rolling a

This cube has the letters A through F printed on it.

5. What is the probability of rolling rolling a consonant? 4 out of 6

6. What is the probability of rolling one of the first three letters of the alphabet? 3 out of 6

7. What is the probability of rolling the letter B or D? 2 out of 6