Name: _____

Probability

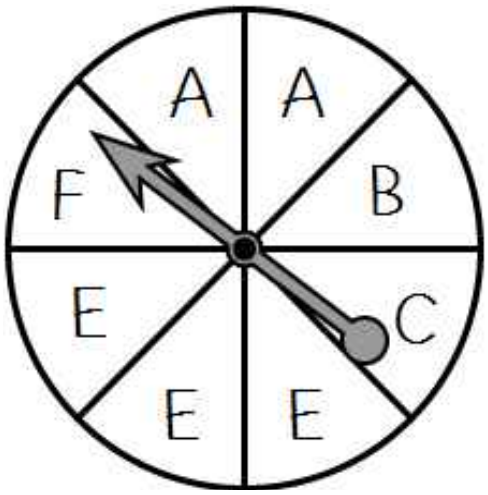

1. What is the probability of the spinner landing on C? _____

2. What is the probability of **not** spinning an C? _____

3. What is the probability of the spinner landing A or B? _____

4. What is the probability of the spinner landing on one of the first five letters of the alphabet? _____

5. Are you more likely to spin a vowel or a consonant? Explain.

_____

_____

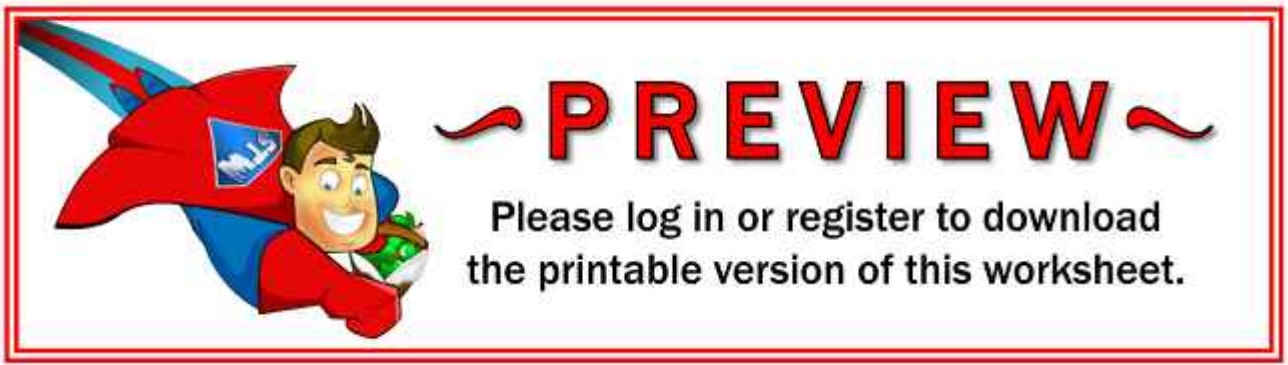

6.

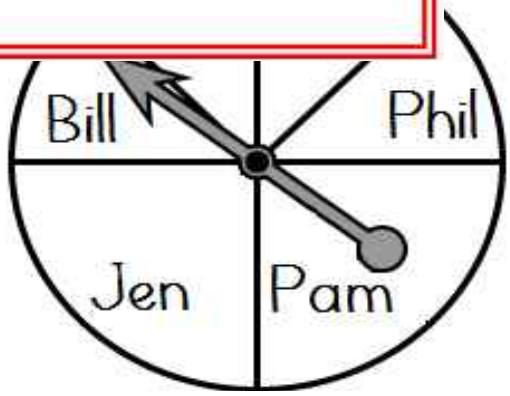

7. What is the probability of the spinner landing on Pam? _____

8. What is the probability of the spinner landing on a name that ends with the letter m? _____

9. Jen says, "There are 4 boys names and 2 girls names on the spinner. It's more likely to land on a boy's name than a girl's name." Is Jen correct? Explain.

_____

_____

_____

ANSWER KEY

Probability

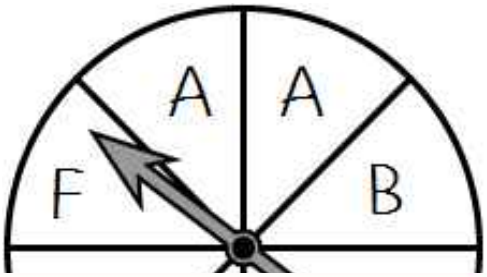

1. What is the probability of the spinner landing on C? **1 out of 8**

2. What is the probability of **not** spinning an C? **7 out of 8**

3. What is the probability

4

5

6

7

8

9

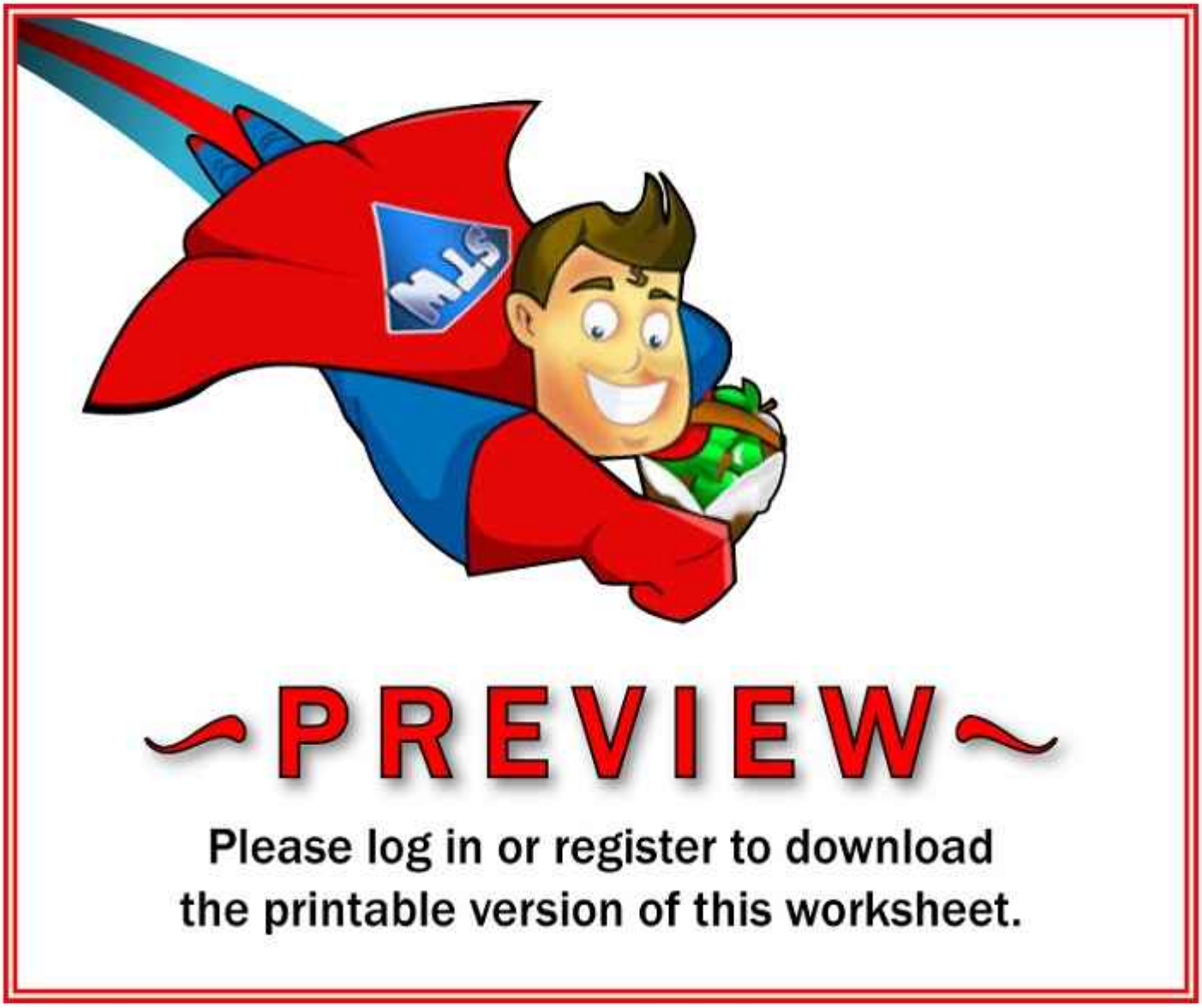

that take up 1/8 of the spinner. So the boys have half of the spinner and the girls have half.