Name: _____

Fractions, Decimals, and Percents

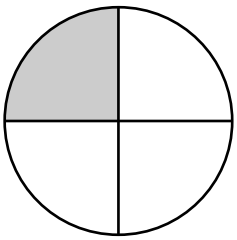

Tell what part of the circle is shaded.

_____ fraction _____ decimal _____ percent

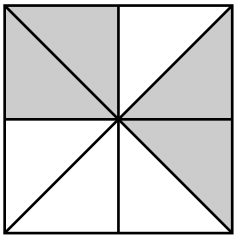

Tell what part of the square is shaded.

_____ fraction _____ decimal _____ percent

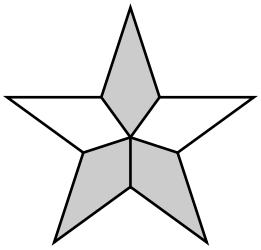

Tell what part of the star is shaded.

_____ fraction _____ decimal _____ percent

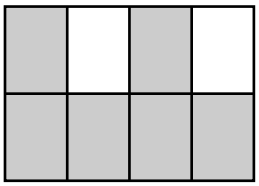

Tell what part of the rectangle is shaded.

_____ fraction _____ decimal _____ percent

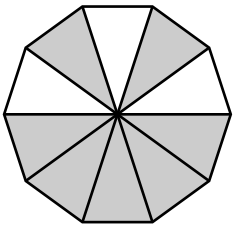

Tell what part of the polygon is shaded.

_____ fraction _____ decimal _____ percent

ANSWER KEY

Fractions, Decimals, and Percents

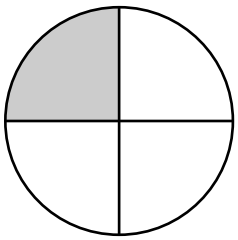

Tell what part of the circle is shaded.

fraction	decimal	percent
$\frac{1}{4}$	.25	25%

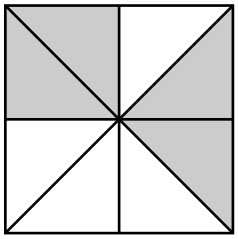

Tell what part of the square is shaded.

fraction	decimal	percent
$\frac{4}{8}$	.5	50%

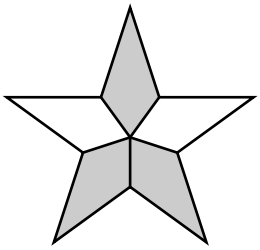

Tell what part of the star is shaded.

fraction	decimal	percent
$\frac{3}{5}$	.6	60%

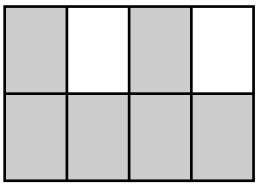

Tell what part of the rectangle is shaded.

fraction	decimal	percent
$\frac{6}{8}$	.75	75%

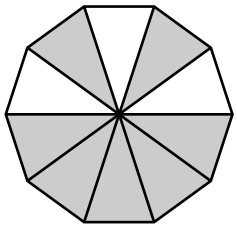

Tell what part of the polygon is shaded.

fraction	decimal	percent
$\frac{7}{10}$	.7	70%