Name: _____

# Snowman Number Bonds

Addition and Subtraction

**Use addition and subtraction to fill in the missing number of each snowman number bond.**

**a.**

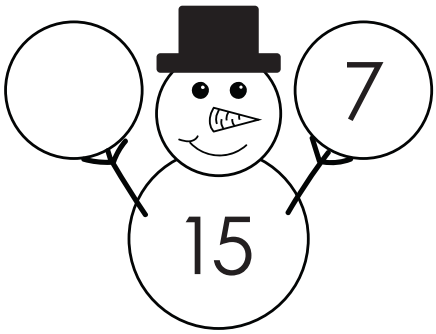


**b.**

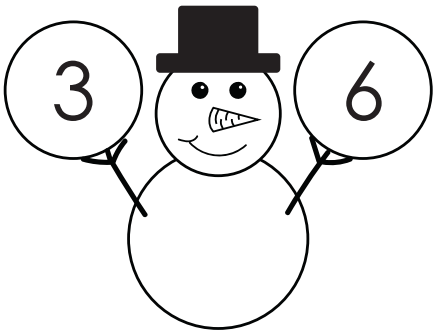


**c.**

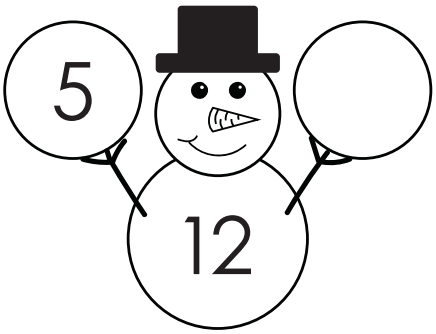


**d.**

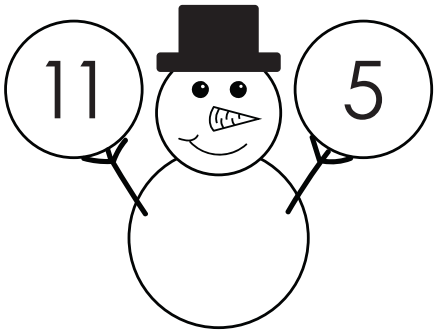


**e.**

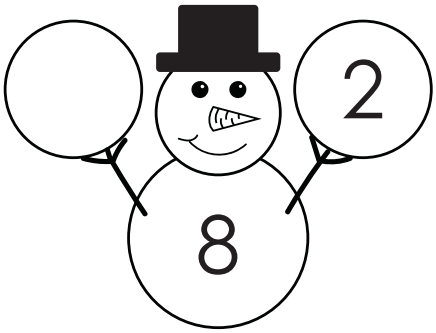


**f.**

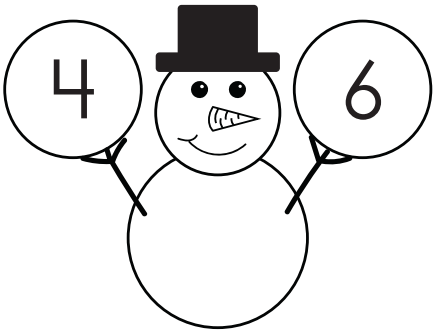


**g.**

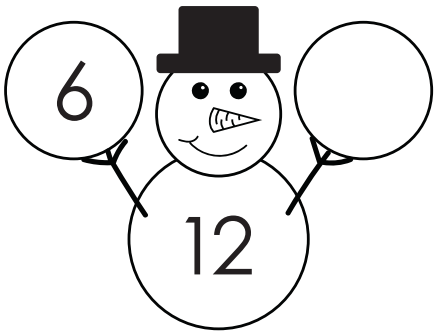


**h.**

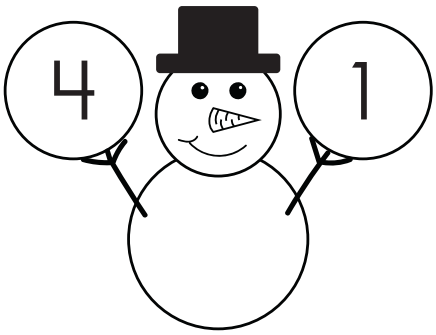


**i.**

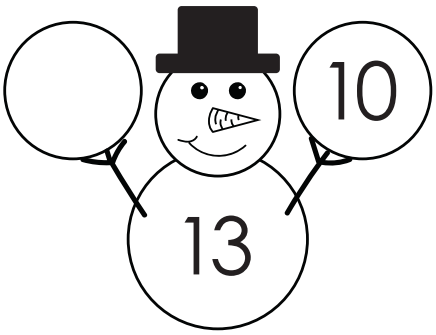


**j.**

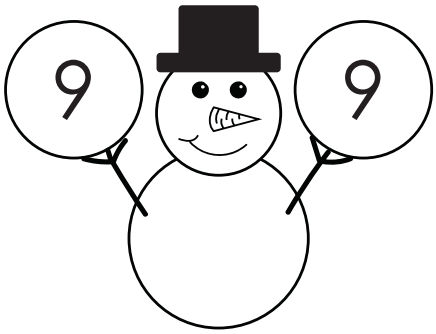


**k.**

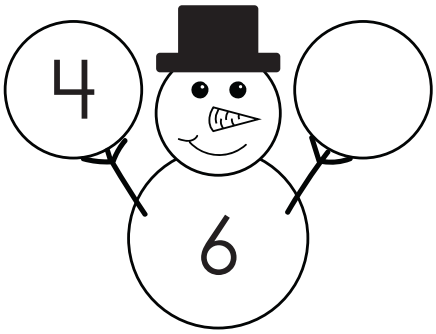


**l.**

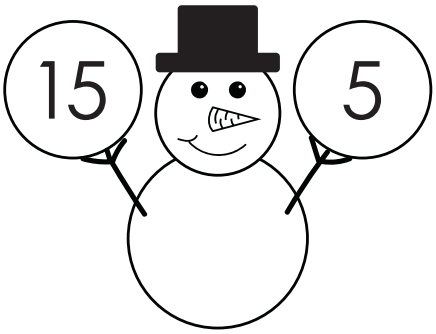

ANSWER KEY

# Snowman Number Bonds

Addition and Subtraction

**Use addition and subtraction to fill in the missing number of each snowman number bond.**

**a.**

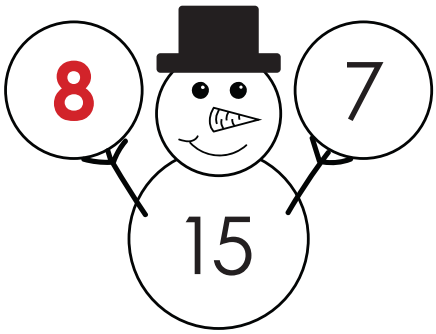


**b.**

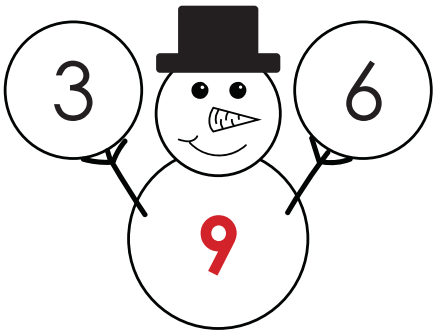


**c.**

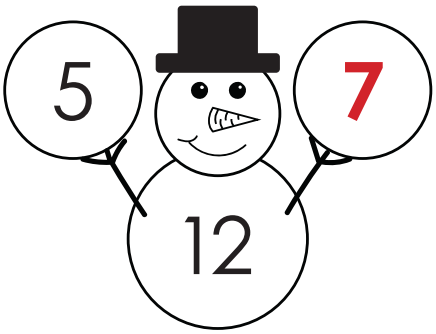


**d.**

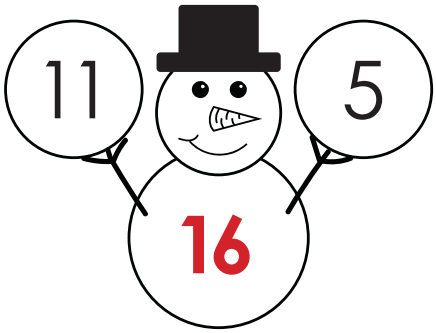


**e.**

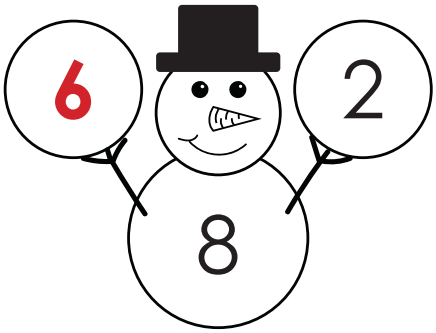


**f.**

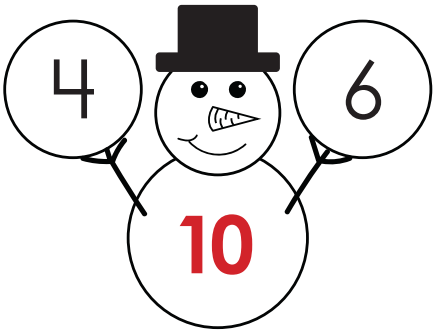


**g.**

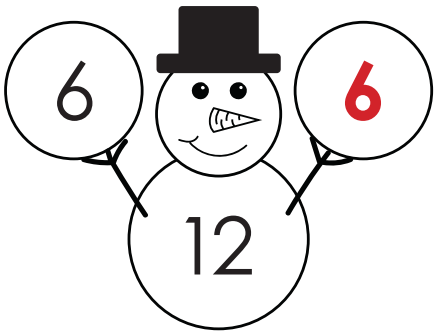


**h.**

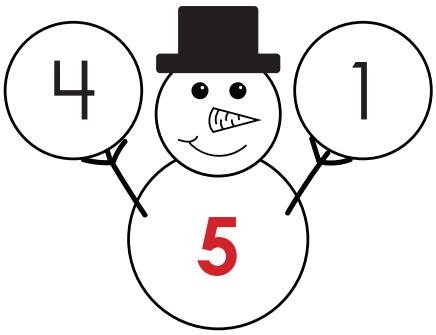


**i.**

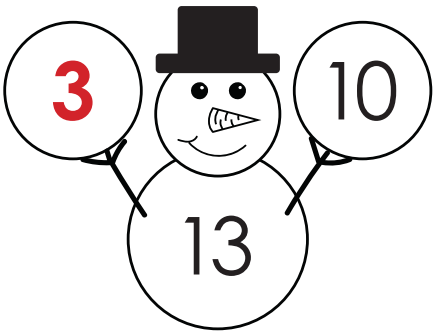


**j.**

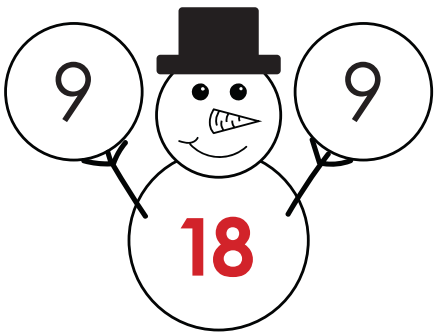


**k.**

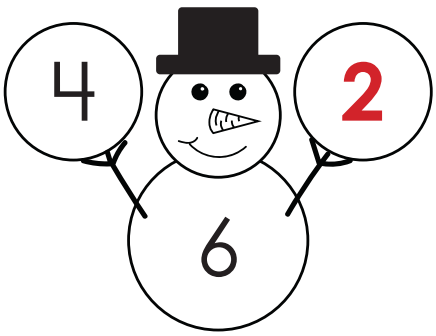


**l.**

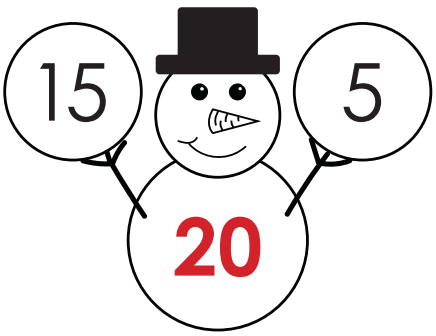


KH