Number Detective

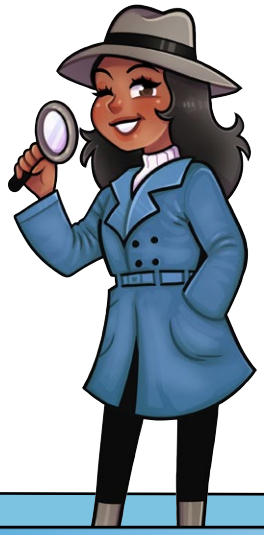

Monday's Clue

I see a pie that was cut into four pieces. Three quarters of the pie was eaten. What fraction is left?

Number Detective

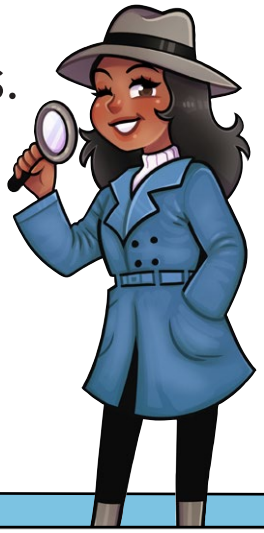

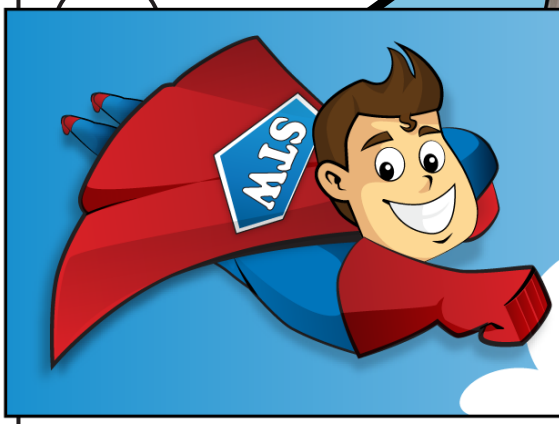

Tuesday's Clue

I see a cake cut into eight pieces. Six pieces were eaten. What fraction is left?

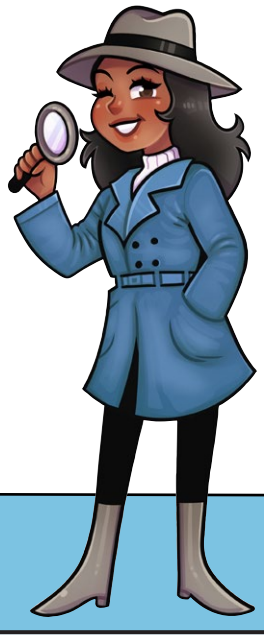

Preview

Please log in to download the printable version of this worksheet.

I see a pizza that was cut into a half dozen slices. Three were eaten. What fraction is left?

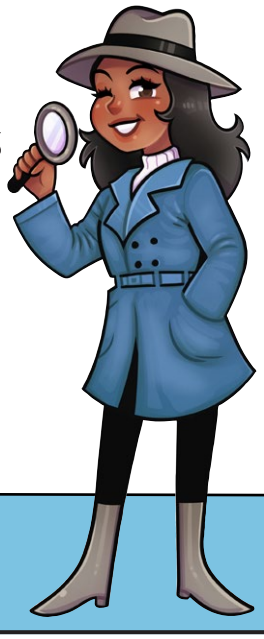

D-10

I see a giant chocolate chip cookie that was cut into two pieces. Both parts were eaten. What fraction is left?

D-10

Number Detective

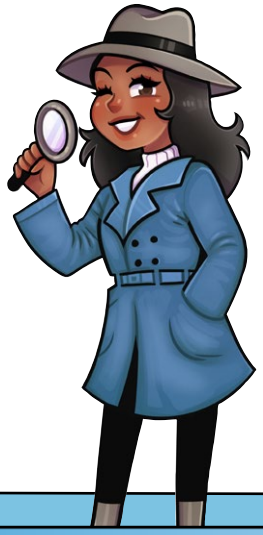

Friday's Clue

Add all of your fraction answers to find the secret number.

Number Detective

Answer

The secret number is...

1

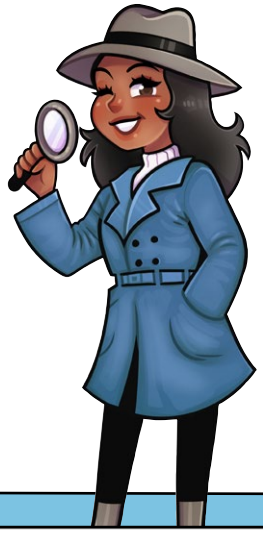

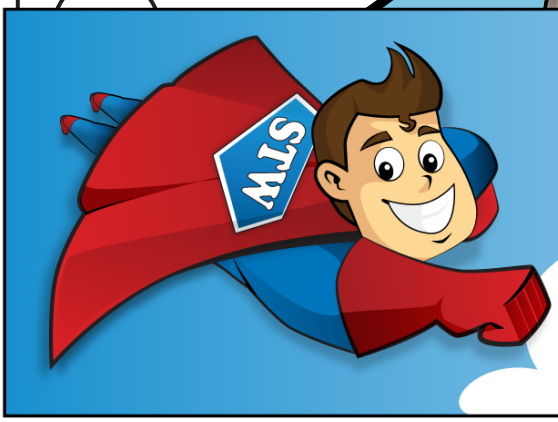

Preview

Please log in to download the printable version of this worksheet.

Number Detective

Name: _____

Date: _____

Answer: _____

Number Detective

Name: _____

Date: _____

Answer: _____

Number Detective

Name: _____

Number Detective

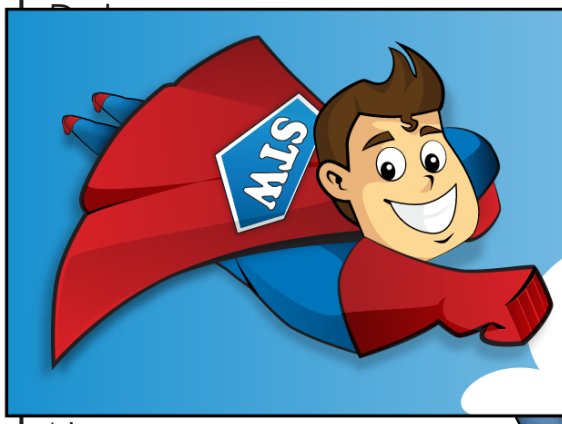

Name: _____

Preview

Please log in to download the printable version of this worksheet.

Name: _____

Date: _____

Answer: _____

Name: _____

Date: _____

Answer: _____

Number Detective

Name: _____

Date: _____

Answer: _____

Number Detective

Name: _____

Date: _____

Answer: _____

Number Detective

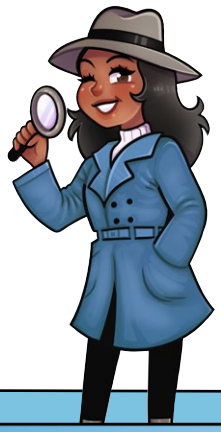

Answer

Name: _____

Monday's Guess: _____

Tuesday's Guess: _____

Wednesday's Guess: _____

Thursday's Guess: _____

Friday's Guess: _____

Number Detective

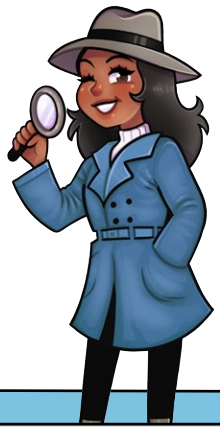

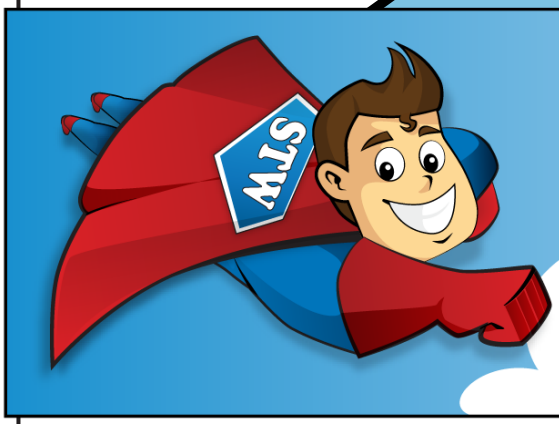

Answer

Name: _____

Monday's Guess: _____

Tuesday's Guess: _____

Wednesday's Guess: _____

Thursday's Guess: _____

Friday's Guess: _____

Preview

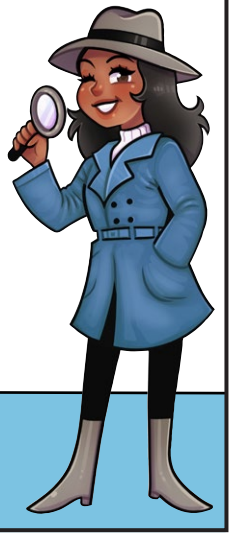

Please log in to download the printable version of this worksheet.

Name: _____

Monday's Guess: _____

Tuesday's Guess: _____

Wednesday's Guess: _____

Thursday's Guess: _____

Friday's Guess: _____

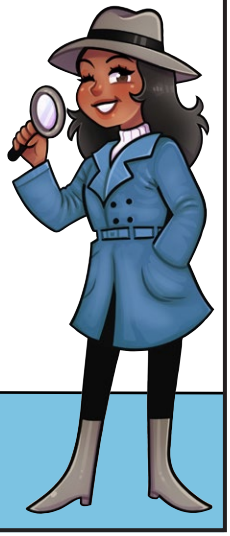

Name: _____

Monday's Guess: _____

Tuesday's Guess: _____

Wednesday's Guess: _____

Thursday's Guess: _____

Friday's Guess: _____