Name: _____

St. Patrick's Day Multiplication Arrays

Write the multiplication fact shown by each array.

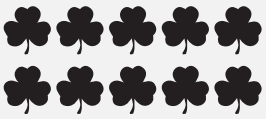

example

2 X 5 = 10

a.

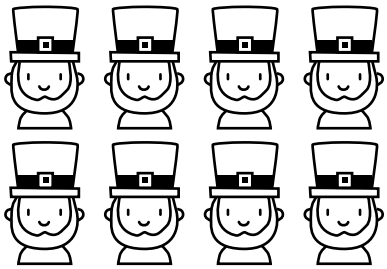

_____

b.

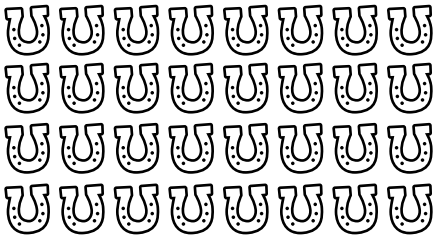

_____

c.

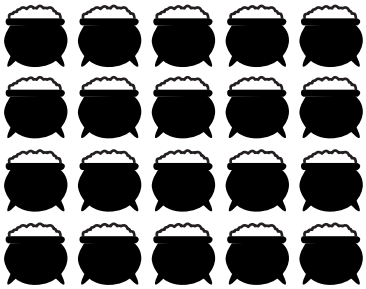

_____

d.

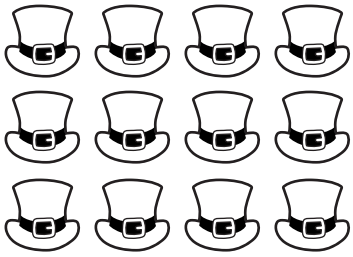

_____

e.

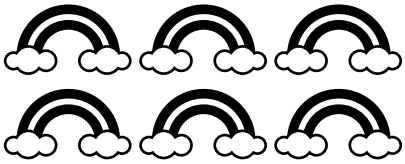

_____

f.

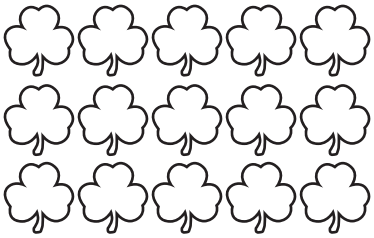

_____

g.

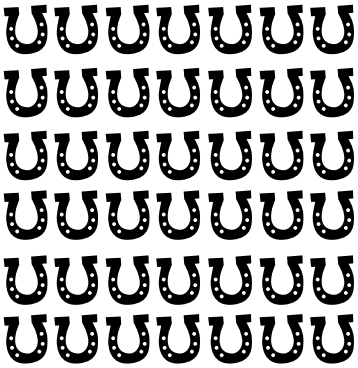

_____

h.

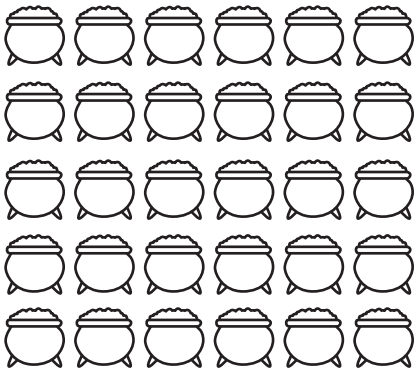

_____

i.

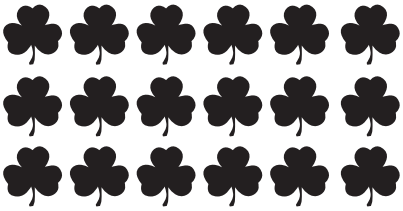

_____

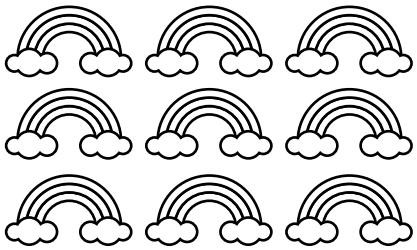

j.

_____

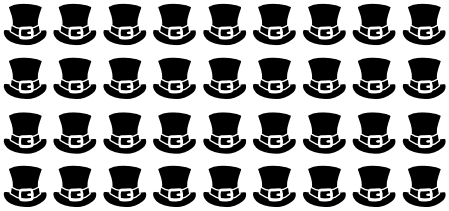

k.

_____

ANSWER KEY

St. Patrick's Day Multiplication Arrays

Write the multiplication fact shown by each array.

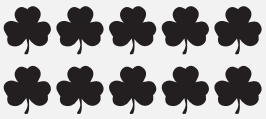

example

2 X 5 = 10

a.

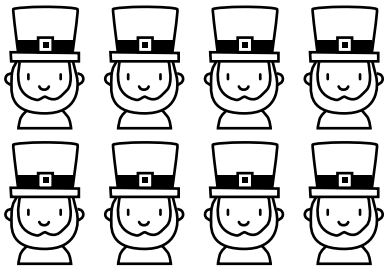

2 X 4 = 8

b.

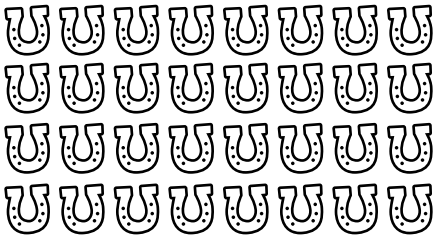

4 X 8 = 32

c.

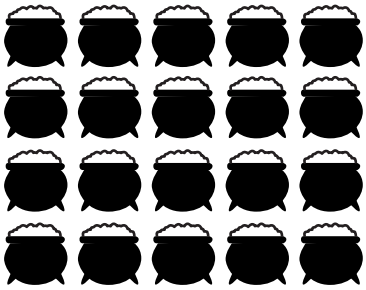

4 X 5 = 20

d.

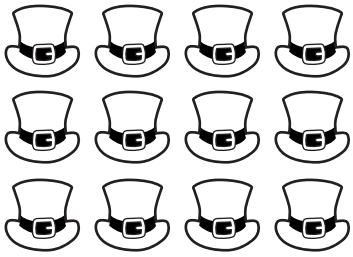

3 X 4 = 12

e.

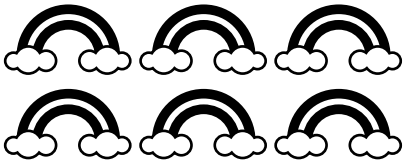

2 X 3 = 6

f.

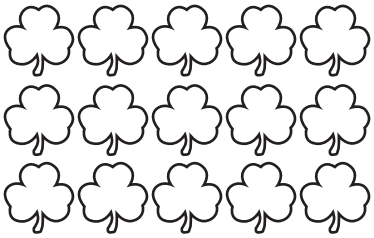

3 X 5 = 15

g.

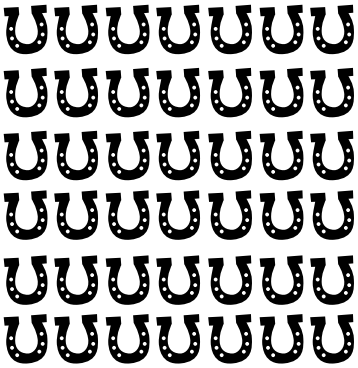

6 X 7 = 42

h.

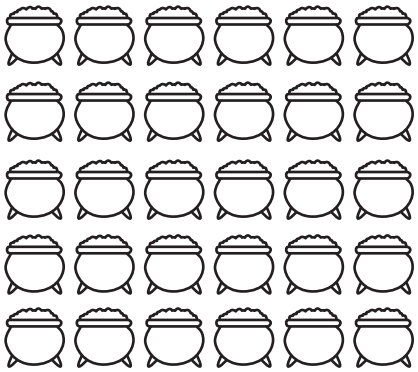

5 X 6 = 30

i.

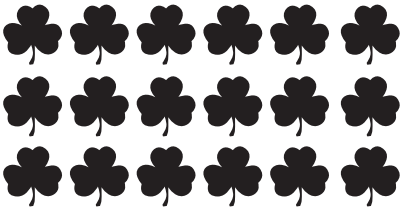

3 X 6 = 18

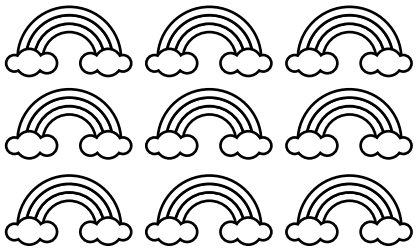

j.

3 X 3 = 9

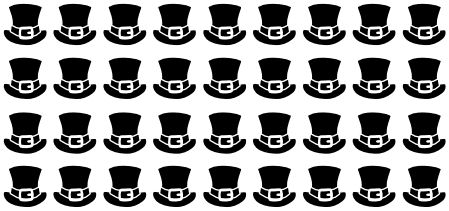

k.

4 X 9 = 36