Name: _____

Multiplying Positive and Negative Integers

Integer Multiplication

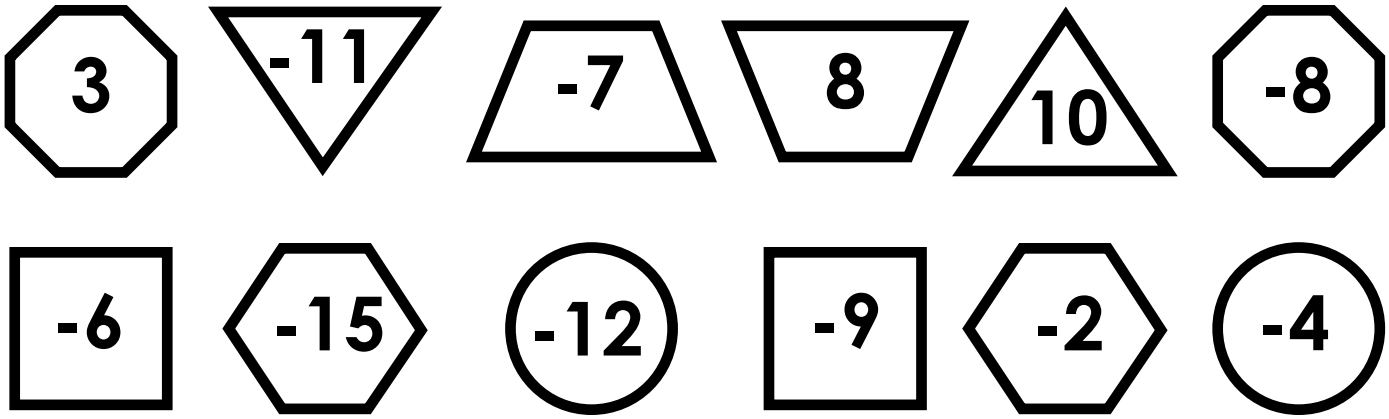

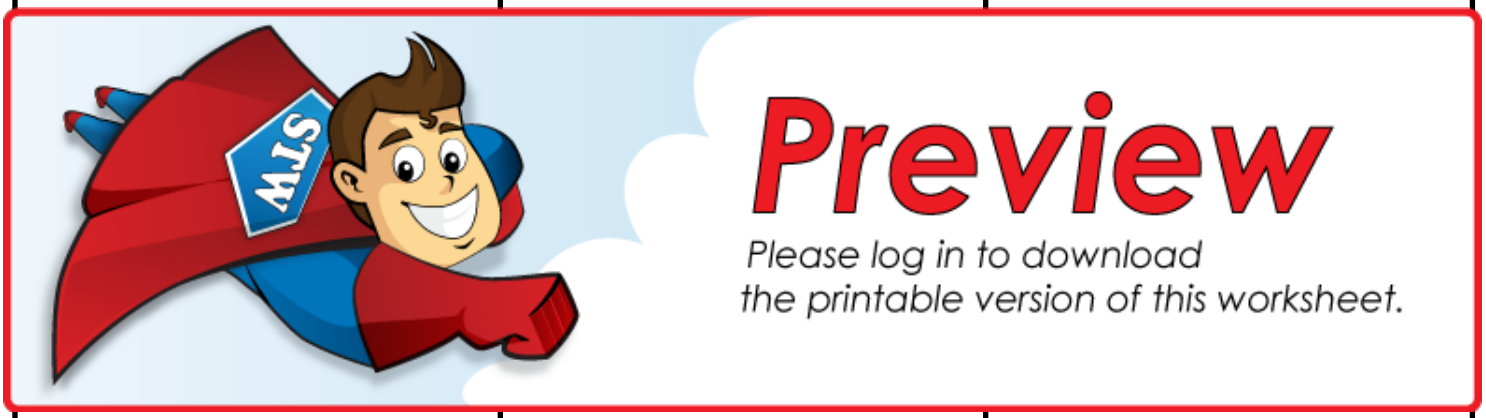

Find the product of the integers in the octagons.	Find the product of the integers in the hexagons.	Find the product of the integers in the triangles.
Find the product of the integers in the squares.	Find the product of the integers in the circles.	Find the product of the integers in the trapezoids.

ANSWER KEY

Multiplying Positive and Negative Integers

Integer Multiplication

3 | -11 | -7 | 8 | 10 | -8

-6 | -15 | -12 | -9 | -2 | -4

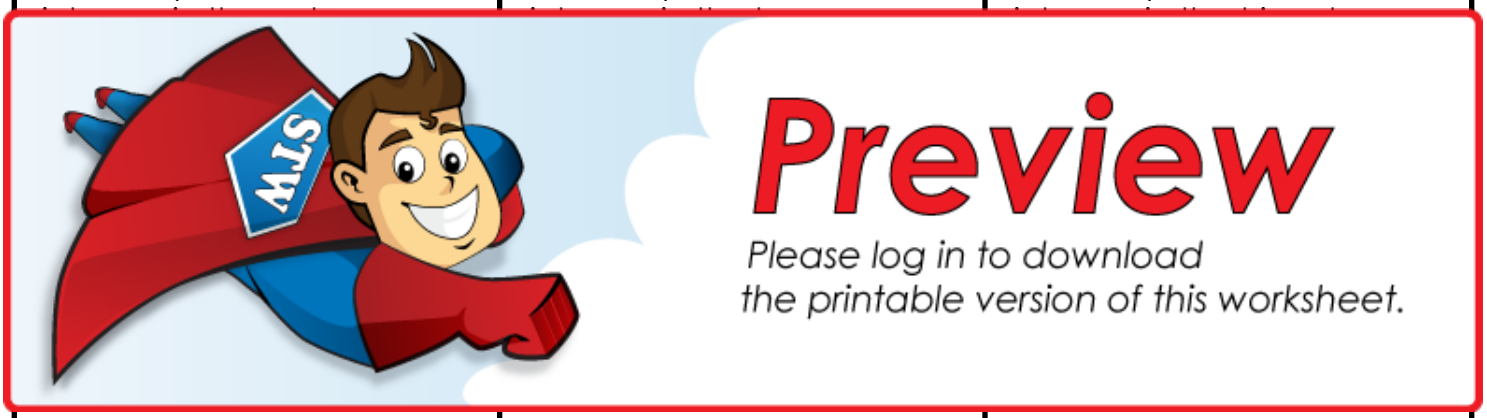

Find the product of the	Find the product of the	Find the product of the
Find the product of the integers in the squares. -9 × (-6) = 54	Find the product of the integers in the circles. -12 × (-4) = 48	Find the product of the integers in the trapezoids. -7 × 8 = -56