Name: _____

Polygons

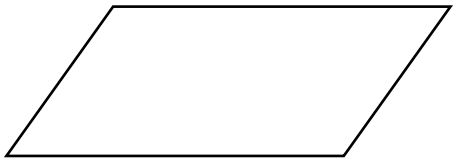

polygon name: **parallelogram**
number of sides: **4**
pairs of parallel sides: **2**
number of right angles: **0**

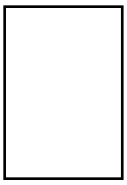

Fill in the blanks for each polygon.

polygon name: _____
number of sides: _____
pairs of parallel sides: _____
number of right angles: _____

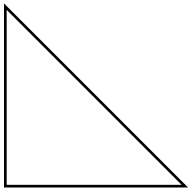

polygon name: _____
number of sides: _____
pairs of parallel sides: _____
number of right angles: _____

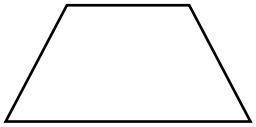

polygon name: _____
number of sides: _____
pairs of parallel sides: _____
number of right angles: _____

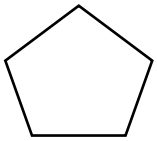

polygon name: _____
number of sides: _____
pairs of parallel sides: _____
number of right angles: _____

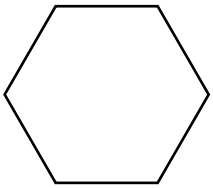

polygon name: _____
number of sides: _____
pairs of parallel sides: _____
number of right angles: _____

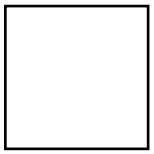

polygon name: _____
number of sides: _____
pairs of parallel sides: _____
number of right angles: _____

ANSWER KEY

Polygons

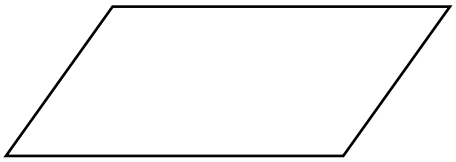

polygon name: **parallelogram**
number of sides: **4**
pairs of parallel sides: **2**
number of right angles: **0**

Fill in the blanks for each polygon.

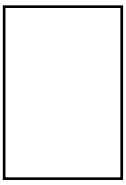

polygon name: **rectangle**
number of sides: **4**
pairs of parallel sides: **2**
number of right angles: **4**

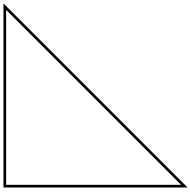

polygon name: **right triangle**
number of sides: **3**
pairs of parallel sides: **0**
number of right angles: **1**

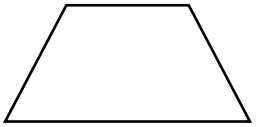

polygon name: **trapezoid**
number of sides: **4**
pairs of parallel sides: **1**
number of right angles: **0**

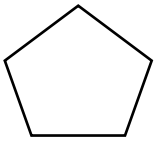

polygon name: **pentagon**
number of sides: **5**
pairs of parallel sides: **0**
number of right angles: **0**

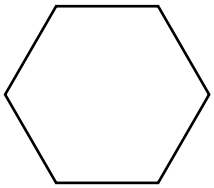

polygon name: **hexagon**
number of sides: **6**
pairs of parallel sides: **3**
number of right angles: **0**

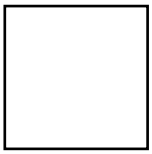

polygon name: **square**
number of sides: **4**
pairs of parallel sides: **2**
number of right angles: **4**