Name: _____

Line of Symmetry

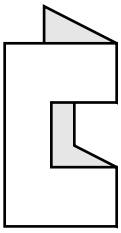

This shape has been folded on a line of symmetry.

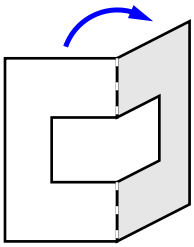

Unfold it along the line of symmetry to find the shape.

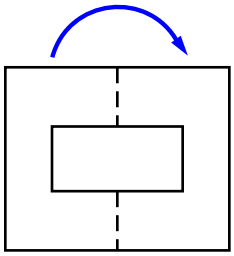

Unfolded, the shape is a rectangle. The folded line of symmetry is marked by a dashed line.

The pictures on the left have been folded on a line of symmetry. Circle the shape you would see when each paper is unfolded.

1.

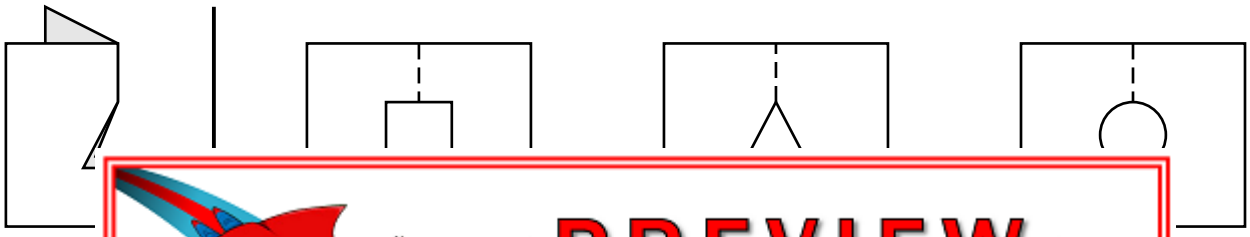

2.

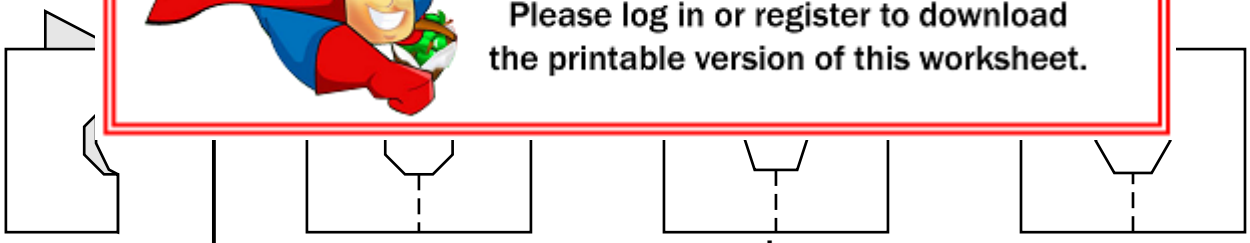

a b c

3.

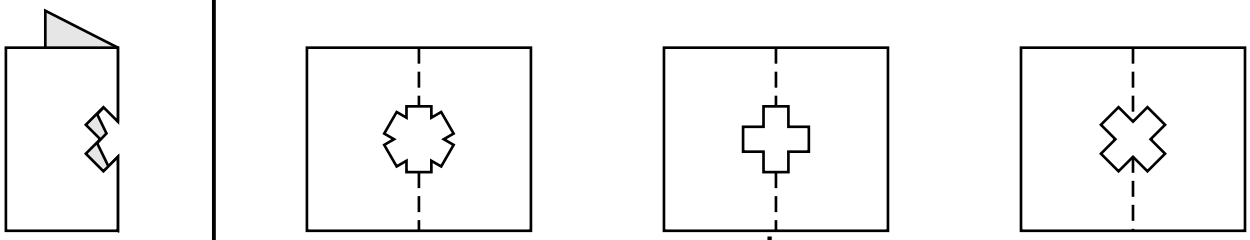

a b c

4.

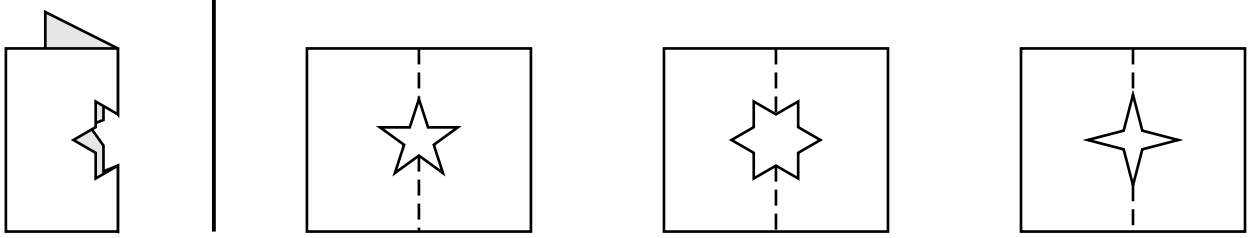

a b c

PREVIEW

Please log in or register to download the printable version of this worksheet.

ANSWER KEY

Line of Symmetry

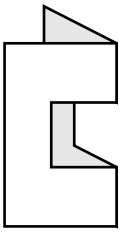

This shape has been folded on a line of symmetry.

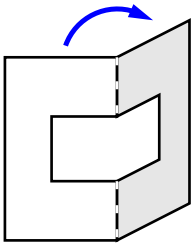

Unfold it along the line of symmetry to find the shape.

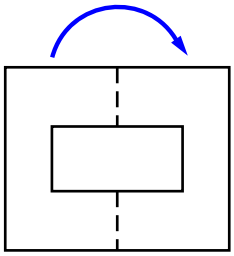

Unfolded, the shape is a rectangle. The folded line of symmetry is marked by a dashed line.

The pictures on the left have been folded on a line of symmetry. Circle the shape you would see when each paper is unfolded.

1.

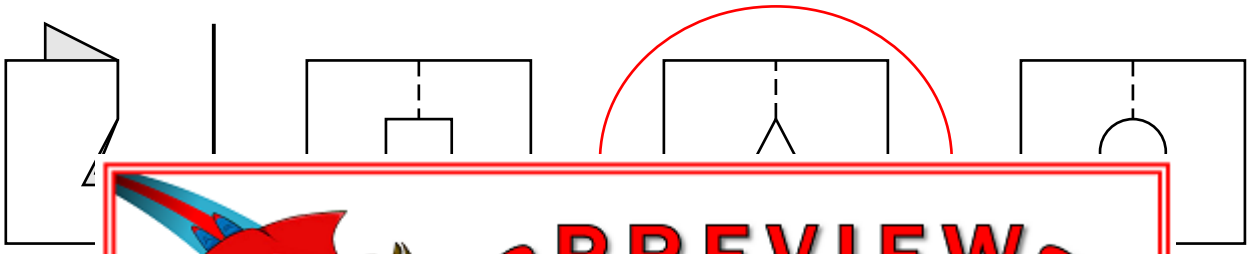

2.

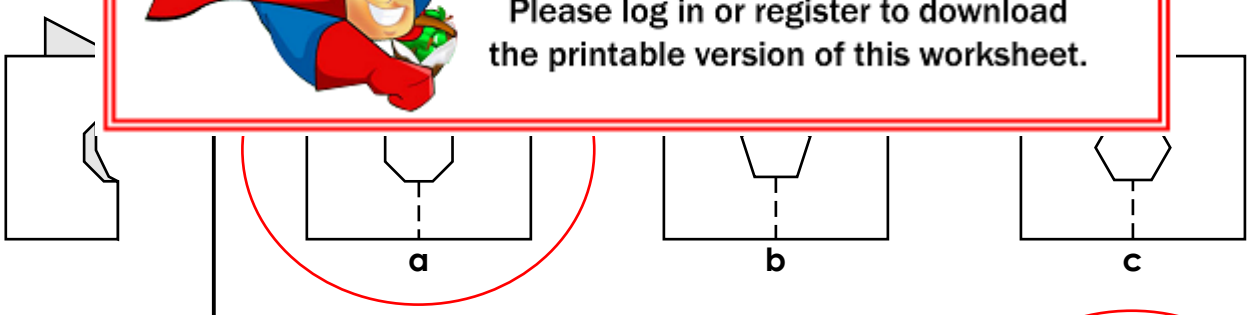

a b c

3.

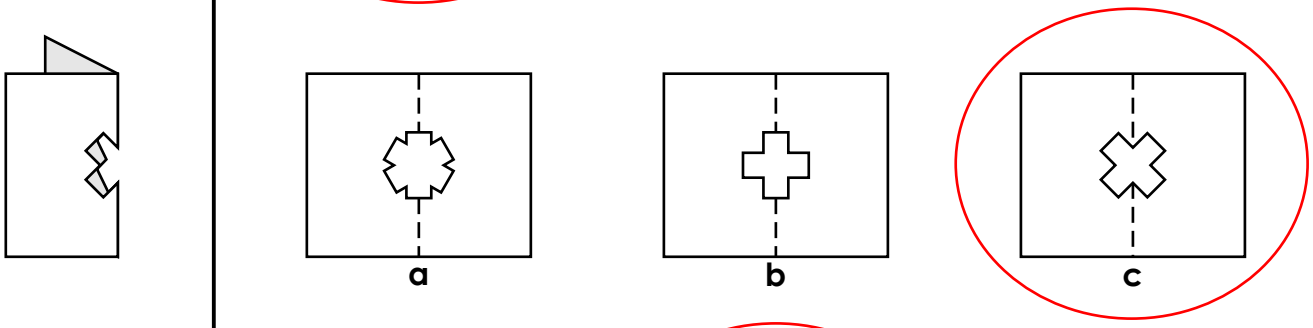

a b c

4.

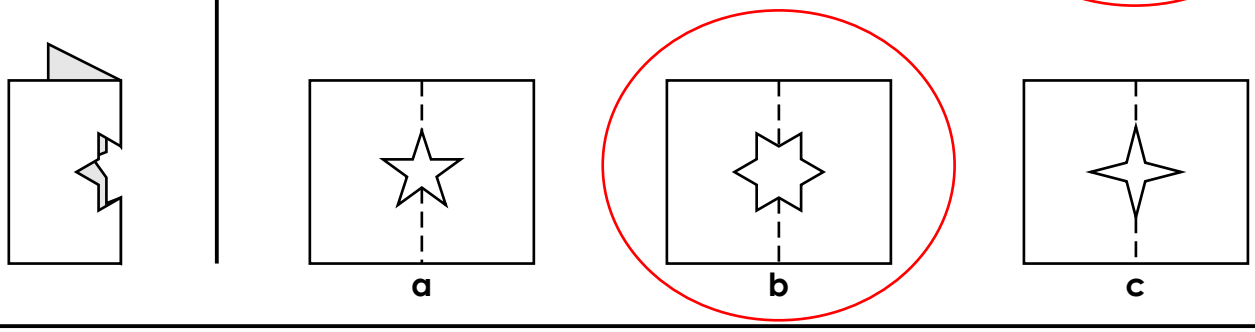

a b c

PREVIEW
Please log in or register to download the printable version of this worksheet.