Name: _____

Mixed Numbers

Write a mixed number to show what part of each illustration is shaded.

a. 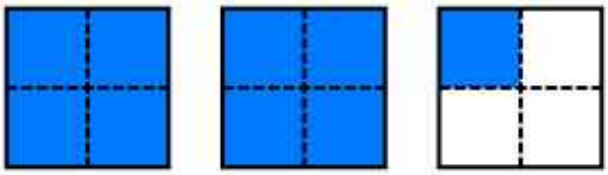 _____

b. 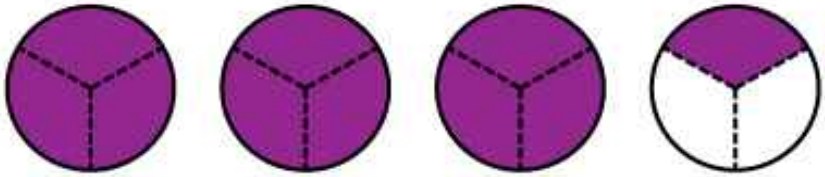 _____

c. 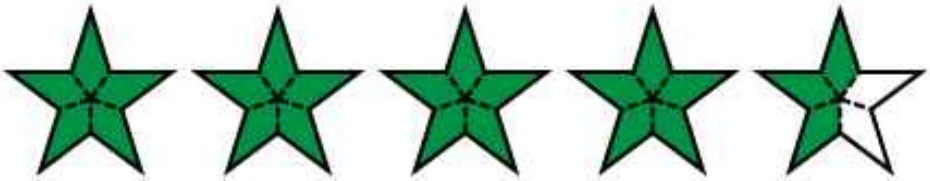 _____

d. 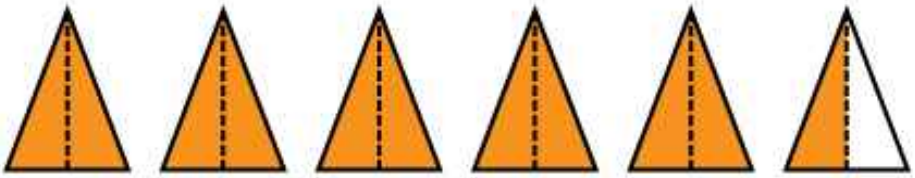 _____

e. 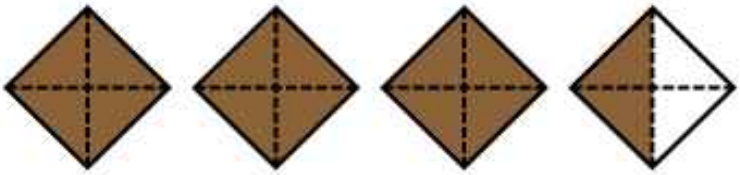 _____

f. 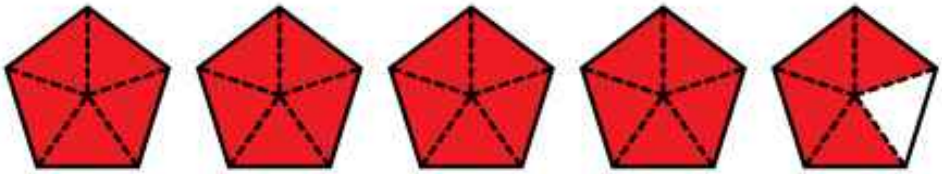 _____

ANSWER KEY

a. 2 1/4

b. 3 1/3

c. 4 3/5

d. 5 1/2

e. 3 1/2

f. 4 4/5