Name:_____

Fraction of a Group

Color the fraction listed for each group.

a.

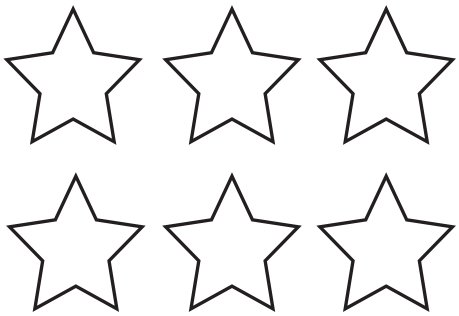

$\frac{5}{6}$

b.

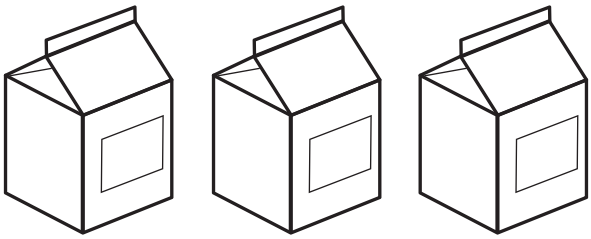

$\frac{1}{3}$

c.

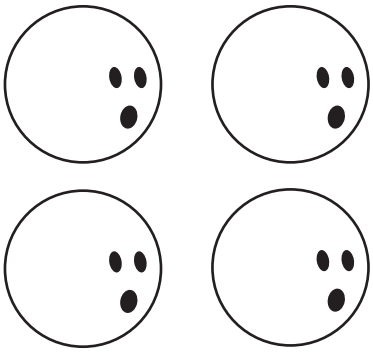

$\frac{2}{4}$

d.

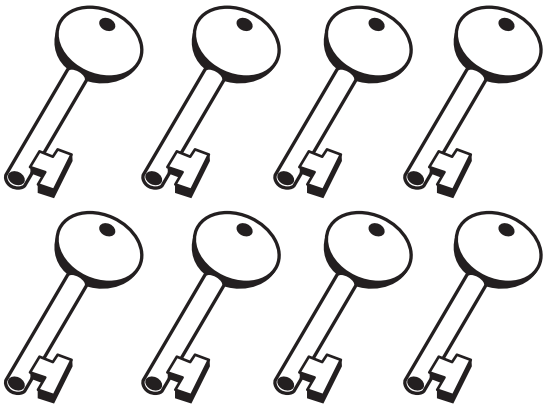

$\frac{5}{8}$

e.

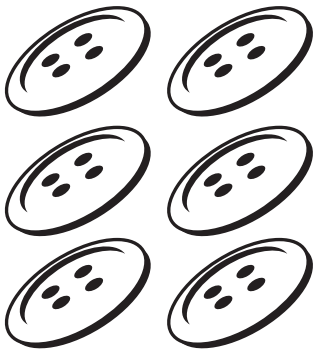

$\frac{1}{6}$

f.

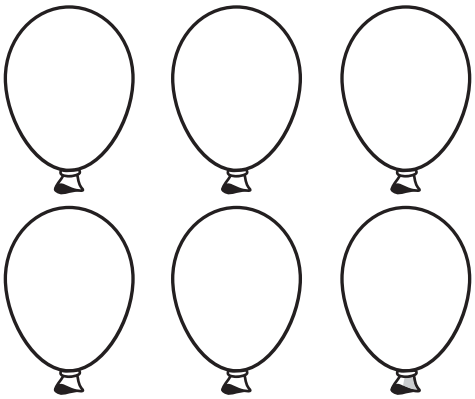

$\frac{4}{6}$

ANSWER KEY

Fraction of a Group

Color the fraction listed for each group.

a.

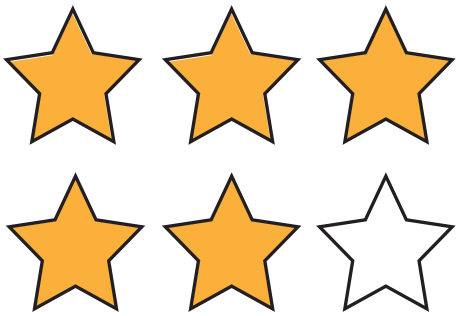

$\frac{5}{6}$

b.

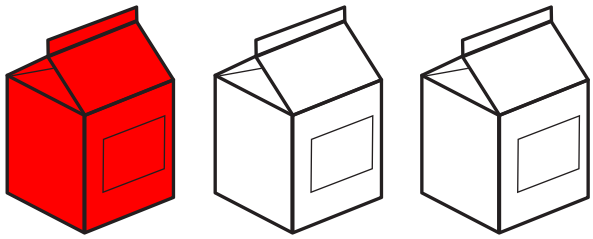

$\frac{1}{3}$

c.

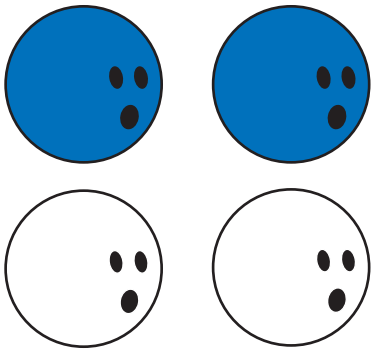

$\frac{2}{4}$

d.

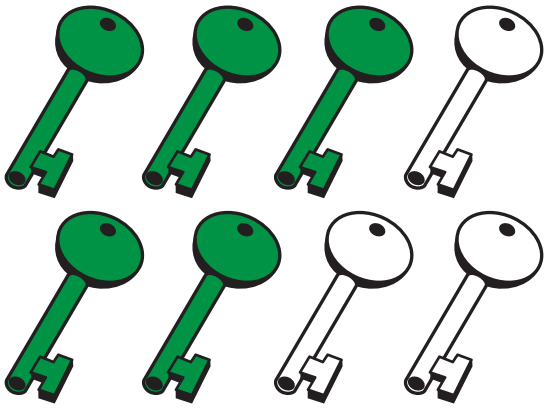

$\frac{5}{8}$

e.

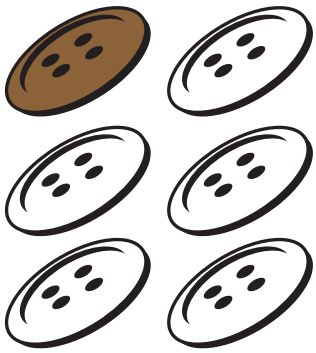

$\frac{1}{6}$

f.

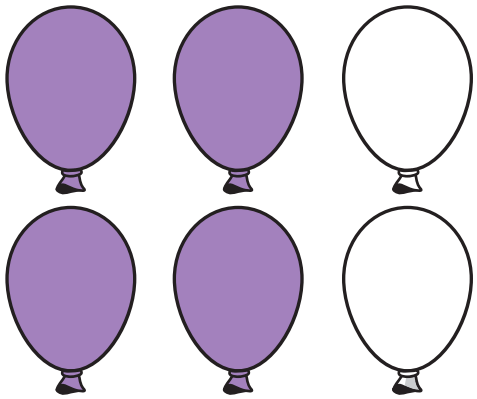

$\frac{4}{6}$