Name: _____

What's Wrong With These Circuits?

1.

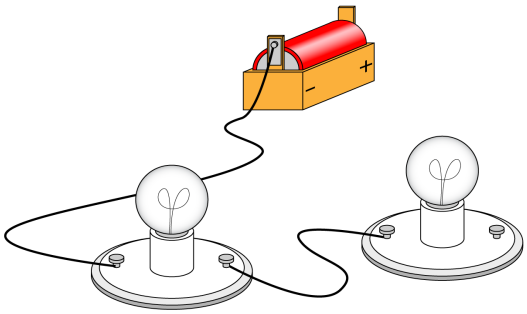

Explain why the light bulbs won't light in the circuit pictured on the right.

_____

_____

_____

_____

2.

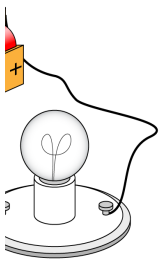

Explain why the light bulb isn't lighting up in the circuit pictured or

_____

_____

_____

_____

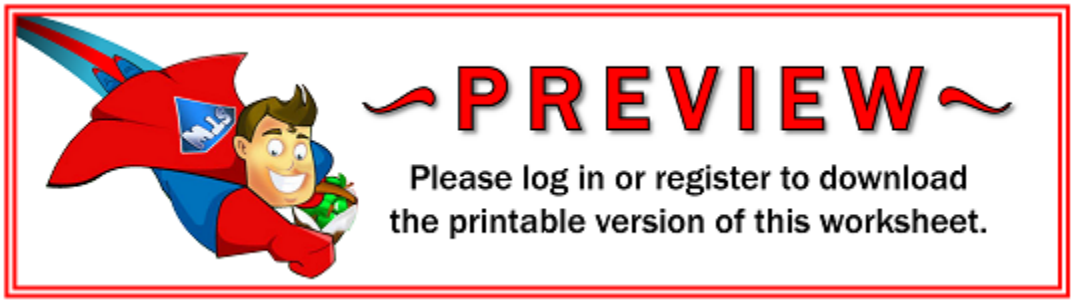

3.

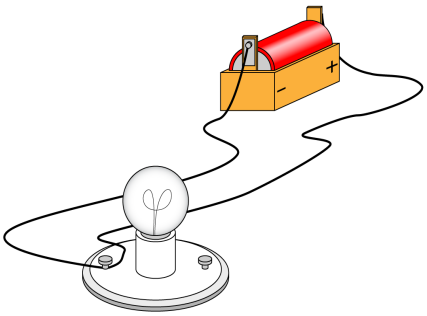

Explain why the light bulb isn't lighting up in the circuit pictured on the right.

_____

_____

_____

_____

ANSWER KEY

What's Wrong With These Circuits?

1.

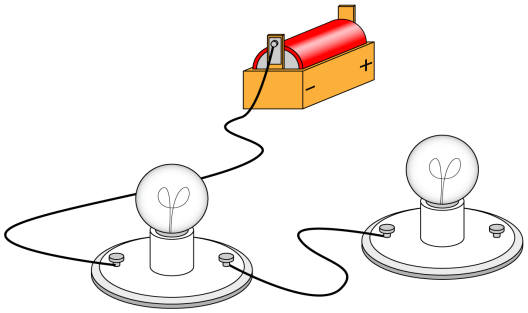

Explain why the light bulbs won't light in the circuit pictured on the right.

The circuit does not have a wire that returns to the current to the battery's positive terminal.

2.

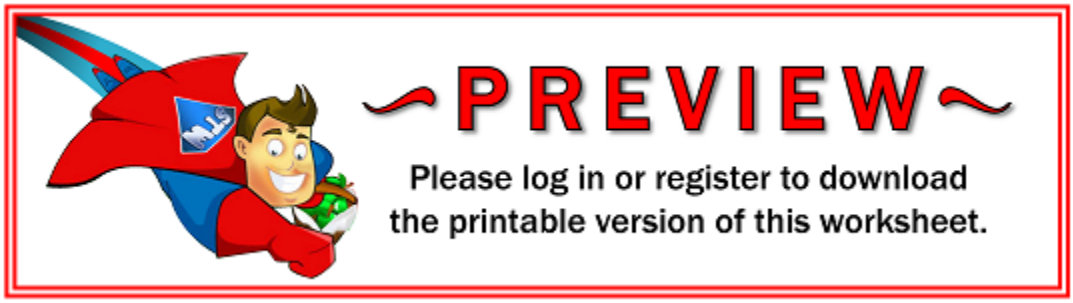

Explain why
pictured or

The swi
lower th

3.

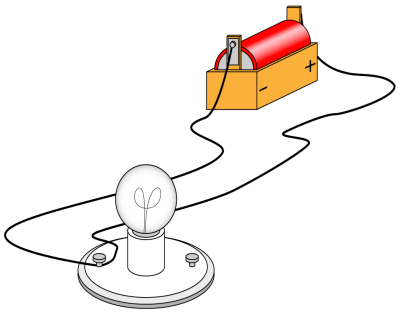

Explain why the light bulb isn't lighting up in the circuit pictured on the right.

The electricity isn't flowing through the bulb and socket. One of the wires needs to be connected to the other terminal of the light socket.