Name: _____

Division

Find the answer to each division fact by breaking each set of objects into equal groups.

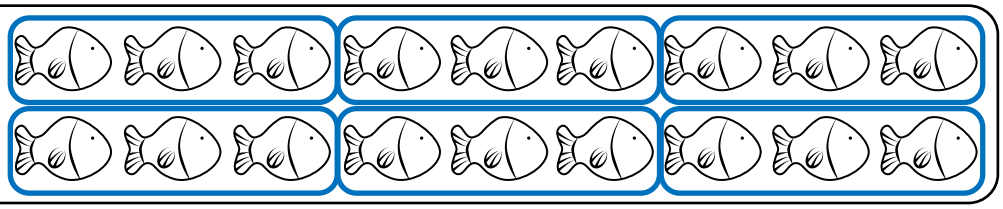

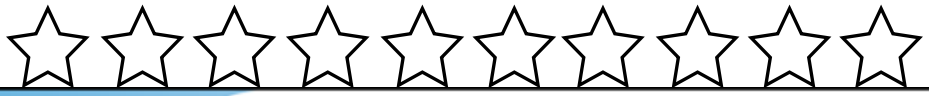

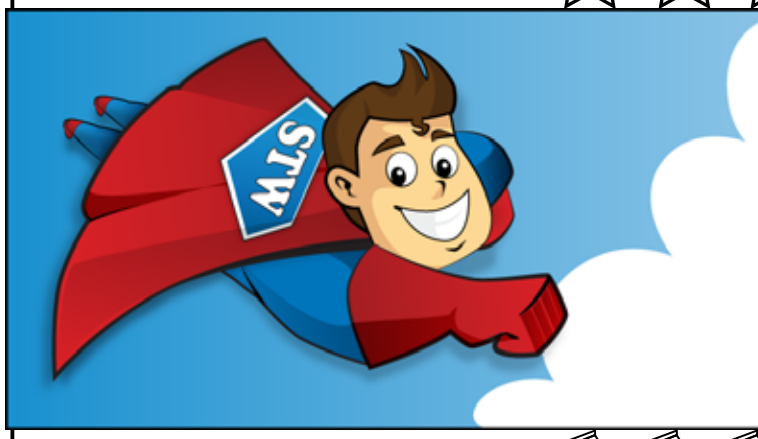

example

18 ÷ 3 = 6

Preview

Please log in to download the printable version of this worksheet.

c.

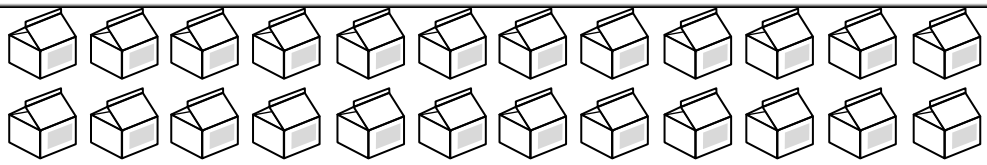

24 ÷ 8 = ____

d.

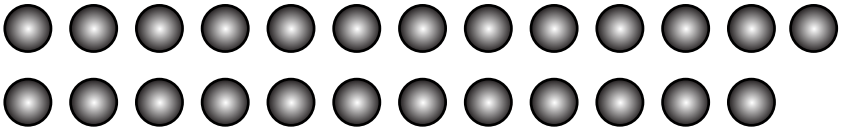

25 ÷ 5 = ____

e.

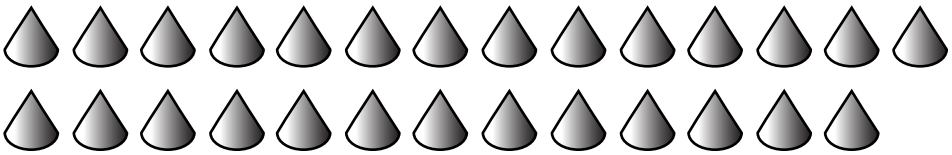

27 ÷ 9 = ____

ANSWER KEY

Division

Find the answer to each division fact by breaking each set of objects into equal groups.

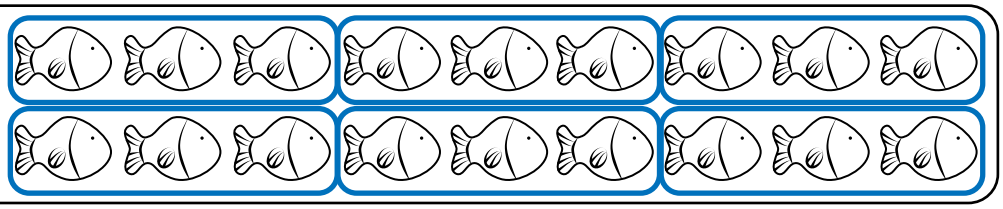

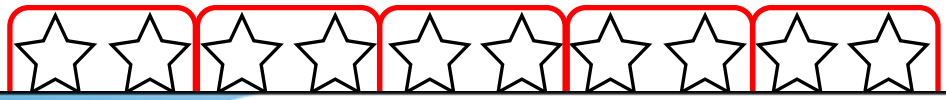

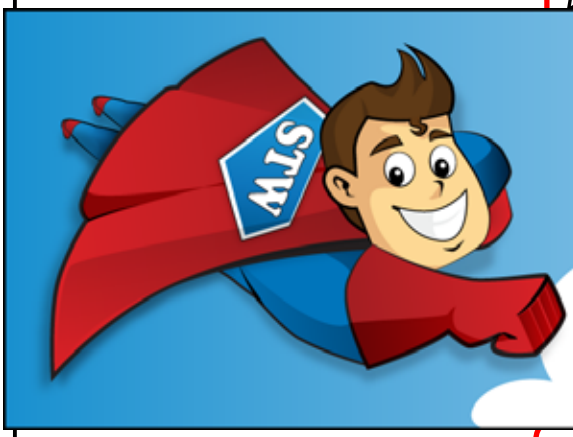

example

18 ÷ 3 = 6

Preview

Please log in to download the printable version of this worksheet.

c.

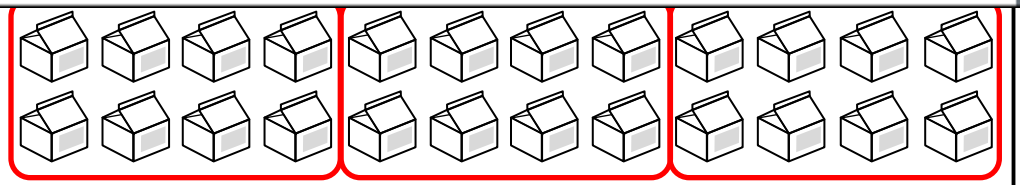

24 ÷ 8 = 3

d.

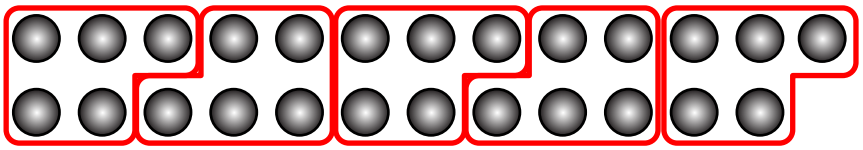

25 ÷ 5 = 5

e.

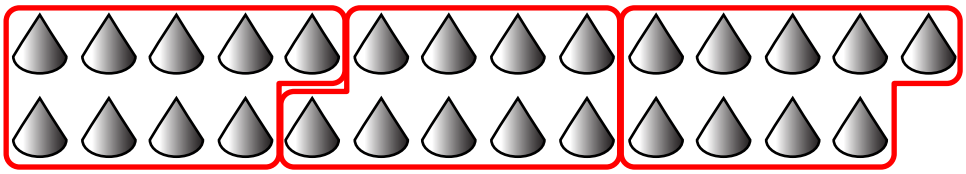

27 ÷ 9 = 3