Name: _____

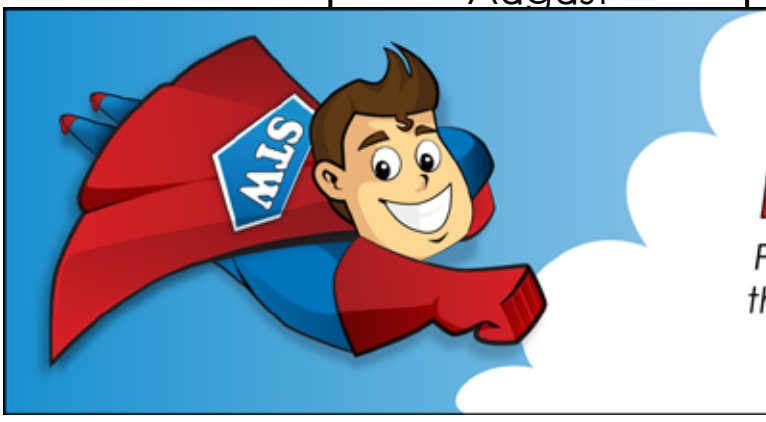

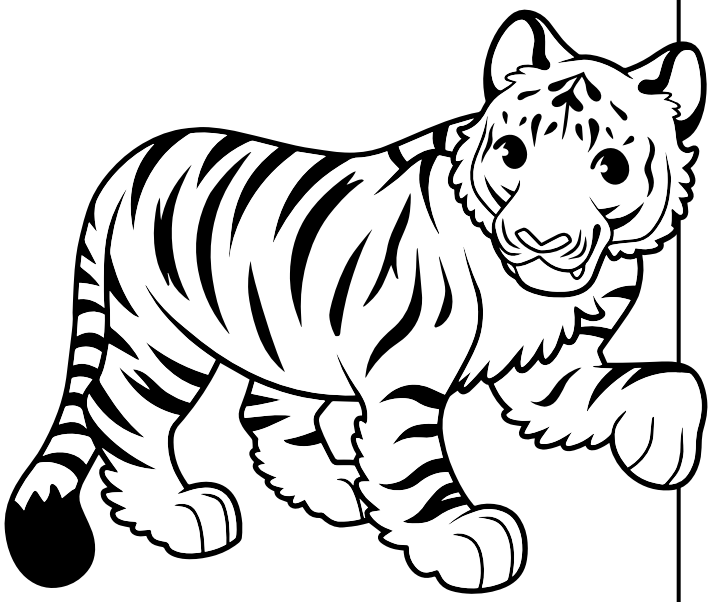

C-91 Data on a Table; Operations **Multi-Step**

Daily Word Problem

The chart below shows the number of tickets sold at a zoo.

Tickets Sold	
May	784
June	798
July	947
August	872

Preview

Please log in to download the printable version of this worksheet.

Show your work.

Name: _____

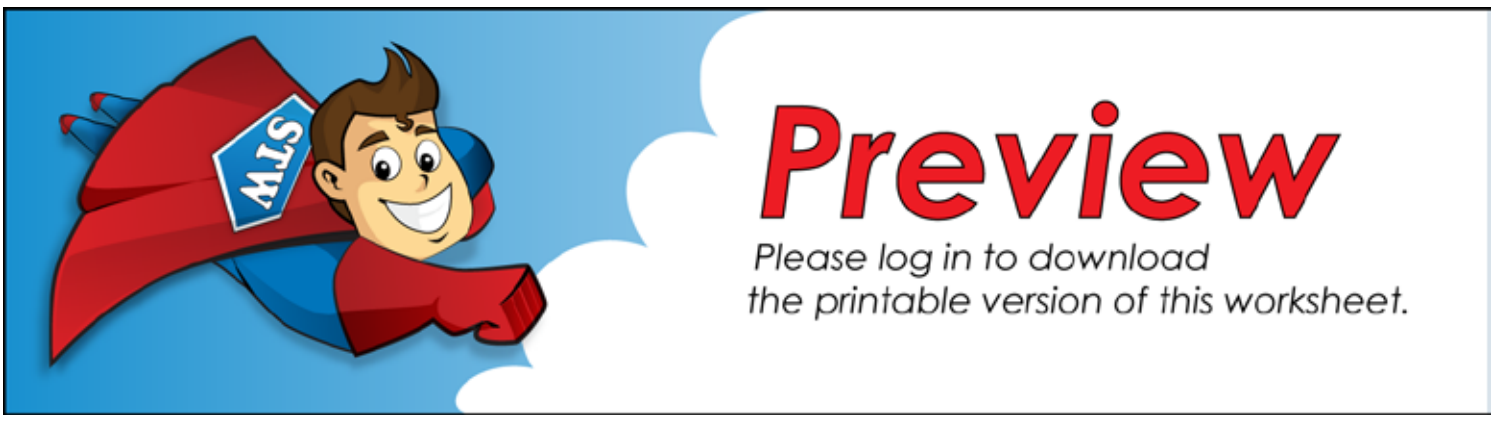

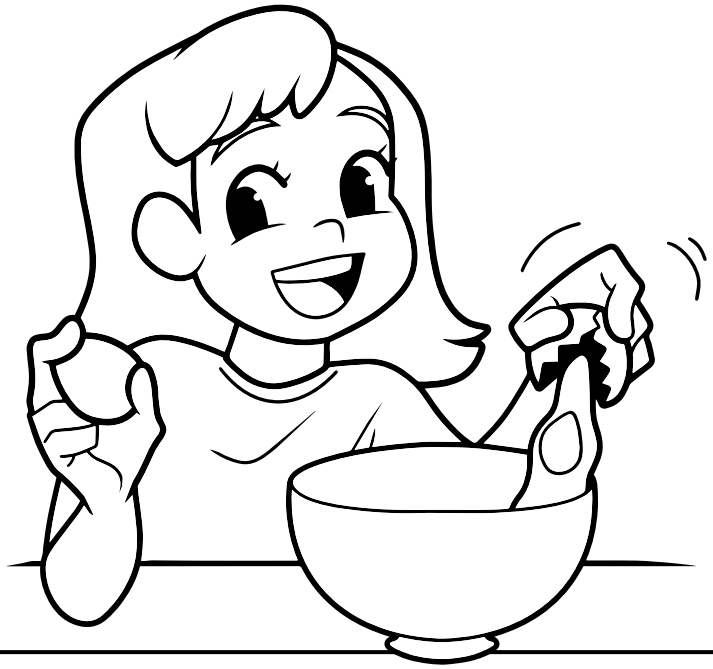

C-92 Fractions

Daily Word Problem

Mariana baked cupcakes for her sister's birthday party.
She had a carton of 12 eggs.
She used $\frac{1}{4}$ of the eggs.

How many eggs did she use? _____

How many eggs are left? _____

Name: _____

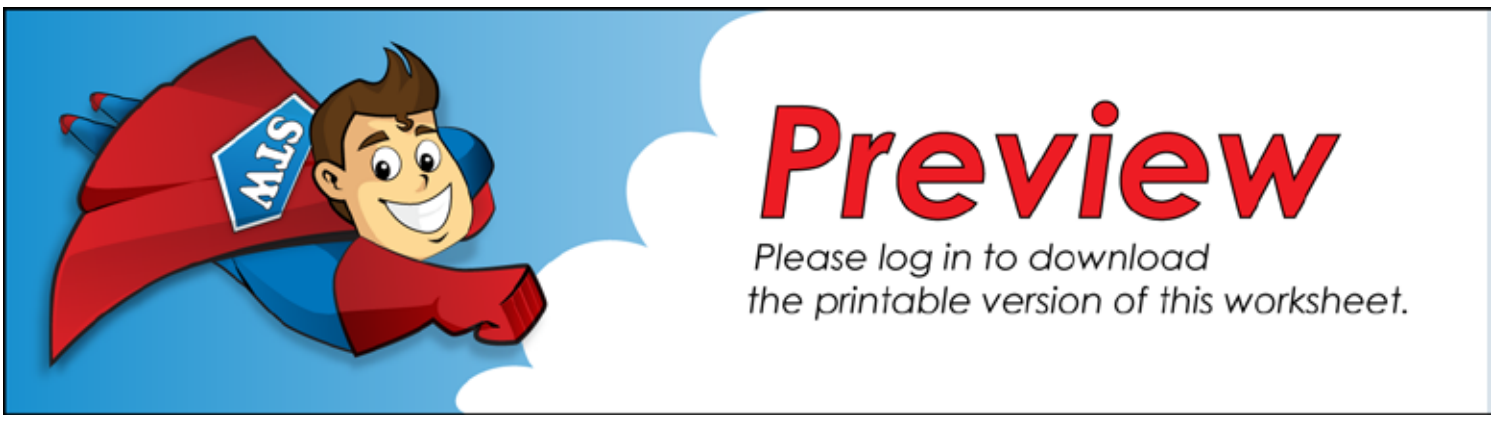

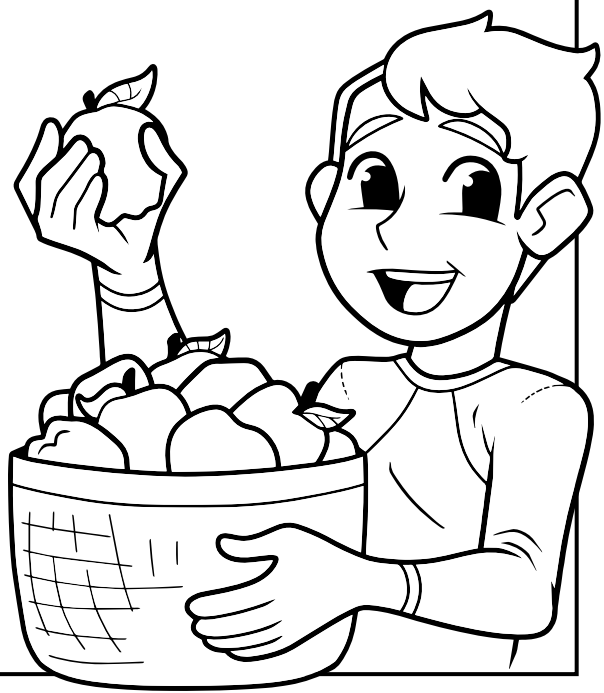

C-93 Operations Single-Step

Daily Word Problem

Nihal and Sonal went apple picking.

Nihal picked 4 times as many apples as Sonal picked.

If Nihal picked 24 apples, how many apples did Sonal pick?

Show your work.

answer: _____

Name: _____

C-94 Operations Multi-Step

Daily Word Problem

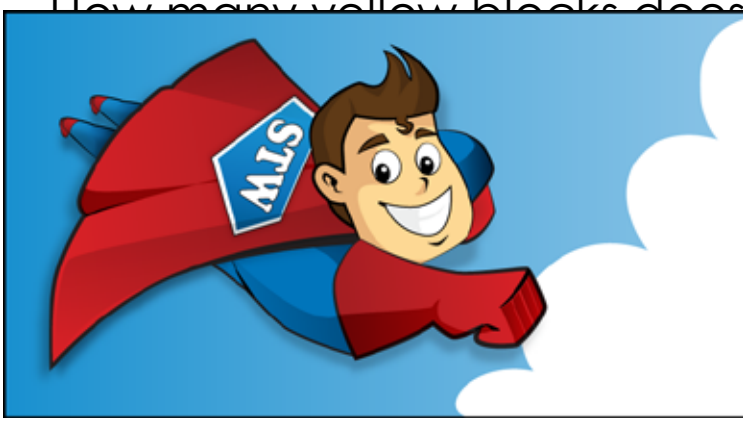

Zhen is building a tower out of blocks.
He has a total of 30 blocks.
9 blocks are blue.
The remaining blocks are one of three different colors (green, red, and yellow).
There is an equal number of green, red, and yellow blocks.
How many yellow blocks does Zhen have?

Preview

Please log in to download the printable version of this worksheet.

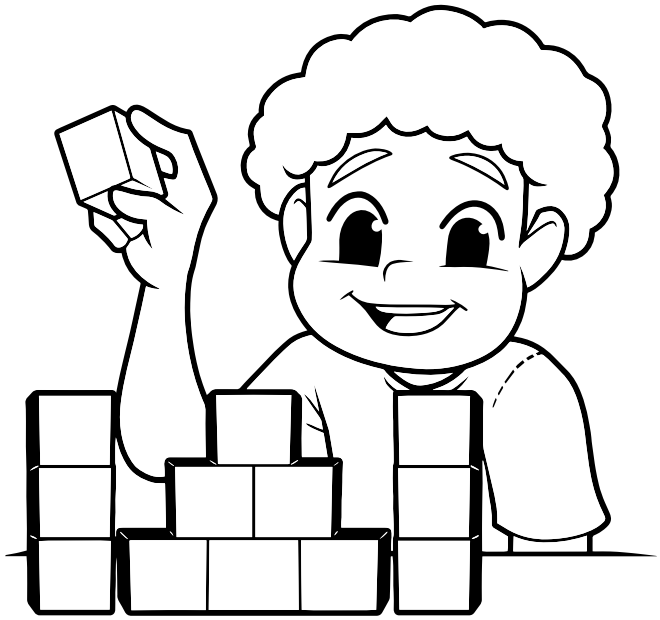

answer: _____

Name: _____

C-95 Operations Single-Step

Daily Word Problem

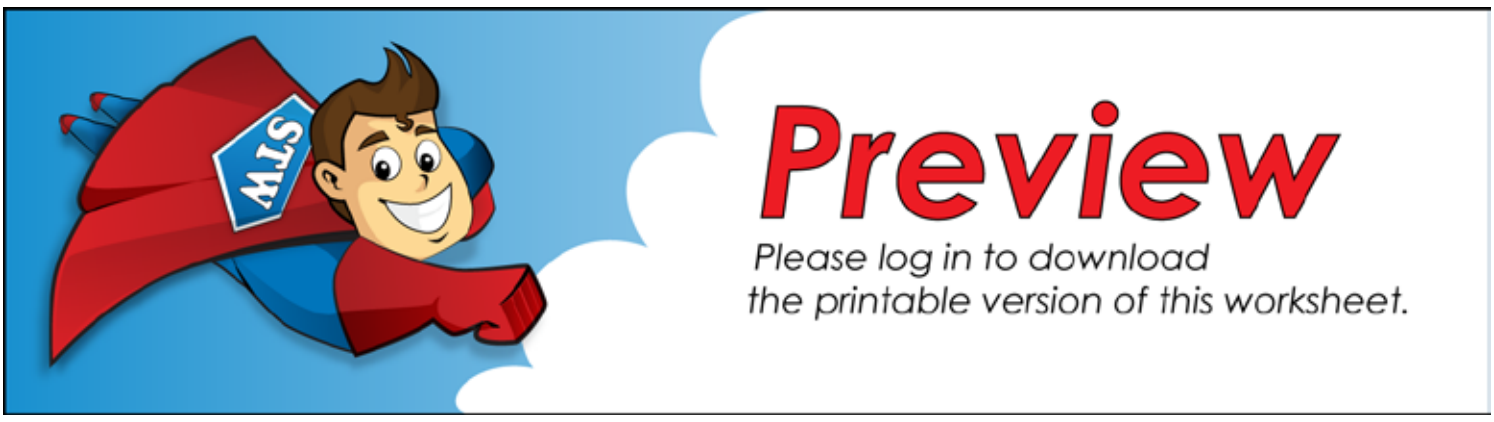

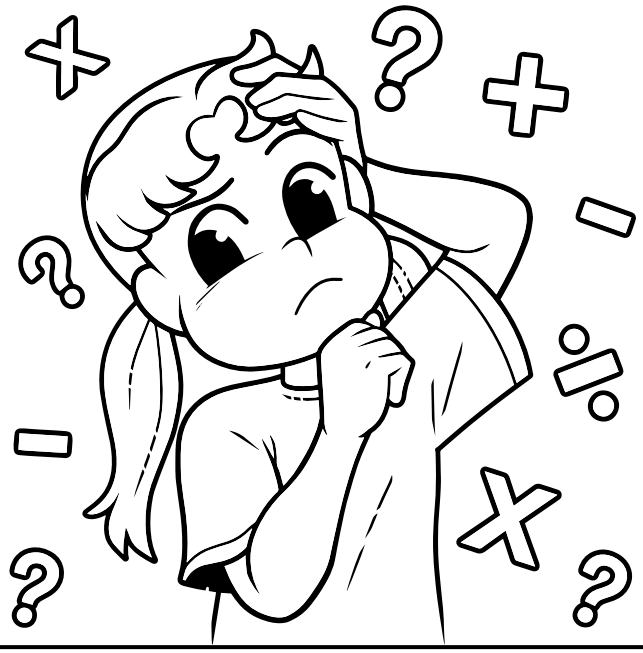

Dariyah wants to solve the equation below to find the missing factor.

$$9 \times \underline{\ ?\ } = 36$$

How can Dariyah find the missing factor by changing the equation to a division problem?

C-91 through C-95 ANSWERS

Daily Word Problem

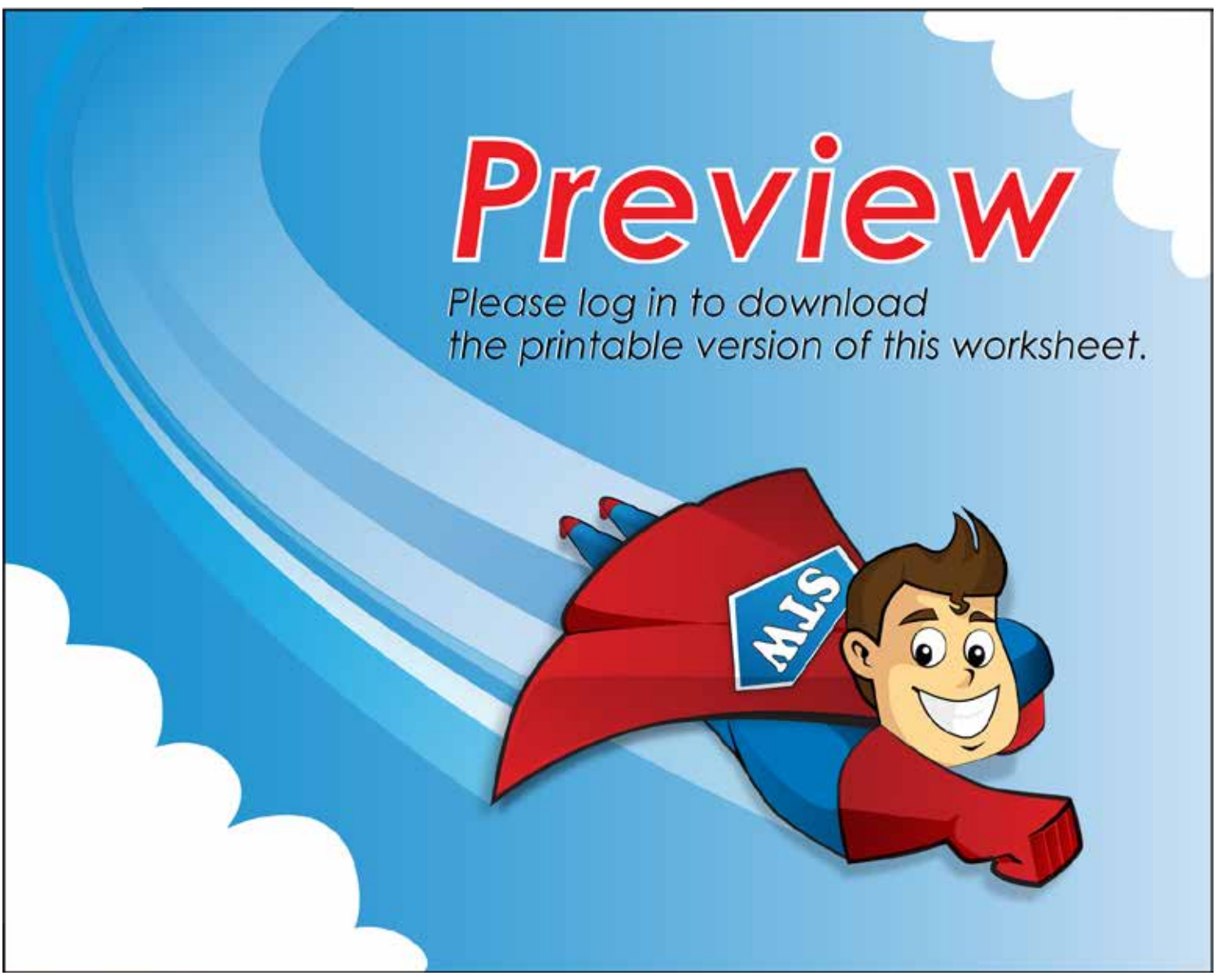

Super Teacher Worksheets - *www.superteacherworksheets.com*