Name: _____

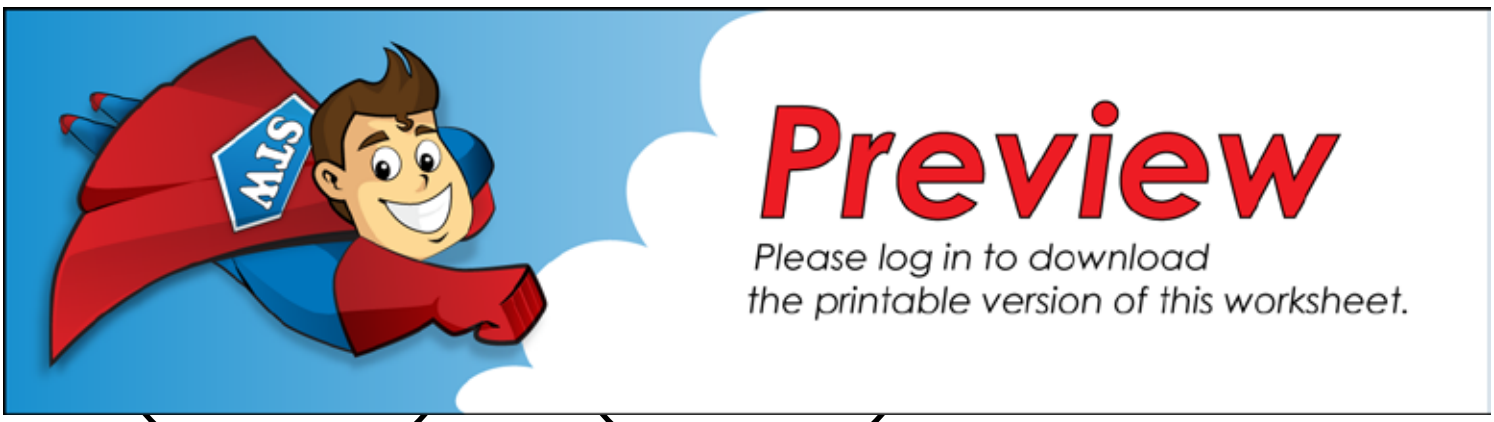

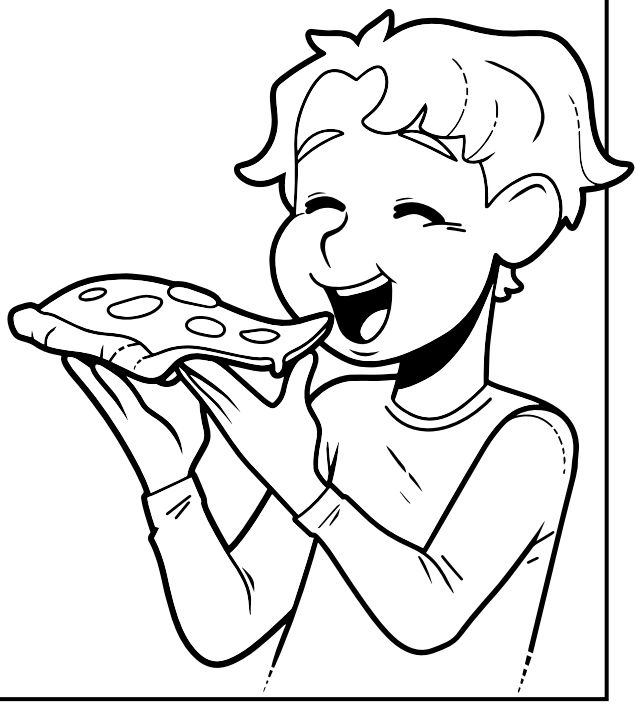

C-101 Fractions

Daily Word Problem

Mrs. Turner and Mrs. Mitchell each buy pizzas for their classes.
All of the pizzas are the same size.
Mrs. Turner cuts her pizzas into 8 equal pieces.
Mrs. Mitchell cuts her pizzas into 6 equal pieces.
Which class will have bigger slices of pizza?

Show your work. Use the circles to compare the fractions.

answer: _____

Name: _____

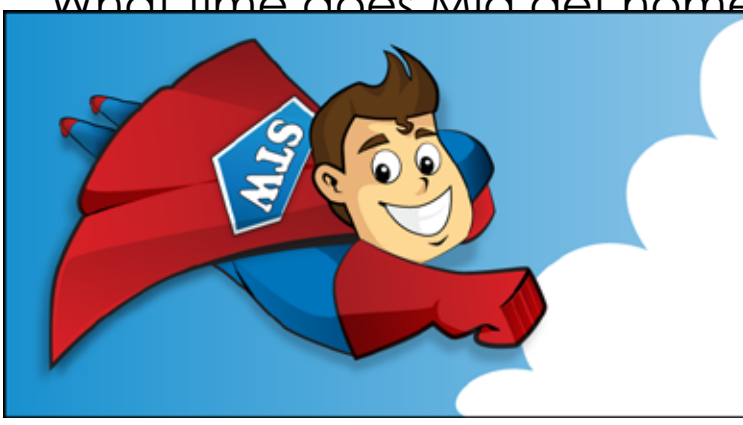

C-102 Elapsed Time

Daily Word Problem

Evelyn and Mia walk home from school.
They both leave school at 3:04 p.m.
It takes Evelyn 6 minutes to get home.
It takes Mia 4 minutes longer than Evelyn to get home.

What time does Evelyn get home? _____

What time does Mia get home?

Preview

Please log in to download the printable version of this worksheet.

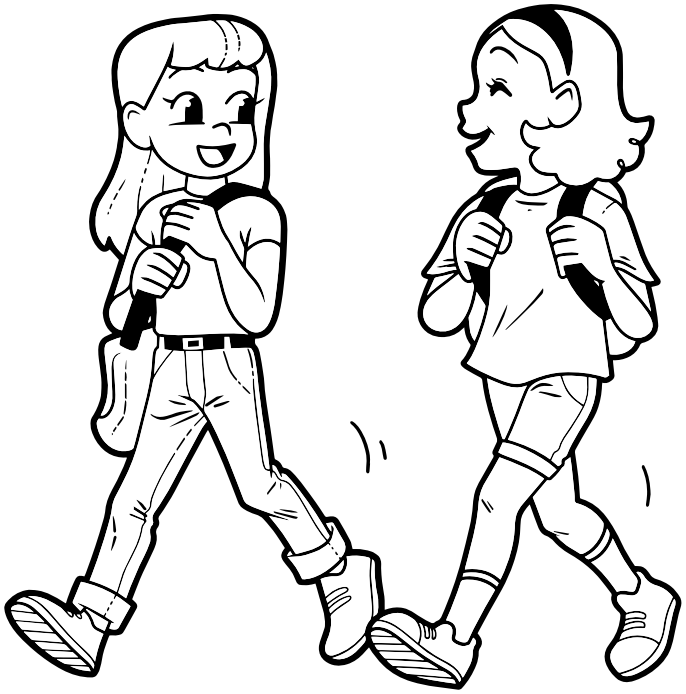

Name: _____

C-103 Area; Operations **Single-Step**

Daily Word Problem

Mr. Torres is putting a tile floor in his bathroom.
His bathroom is 8 feet by 9 feet.

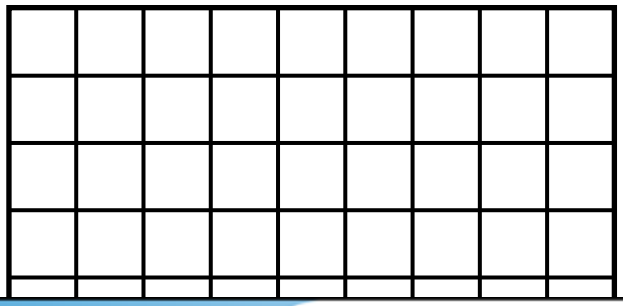

8 feet

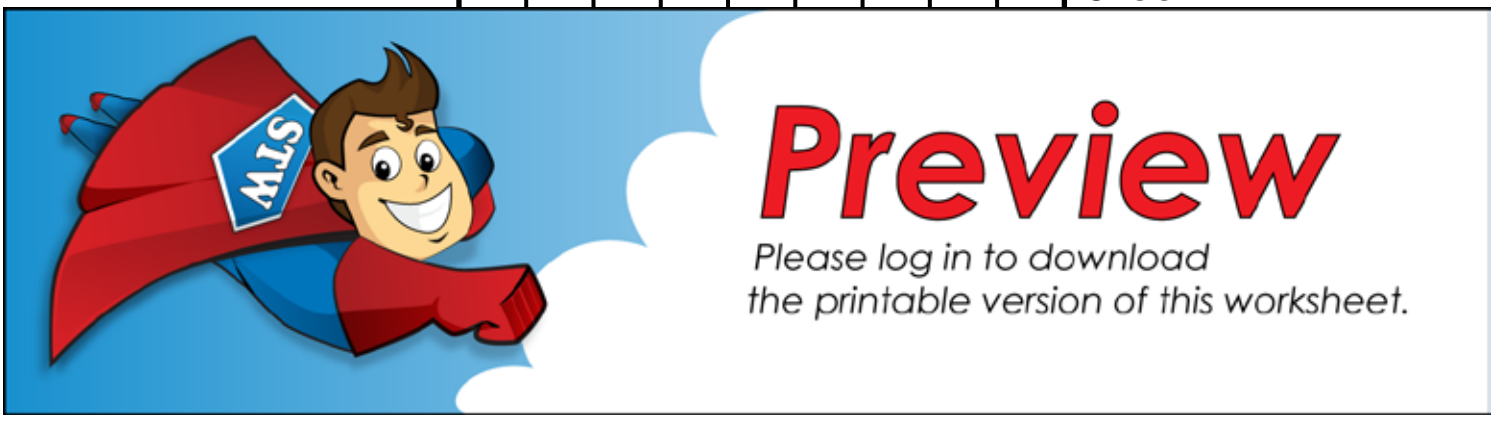

Show your work.

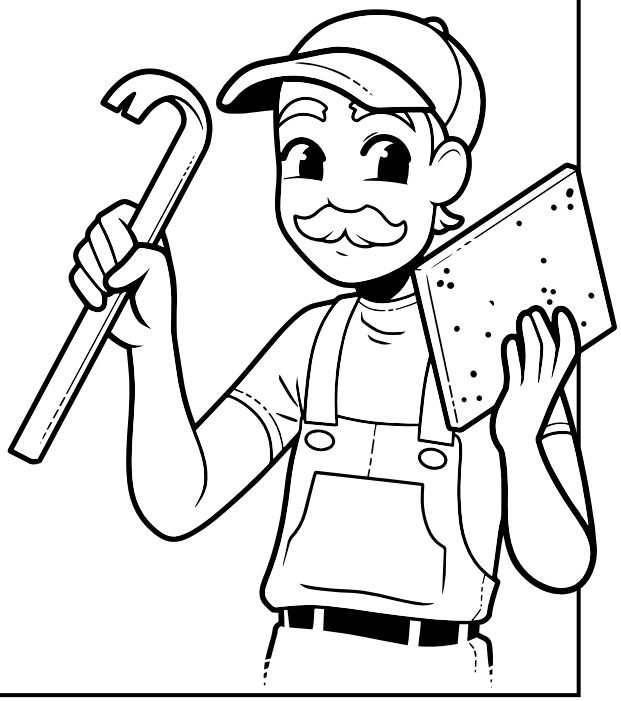

answer: _____

Name: _____

C-104 Area; Operations **Single-Step**

Daily Word Problem

Javier measured his bedroom.
The shorter wall measured 7 feet and the longer wall measured 9 feet.

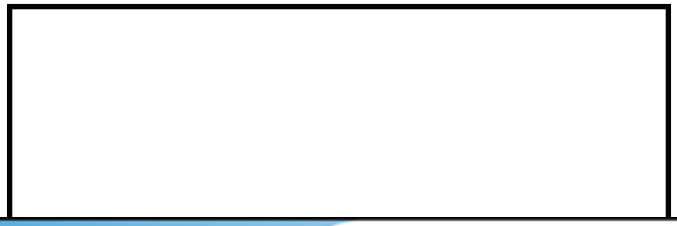

7 feet

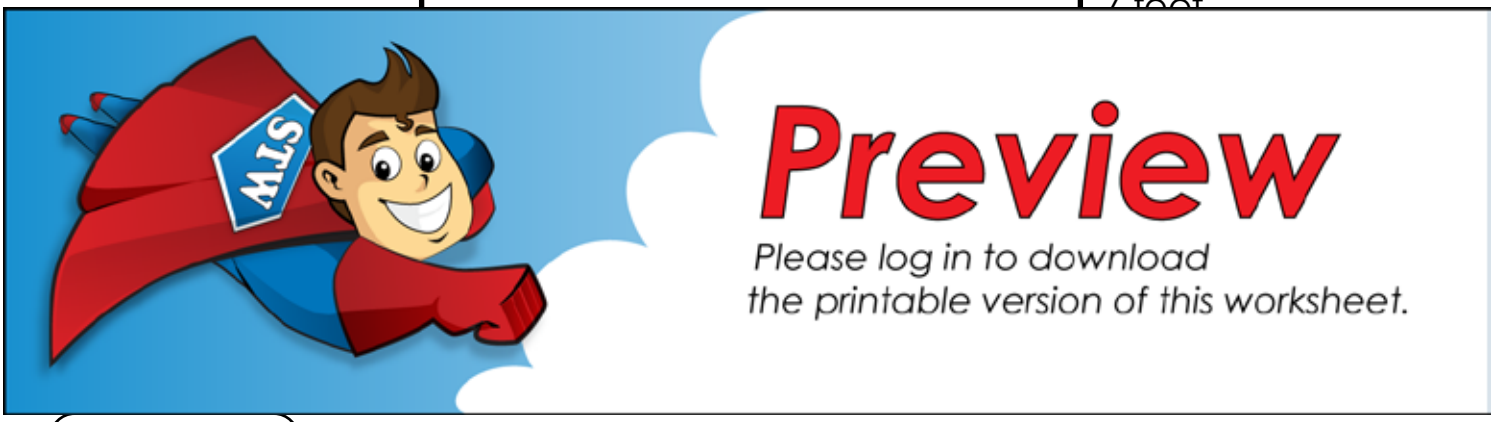

Show your work.

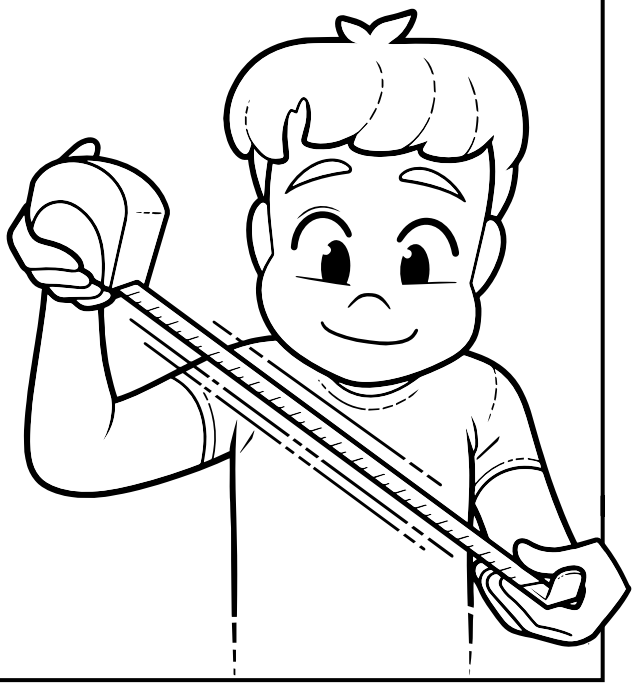

answer: _____

Name: _____

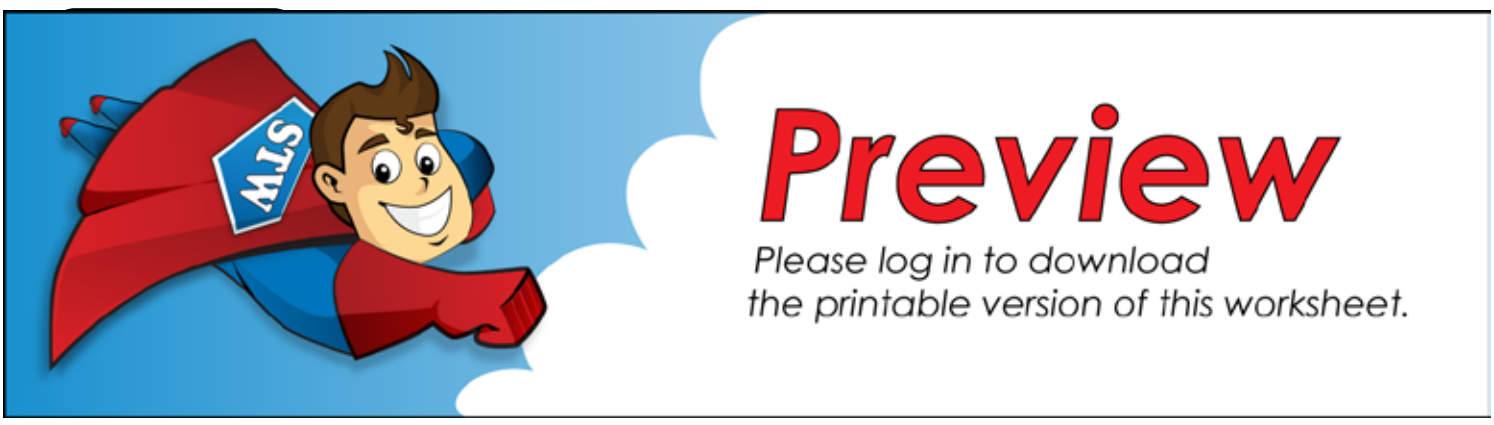

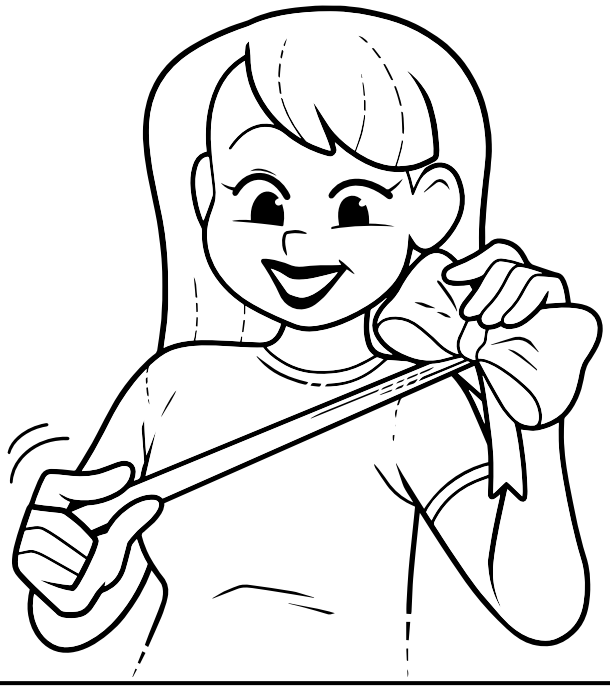

C-105 Measurement; Operations **Multi-Step**

Daily Word Problem

Mrs. Fields uses 3 rolls of blue ribbon and 6 rolls of red ribbon to make hair bows.

Each roll of blue ribbon has a length of 70 feet.

Each roll of red ribbon has a length of 40 feet.

How many more feet of red ribbon does Mrs. Fields have than of blue ribbon?

answer: _____

C-101 through C-105 ANSWERS

Daily Word Problem

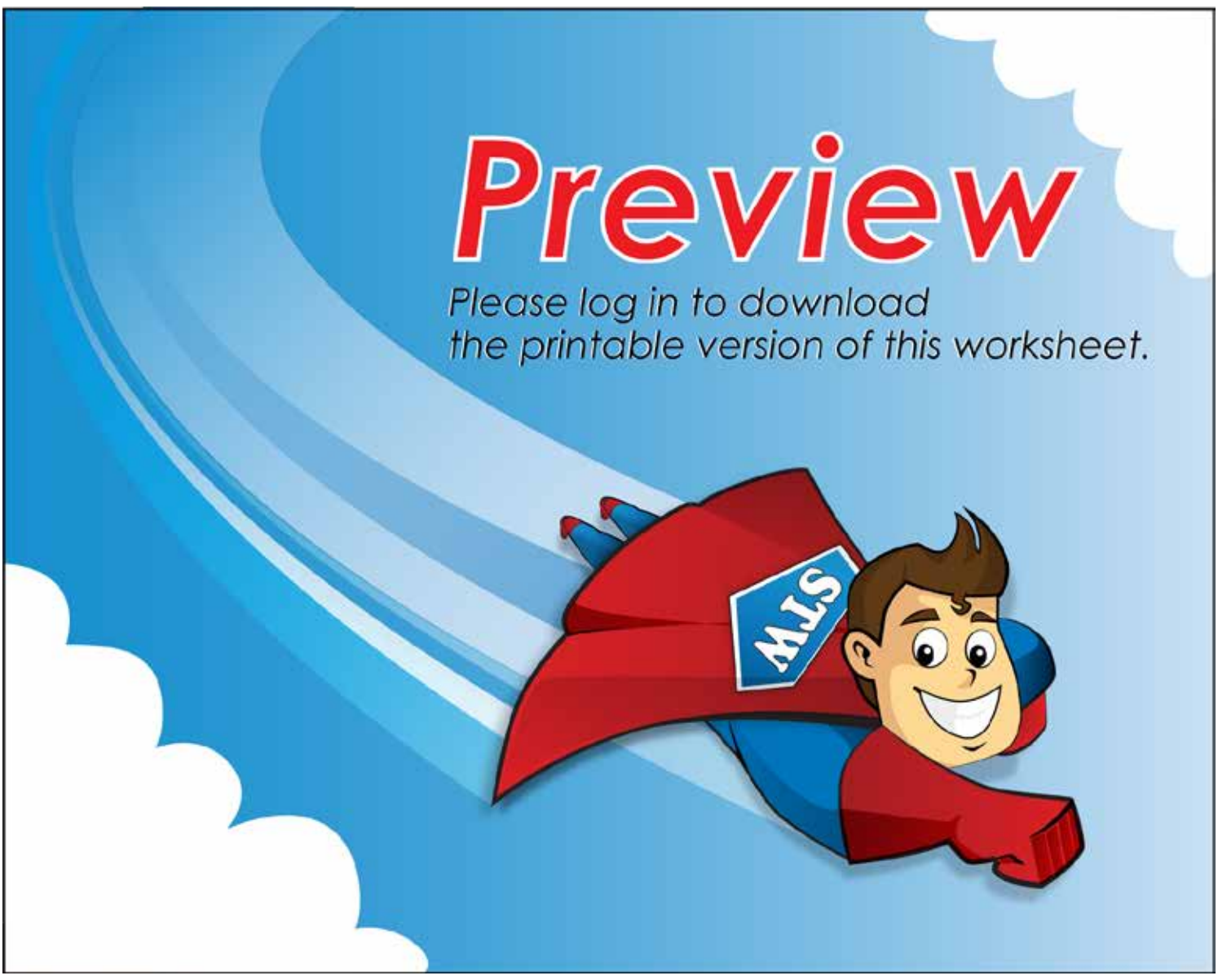

200139