Name: _____

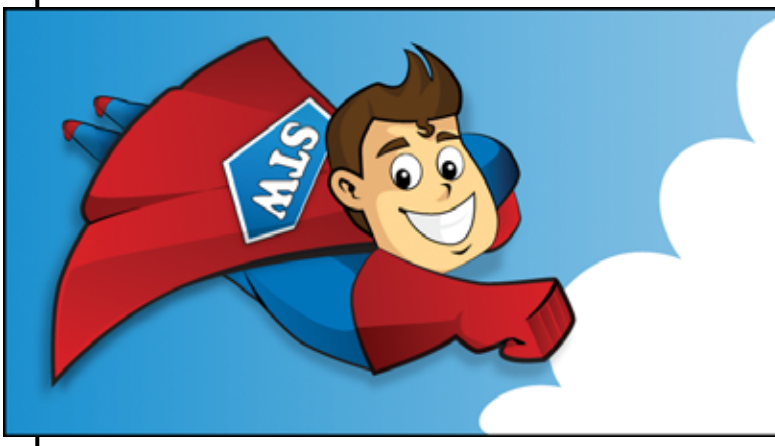

B-131 Adding & Subtracting 3-Digit Numbers **Single-Step**

Daily Word Problem

Carmelo wants to buy a new tablet.
He has $223 to spend.
A tablet costs $216.
How much money will Carmelo have left after he buys the tablet?

Preview

Please log in to download the printable version of this worksheet.

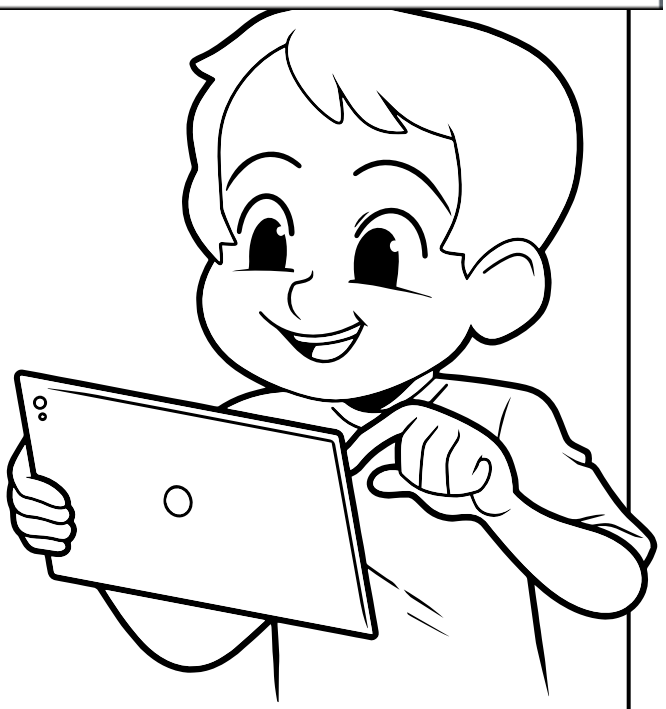

answer: _____

Name: _____

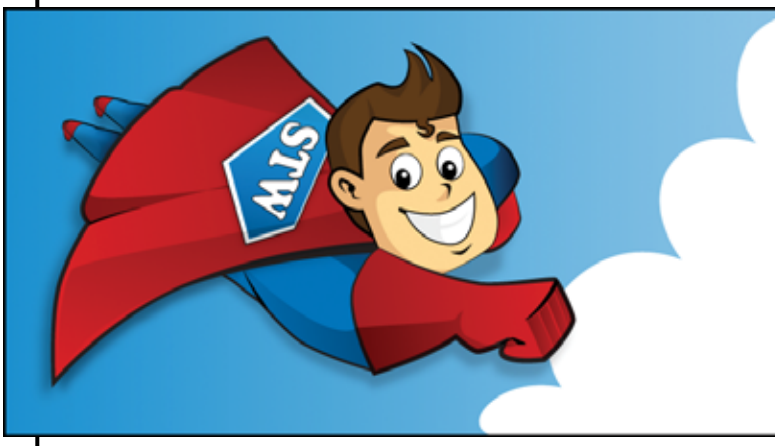

B-132 Elapsed Time

Daily Word Problem

Peyton walks to a playground.
The playground is 15 minutes away from her house.
She gets to the playground at 4:30 p.m.
What time did Peyton leave her house?

Show your work.

Preview

Please log in to download the printable version of this worksheet.

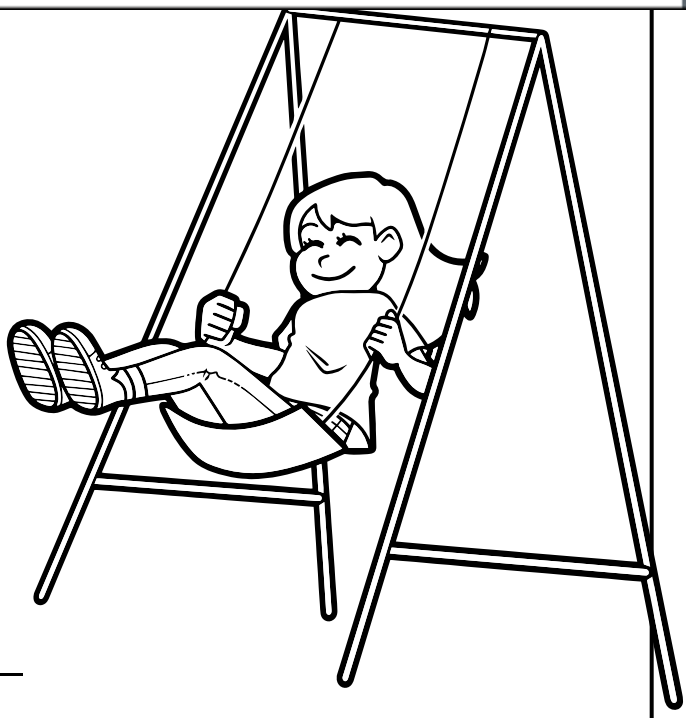

answer: _____

Name: _____

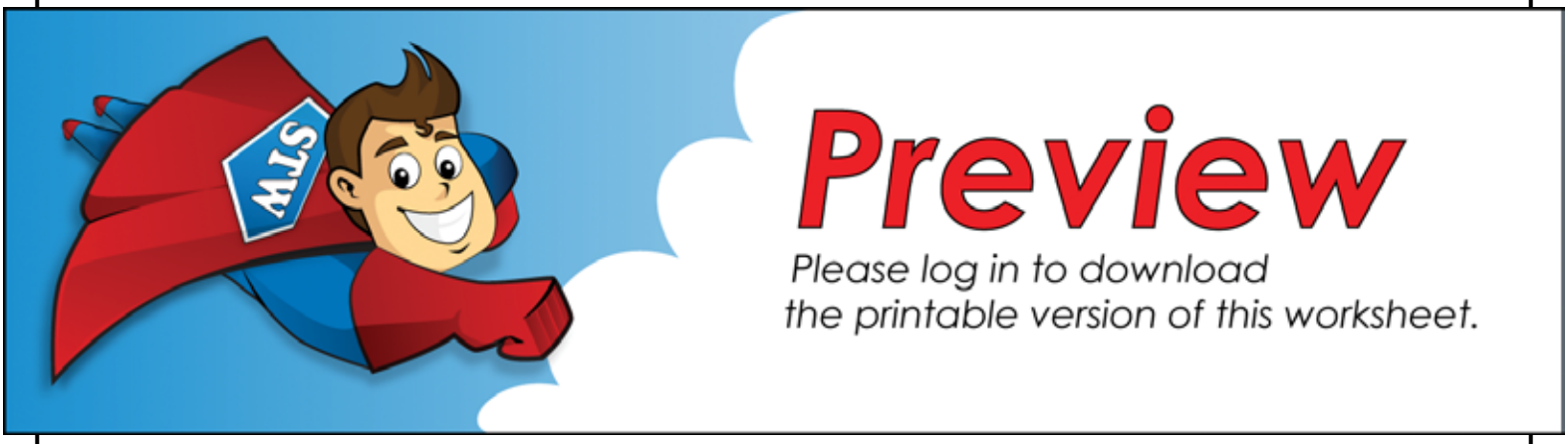

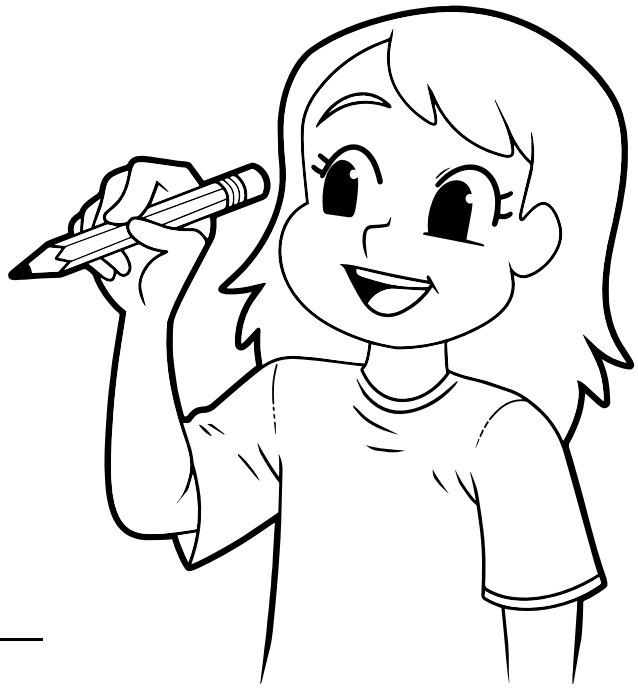

B-133 Repeated Addition or Multiplication **Single-Step**

Daily Word Problem

Mrs. Potts has 6 students.
She gives each student 2 pencils.
How many pencils total did she give to her students?

Show your work.

answer: _____

Name: _____

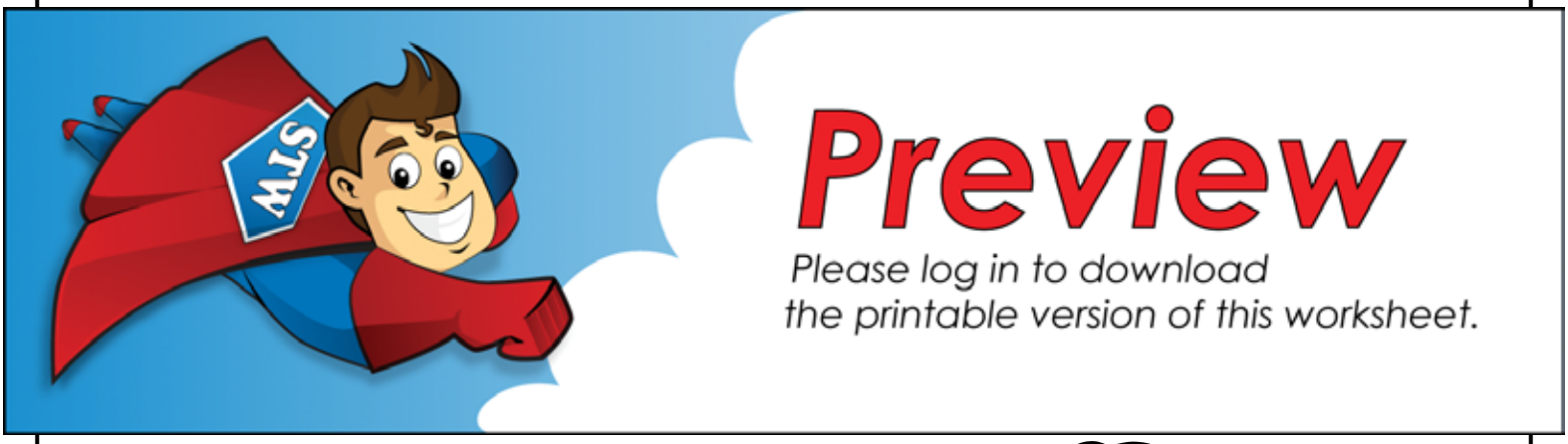

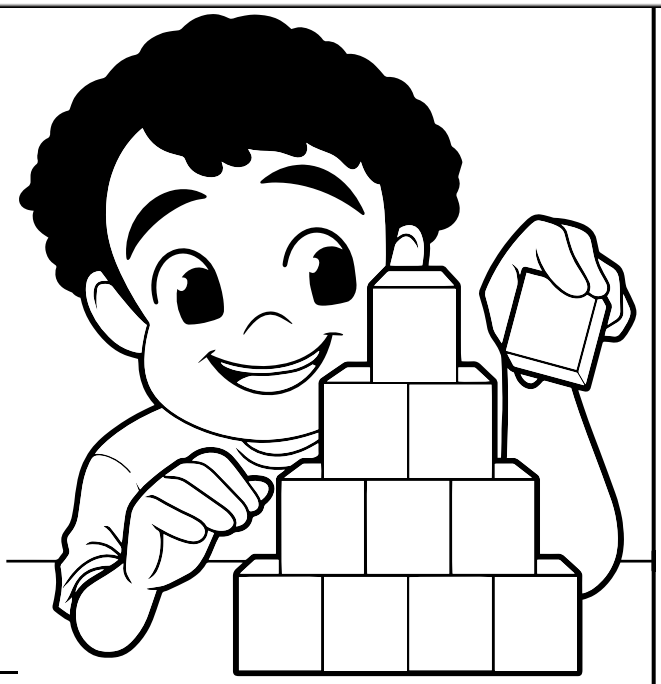

B-134 Adding & Subtracting 3-Digit Numbers **Single-Step**

Daily Word Problem

Joshua built a tower with 243 blocks.
Colton built a tower with 182 blocks.
How many blocks did Joshua and Colton use altogether?

Show your work.

answer: _____

Name: _____

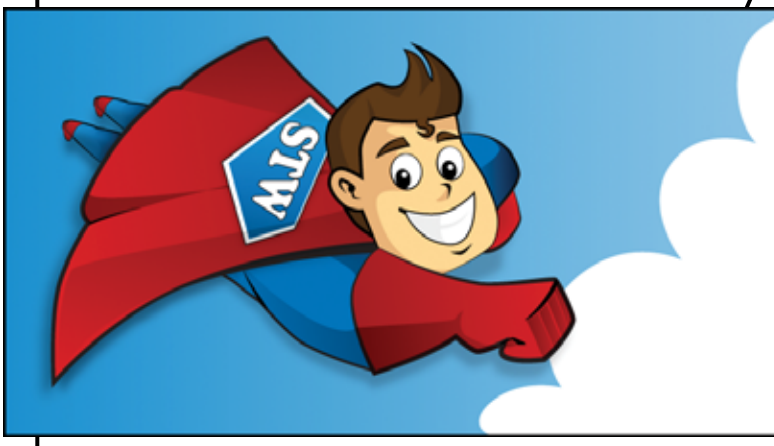

B-135 Operations with Money **Multi-Step**

Daily Word Problem

Janiah wants to buy a toy frog for 99¢.
She has 3 quarters and 2 dimes.

Does she have enough money to buy the toy frog? _____

How much more money

Preview

Please log in to download the printable version of this worksheet.

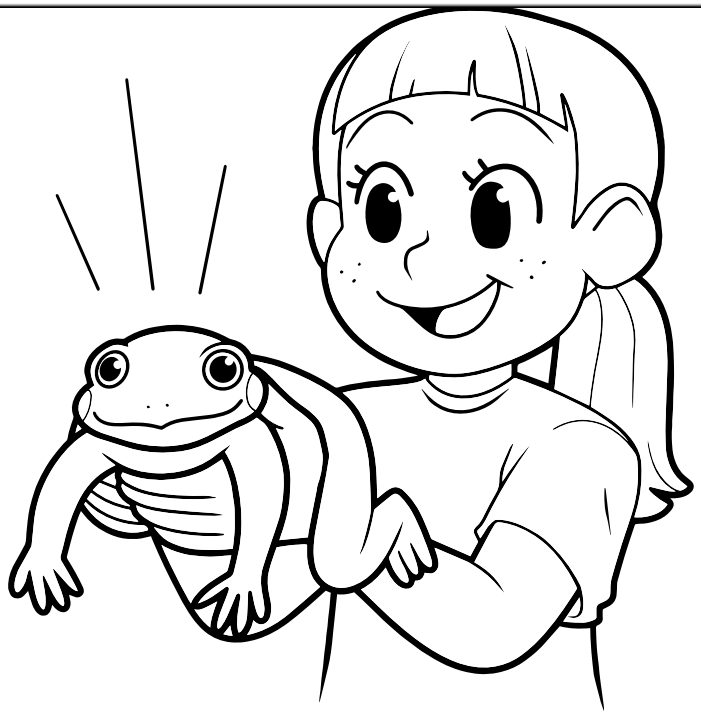

B-131 through B-135 ANSWERS

Daily Word Problem

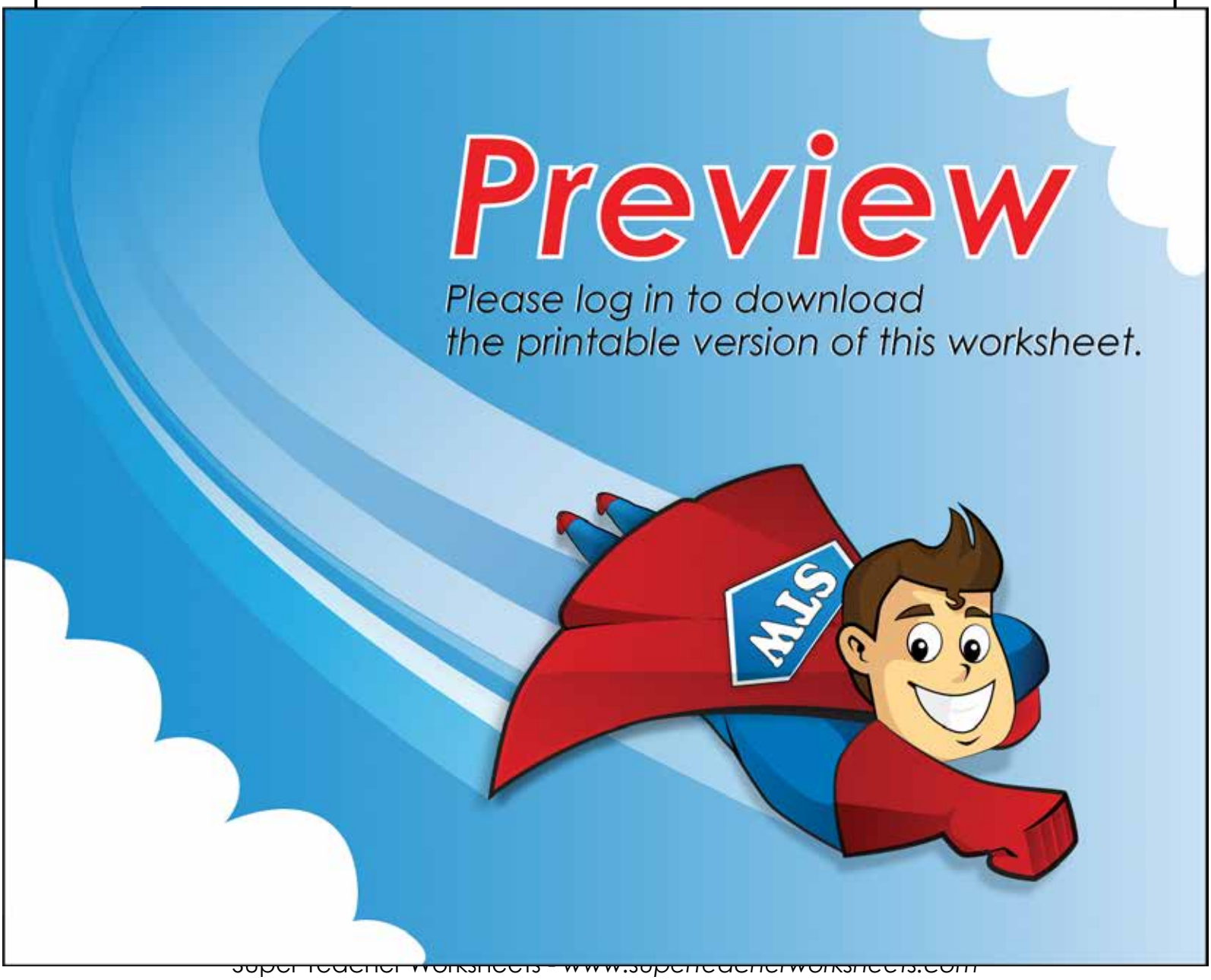