Name: _____

Daily Math Practice

E

016

Math Buzz

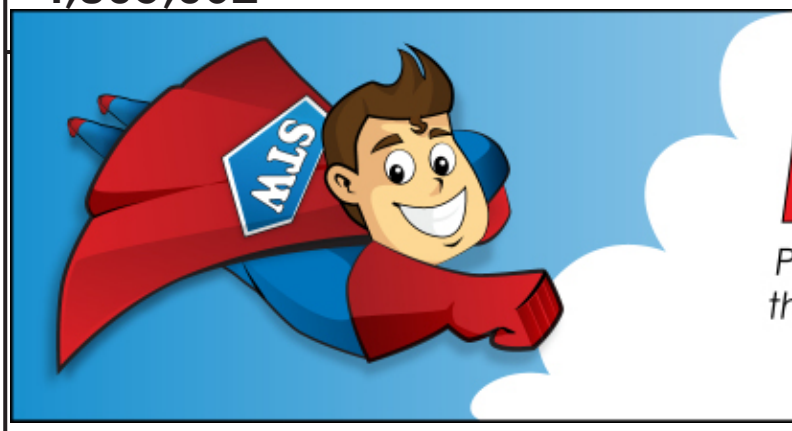

Draw a line to match each number.

40,000 + 4,000 + 600 + 10

426,348

four hundred twenty-six thousand, three hundred forty-eight

4,000,000 + 800,000 + 5,000 + 60 + 2

4,805,062

forty-four thousand, six hundred ten

Preview

Please log in to download the printable version of this worksheet.

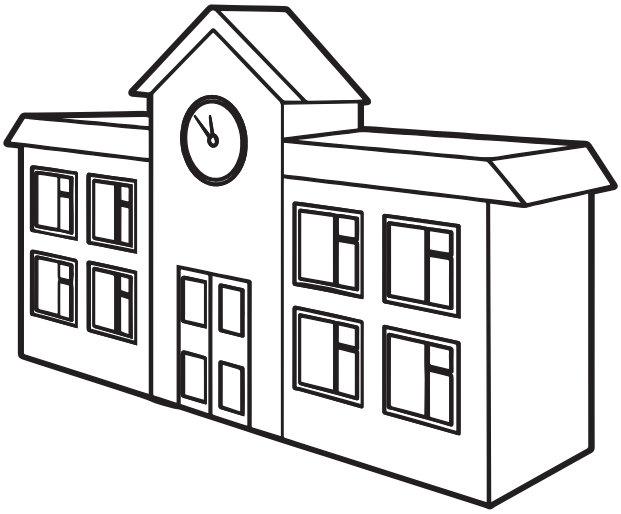

Last year, the Ridgewood School raised $94,360 to build a new gym. This year, they raised $102,345 for a new computer lab. Eloise estimated that they raised $500,000 in all.

Was her estimate reasonable? Explain.

_____

_____

_____

Name: _____

Daily Math Practice

E

017

Math Buzz

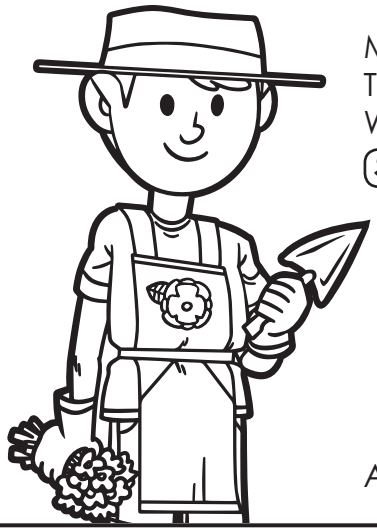

Mr. Kapp is building a rectangular garden bed in his backyard. The width of the garden bed is 8 feet. The length is 6 times the width. What is the area of the garden bed Mr. Kapp is building?

Show your work.

Area = _____ square feet

Find the products

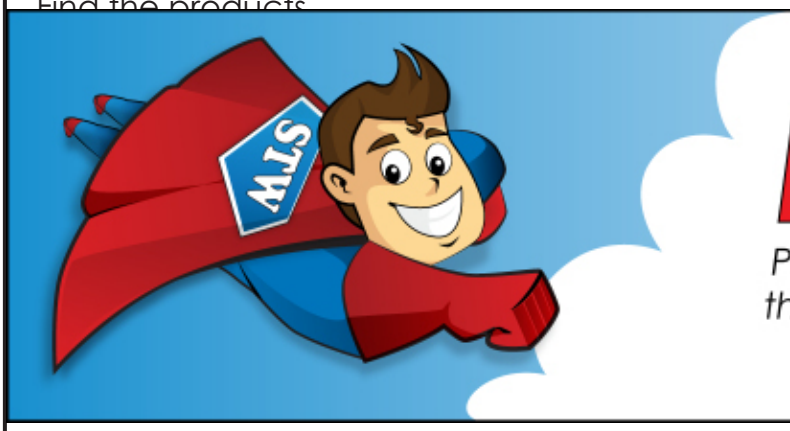

Which comparison is true?

Preview

Please log in to download the printable version of this worksheet.

48 x 100,000 = _____

$\frac{3}{8} = \frac{5}{6}$

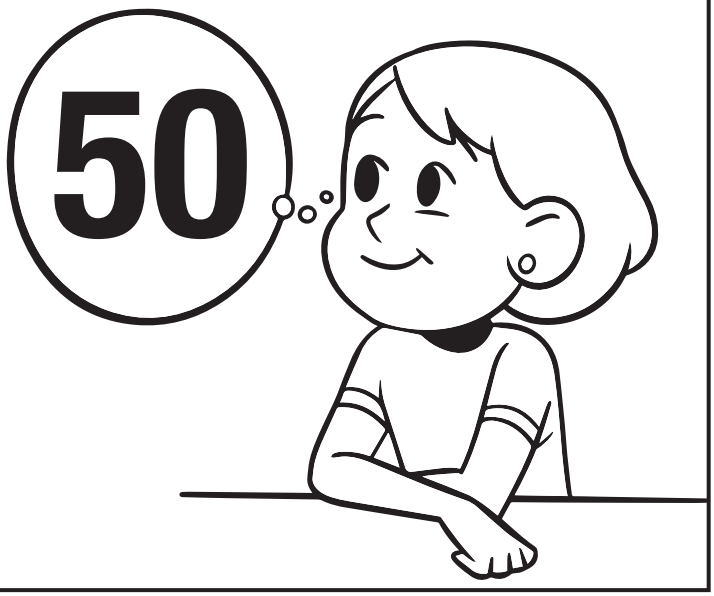

Is the number a factor of **50**? Write yes or no.

25	**10**	**15**
_____	_____	_____
5	**20**	**2**
_____	_____	_____

Name: _____

Daily Math Practice

E

018

Math Buzz

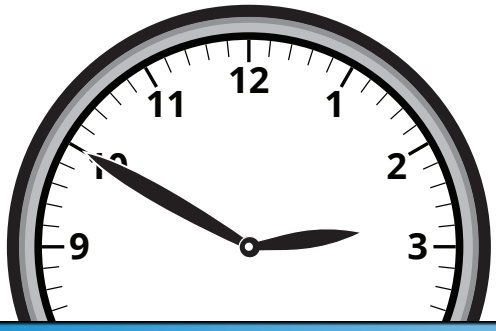

The clock below shows the time Malcolm started his homework. The minute hand turned 360° by the time he finished. What time did Malcolm finish his homework?

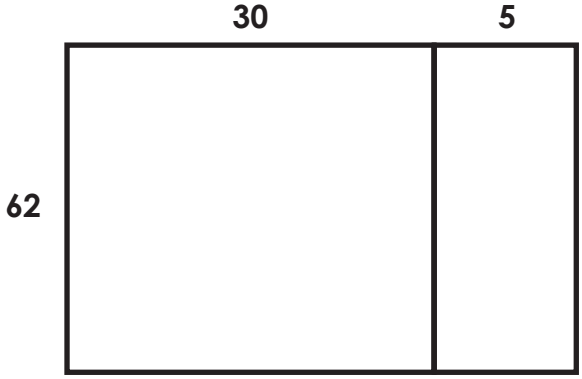

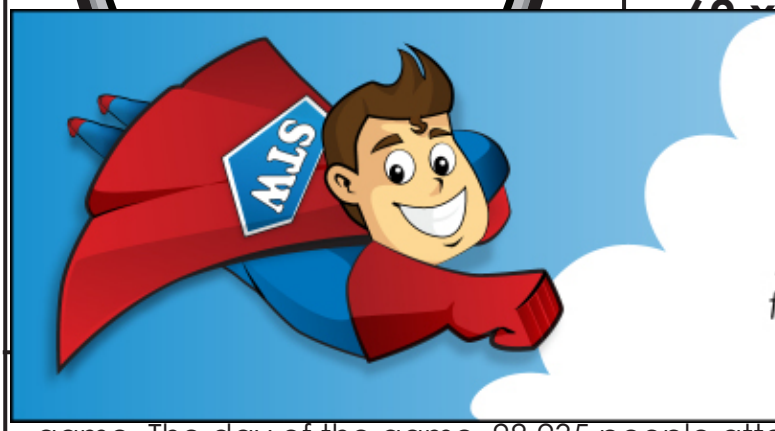

Complete the area model. Then use the distributive property of multiplication to find the product.

Preview

Please log in to download the printable version of this worksheet.

game. The day of the game, 98,235 people attended. Raymond estimated that 10,000 tickets weren't used.

Was his estimate reasonable? Explain.

_____

_____

_____

_____

_____

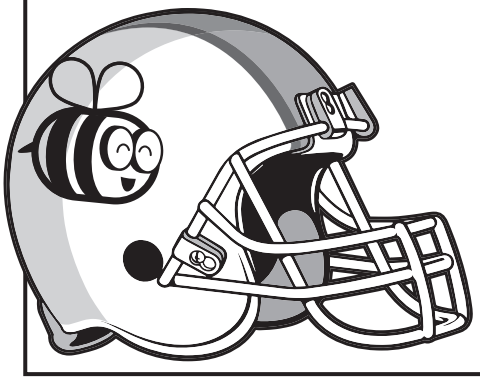

represent the equation.

35 is 7 times as many as 5

a. 35 = 7 +7

b. 5 × 7 = 35

c. 35 = 7 × 5

d. 7 + 5 = 35

Name: _____

Daily Math Practice

E

019

Math Buzz

Find the quotients.

250,000 ÷ 10 = _____

250,000 ÷ 100 = _____

250,000 ÷ 1,000 = _____

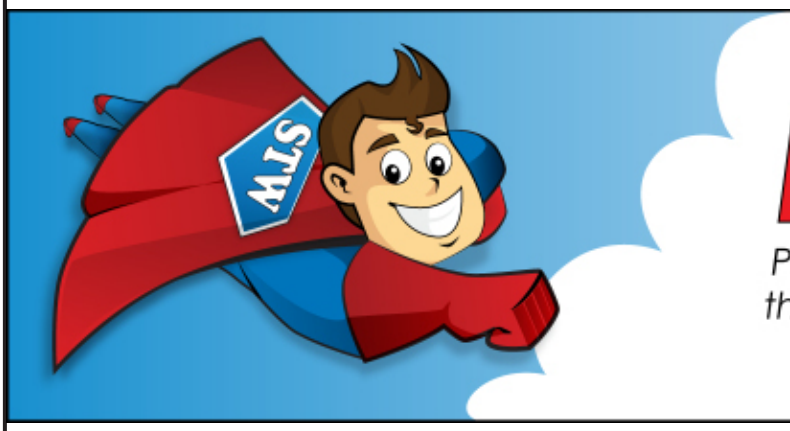

The last time Emerson brought his cat, Fluffy, to the vet she weighed 8 pounds, 6 ounces. Now she weighs 5 ounces more. How much does Fluffy weigh, in ounces, now?

Standard Units of Weight
1 pound = 16 ounces

answer: _____ ounces

Preview

Please log in to download the printable version of this worksheet.

100

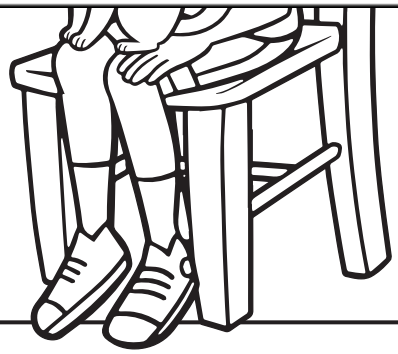

135 **127**

_____ _____ _____

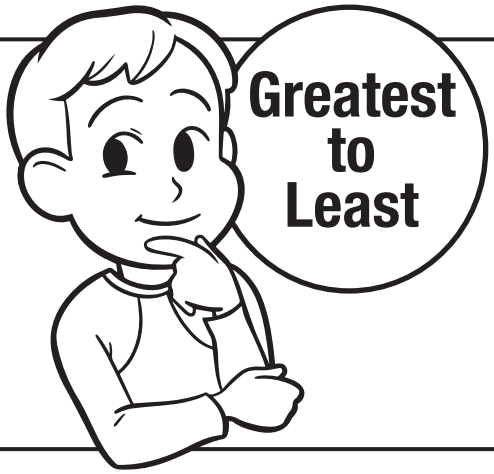

Write the fractions in order from **greatest** to **least**.

$\frac{3}{4}$, $\frac{4}{12}$, $\frac{5}{6}$

_____ , _____ , _____

Name: _____

Daily Math Practice

E

020

Math Buzz

There are 575 pencils in a case. Mrs. Bedoy ordered 8 cases to keep in the supply closet. How many pencils did Mrs. Bedoy order all together?

answer: _____ pencils

Divide. ***Show your work.***

341 ÷ 8 = _____

568 ÷ 5 = _____

Compare the values of the underlined digits.
Fill in **more** or **less** to complete the sentence.

The value of the 2 in 7<u>2</u>7,751 is ten times _____ than the value of the <u>2</u> in 632,843.

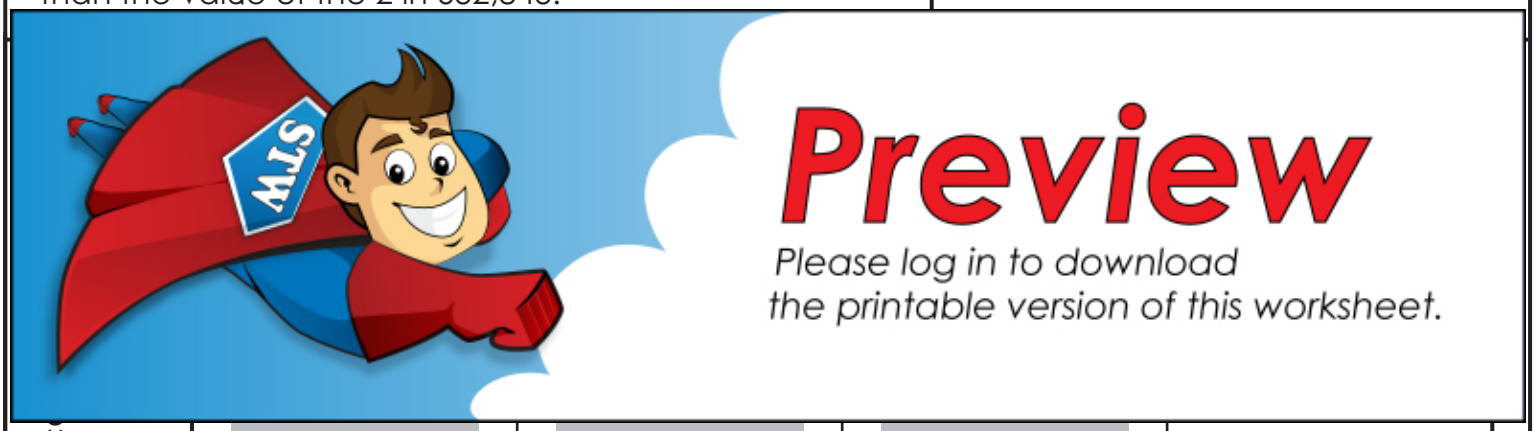

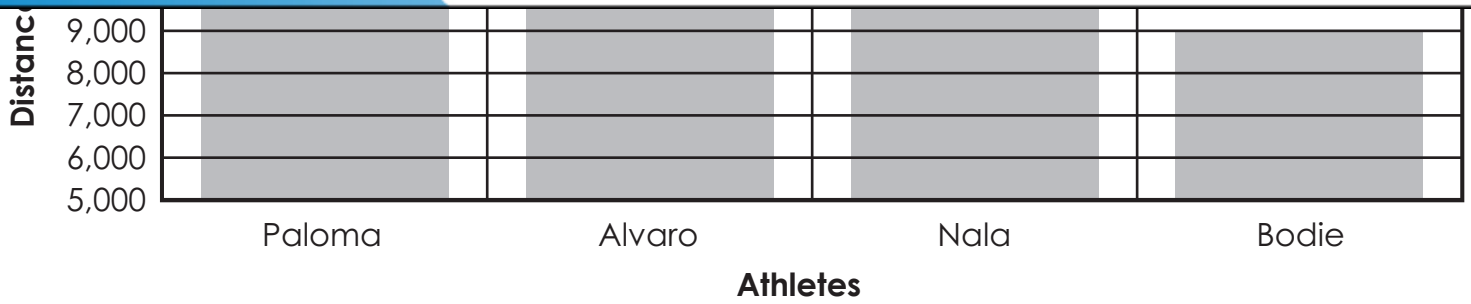

Which athlete had the farthest throw? _____

How many more millimeters was Alvaro's throw than Bodie's? _____

How long was Paloma's throw? _____

If 1,000 millimeters equals 1 meter, how many meters did Paloma throw the shot put? _____

Math Buzz ANSWERS

Daily Math Practice
E
016-020

Draw a line to match each number.

- 40,000 + 4,000 + 600 + 10 → 426,348
- four hundred twenty-six thousand, three hundred forty-eight → 4,000,000 + 800,000 + 5,000 + 60 + 2
- 4,805,062 → forty-four thousand, six hundred ten

Divide. *Show your work.*

132 ÷ 4 = 33

```
   33
4 | 132
  - 12↓
    12
  - 12
     0
```

585 ÷ 9 = 65

```
   65
9 | 585
  - 54↓
    45
  - 45
     0
```

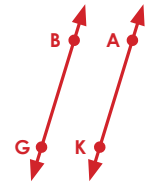

Draw **line BG**.
Draw **line AK** parrallel to **line BG**.

Answers may vary.

Last year, the Ridgewood School raised $94,360 to build a new gym. This year, they raised $102,345 for a new computer lab. Eloise estimated that they raised $500,000 in all.

Was her estimate reasonable? Explain.

No, the two year total was $196,705, which would round to $200,000 and is much less than $500,000.

Answers may vary.

Is the number a factor of **50**? Write yes or no.

25	10	15
yes	yes	no

Find the products.

48 x 1,000 = 48,000

48 x 10,000 = 480,000

Which comparison is true?

$\frac{3}{8} < \frac{5}{6}$

$\frac{3}{8} > \frac{5}{6}$

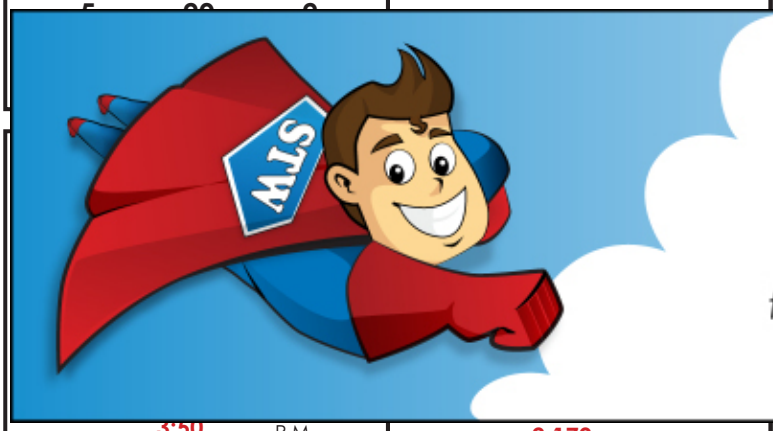

Mr. Kapp is building a rectangular garden bed in his backyard. The width of the garden bed is 8 feet. The length is 6 times the width. What is the area of the garden bed Mr. Kapp is building? *Show your work.*

8 x 6 = 48

Preview
Please log in to download the printable version of this worksheet.

3:50 P.M.

= 2,170

Answers may vary.

a. 7 + 5 = 35

Find the quotients.

250,000 ÷ 10 = 25,000

250,000 ÷ 100 = 2,500

250,000 ÷ 1,000 = 250

250,000 ÷ 10,000 = 25

The last time Emerson brought his cat, Fluffy, to the vet she weighed 8 pounds, 6 ounces. Now she weighs 5 ounces more. How much does Fluffy weigh, in ounces, now?

Standard Units of Weight
1 pound = 16 ounces

8 x 16 = 128
128 + 6 + 5 = 139

answer: 139 ounces

Is the number a multiple of **9**? Write yes or no.

36	96	72
yes	no	yes
100	**135**	**127**
no	yes	no

Write the fractions in order from **greatest** to **least**.

$\frac{3}{4}, \frac{4}{12}, \frac{5}{6}$

$\frac{5}{6}, \frac{3}{4}, \frac{4}{12}$

There are 575 pencils in a case. Mrs. Bedoy ordered 8 cases to keep in the supply closet. How many pencils did Mrs. Bedoy order all together?

575 x 8 = 4,600

answer: 4,600 pencils

Divide. *Show your work.*

341 ÷ 8 = 42r5

```
   42r5
8 | 341
  - 32↓
    21
  - 16
     5
```

568 ÷ 5 = 113r3

```
   113r3
5 | 568
  - 5↓
    6
  - 5↓
    18
  - 15
     - 3
```

Compare the values of the underlined digits. Fill in **more** or **less** to complete the sentence.

The value of the 2 in 7<u>2</u>7,751 is ten times more than the value of the 2 in 63<u>2</u>,843.

Which athlete had the farthest throw?

Nala

How many more millimeters was Alvaro's throw than Bodie's?

3,000 millimeters

How long was Paloma's throw?

11,000 millimeters

If 1,000 millimeters equals 1 meter, how many meters did Paloma throw the shot put?

11 meters