Name: _____

Daily Math Practice

E

126

Math Buzz

Insert parentheses to make each statement true.

36 – 4 x 5 = 160

36 – 4 x 5 = 16

Fill in the missing numbers to complete each sentence.

89.72 is 10 times as much as _____

3.546 is $\frac{1}{10}$ of _____

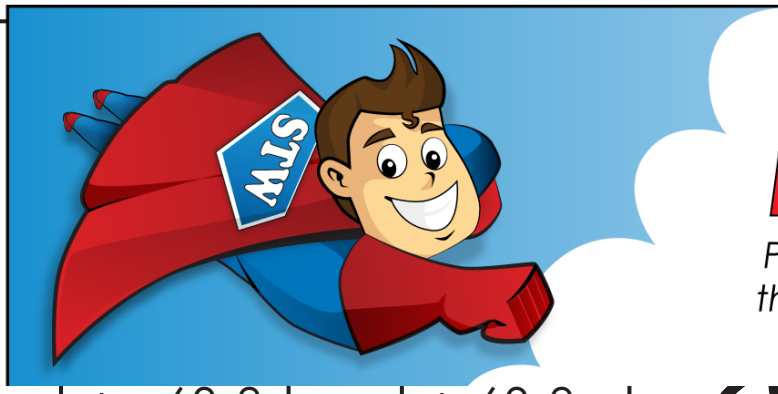

Find the difference.

12 km 653 m – 5 km 789 m = _____ km _____ m

Preview

Please log in to download the printable version of this worksheet.

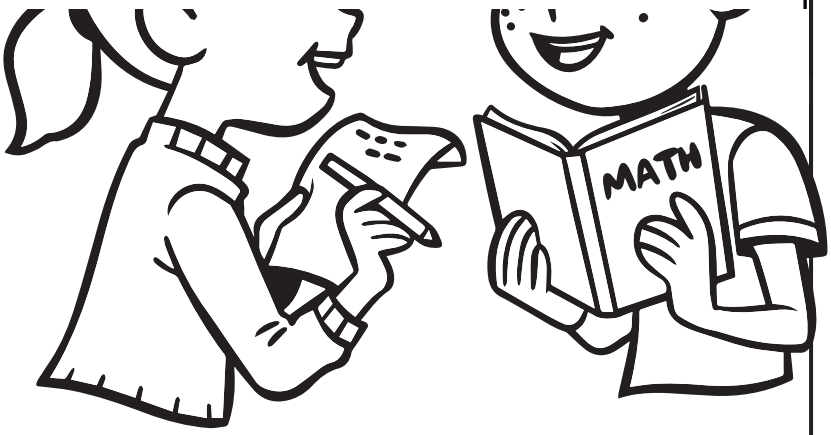

+ 63.8
410.5

+ 63.8
98.47

answer : _____

_____

Name: _____

Daily Math Practice

E

127

Math Buzz

Maribel is saving up to buy a new bike and helmet. She earns $17 per hour as a lifeguard at the town pool. The bike she wants costs $250, and the helmet costs $39. She got a paycheck after working 20 hours, and had enough money to buy the bike and helmet. How much money does Maribel have left over?

Show your work.

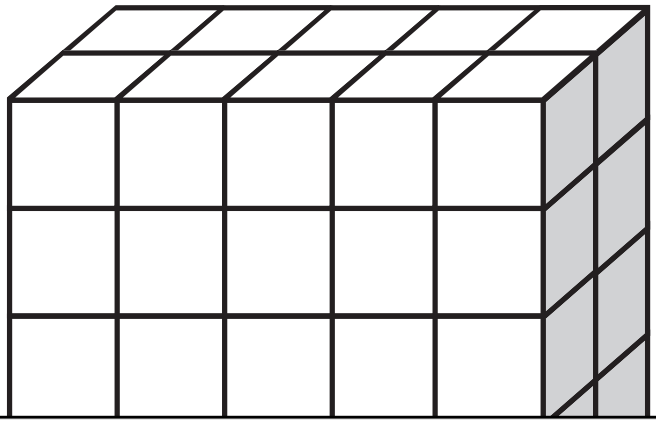

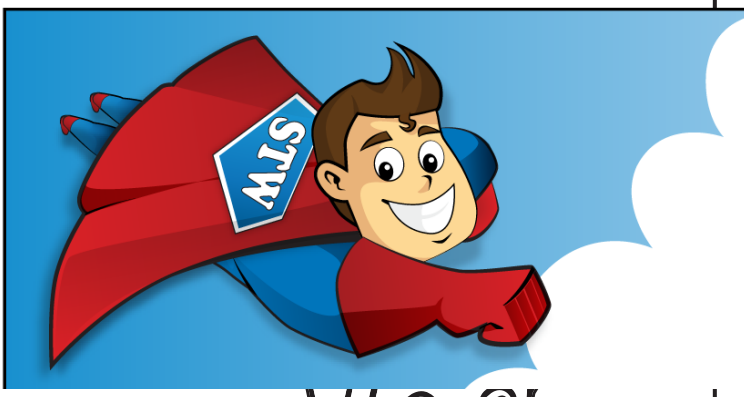

Prism A is shown below. The height of Prism B is half the height of Prism A. The length and width of both prisms is the same.

Preview

Please log in to download the printable version of this worksheet.

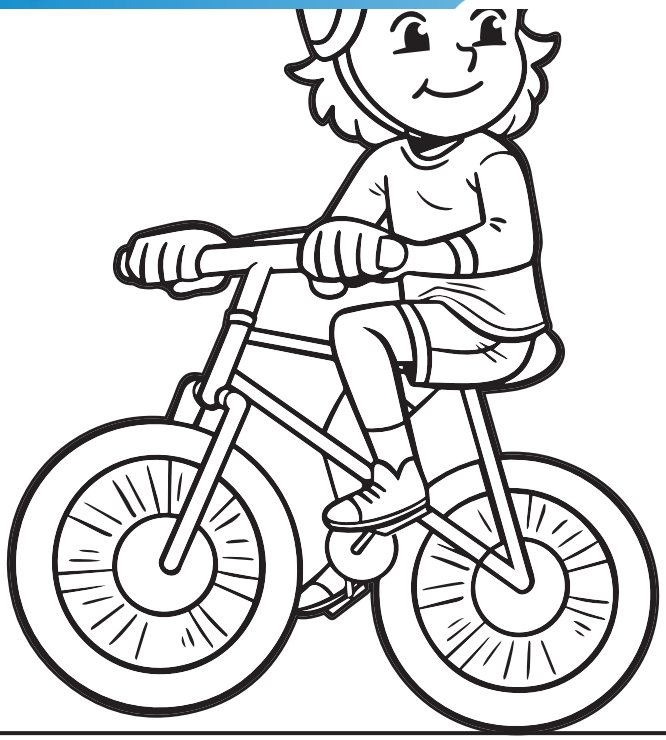

Multiply.

$$\begin{array}{r} 57 \\ \times\ 6.3 \\ \hline \end{array} \qquad \begin{array}{r} 9.75 \\ \times\ 34 \\ \hline \end{array}$$

Classify the quadrilateral by its sides.

17 in., 12 in., 17 in., 12 in.

parrallelogram rhombus trapezoid

Name: _____

Daily Math Practice

E

128

Math Buzz

Write whether each statement is true or false.
Explain your reasoning.

The difference between 98.7 and 45.89 is closer to 52 than 53.

_____

_____

The difference between 87.34 and 65.9 is greater than 20.

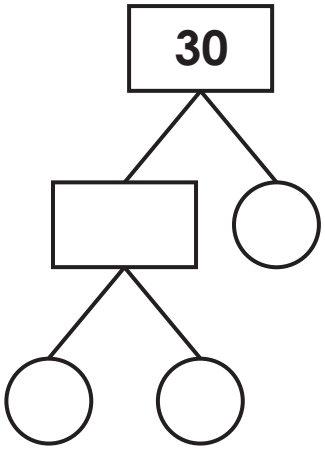

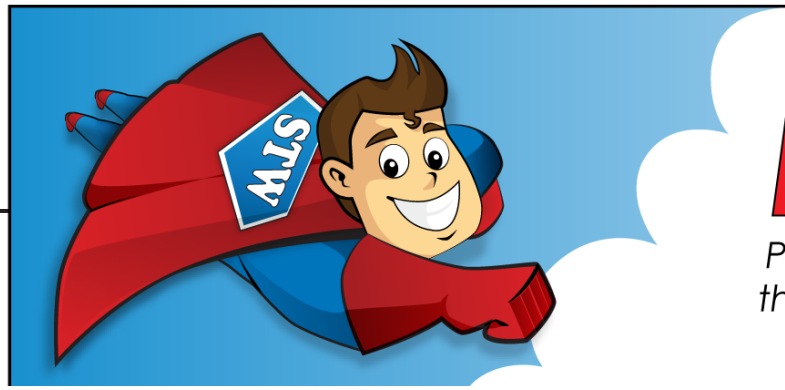

Complete the factor tree to find the prime factors.

Preview

Please log in to download the printable version of this worksheet.

4.2×10^2 = _____

1.38×10^2 = _____

4.2×10^3 = _____

1.38×10^3 = _____

Find the sum.

123 L 347 mL + 45 L 637 mL = _____ L _____ mL

Name: _____

Daily Math Practice

E

129

Math Buzz

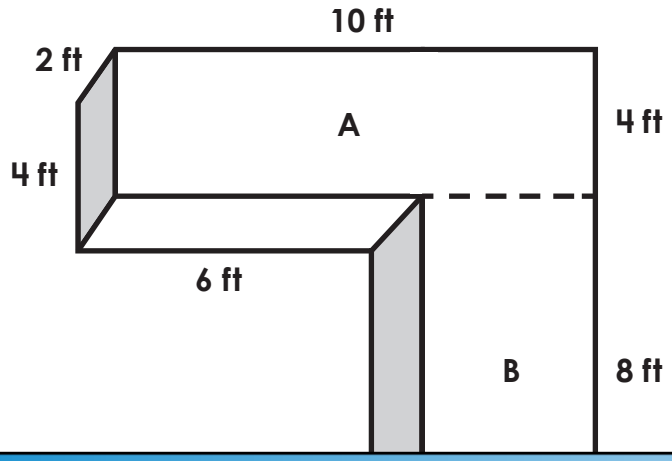

Find the volume of each rectangular prism. Then find the volume of the combined rectangular prisms.

_____ _____ _____ _____

Volume = _____ cubic ft

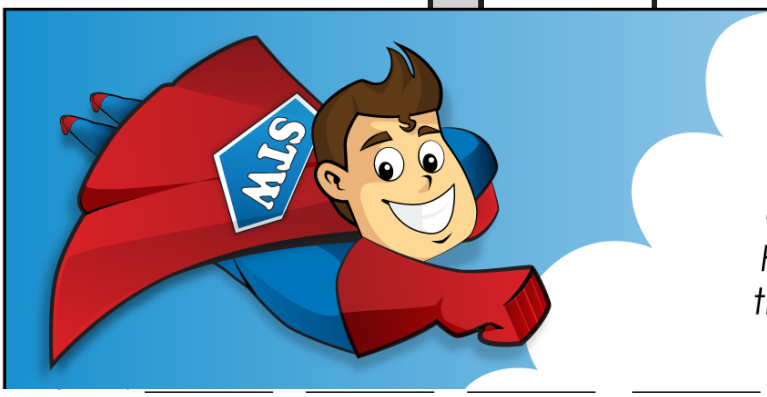

What is the horizontal distance between the ordered pairs?

(2, 7) , (8, 7)

answer: _____ units

What is the vertical distance between the ordered pairs?

(1, 3) , (1, 12)

answer: _____ units

Preview

Please log in to download the printable version of this worksheet.

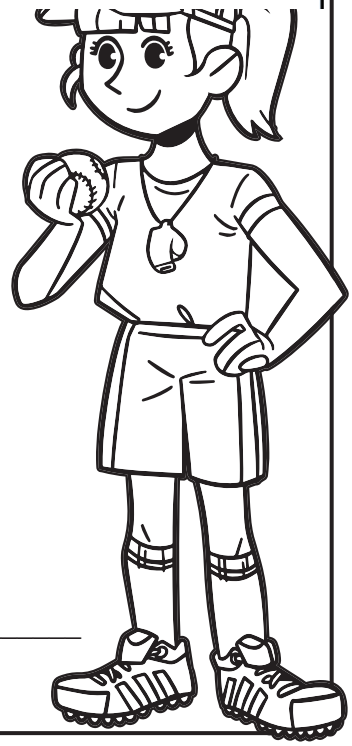

Divide.

$3\overline{)54.9}$ $7\overline{)91.42}$

answer: _____

Name: _____

Daily Math Practice

E

130

Math Buzz

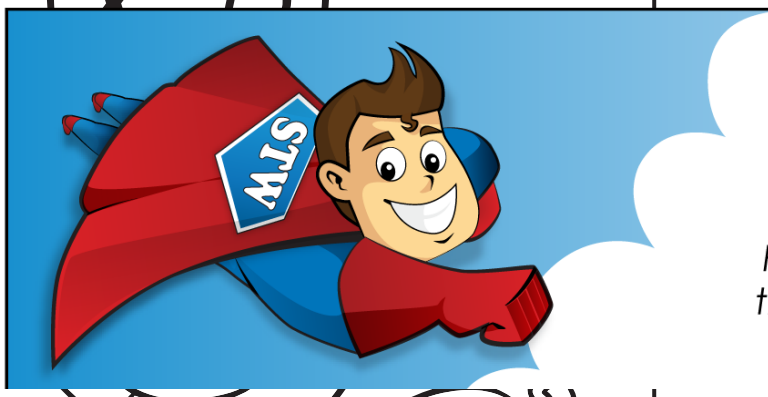

Evaluate each expression for **x** = 15 and **y** = 12.

6x + 9y = _____

8y – 5x = _____

Compare using **>**, **<**, or **=**.

369 x $\frac{5}{8}$ ◯ **369**

369 x $\frac{9}{4}$ ◯ **369**

369 x $\frac{7}{12}$ ◯ **369**

Preview

Please log in to download the printable version of this worksheet.

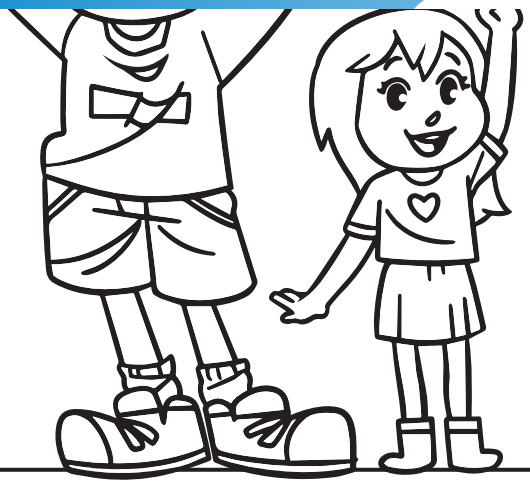

$9.65 \div 10^1$ = _____

$9.65 \div 10^2$ = _____

$9.65 \div 10^3$ = _____

Find the difference.

85 kg 431 g – 57 kg 1,289 g = _____ **kg** _____ **g**

Math Buzz ANSWERS

Daily Math Practice
E
126-130

Insert parentheses to make each statement true.

(36 − 4) x 5 = 160

36 − (4 x 5) = 16

Fill in the missing numbers to complete each sentence.

89.72 is 10 times as much as 8.972

3.546 is $\frac{1}{10}$ of 35.46

Find the difference.

12 km 653 m – 5 km 789 m =

6 km 864 m

Sam and Alana are doing their math homework. They each solved the problem 34.67 + 63.8. Who is not correct? Explain the error.

Sam	Alana
34.67	34.67
+ 63.8	+ 63.8
410.5	98.47

answer : Sam is not correct because the decimal points in the problem are not lined up correctly.

Answers may vary.

Maribel is saving up to buy a new bike and helmet. She earns $17 per hour as a lifeguard at the town pool. The bike she wants costs $250, and the helmet costs $39. She got a paycheck after working 20 hours, and had enough money to buy the bike and helmet. How much money does Maribel have left over?

250 + 39 = 289
17 x 20 = 340
340 – 289 = 51

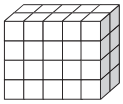

Prism A is shown below. The height of Prism B is half the height of Prism A. The length and width of both prisms is the same.

What is the volume of Prism B?

Multiply.

4	2 1
2	3 2
57	9.75
x 6.3	x 34
17.1	39.00
+ 342.0	+ 292.50
359.1	331.50

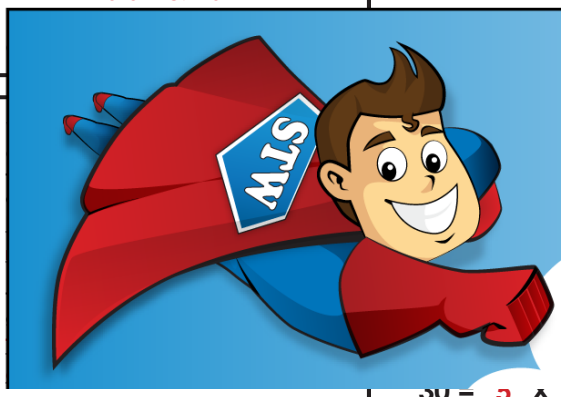

Classify the quadrilateral by its sides.

17 in., 12 in., 17 in., 12 in.

parrallelogram rhombus trapezoid

Preview

Please log in to download the printable version of this worksheet.

Answers may vary.

30 = 5 x 2 x 3

1.38×10^{-3} = 1,380

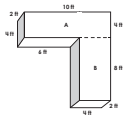

Find the volume of each rectangular prism. Then find the volume of the combined rectangular prisms.

Prism A: 4 x 2 x 10 = 80

Prism B: 4 x 2 x 8 = 64

Volume = 144 cubic ft

What is the horizontal distance between the ordered pairs?

(2, 7) , (8, 7)

answer: 6 units

What is the vertical distance between the ordered pairs?

(1, 3) , (1, 12)

answer: 9 units

Coach Perez is ordering new cleats for her softball team. If there are 25 athletes on the team, and each pair of cleats costs $35.97, how much money will Coach Perez spend on cleats?

Show your work.

$35.97 x 25 = $899.25

answer: $899.25

Divide.

18.3	13.06
3 ⟌ 54.9	7 ⟌ 91.42
– 3	– 7
24	21
– 24	– 21
09	04
– 9	– 0
0	42
	– 42
	0

Evaluate each expression for **x** = 15 and **y** = 12.

6x + 9y = 198

90 + 108 = 198

8y – 5x = 21

96 – 75 = 21

Compare using >, <, or =.

369 x $\frac{5}{8}$ < 369

369 x $\frac{9}{4}$ > 369

369 x $\frac{7}{12}$ < 369

Divide.

$5.7 \div 10^1$ = .57

$5.7 \div 10^2$ = .057

$5.7 \div 10^3$ = .0057

$9.65 \div 10^1$ = .965

$9.65 \div 10^2$ = .0965

$9.65 \div 10^3$ = .00965

Find the difference.

85 kg 431 g – 57 kg 1,289 g =

27 kg 142 g