Name: _____

Daily Math Practice

D

006

Math Buzz

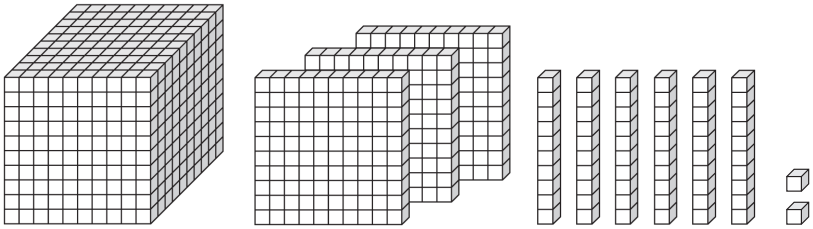

Count the blocks.

Thousands	Hundreds	Tens	Ones

What number is shown? _____

Divide.

7 ÷ 1 = _____

18 ÷ 2 = _____

40 ÷ 5 = _____

14 ÷ 2 = _____

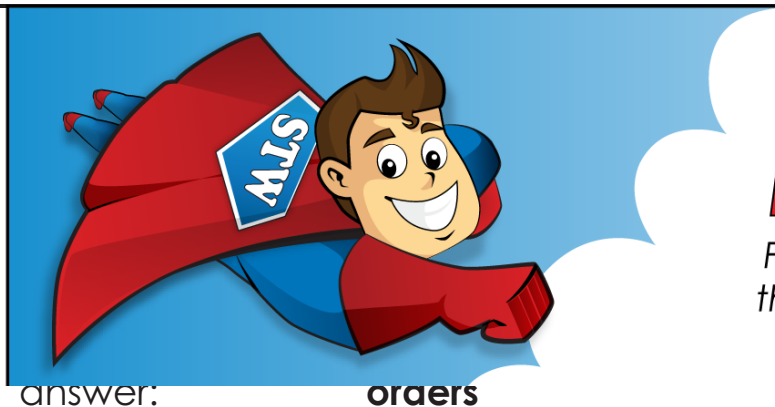

Preview

Please log in to download the printable version of this worksheet.

answer: _____ **orders**

_____

Find the area of the rectangle.

9 in.

5 in.

Area = _____ **square inches**

183 _____

368 _____

8,741 _____

Name: _____

Daily Math Practice

D

007

Math Buzz

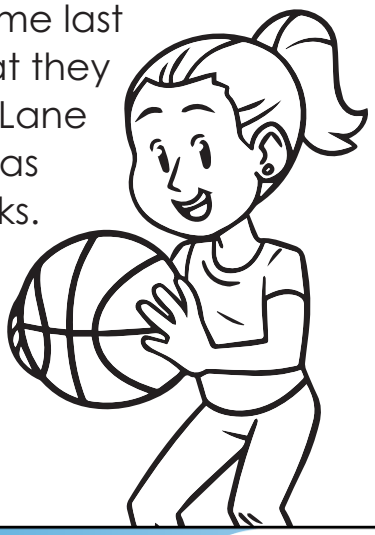

The Harris Hawks basketball team scored 64 points in their game last night. The game before that they scored 57 points. The Palm Lane Panthers two game total was 34 points less than the Hawks. How many points did the Panthers score?

Show your work

Add. *Show your work*

Find the sum of 7,134 and 6,598.

_____

5,011 + 7,478 = _____

1,577

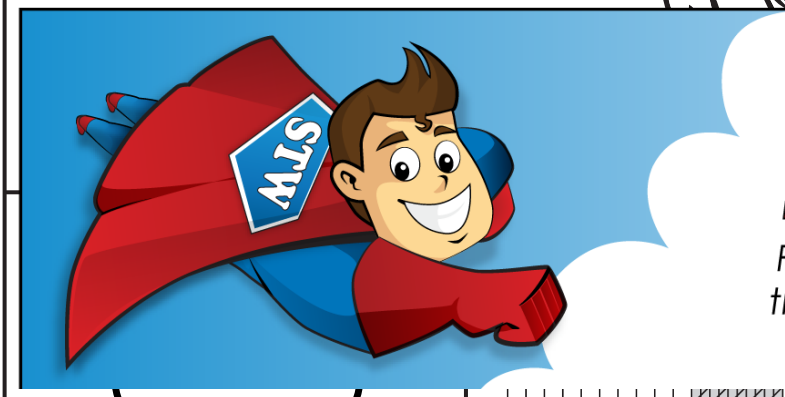

Preview

Please log in to download the printable version of this worksheet.

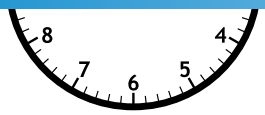

Start

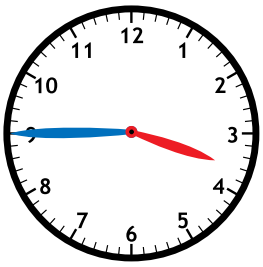

End

How much time has elapsed? _____

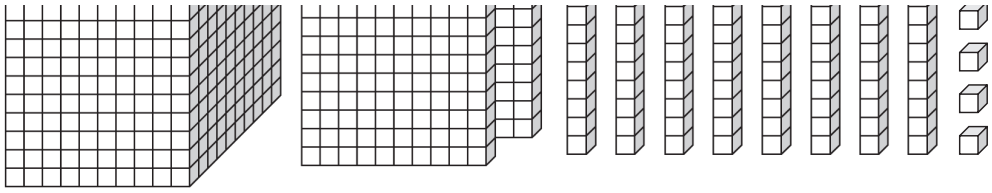

What number is shown? _____

Divide.

27 ÷ 3 = _____

32 ÷ 4 = _____

18 ÷ 3 = _____

36 ÷ 6 = _____

Name: _____

Daily Math Practice

D

008

Math Buzz

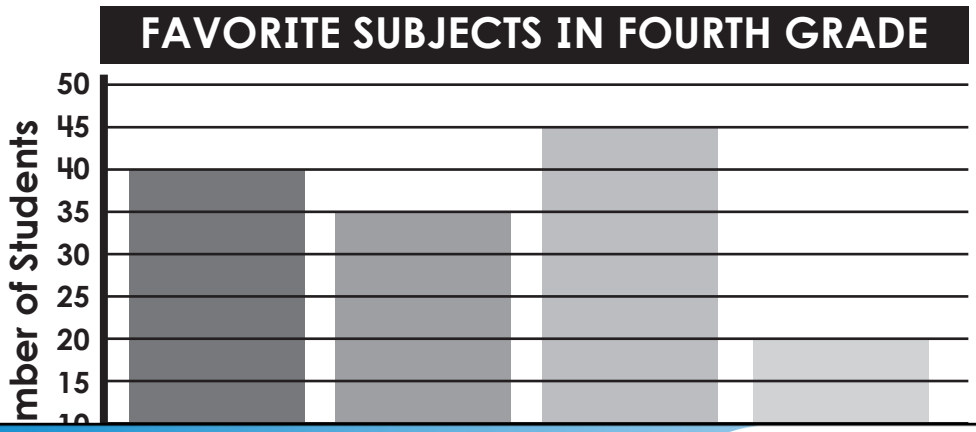

The fourth graders at Whitmore Elementary School voted for their favorite school subjects. Below is a graph that shows the results.

Divide.

42 ÷ 7 = _____

28 ÷ 7 = _____

64 ÷ 8 = _____

48 ÷ 8 = _____

81 ÷ 9 = _____

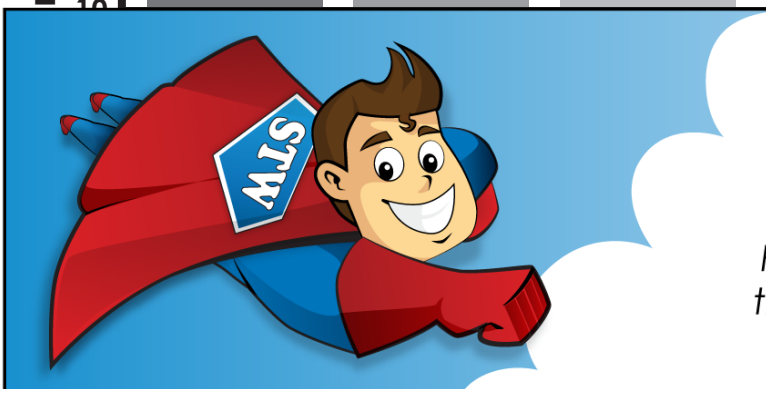

Preview

Please log in to download the printable version of this worksheet.

How many students voted in all? _____

How many more students voted for math than writing?

_____

2,351 _____

9,249 _____

Shade two eighths.

Shade one fourth.

Compare using >, <, =.

$\frac{2}{8}$ _____ $\frac{1}{4}$

Write the number in standard and expanded form.

seven thousand, six hundred ninety-four

standard: _____

expanded: _____

Name: _____

Daily Math Practice

D

009

Math Buzz

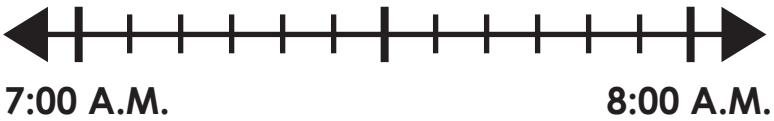

Dario got on the bus at 7:15 am. He arrived at school 25 minutes later. Use the number line to find what time Dario got to school.

End Time: _____

Write the number in standard and word form.

3,000 + 500 + 40 + 2

standard: _____

word: _____

_____

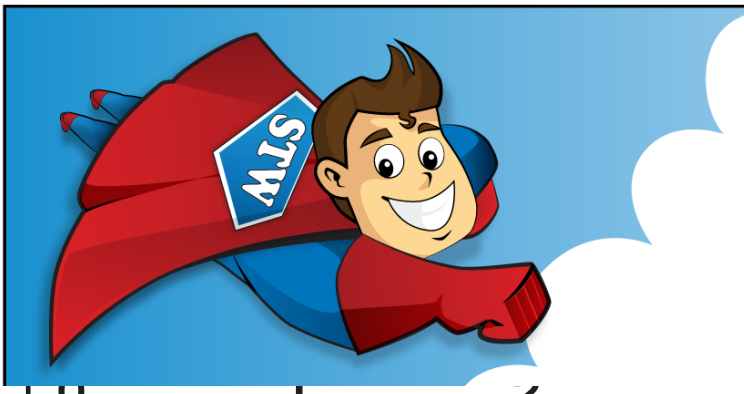

Preview

Please log in to download the printable version of this worksheet.

0 1 2 3 4 5 6

inches

answer: _____

Subtract. *Show your work*

Find the difference between 9,288 and 3,135.

_____

9,644 – 7,329 = _____

8,346
– 4,199

Solve.

8 x 7 = _____

7 x 8 = _____

56 ÷ 8 = _____

56 ÷ 7 = _____

Name: _____

Daily Math Practice

D

0010

Math Buzz

How many **vertices** does each shape have?

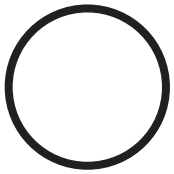

_____ **vertices**

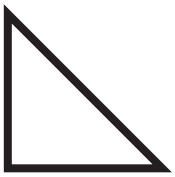

_____ **vertices**

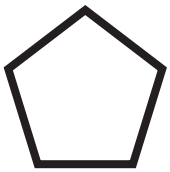

_____ **vertices**

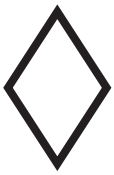

_____ **vertices**

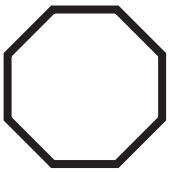

_____ **vertices**

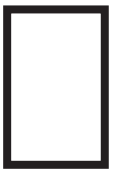

_____ **vertices**

Complete the table.

Rule: Multiply by 7

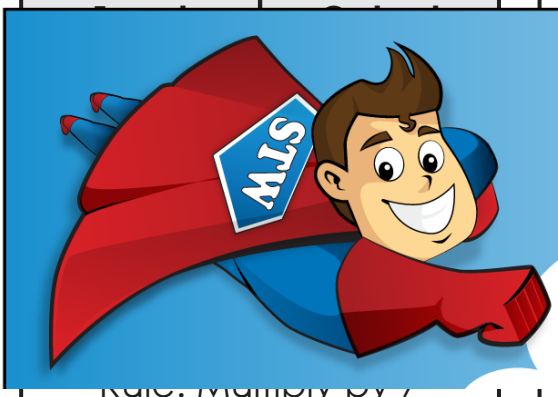

Write the number in word and expanded form.

Preview

Please log in to download the printable version of this worksheet.

There are 36 seats in the science lab. There are 9 tables and each table has an equal number of seats. Use the tape diagram to find how many seats are at each table in the science lab.

36

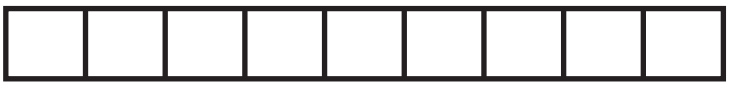

36 ÷ 9 = _____

There are _____ seats at each table.

Round each number.

	Nearest Ten	Nearest Hundred
687		
8,512		
3,456		

Math Buzz ANSWERS

Daily Math Practice
D
006-0010

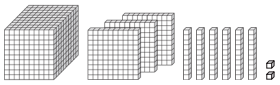

Count the blocks.

Thousands	Hundreds	Tens	Ones
1	3	6	2

What number is shown?
1,362

Divide.
7 ÷ 1 = 7
18 ÷ 2 = 9
40 ÷ 5 = 8
14 ÷ 2 = 7
90 ÷ 10 = 9

Avery works at a jewelry store and fulfills all of the online orders. This month there have been 1,509 orders. So far, Avery shipped 995 of the orders. How many orders does she have left to ship?
Show your work
1,509 − 995 = 514
answer: 514 orders

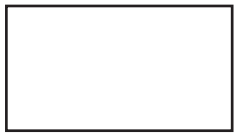

Find the area of the rectangle.

9 x 5 = 45
Area = 45 square inches

Round each number to the **nearest ten**.
45 50
183 180
368 370
8,741 8,740

The Harris Hawks basketball team scored 64 points in their game last night. The game before that they scored 57 points. The Palm Lane Panthers two game total was 34 points less than the Hawks. How many points did the Panthers score? Show your work
64 + 57 = 121
121 − 34 = 87

Add. Show your work
Find the sum of 7,134 and 6,598.
13,732
5,011 + 7,478 = 12,489

1 11
1,577
+ 2,987

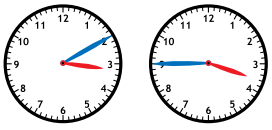

Start 3:10
End 3:45
3:45 − 3:10 = 0:35
How much time has elapsed?

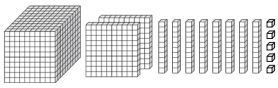

Count the blocks.

What number is shown?
1,285

Divide.
27 ÷ 3 = 9
18 ÷ 3 = 6
32 ÷ 4 = 8

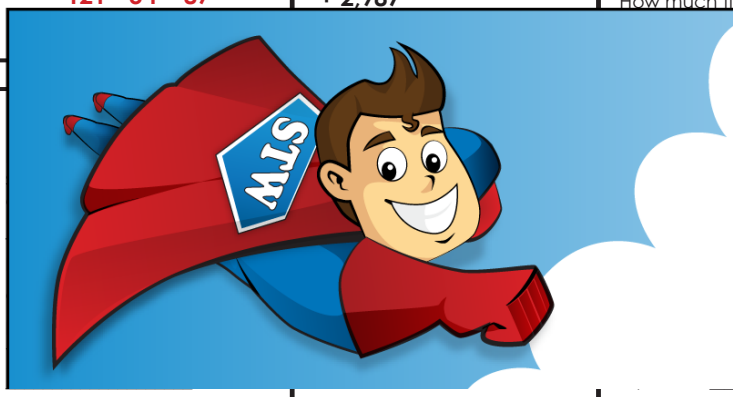

Preview
Please log in to download the printable version of this worksheet.

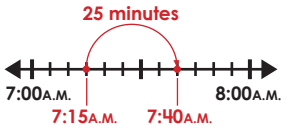

Dario got on the bus at 7:15 am. He arrived at school 25 minutes later. Use the number line to find what time Dario got to school.

End Time: 7:40 a.m.

Write the number in standard and word form.
3,000 + 500 + 40 + 2
standard: 3,542
word: three thousand, five hundred forty-two

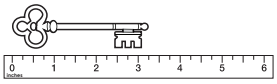

How long is the key?

answer: $3\frac{1}{4}$ inches

Subtract. Show your work
Find the difference between 9,288 and 3,135.
6,153
9,644 − 7,329 = 2,315

13
2 316
8,~~346~~
− 4,199
4,147

Solve.
8 x 7 = 56
7 x 8 = 56
56 ÷ 8 = 7
56 ÷ 7 = 8

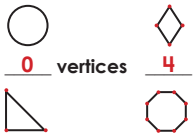

How many **vertices** does each shape have?

0 vertices
4 vertices
3 vertices
8 vertices
5 vertices
4 vertices

Complete the table.

Input	Output
4	28
5	35
6	42
7	49

Rule: Multiply by 7

Write the number in expanded and word form.
8,349
word: eight thousand, three hundred forty-nine
expanded: 8,000 + 300 + 40 + 9

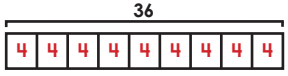

There are 36 seats in the science lab. There are 9 tables and each table has an equal number of seats. Use the tape diagram to find how many seats are at each table in the science lab.

36 ÷ 9 = 4
There are 4 seats at each table.

Round each number.

	Nearest Ten	Nearest Hundred
687	690	700
8,512	8,510	8,500
3,456	3,460	3,500