Name: _____

Daily Math Practice

C

056

Math Buzz

Solve.

9 x 1 = **5 x 0 =**

4 x 0 = **2 x 1 =**

7 x 1 = **6 x 0 =**

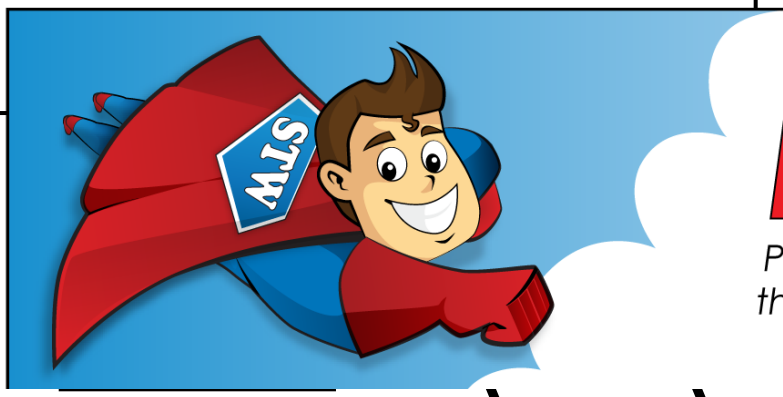

Kira works at the lemonade stand at the fair. She started the day with 4,015 lemons, and ended the day with 2,133 lemons. How many lemons did Kira use making lemonade?

Show your work

Preview

Please log in to download the printable version of this worksheet.

Circle the numbers that have a **9** in the tens place.

398 **1,239** **915** **7,192**

1,569 **297** **3,497** **8,719**

Find the sum.

372	259
156	868
+ 265	+ 504

Name: _____

Daily Math Practice

C

057

Math Buzz

There are 7 teams in the Jamestown Junior Basketball League. Each team has 6 players. How many players are in the league in all?

?

6	6	6	6	6	6	6

_____ x _____ = _____

answer: _____ **players**

Write the number in expanded and word form.

3,28U

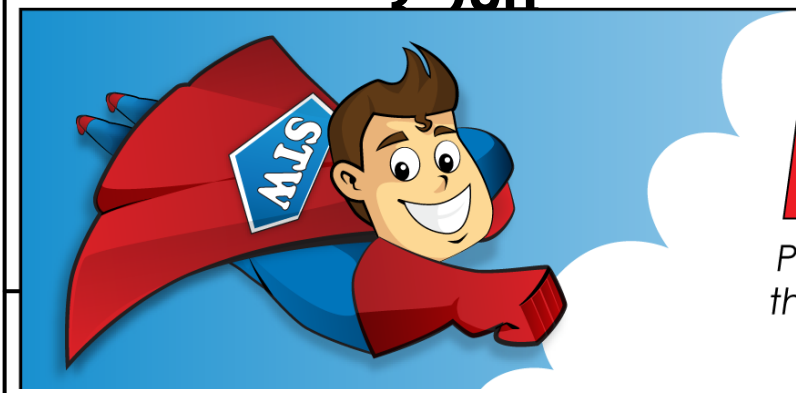

Samir has one twenty dollar bill, two five dollar bills, three one

Preview

Please log in to download the printable version of this worksheet.

3, _____, 9, _____, 15,

_____, 21, _____, 27, _____

answer: _____

Which is about 18 centimeters?

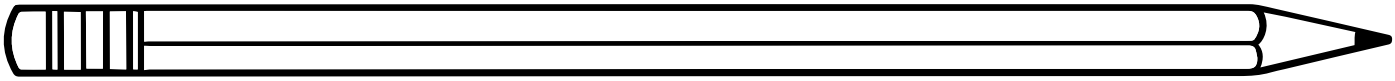

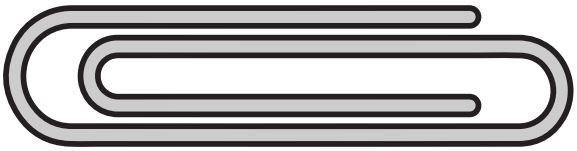

Name: _____

Daily Math Practice

C

058

Math Buzz

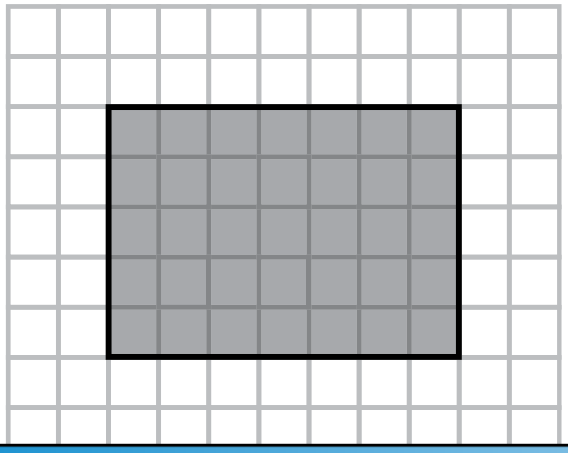

Count the square units to find the area of the shaded rectangle.

Circle the numbers that have a **4** in the hundreds place.

784 **5,456** **497** **1,564**

2,495 **462** **8,432** **4,351**

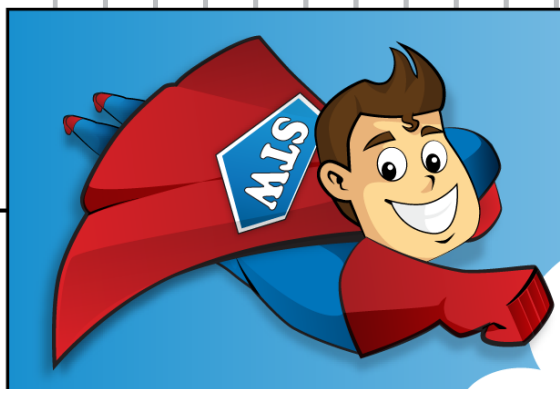

Fill in the missing multiples of 4.

4 12 20

Preview

Please log in to download the printable version of this worksheet.

When the sale was over, they had 23 baked goods left.

Show your work

How many baked goods did they start with? _____

How many baked goods did they sell? _____

Her class starts at 5:15 and it is 45 minutes long. What time does her class end? Draw the hands to show the end time.

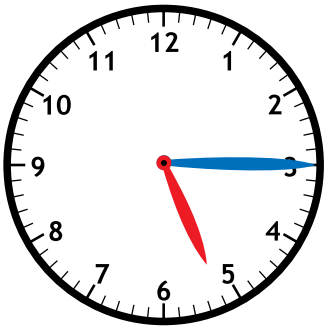

Start Time

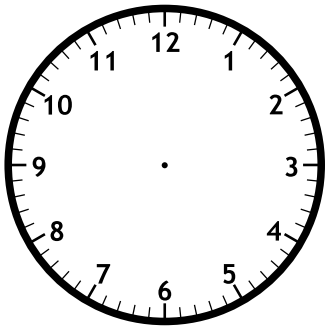

End Time

answer: _____

Name: _____

Daily Math Practice

C

059

Math Buzz

Write the number in expanded and word form.

8,062

expanded: _____

word: _____

_____

In September Pauly's Pizzeria sold 1,698 pizzas. In October, they sold 2,232 pizzas. How many pizzas did they sell in September and October combined?

Show your work

answer: _____ **pizzas**

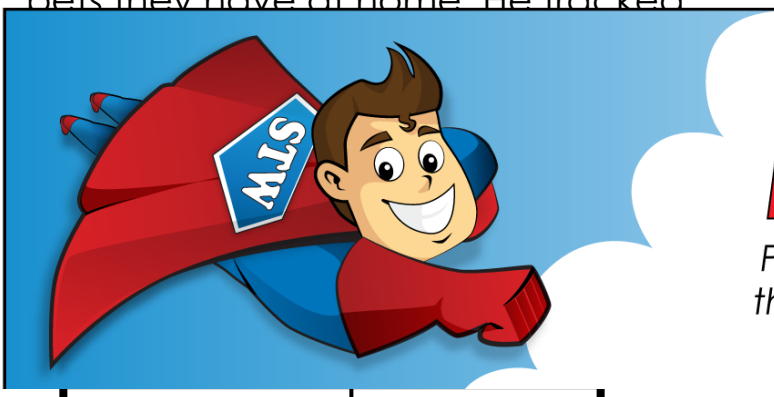

Mr. Moreno asked his class how many pets they have at home. He tracked

Number of Pets at Home

Preview

Please log in to download the printable version of this worksheet.

2	~~IIII~~ I
3	III
4	II

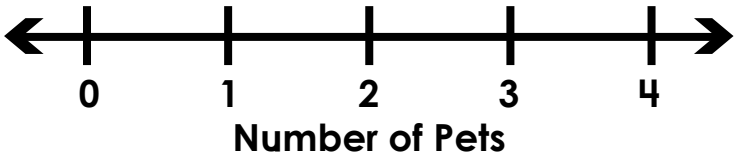

Which is about 8 pounds?

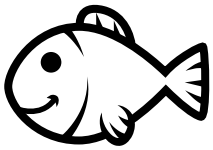

goldfish

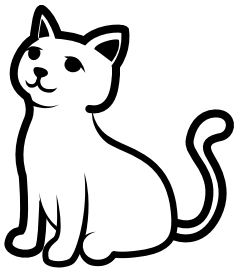

cat

Fill in the missing multiples of 6.

6, _____, 18, _____, 30,

_____, 42, _____, 54, _____

Name: _____

Daily Math Practice

C

060

Math Buzz

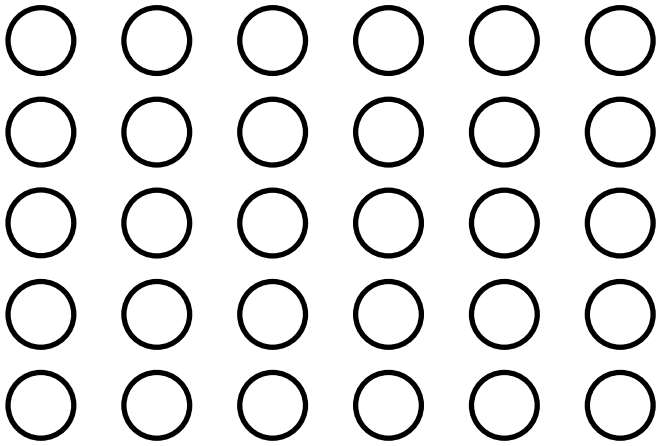

Use the array to find the product.

5 x 6 =

Jerry's Juice Stand

Very Berry.....$6

Tropical Twist.....$8

Peanut Butter Banana.....$10

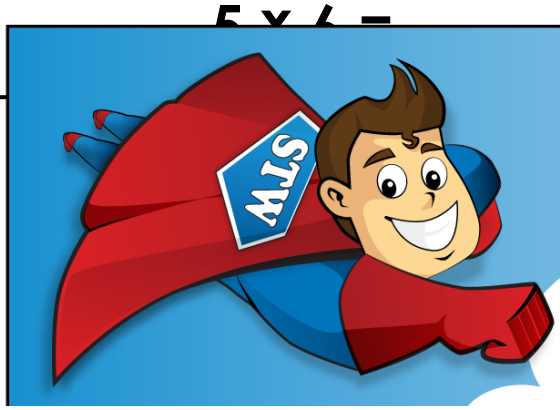

Shane went to Jerry's Juice Stand. He ordered 1 tropical twist smoothie and 1 very berry smoothie. He gave the cashier $20. How much change

Preview

Please log in to download the printable version of this worksheet.

7,321 6,547 7,124 7,096

answer: _____

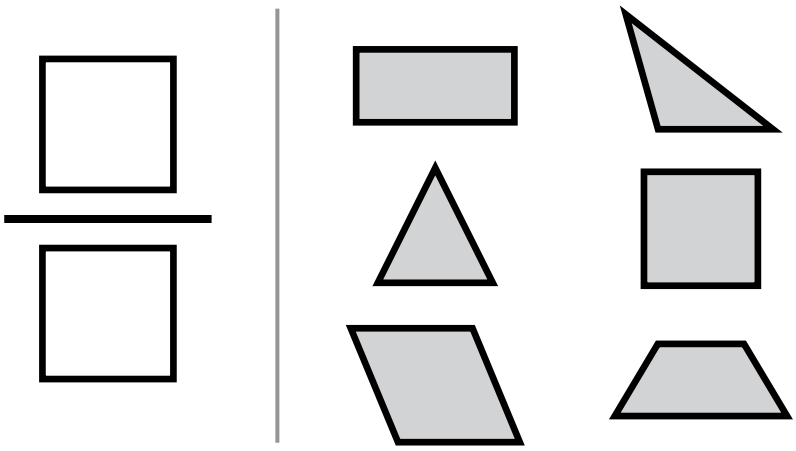

What fraction of the shapes have 4 corners?

Complete the table.

Input	Output
514	
908	773
3,479	
6,276	

Rule: Subtract 135

Math Buzz ANSWERS

Daily Math Practice C 056-060

Solve.

9 x 1 = 9 5 x 0 = 0

4 x 0 = 0 2 x 1 = 2

7 x 1 = 7 6 x 0 = 0

3 x 0 = 0 8 x 1 = 8

Kira works at the lemonade stand at the fair. She started the day with 4,015 lemons, and ended the day with 2,133 lemons. How many lemons did Kira use making lemonade?

Show your work

4,015 – 2,133 = 1,882

answer: 1,882 lemons

How many right angles does each quadrilateral have?

4 right angles

0 right angles

0 right angles

4 right angles

Circle the numbers that have a **9** in the tens place.

398 1,239 915 7,192

1,569 297 3,497 8,719

Find the sum.

1 1	1 2
372	259
156	868
+ 265	+ 504
793	1,631

There are 7 teams in the Jamestown Junior Basketball League. Each team has 6 players. How many players are in the league in all?

Show your work

?						
6	6	6	6	6	6	6

7 x 6 = 42

Write the number in expanded and word form.

3,294

expanded:

3,000 + 200 + 90 + 4

word: three thousand, two hundred ninety-four

Samir has one twenty dollar bill, two five dollar bills, three one dollar bills and 4 dimes. How much money does Samir have?

Show your work

$20 + $10 + $3 + 40¢ = $33.40

Fill in the missing multiples of 3.

3, 6, 9, 12, 15,

18, 21, 24, 27, 30

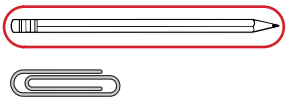

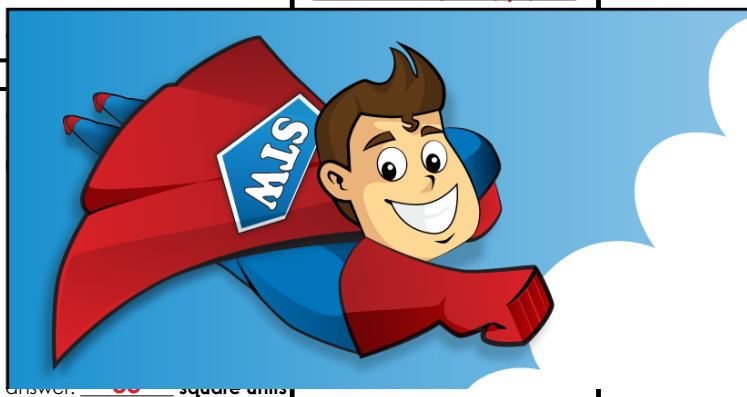

Which is about 18 centimeters?

Preview

Please log in to download the printable version of this worksheet.

120 – 23 = 97

Write the number in expanded and word form.

8,062

expanded:

8,000 + 60 + 2

word: eight thousand, sixty-two

In September Pauly's Pizzeria sold 1,698 pizzas. In October, they sold 2,232 pizzas. How many pizzas did they sell in September and October combined?

Show your work

1,698 + 2,232 = 3,930

answer: 3,930 pizzas

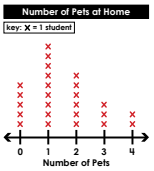

Mr. Moreno asked his class how many pets they have at home. He tracked their answers using a tally chart. Use his data to create a line plot.

Number of Pets	Number of Students
0	卌
1	卌 卌 IIII
2	卌 I
3	III
4	II

Which is about 8 pounds?

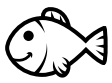

goldfish

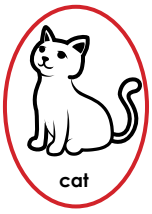

cat

Fill in the missing multiples of 6.

6, 12, 18, 24, 30,

36, 42, 48, 54, 60

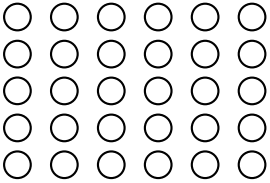

Use the array to find the product.

5 x 6 = 30

Shane went to Jerry's Juice Stand. He ordered 1 tropical twist smoothie and 1 very berry smoothie. He gave the cashier $20. How much change did Shane get back?

Show your work

Jerry's Juice Stand

Very Berry.....$6

Tropical Twist.....$8

Peanut Butter Banana.....$10

$8 + $6 = $14

$20 – $14 = $6

answer: $6

Circle the numbers that have a **7** in the thousands place.

8,765 7,623 1,457 782

7,321 6,547 7,124 7,096

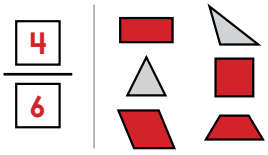

What fraction of the shapes have 4 corners?

$\frac{4}{6}$

$\frac{2}{3}$ also accepted

Complete the table.

Input	Output
514	379
908	773
3,479	3,344
6,276	6,141

Rule: Subtract 135