Name: _____

Daily Math Practice

B

056

Math Buzz

Compare using the words **is greater than**, **is less than**, or **is equal to**.

35 _____ **57**

54 _____ **45**

Add.

$$\begin{array}{r} 79 \\ +\ 8 \\ \hline \end{array} \qquad \begin{array}{r} 32 \\ +\ 5 \\ \hline \end{array}$$

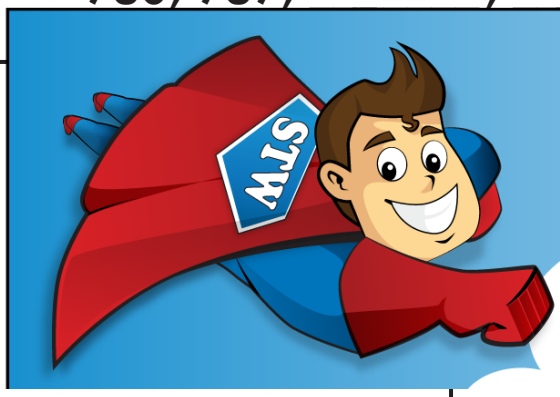

Count on by ones.

786, 787, _____, _____, _____, **791,** _____, _____

Preview

Please log in to download the printable version of this worksheet.

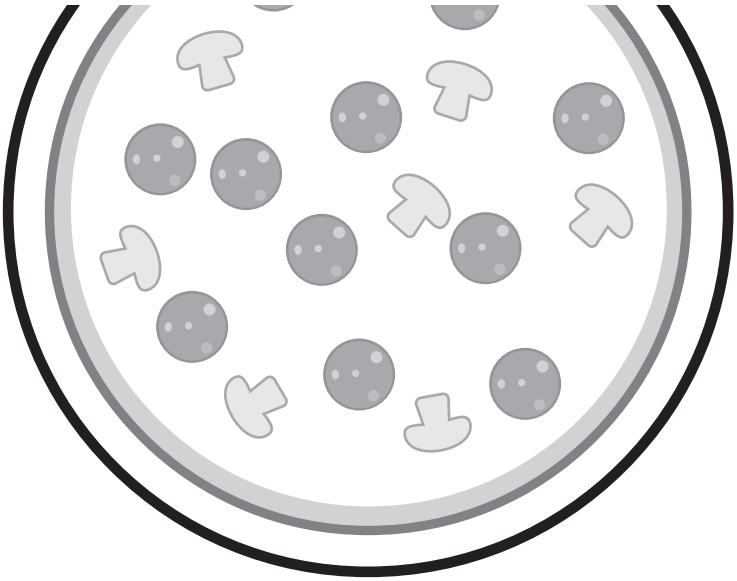

a. 2 **b.** 3 **c.** 4 **d.** 5

Name: _____

Daily Math Practice

B

057

Math Buzz

Circle two different ways to show the number **872**.

a. 800 + 70 + 2

b. two hundred seventy-eight

c. 200 + 70 + 8

d. eight hundred seventy-two

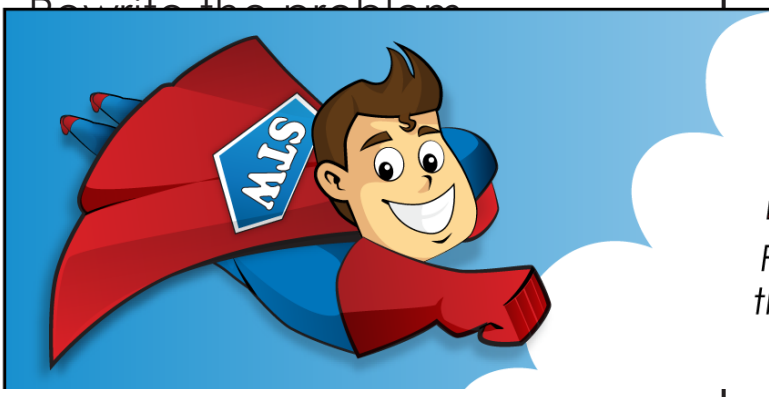

Rewrite the problem

There are 68 second graders and 76 third graders at Pinewood Elementary School. How many second and third grade students are there all together?

68	**76**
?	

Preview

Please log in to download the printable version of this worksheet.

Which is **not** the face of a rectangular prism?

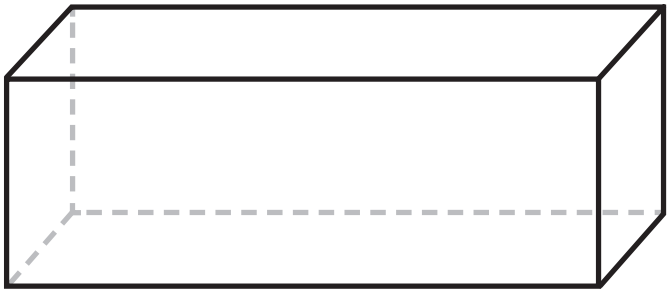

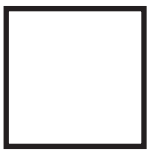

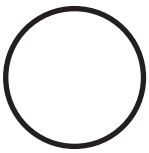

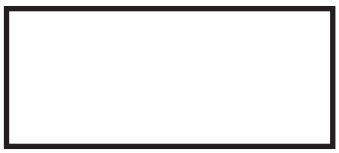

Solve.

463

Add 10

Subtract 10

Name: _____

Daily Math Practice

B

058

Math Buzz

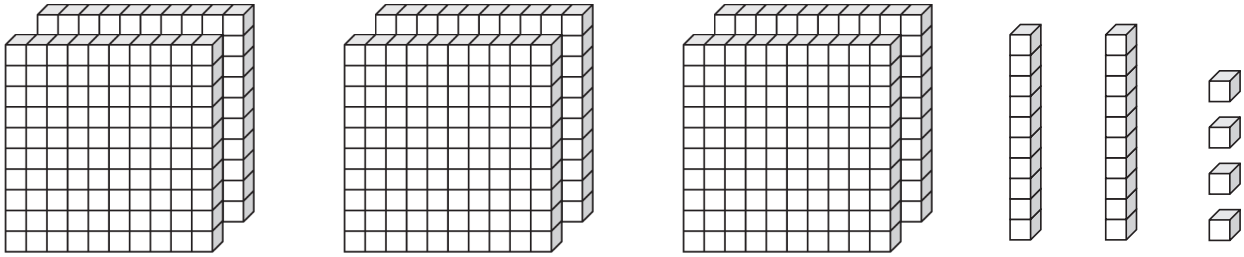

Circle the value of the underlined digit.

6<u>2</u>4

200 **20** **2**

Add

Add

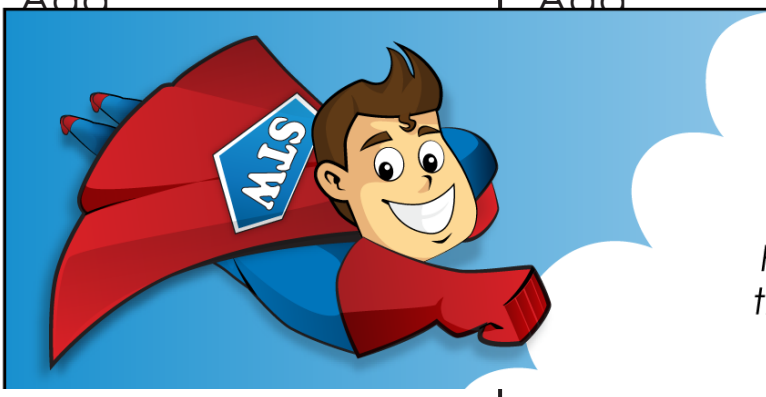

Match each clock with

Preview

Please log in to download the printable version of this worksheet.

There are 23 students in Ms. Jackson's class. 6 of them are in the school play. How many students are not in the play?

23	
6	?

_____ – _____ = _____

answer: _____ **students**

9:20

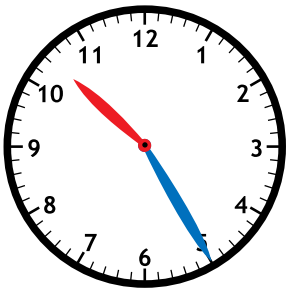

11:30

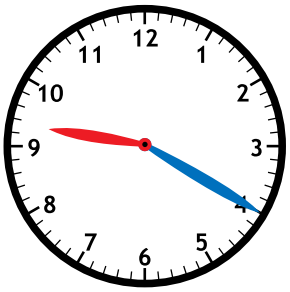

Name: _____

Daily Math Practice

B

059

Math Buzz

Circle two different ways to show the number **six hundred forty-eight**.

a. 468

b. 648

c. 600 + 40 + 8

d. 400 + 60 + 8

Draw more sides to complete the hexagon.

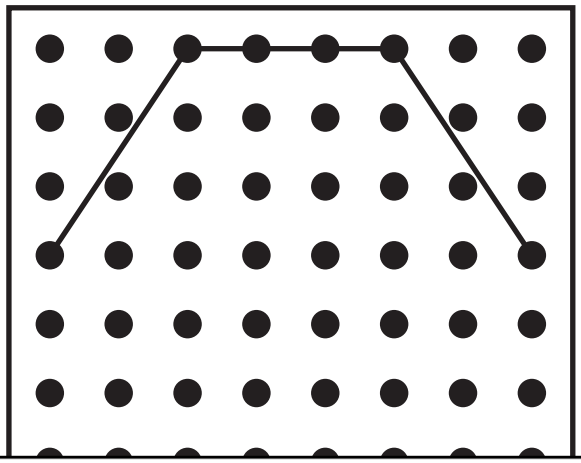

Evan checked the thermometer

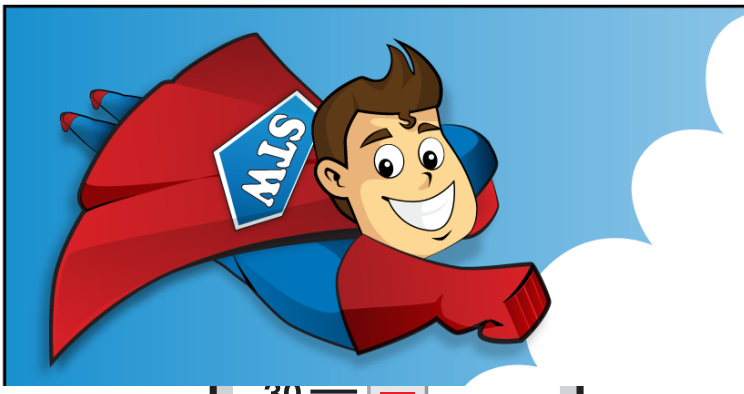

Preview

Please log in to download the printable version of this worksheet.

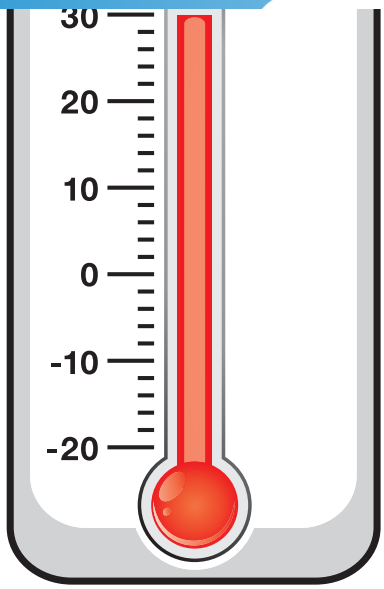

answer: _____ °C

Add 100	Subtract 100

Rewrite the problem.
Then find the difference.

66 − 3 = _____

Name: _____

Daily Math Practice

B

060

Math Buzz

Which tool should Franklin use to measure the height of his door?

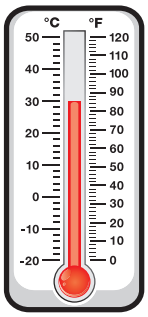

thermometer

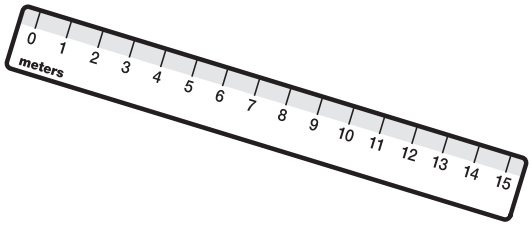

meter stick

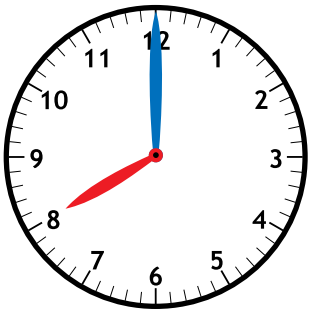

clock

Circle the value of the underlined digit.

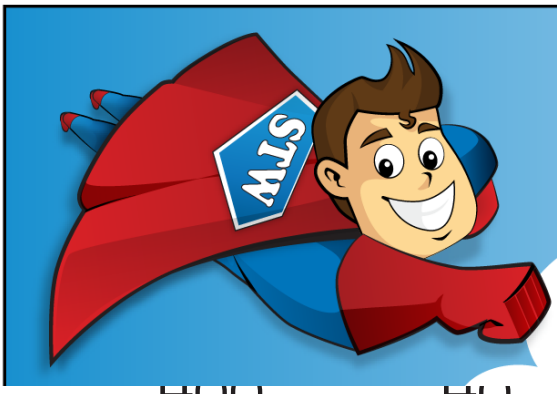

Solve.

Preview

Please log in to download the printable version of this worksheet.

400 40 4

Solve.

7 + 6 = _____ **13 – 7 = _____**

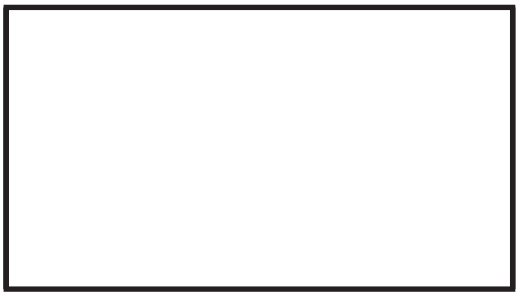

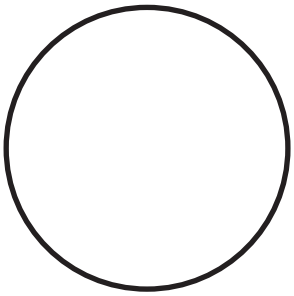

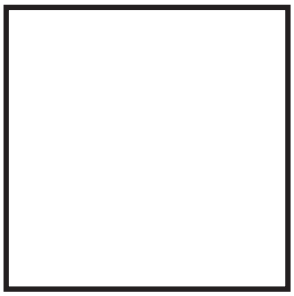

Draw lines to divide each shape into 3 equal parts.

Math Buzz ANSWERS

Daily Math Practice
B
056-060

Compare using the words **is greater than**, **is less than**, or **is equal to**.

35 is less than 57

54 is greater than 45

Add.

$$\begin{array}{r} {}^{1}79 \\ +\ 8 \\ \hline 87 \end{array} \qquad \begin{array}{r} 32 \\ +\ 5 \\ \hline 37 \end{array}$$

Count on by ones.

786, 787, 788, 789, 790, 791, 792, 793

Use an inch ruler to draw a line that is 3 inches tall.

Line drawn should measure 3 inches.

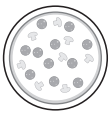

Mrs. Gerson cut her pizza into quarters. How many equal pieces of pizza does she have?

a. 2 b. 3 c. 4 d. 5

Circle two different ways to show the number **872**.

a. 800 + 70 + 2

b. two hundred seventy-eight

c. 200 + 70 + 8

d. eight hundred seventy-two

There are 68 second graders and 76 third graders at Pinewood Elementary School. How many second and third grade students are there all together?

68	76
?	

68 + 76 = 144

Rewrite the problem. Then find the difference.

89 − 7 = 82

$$\begin{array}{r} 89 \\ -\ 7 \\ \hline 82 \end{array}$$

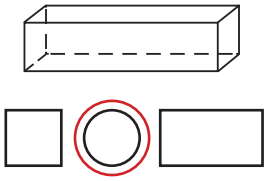

Which is **not** the face of a rectangular prism?

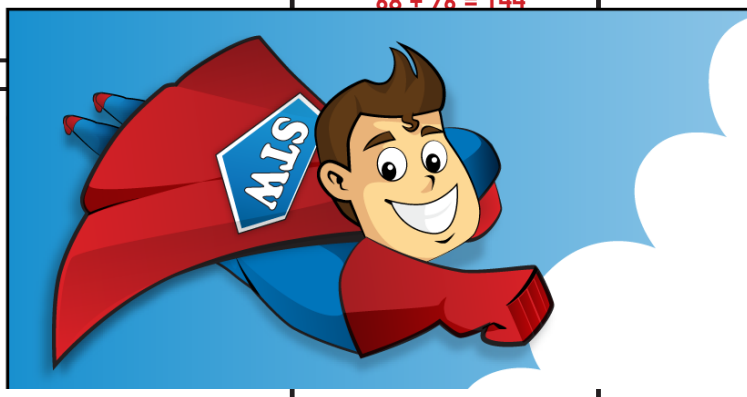

Solve.

463

Add 10	Subtract 10
473	453

Preview
Please log in to download the printable version of this worksheet.

answer: 17 students

Circle two different ways to show the number **six hundred forty-eight**.

a. 468

b. 648

c. 600 + 40 + 8

d. 400 + 60 + 8

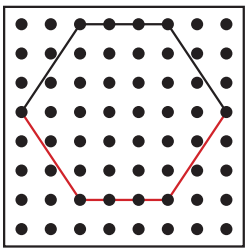

Draw more sides to complete the hexagon.

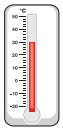

Evan checked the thermometer before jumping in the swimming pool. What is the temperature?

answer: 30 °C

Solve.

879

Add 100
979

Subtract 100
779

Rewrite the problem. Then find the difference.

66 − 3 = 63

$$\begin{array}{r} 66 \\ -\ 3 \\ \hline 63 \end{array}$$

Which tool should Franklin use to measure the height of his door?

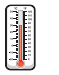

thermometer

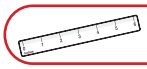

meter stick

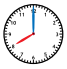

clock

Circle the value of the underlined digit.

708

800 80 8

440

400 40 4

Solve.

Add 91 and 6. 97

Find the sum of 27 and 4. 31

Solve.

7 + 6 = 13

13 − 7 = 6

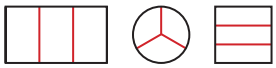

Draw lines to divide each shape into 3 equal parts.

Answers may vary.