Name: _____

Daily Math Practice

B

016

Math Buzz

Solve.

Add 18 and 6. _____

Find the sum of 10 and 20. _____

Fill in the numbers that make the number sentences true.

8 + 8 = 10 + _____

20 – _____ = 5 + 5

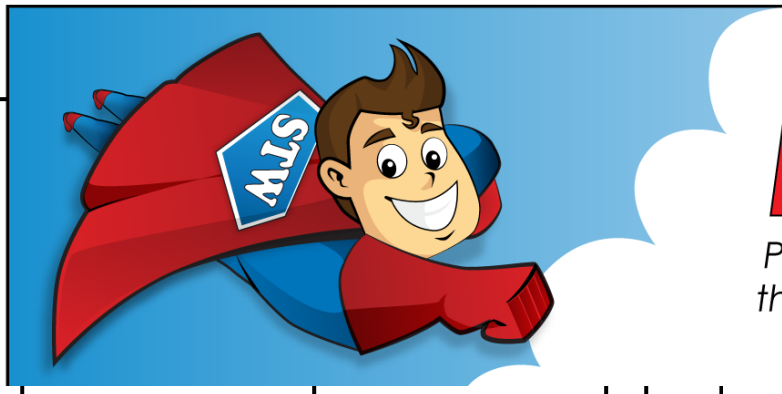

Count by ones.

Preview

Please log in to download the printable version of this worksheet.

1	5
2	10
3	15
4	20
5	

52	**25**	**56**
65	**15**	**35**
95	**51**	**53**

Name: _____

Daily Math Practice

B

017

Math Buzz

Add.

$$\begin{array}{r} 32 \\ +\ \ 6 \\ \hline \end{array} \qquad \begin{array}{r} 84 \\ +\ \ 3 \\ \hline \end{array}$$

Circle the correct name for each shape.

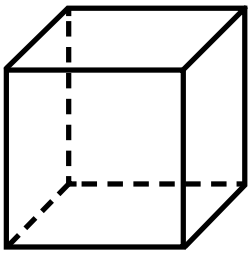

cone **cube** **sphere**

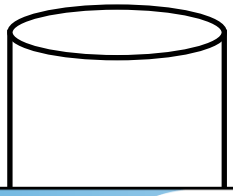

cube **sphere** **cylinder**

Circle the value of the underlined digit.

52

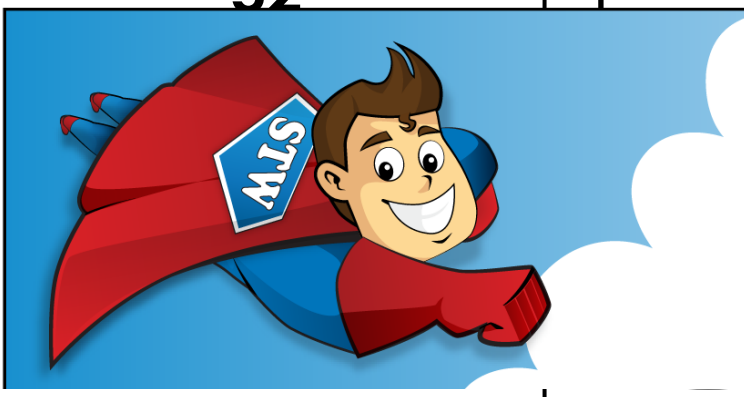

Preview

Please log in to download the printable version of this worksheet.

Write the numbers that are 1 more, 1 less, 10 more, and 10 less.

	67	

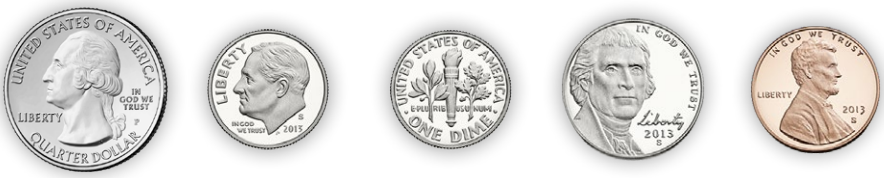

Find the total value of the coins.

_____ _____ _____ _____ _____

answer: _____ ¢

Name: _____

Daily Math Practice

B

018

Math Buzz

Fill in the missing numbers.

60 + _____ = 80

90 – _____ = 30

Count back by ones.

99, 98, 97, ____ , ____ , ____ ,

____ , ____ , ____ , ____ , ____

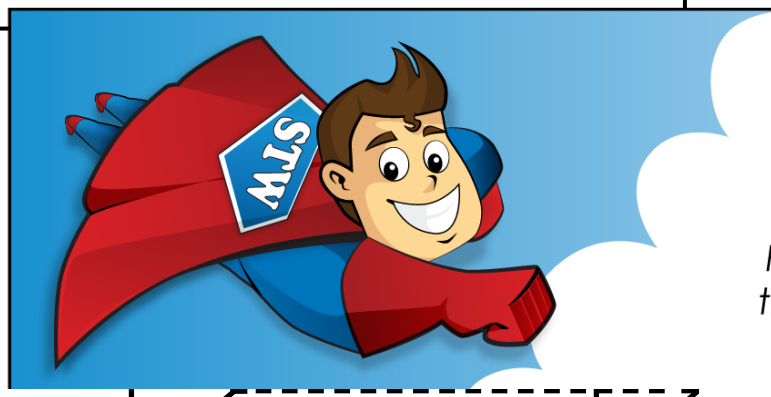

Marisol ran for 12 minutes. Then she walked for 4 minutes. How many minutes did Marisol exercise in all?

?	
12	4

_____ + _____ = _____

answer: _____ **minutes**

Preview

Please log in to download the printable version of this worksheet.

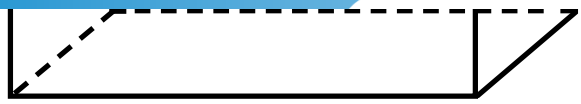

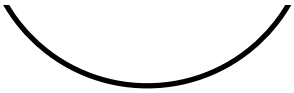

cube **rectangular prism** **cone** **cube** **cylinder** **sphere**

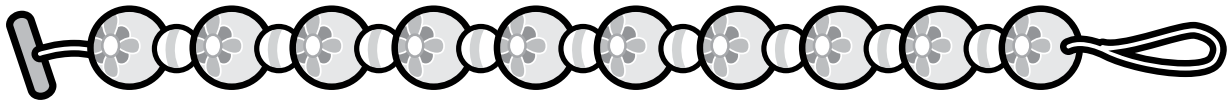

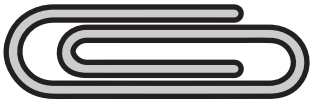

Estimate. About how many paper clips long is the bracelet?

answer: _____ **paper clips**

Name: _____

Daily Math Practice

B

019

Math Buzz

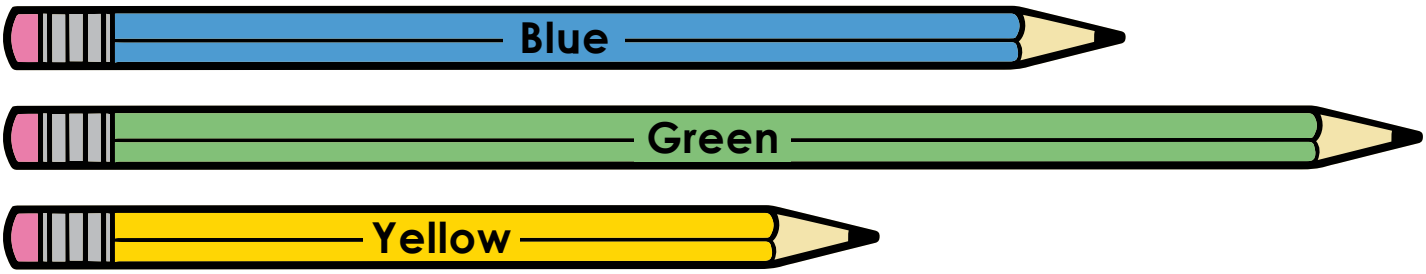

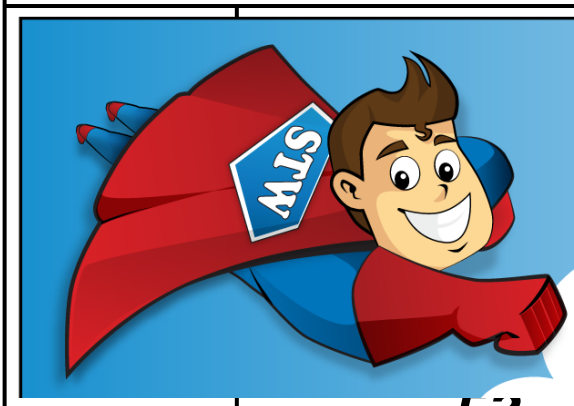

Circle the words that make the sentences true.

The blue pencil is **shorter** / **longer** than the yellow pencil.

The yellow pencil is **shorter** / **longer** than the green pencil.

Preview

Please log in to download the printable version of this worksheet.

53

30 3

Eddie brought 28 cupcakes to share for his birthday. He passed them out, and there were 3 left. How many cupcakes did Eddie pass out?

3	?
28	

_____ – _____ = _____

answer: _____ **cupcakes**

Name: _____

Daily Math Practice

B

020

Math Buzz

Add.

21 + 70 = ____ **____ = 48 + 20** **53 + 30 = ____**

Fill in the missing numbers.

4 tens 5 ones = _____ ones

_____ tens _____ ones = 68 ones

Circle groups of 10.

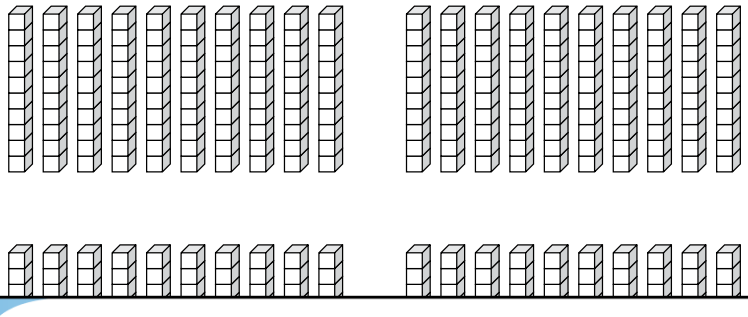

Read the schedule.

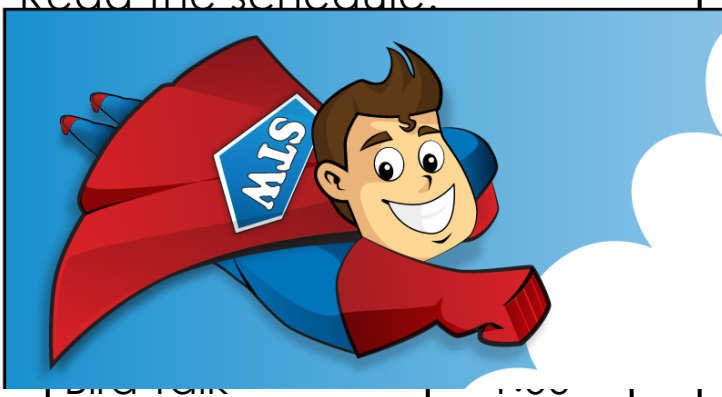

Preview

Please log in to download the printable version of this worksheet.

_____ tens = _____ hundreds

Draw hands on the clock to show what time the reptile show starts.

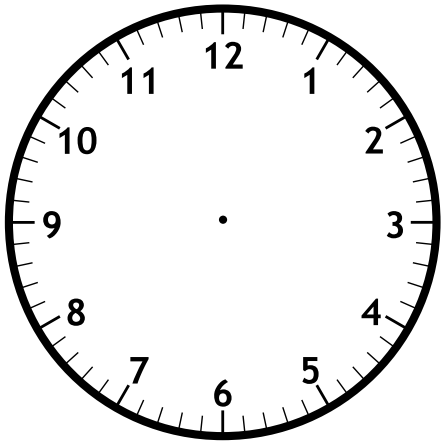

Draw lines to divide each shape into four equal parts.

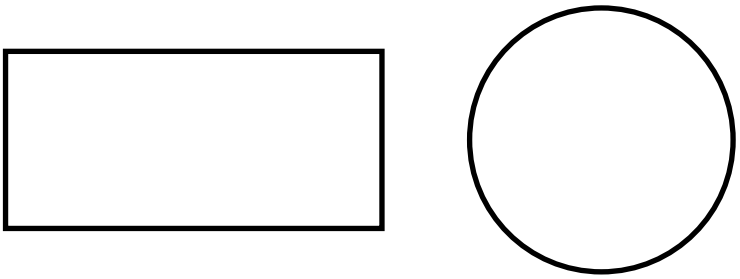

Math Buzz ANSWERS

Daily Math Practice
B
016-020

Solve.

Add 18 and 6. 24

Find the sum of 10 and 20. 30

Fill in the numbers that make the number sentences true.

8 + 8 = 10 + 6

20 – 10 **= 5 + 5**

Count by ones.

58, 59 **,** 60 **,** 61 **,**

62, 63 **, 64,** 65 **,**

66 **,** 67

Complete the table.

Number of Groups	Number of Students
1	5
2	10
3	15
4	20
5	25

Color the numbers that have a 5 in the ones place.

52	25	56
65	15	35
95	51	53

Add.

$$\begin{array}{r} 32 \\ +\ 6 \\ \hline 38 \end{array} \qquad \begin{array}{r} 84 \\ +\ 3 \\ \hline 87 \end{array}$$

Circle the value of the underlined digit.

52 — 20 — (2)

37 — (30) — 3

Circle the correct name for each shape.

cone (cube) sphere

cube sphere (cylinder)

Write the numbers that are 1 more, 1 less, 10 more, and 10 less.

	57	
66	67	68
	77	

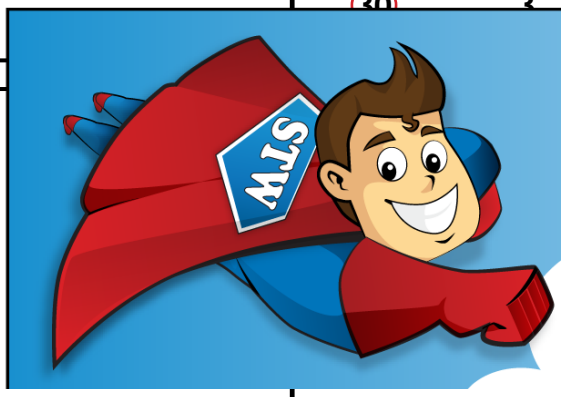

Find the total value of the coins.

25¢ 10¢ 10¢ 5¢ 1¢

Preview

Please log in to download the printable version of this worksheet.

answer: 10 **minutes**

answer: 1 **paper clips**

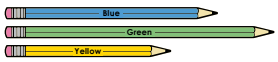

Circle the words that make the sentences true.

The blue pencil is **shorter** / (**longer**) than the yellow pencil.

The yellow pencil is (**shorter**) / **longer** than the green pencil.

Add.

$$\begin{array}{r} {}^{1} \\ 64 \\ +\ 8 \\ \hline 72 \end{array}$$

Circle the value of the underlined digit.

16 — (10) — 1

53 — 30 — (3)

Write the numbers that are 1 more, 1 less, 10 more, and 10 less.

	72	
81	82	83
	92	

Eddie brought 28 cupcakes to share for his birthday. He passed them out, and there were 3 left. How many cupcakes did Eddie pass out?

3	?
28	

28 – 3 = 25

answer: 25 **cupcakes**

Add.

21 + 70 = 91

68 **= 48 + 20**

53 + 30 = 83

Fill in the missing numbers.

4 tens 5 ones = 45 **ones**

6 **tens** 8 **ones = 68 ones**

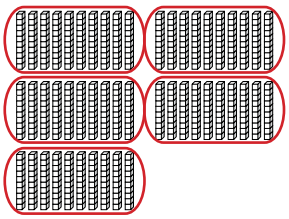

Circle groups of 10.

50 **tens =** 5 **hundreds**

Draw hands on the clock to show what time the reptile show starts.

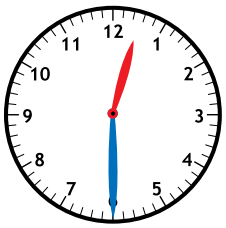

Draw lines to divide each shape into four equal parts.

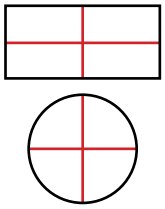

Answers may vary.