Name: _____

Daily Math Practice

B

131

Math Buzz

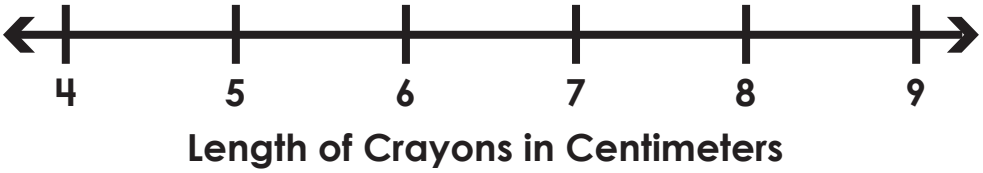

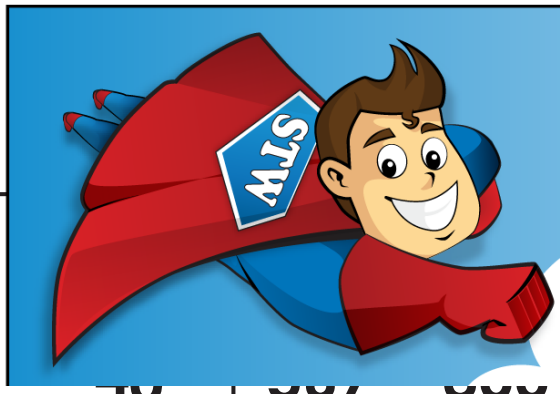

Use the data shown to complete the line plot.

Length of Crayons
8 centimeters
6 centimeters
4 centimeters
7 centimeters
9 centimeters
8 centimeters
5 centimeters
7 centimeters

key: X = 1 crayon

Preview

Please log in to download the printable version of this worksheet.

19
28
+ 12

_____

Count on by 100s from 81 to 981.

_____, _____, _____, _____, _____,

_____, _____, _____, _____, _____

Name: _____

Daily Math Practice

B

132

Math Buzz

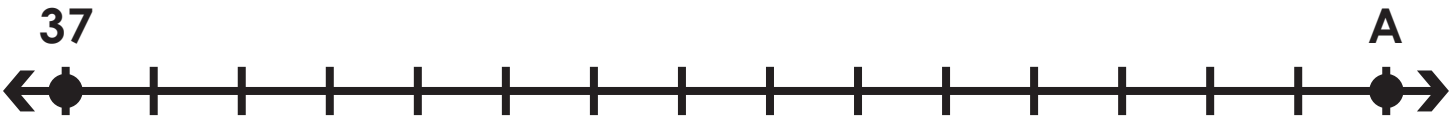

Each mark represents 1 more on the number line.

A = _____

Find the difference between the two endpoints. _____

Add.

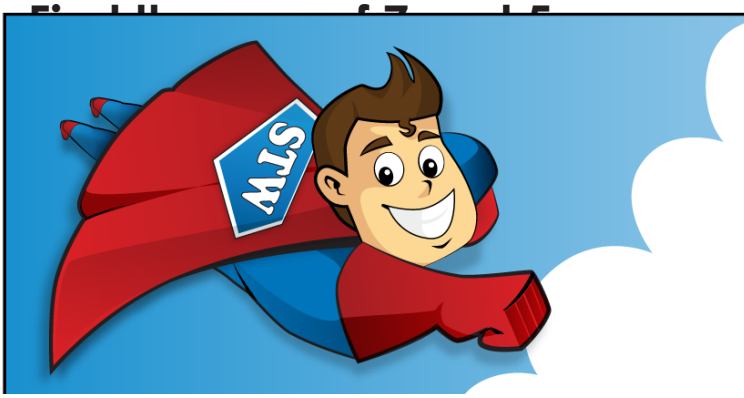

Choose the missing number.

Preview

Please log in to download the printable version of this worksheet.

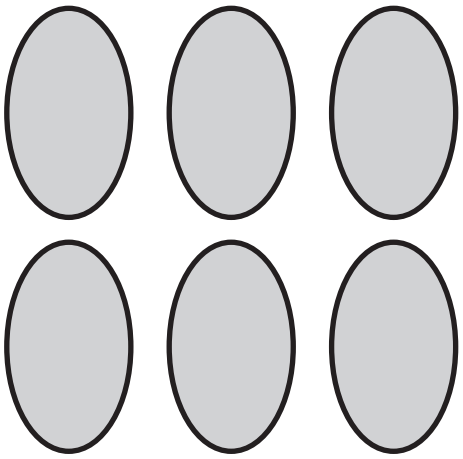

Mr. Fisher's class has recess at half past 12. Miss Allen's class has recess at 12:15. Mrs. Kane's class has recess at 12:30. Circle which two classes have recess at the same time.

Mr. Fischer

Miss Allen

Mrs. Kane

_____ rows of _____

_____ **+** _____ **=** _____

Name: _____

Daily Math Practice

B

133

Math Buzz

Subtract.

$$\begin{array}{r} 791 \\ -\ 508 \\ \hline \end{array}$$

Order the numbers from **least to greatest**.

583	**845**	**456**	**368**	**634**

_____ _____ _____ _____ _____

Identify the shaded area in each shape.
Circle the shape that shows 1 whole shaded.

_____ **half** _____ **halves**

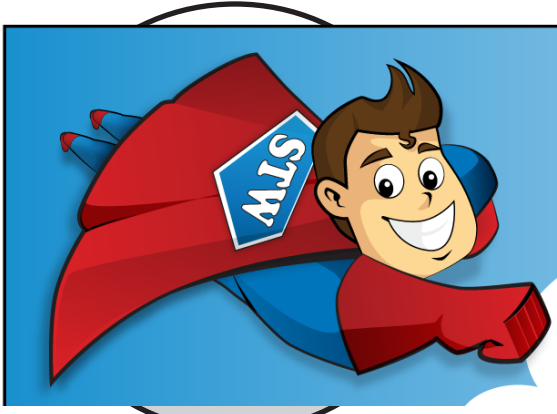

Which two coin amounts are equal to $1.00?

c. 100 pennies

d. 100 dimes

Preview

Please log in to download the printable version of this worksheet.

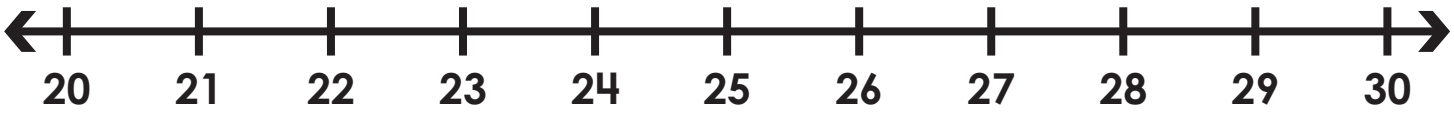

Mark 27 on the number line.

Circle the number 27 is closer to. **20** **30**

Name: _____

Daily Math Practice

B

134

Math Buzz

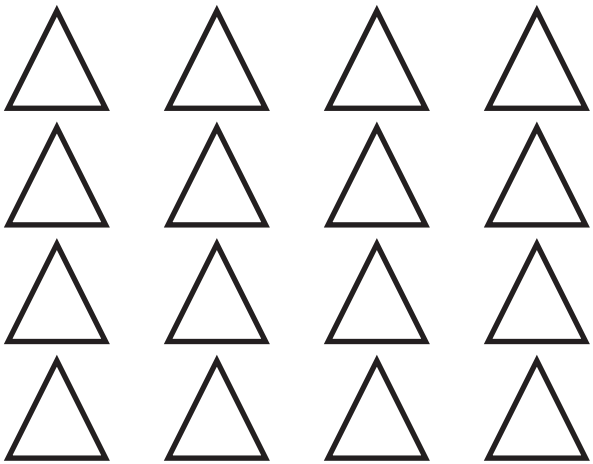

Complete the number sentence to find the total number of triangles.

_____ = 8 + 9

Add.

Combine 14 and 15.

_____

$$\begin{array}{r} 21 \\ +\ \ 7 \\ \hline \end{array}$$

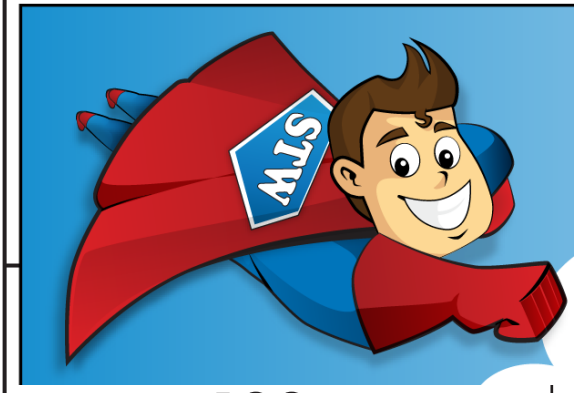

Colby's baseball game started at 11:00am and

Preview

Please log in to download the printable version of this worksheet.

100 ones = ____

a. 1 **b.** 10 **c.** 100

Start **End**

answer: _____ **hours**

Measure each line, in inches, then complete the sentence.

Line A = _____

Line B = _____

Line A is about _____ inches longer than **Line B**.

Name: _____

Daily Math Practice

B

135

Math Buzz

Solve each problem and tell if the sums are even or odd.

8 + 6 = _____

even + even = _____

3 + 9 = _____

odd + odd = _____

Solve.

Take 421 away from 657.

_____

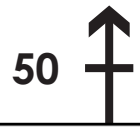

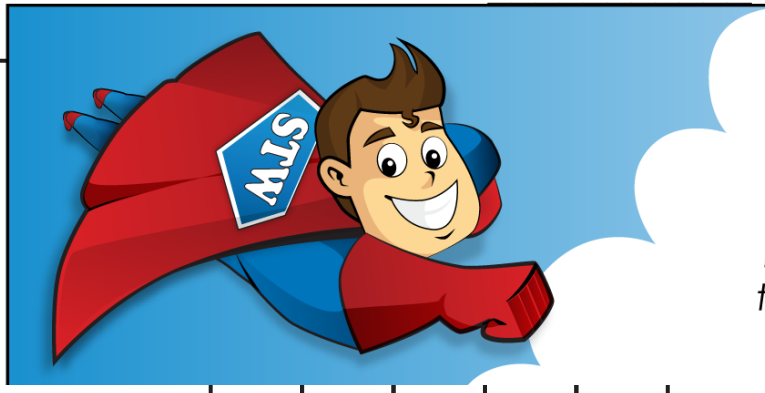

Mark 44 on the number line.

Preview

Please log in to download the printable version of this worksheet.

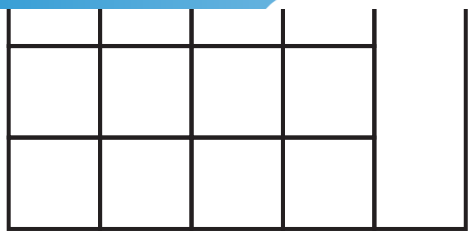

answer: _____ **blocks**

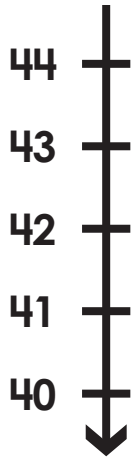

Ayla has $2.75, Grace has $5.25, and Tyler has $3.50. Order the amount of money they each have from **greatest to least**.

_____ _____ _____

Circle the number 44 is closer to?

40 **50**

Math Buzz ANSWERS

Daily Math Practice
B
131-135

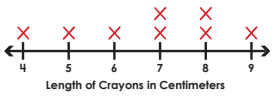

key: X = 1 crayon

How many crayons were 9 centimeters long?
1 crayon

How many crayons were there in all? **8**

Add.

$$\begin{array}{r} {\scriptstyle 1} \\ 40 \\ 19 \\ 28 \\ +\ 12 \\ \hline 99 \end{array}$$

Subtract.

567 – 300 = 267

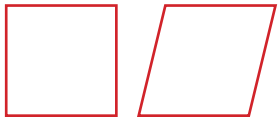

Draw and name a shape that has 4 equal sides and 4 angles.

square or rhombus

Count on by 100s from 81 to 981.

81, 181, 281, 381, 481, 581, 681, 781, 881, 981

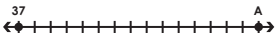

Each mark represents 1 more on the number line.

A = 52

Find the difference between the two endpoints.
15

Add.

Find the sum of 7 and 5.

12

29 = 23 + 6

$$\begin{array}{r} {\scriptstyle 1} \\ 11 \\ +\ 19 \\ \hline 30 \end{array}$$

Choose the missing number.

10 ones = ☐

a. 1 **b.** 10 **c.** 100

Mr. Fisher's class has recess at half past 12. Miss Allen's class has recess at 12:15. Mrs. Kane's class has recess at 12:30. Circle which two classes have recess at the same time.

Mr. Fischer
Miss Allen

Complete the number sentence to find the total number of ovals.

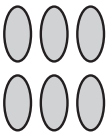

2 rows of 3

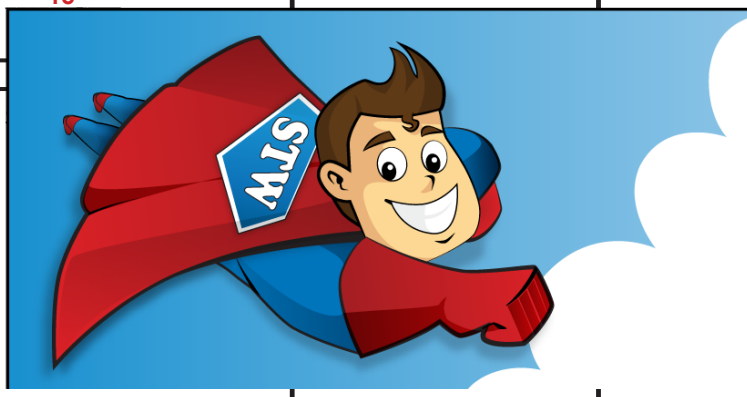

Preview

Please log in to download the printable version of this worksheet.

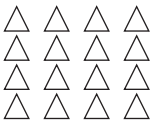

Complete the number sentence to find the total number of triangles.

4 rows of 4

4 + 4 + 4 + 4 = 16

Add.

Combine 14 and 15.

29

17 = 8 + 9

$$\begin{array}{r} 21 \\ +\ 7 \\ \hline 28 \end{array}$$

Choose the missing number.

100 ones = ☐

a. 1 **b.** 10 **c.** 100

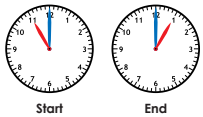

Colby's baseball game started at 11:00am and ended at 1:00pm. How long was Colby's baseball game?

answer: 2 **hours**

Measure each line, in inches, then complete the sentence.

Line A = 6 inches

Line B = 3 inches

Line A is about 3 inches longer than **Line B**.

Solve each problem and tell if the sums are even or odd.

8 + 6 = 14

even + even = even

3 + 9 = 12

odd + odd = even

Solve.

Take 421 away from 657. 236

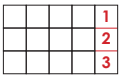

Eli wants to cover this rectangle with square blocks. Estimate how many more square blocks Eli needs to cover the whole rectangle.

answer: 3 **blocks**

Ayla has $2.75, Grace has $5.25, and Tyler has $3.50. Order the amount of money they each have from **greatest to least**.

$5.25 $3.50 $2.75

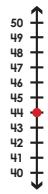

Mark 44 on the number line.

Circle the number 44 is closer to?

40 50