Name: _____

Daily Math Practice

B

101

Math Buzz

Add.

$$\begin{array}{r} 218 \\ +\ \ 7 \\ \hline \end{array}$$

$$\begin{array}{r} 153 \\ + \ 26 \end{array}$$

Isaac made a hexagon with crayons. He used one crayon for each side of the shape. How many crayons did Isaac use?

answer: _____ **crayons**

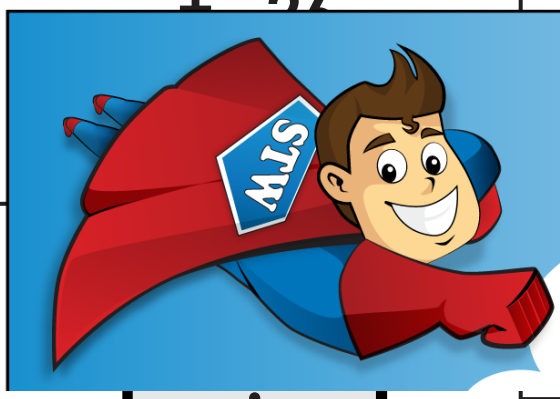

Match the numbers.

Preview

Please log in to download the printable version of this worksheet.

10 minutes after 5

50 minutes after 2

25 minutes after 10

Ona has 30 smiley face stickers. She used 7 stickers to decorate her notebook. How many stickers does Ona have left?

answer: _____ **stickers**

Is the total number of stickers Ona has left **even** or **odd**? _____

Name: _____

Daily Math Practice

B

102

Math Buzz

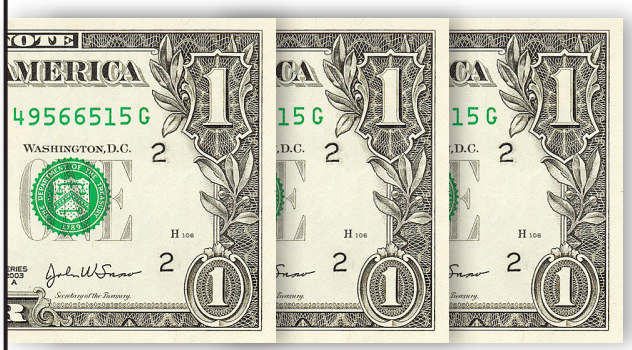

Find the total value of the money shown.

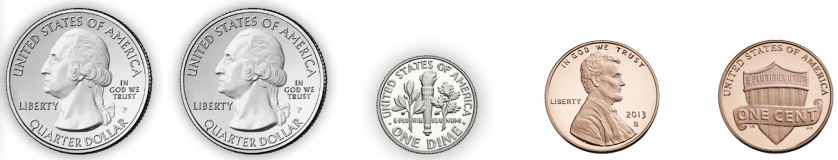

_____ _____ _____ _____ _____ _____ _____ _____

answer: _____

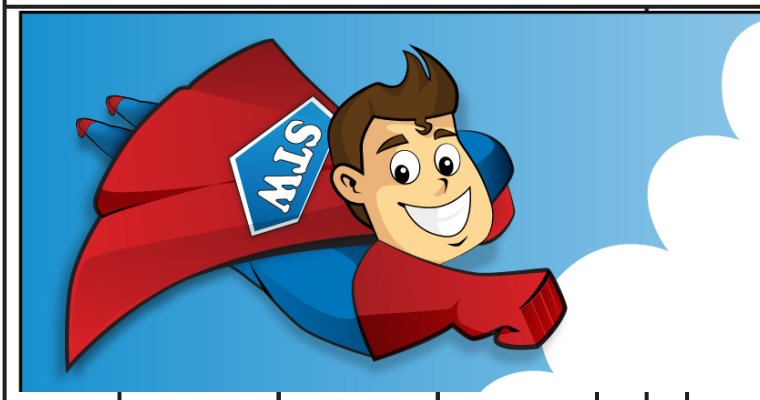

Preview

Please log in to download the printable version of this worksheet.

Rule: Add 100

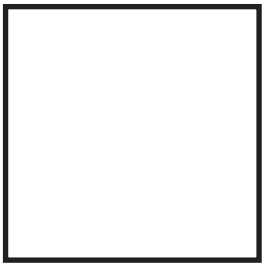

Draw lines to show 2 rows and 2 columns.

total: _____ **squares**

Use the times to complete each sentence.

1:05 p.m.	**8:20 a.m.**	**4:40 p.m.**

Bella got to school at _____.

Her class took a Spelling test at _____.

After school, Bella worked on her Science fair project till _____.

Name: _____

Daily Math Practice

B

103

Math Buzz

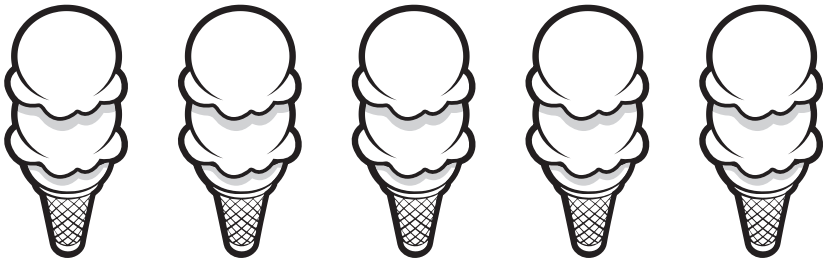

The Jones family ordered 5 ice cream cones with 2 scoops of ice cream on each. How many scoops of ice cream are there in all?

+ + + + =

Which number sentence is true?

a. 92 > 95

b. 92 < 95

c. 92 = 95

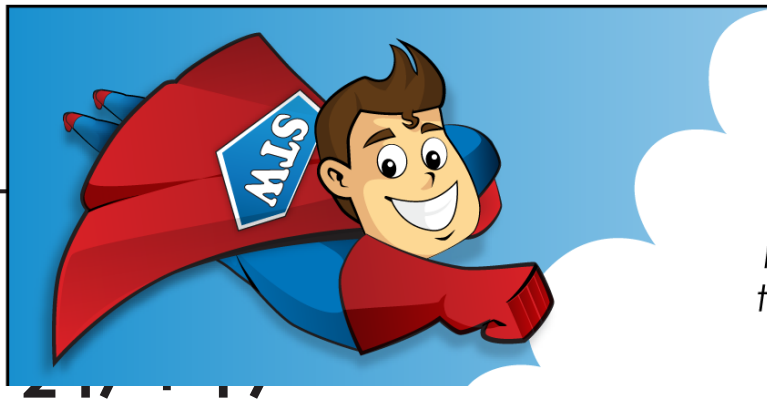

Subtract.

Preview

Please log in to download the printable version of this worksheet.

_____ = 321 + 8

$$\begin{array}{r} 48 \\ -\ 12 \\ \hline \end{array}$$

Which object has 6 faces?

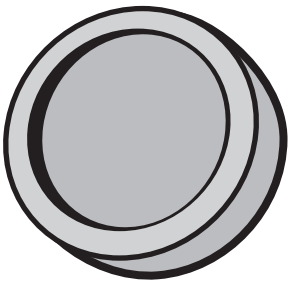

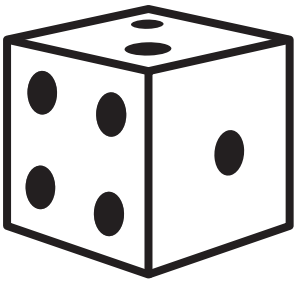

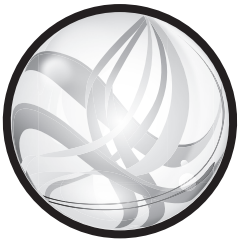

$$\begin{array}{r} 71 \\ -\ 29 \\ \hline \end{array}$$

Name: _____

Daily Math Practice
B
104

Math Buzz

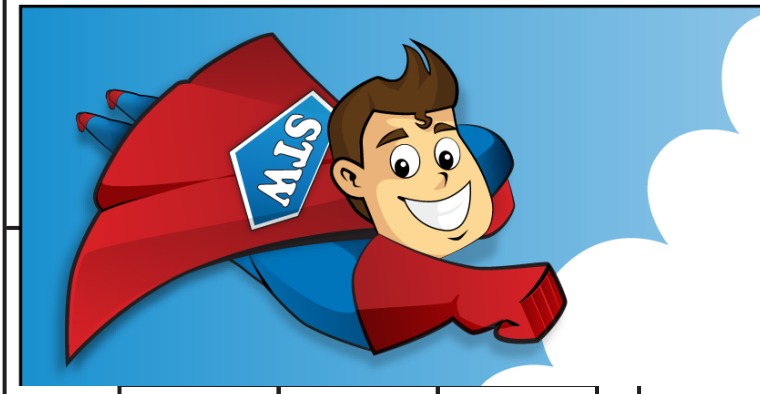

Mrs. Carden's class voted for their favorite hobby. Use the data from the tally chart to complete the picture graph and answer the questions.

Favorite Hobbies	
Arts & Crafts	𝍸
Games	𝍸 I
Reading	IIII
Sports	𝍸 II

Favorite Hobbies	
Arts & Crafts	
Games	☺ ☺ ☺ ☺ ☺ ☺
Reading	☺ ☺ ☺ ☺
Sports	☺ ☺ ☺ ☺ ☺ ☺ ☺

Each ☺ = 1 student

Which hobby had less than 5 votes? _____

Preview

Please log in to download the printable version of this worksheet.

	2	1	6
−			8

46 63 29 52 34

_____ _____ _____ _____ _____

Add.

$$\begin{array}{r} 37 \\ 13 \\ +\ 22 \\ \hline \end{array}$$

Quinn has two pieces of paper that are the same size. She divides each piece into halves. What are two different ways Quinn can divide the pieces of paper?

Name: _____

Daily Math Practice

B

105

Math Buzz

Complete the table.

In	Out
657	
804	
745	645

Solve.

Add 189 and 6. _____

Find the sum of 273 and 32. _____

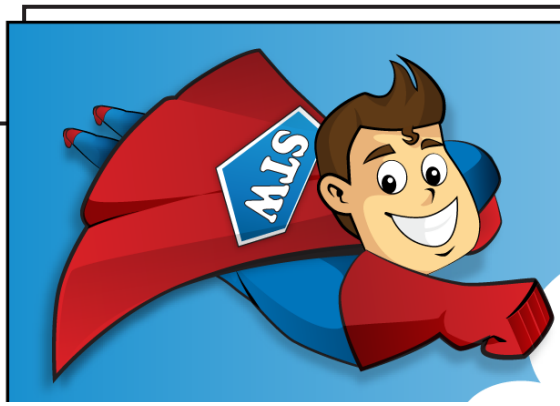

Felix spent 30 minutes cleaning his room. It took him 7 minutes to make his

Preview

Please log in to download the printable version of this worksheet.

answer: _____ **minutes**

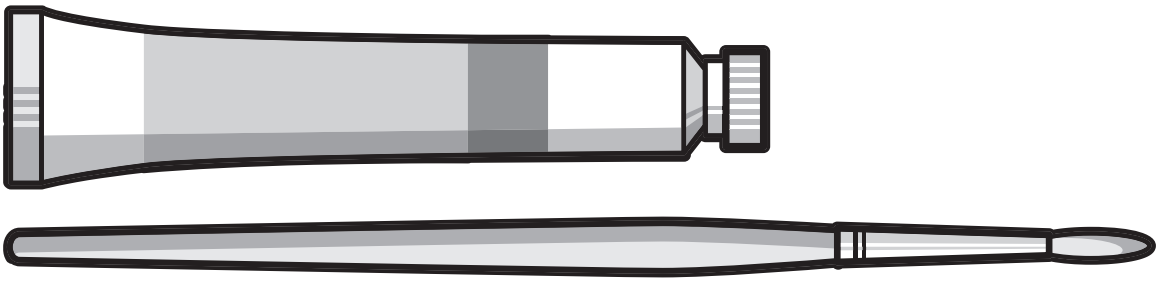

The tube of paint is about 10 centimeters long. Circle the best estimate for the length of the paint brush.

a. 5 centimeters **b.** 10 centimeters **c.** 15 centimeters

Math Buzz ANSWERS

Daily Math Practice
B
101 - 105

Subtract.

$$\begin{array}{r} {}^{1}\,218 \\ +\ \ 7 \\ \hline 225 \end{array} \qquad \begin{array}{r} 153 \\ +\ 26 \\ \hline 179 \end{array}$$

Isaac made a hexagon with crayons. He used one crayon for each side of the shape. How many crayons did Isaac use?

answer: 6 crayons

Match the numbers.

904 — 90 + 4
94 — four hundred ninety
490 — 9 hundreds 4 ones

Fill in the times shown.

5:10 — 10 minutes after 5
2:50 — 50 minutes after 2
10:25 — 25 minutes after 10

Ona has 30 smiley face stickers. She used 7 stickers to decorate her notebook. How many stickers does Ona have left?

30 – 7 = 23

answer: 23 stickers

Is the total number of stickers Ona has left **even** or **odd**?

odd

Find the total value of the money shown.

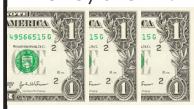

$1.00 $2.00 $3.00

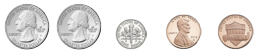

$3.25 $3.50 $3.60 $3.61 $3.62

Subtract.

	Hundreds	Tens	Ones
	1	7	6
–			3
	1	7	3

Complete the table.

In	548	650	495
Out	648	750	595

Rule: Add 100

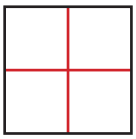

Draw lines to show 2 rows and 2 columns.

total: 4 squares

Use the times to complete each sentence.

1:05 p.m. 8:20 a.m. 4:40 p.m.

Bella got to school at 8:20 a.m.

Her class took a Spelling test at 1:05 p.m.

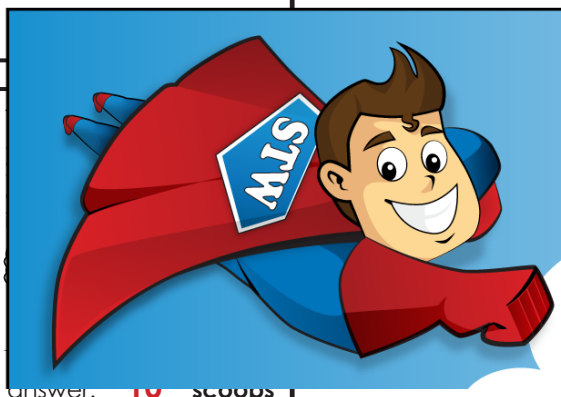

After school, Bella worked on her Science fair project till

Preview

Please log in to download the printable version of this worksheet.

answer: 10 scoops

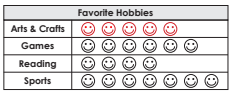

Which hobby had less than 5 votes? Reading

Which hobby had more votes than Games?

Sports

How many students voted in all? 22

Subtract.

	Hundreds	Tens	Ones
	2	~~1~~ 0	~~6~~ 16
–			8
	2	0	8

Order the numbers from **least to greatest**.

46 63 29 52 34

29 34 46 52 63

Add.

$$\begin{array}{r} {}^{1}\,37 \\ 13 \\ +\ 22 \\ \hline 72 \end{array}$$

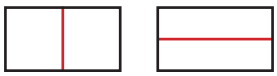

Quinn has two pieces of paper that are the same size. She divides each piece into halves. What are two different ways Quinn can divide the pieces of paper?

Answers may vary.

Complete the table.

In	Out
657	557
804	704
745	645

Rule: Subtract 100

Solve.

Add 189 and 6. 195

Find the sum of 273 and 32. 305

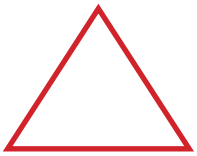

Draw a shape that has three angles.

Answers may vary.

Felix spent 30 minutes cleaning his room. It took him 7 minutes to make his bed and 10 minutes to put away his clothes. He spent the rest of the time cleaning up his toys. How long did it take Felix to clean up his toys?

10 + 7 = 17 30 – 17 = 13

answer: 13 minutes

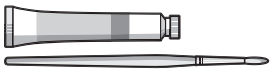

The tube of paint is about 10 centimeters long. Circle the best estimate for the length of the paint brush.

a. 5 centimeters
b. 10 centimeters
c. 15 centimeters