Name: _____

Let's Count Coins

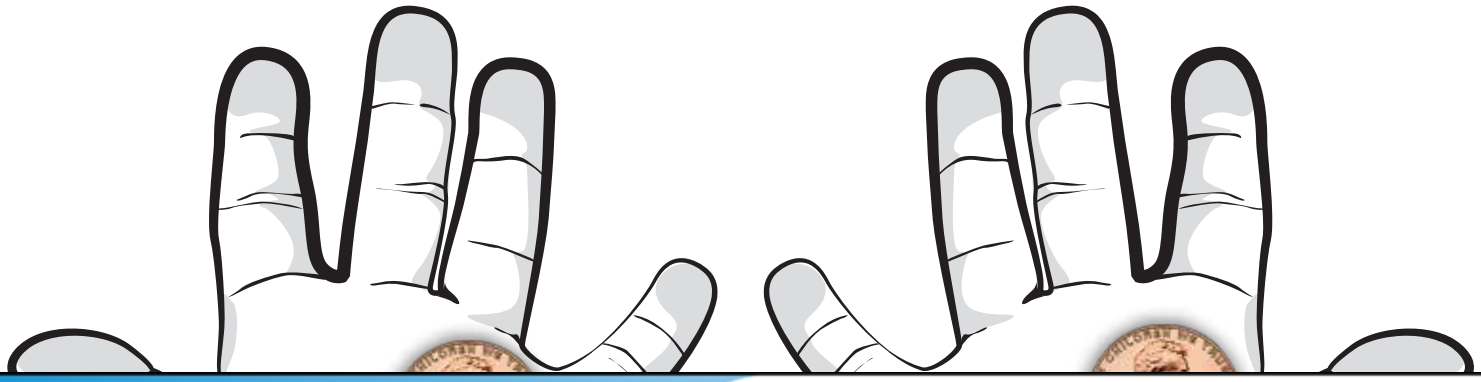

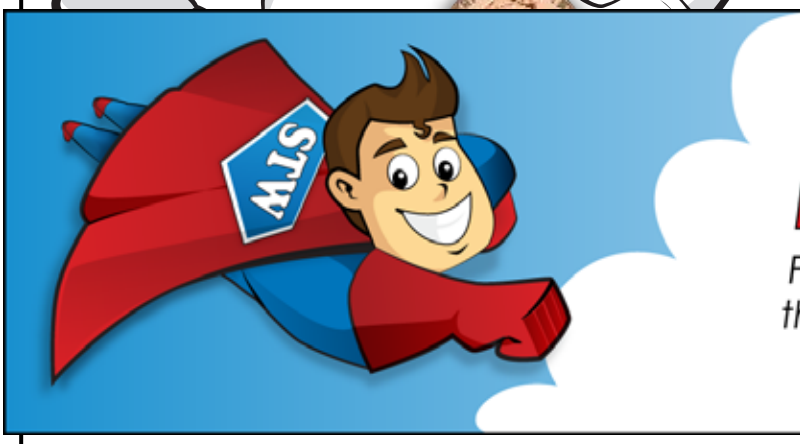

Circle the hand with **7¢**.

Preview

Please log in to download the printable version of this worksheet.

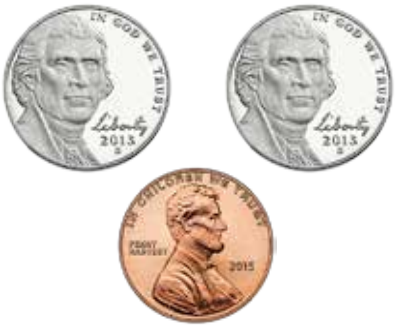

How much money is shown?

_____

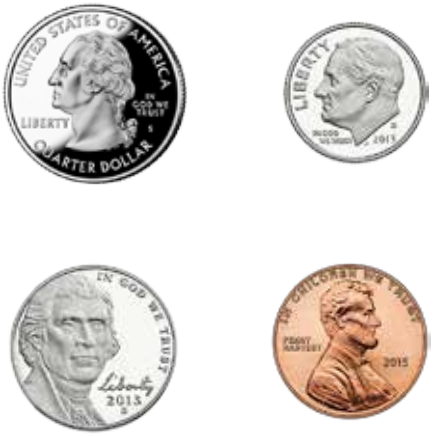

Circle the coin that is worth10¢.

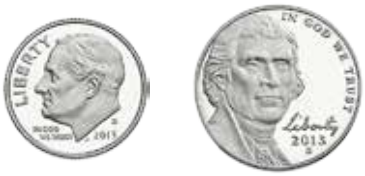

How much money is shown?

_____

ANSWER KEY

Let's Count Coins

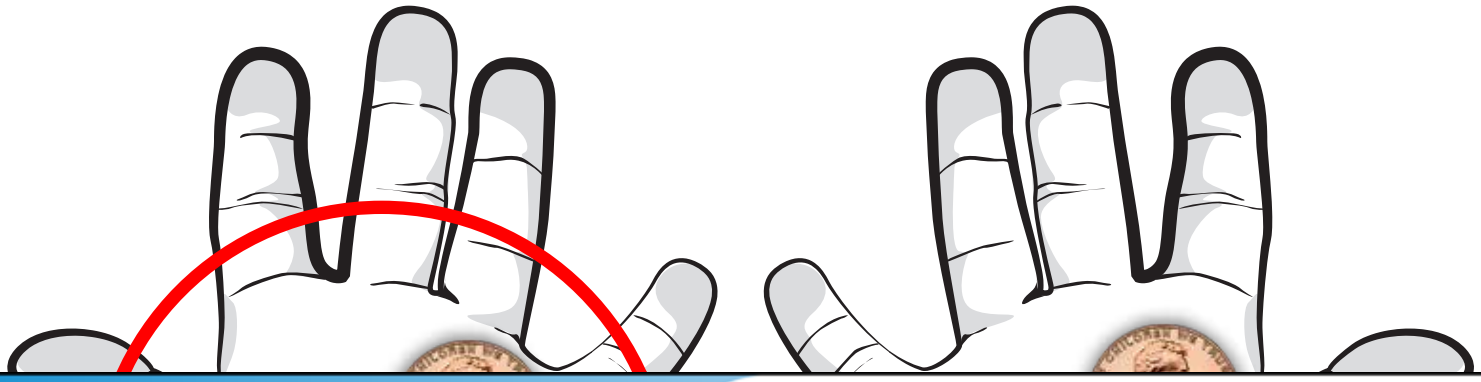

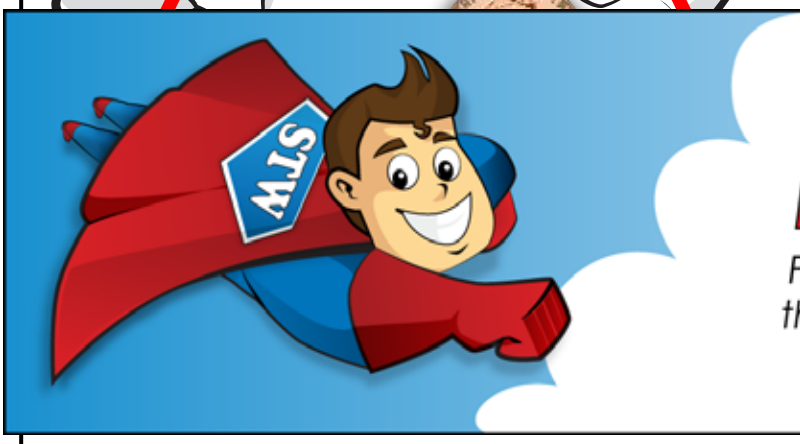

Circle the hand with **7¢**.

Preview

Please log in to download the printable version of this worksheet.

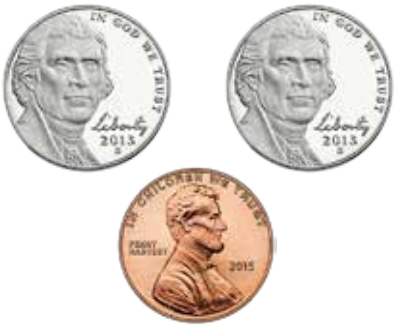

How much money is shown?

11¢

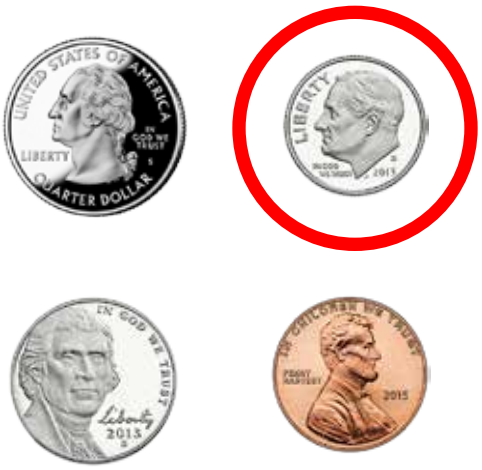

Circle the coin that is worth10¢.

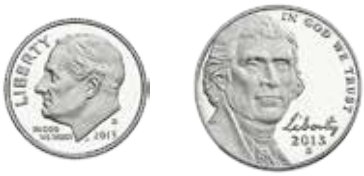

How much money is shown?

15¢