Name: _____

Eleven

Special Number

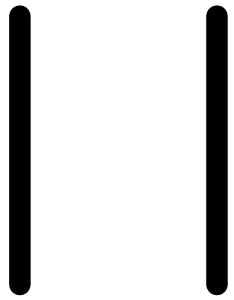

Trace and write.

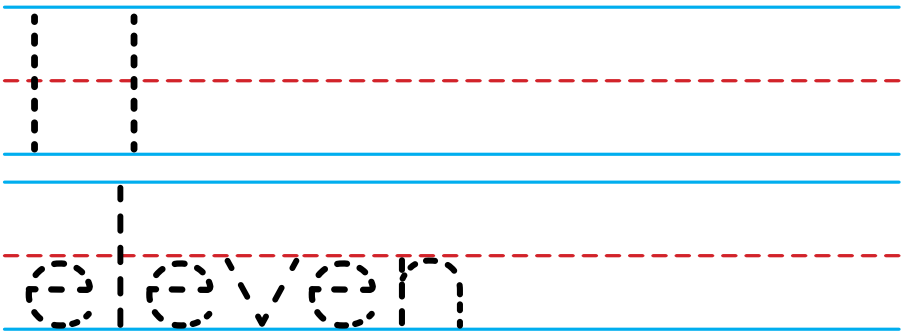

odd **even**

_____ **tens**

_____ **ones**

Which set of blocks shows 11? (Circle one.)

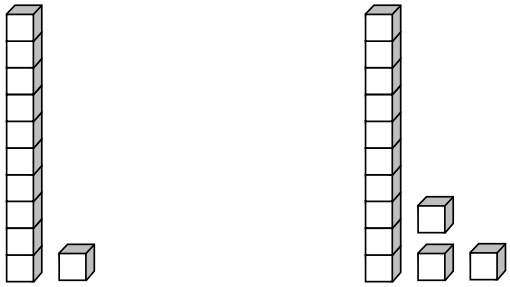

Show 11 on the ten frames.

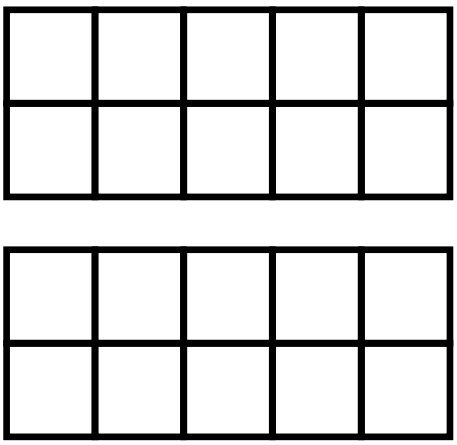

Fill in the empty boxes on the number line.

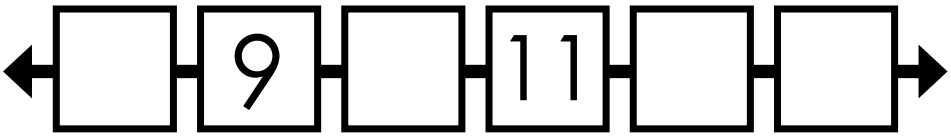

Show 11 with tally marks.