Name: _____

# Count by 10s

Count by 10s and fill in the missing numbers in each group of penguins.

**a.**

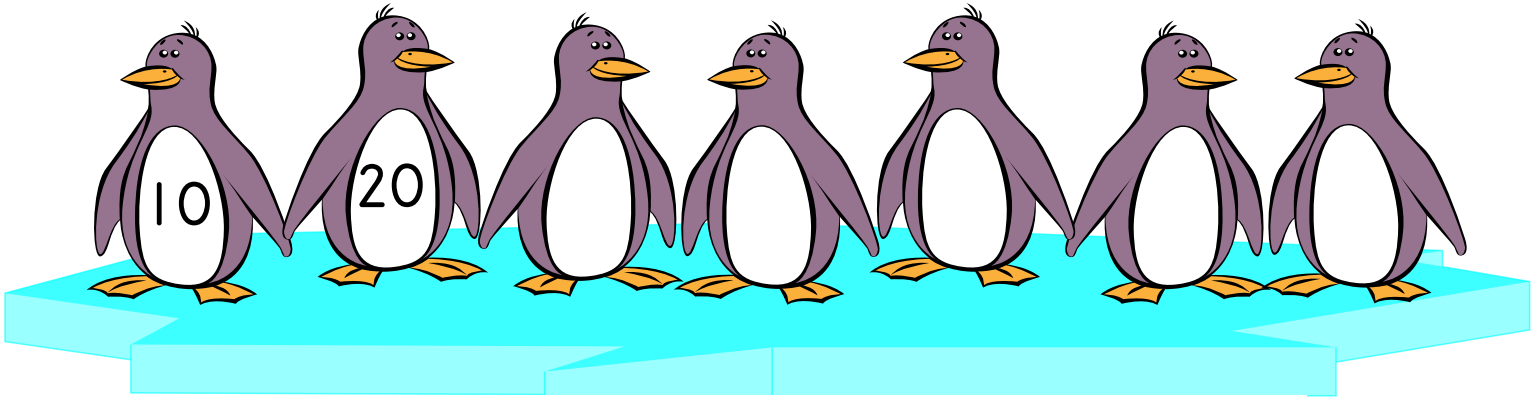


**b.**

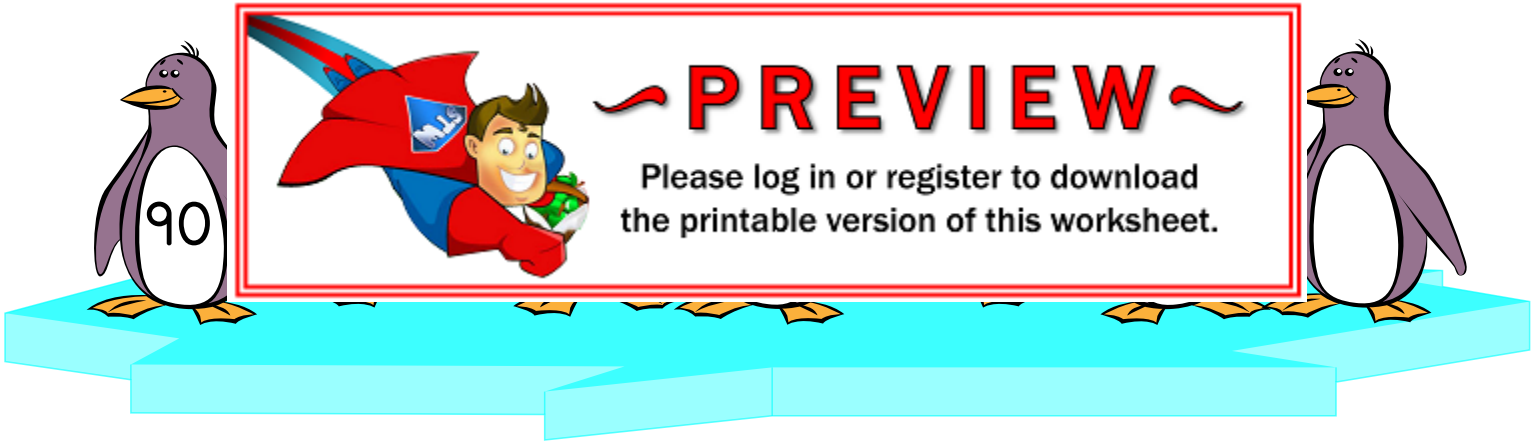


~PREVIEW~
Please log in or register to download the printable version of this worksheet.

**c.**

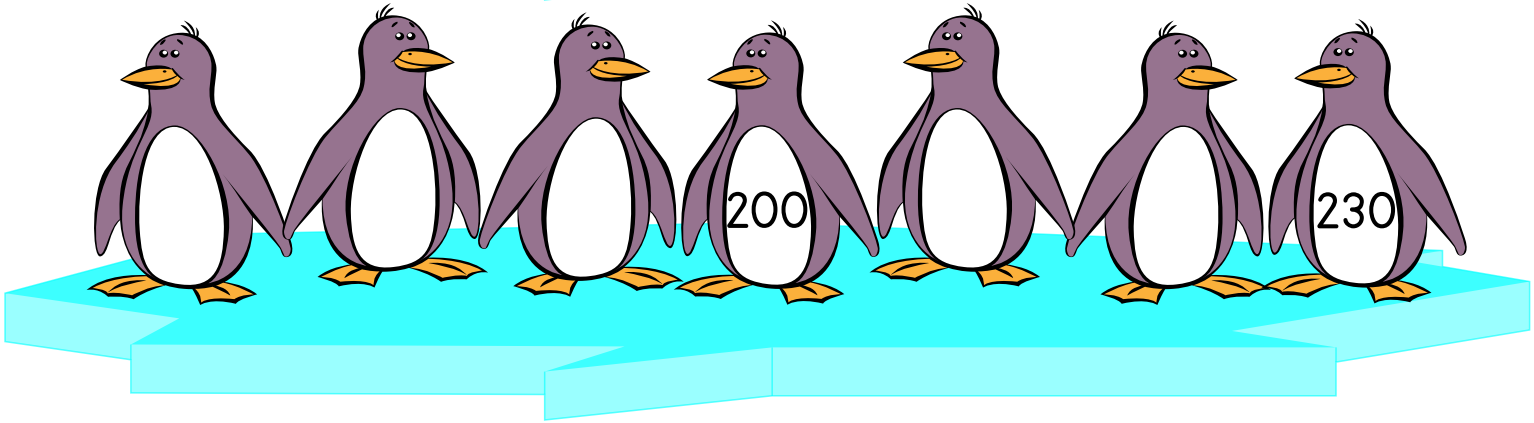

ANSWER KEY

# Count by 10s

Count by 10s and fill in the missing numbers in each group of penguins.

a.

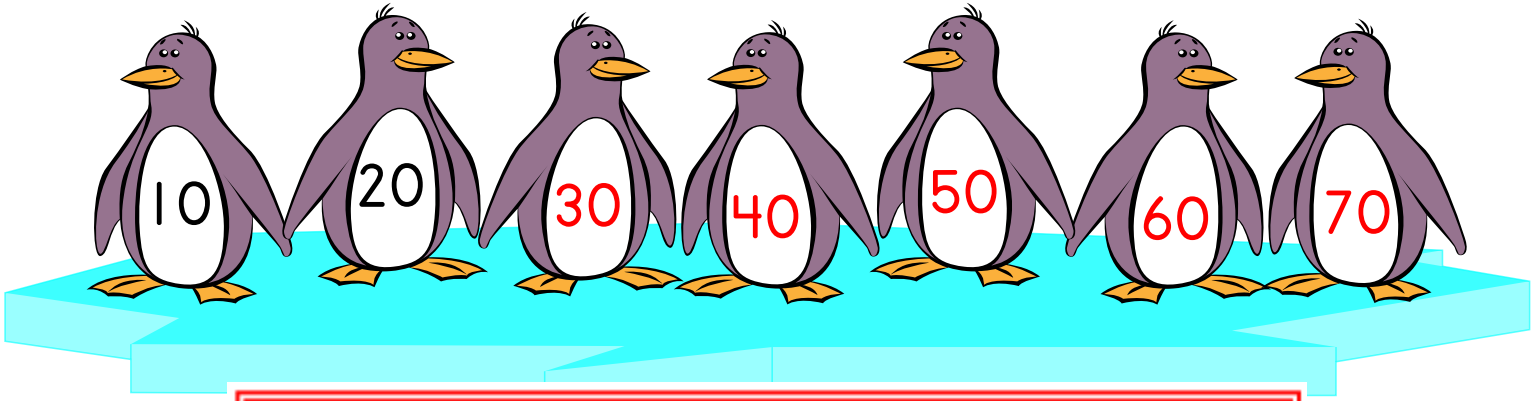


b.

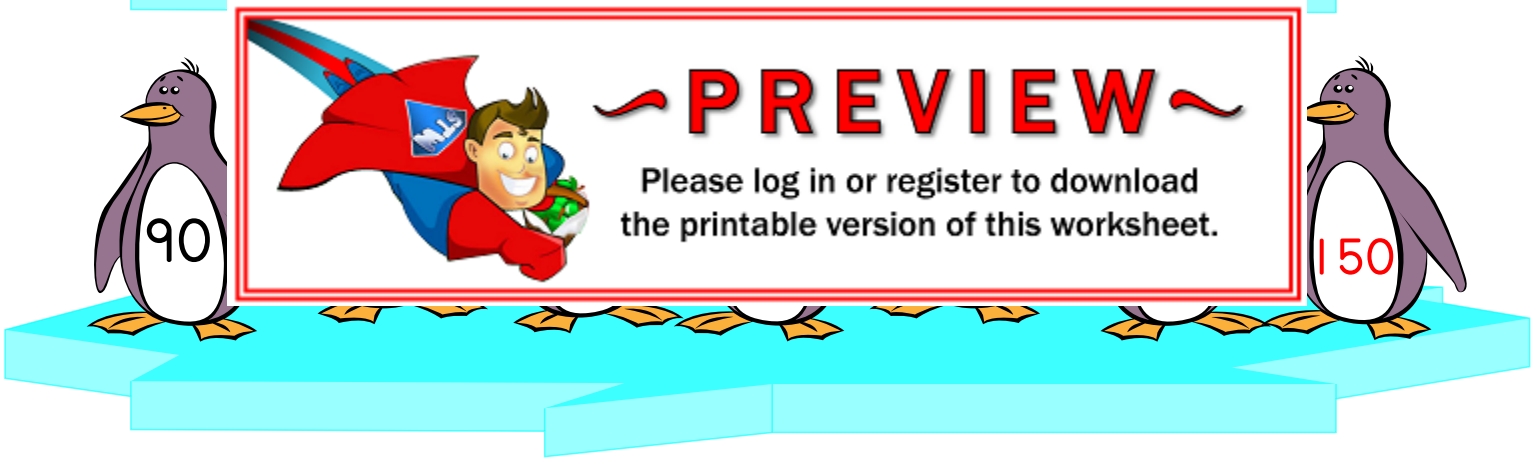


~PREVIEW~
Please log in or register to download the printable version of this worksheet.

c.

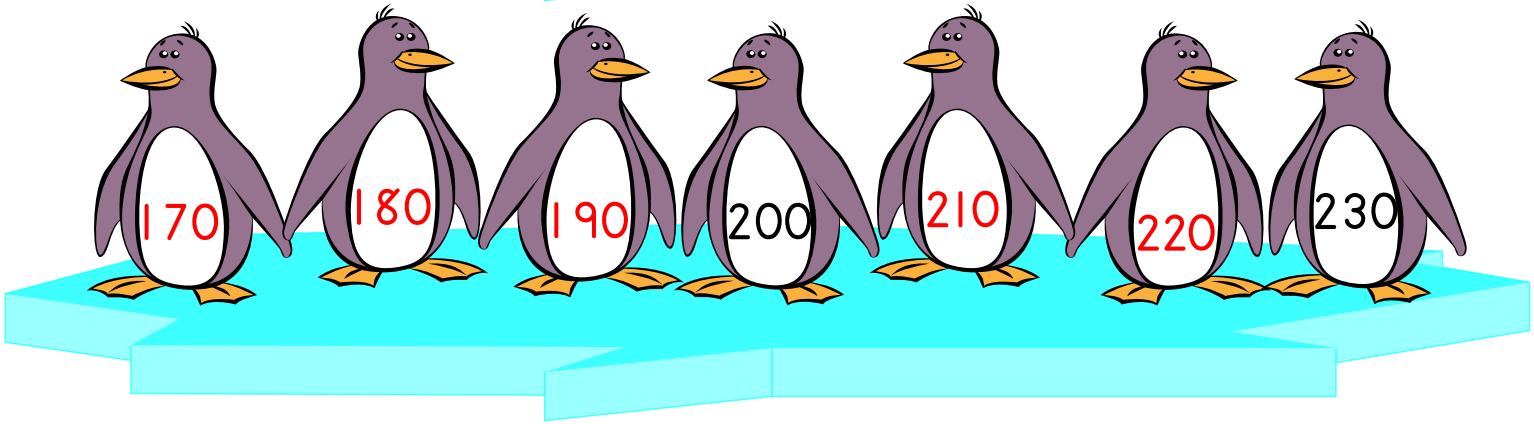