Name: _____

Number Pyramids

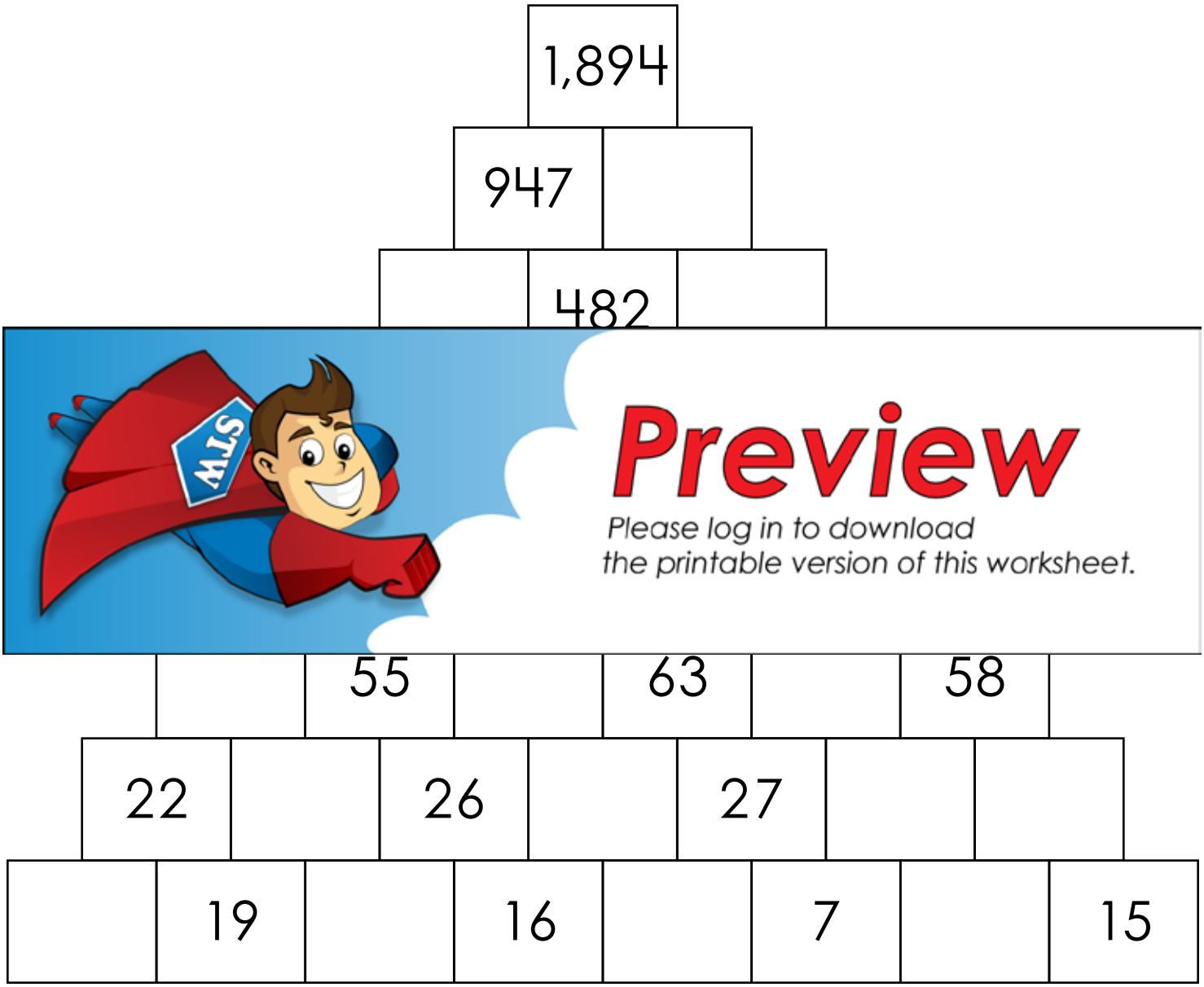

Each number in the pyramid is the sum of the two numbers directly below it.

Preview
Please log in to download the printable version of this worksheet.

Name: _____

Number Pyramids

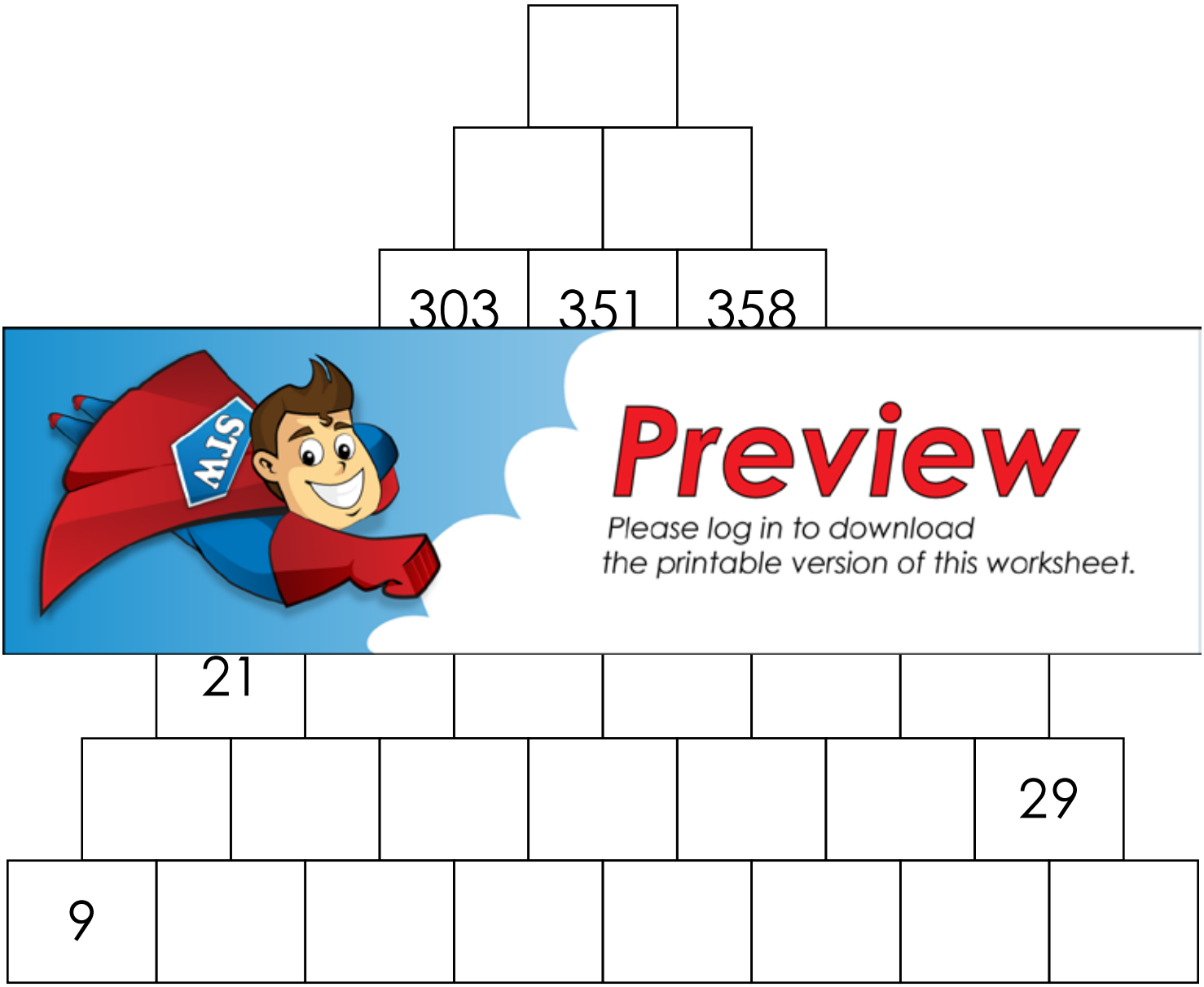

Each number in the pyramid is the sum of the two numbers directly below it.

Preview
Please log in to download the printable version of this worksheet.

ANSWER KEY

Number Pyramids

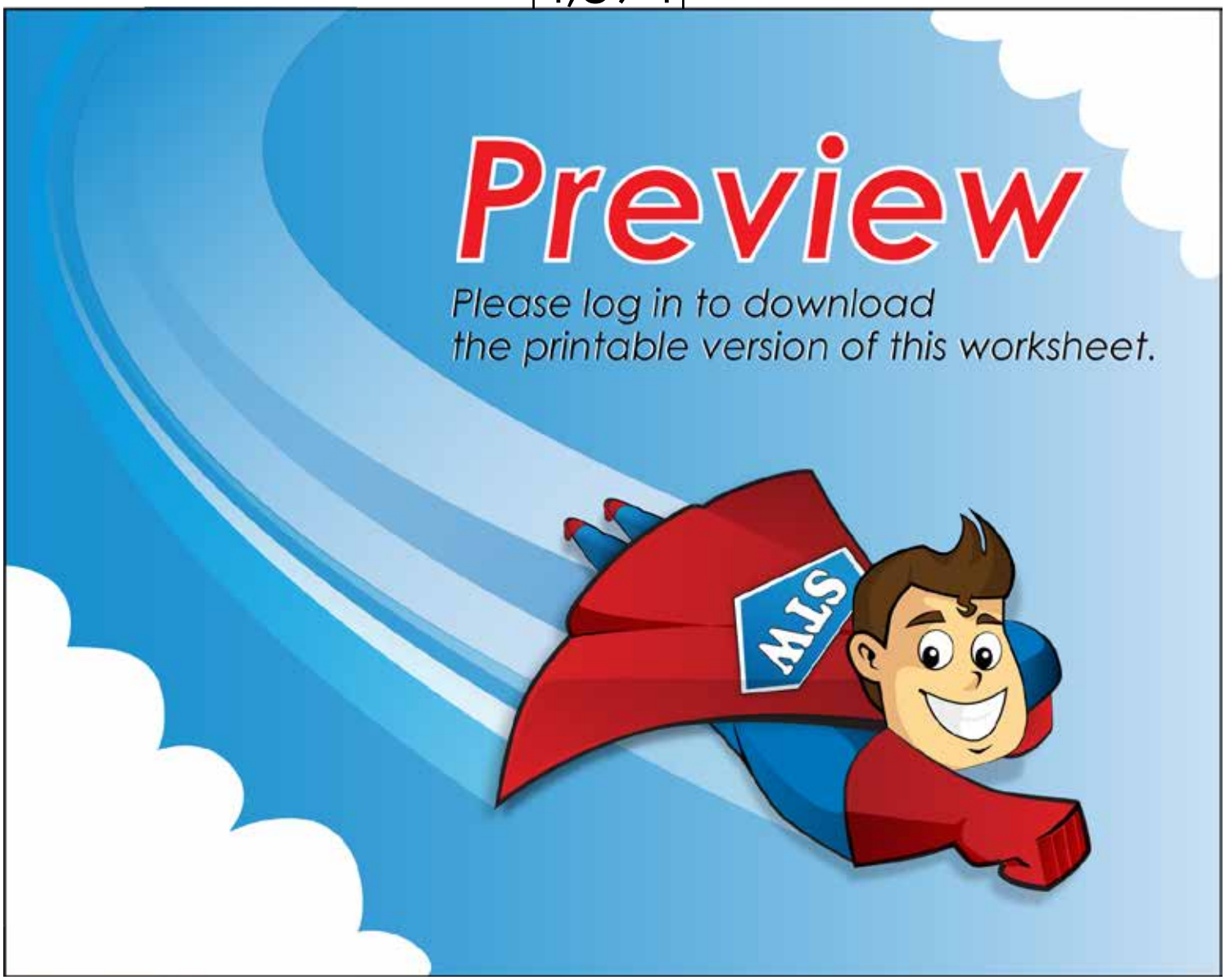

Each number in the pyramid is the sum of the two numbers directly below it.

1,894

ANSWER KEY

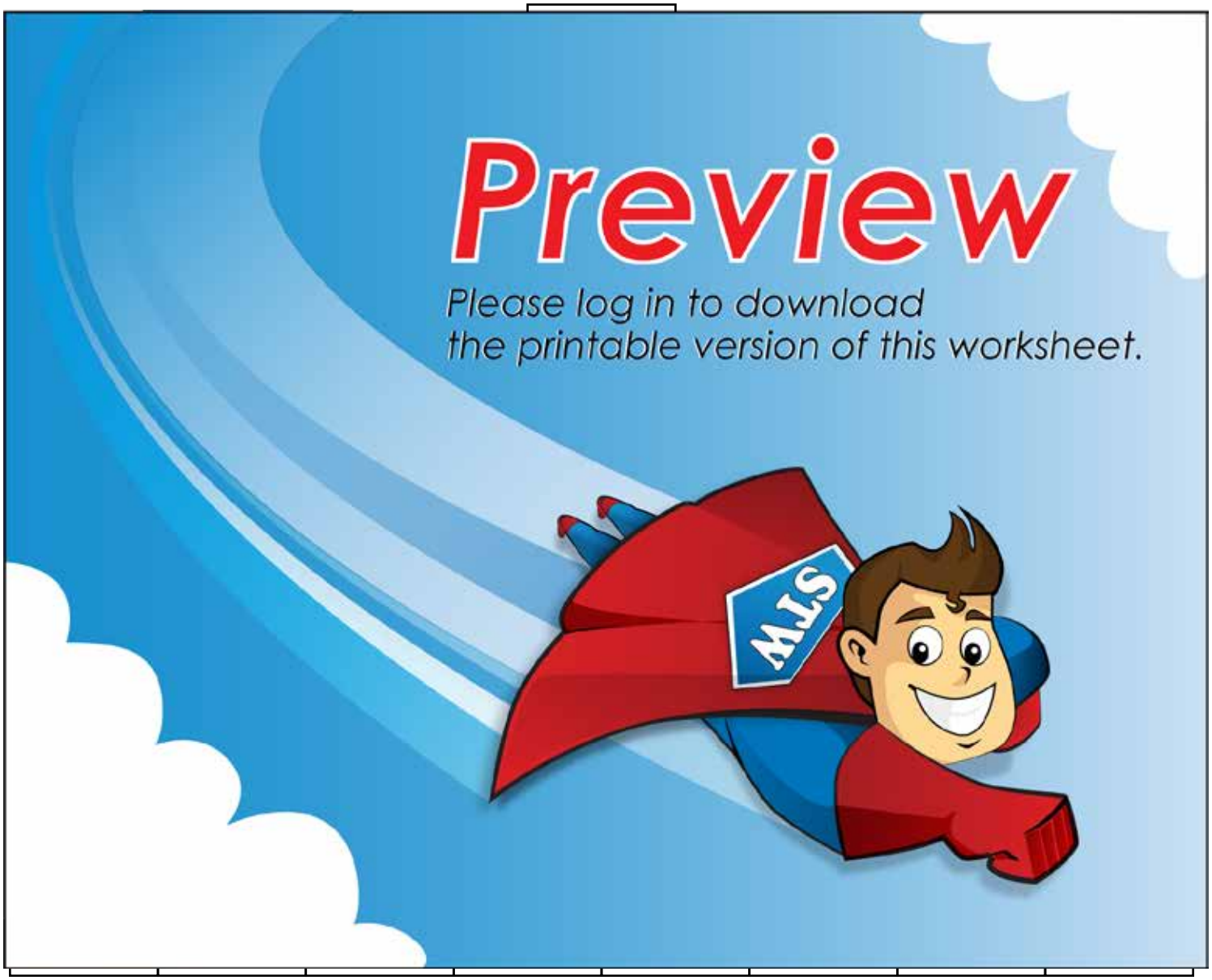

Number Pyramids

Each number in the pyramid is the sum of the two numbers directly below it.