Name: _____

Number Pyramids

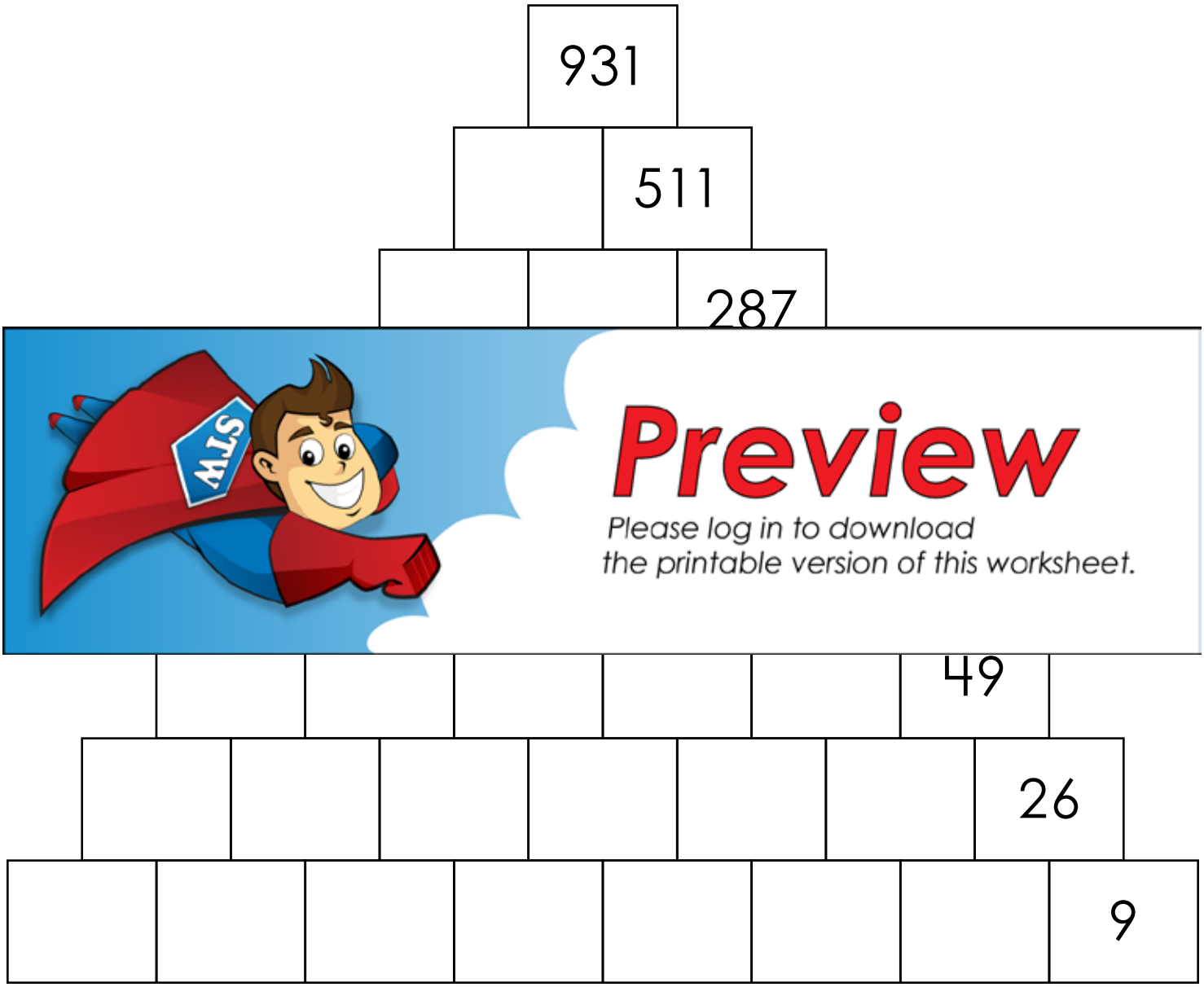

Each number in the pyramid is the sum of the two numbers directly below it.

Preview
Please log in to download the printable version of this worksheet.

Name: _____

Number Pyramids

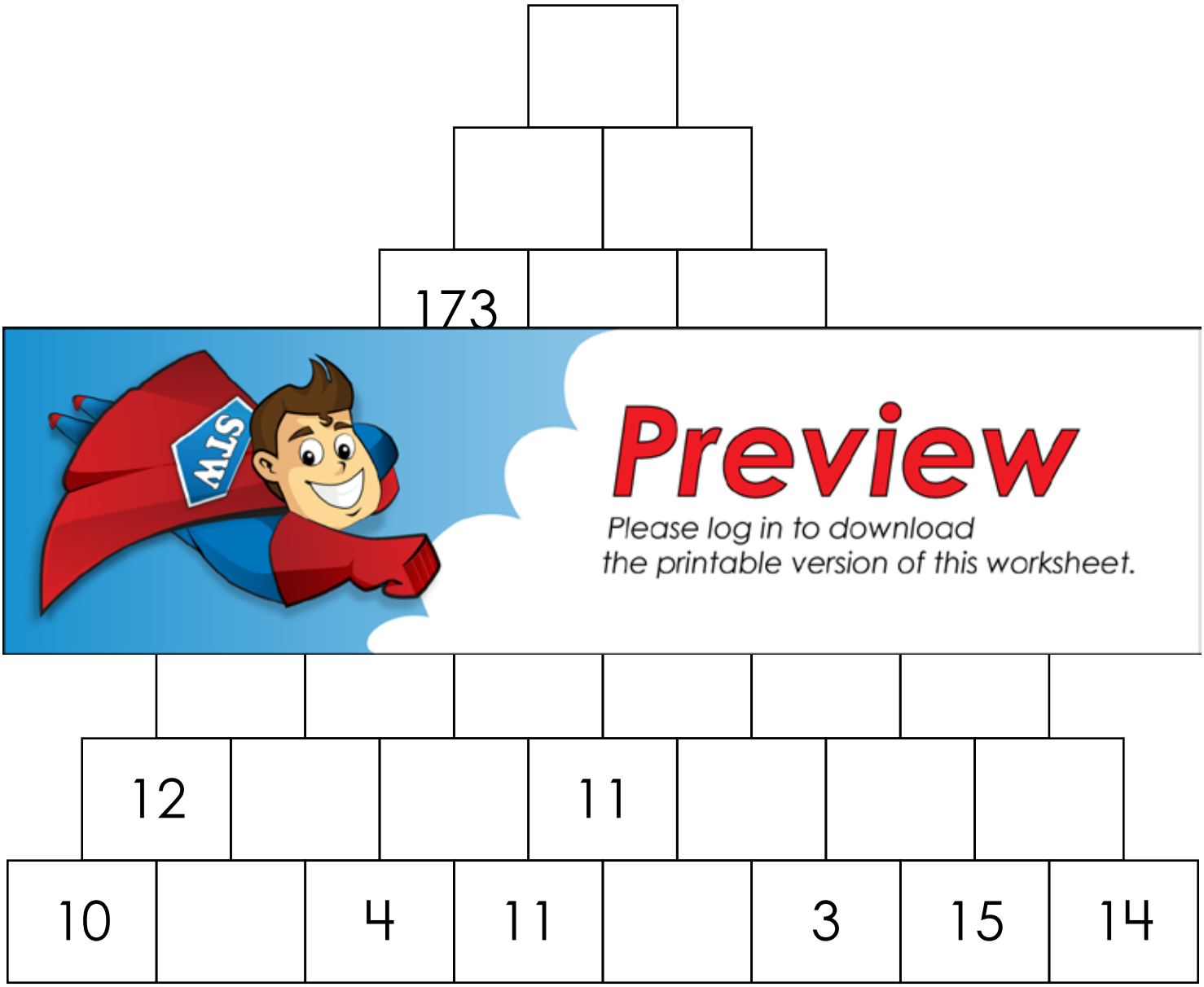

Each number in the pyramid is the sum of the two numbers directly below it.

Preview
Please log in to download
the printable version of this worksheet.

ANSWER KEY

Number Pyramids

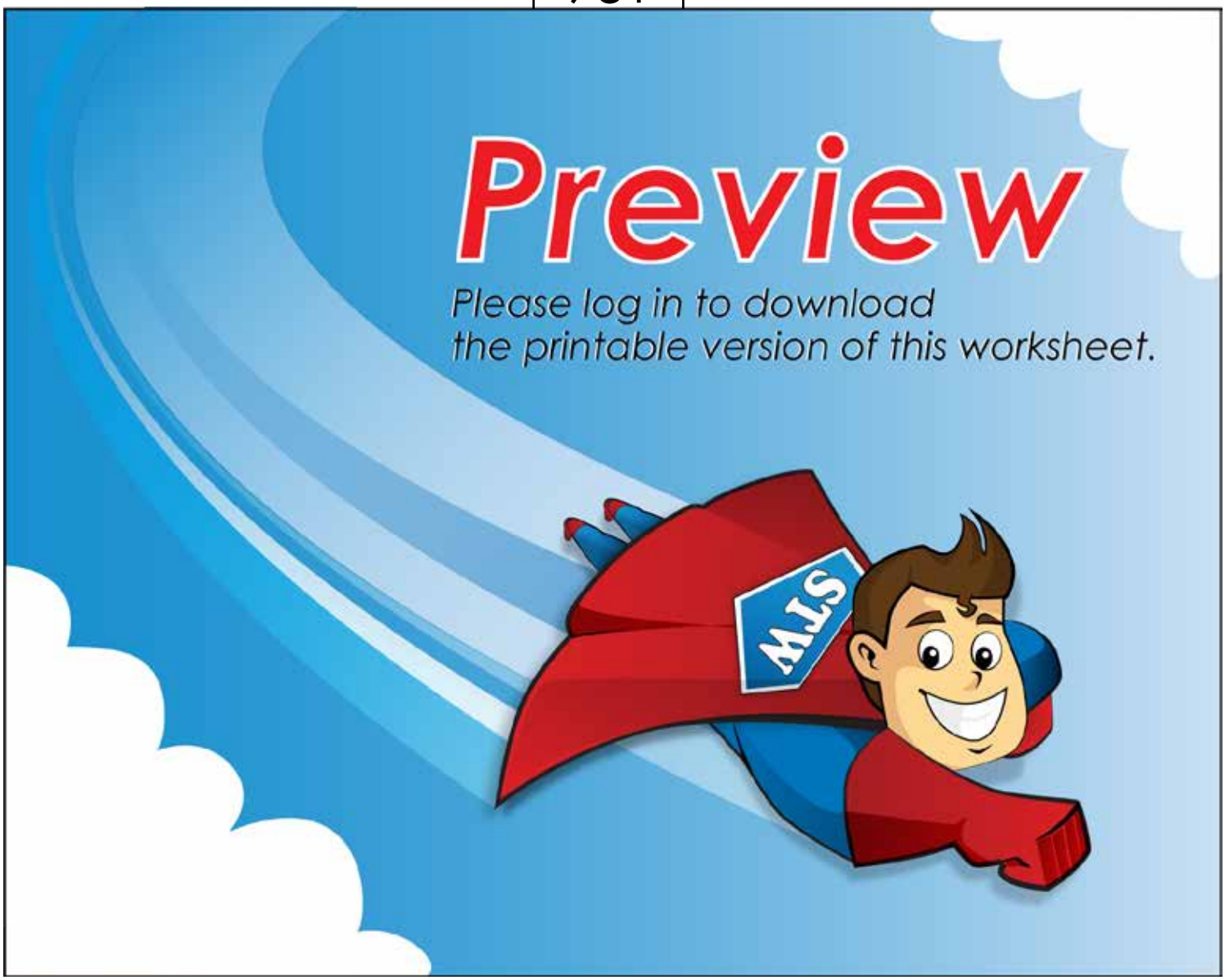

Each number in the pyramid is the sum of the two numbers directly below it.

931

ANSWER KEY

Number Pyramids

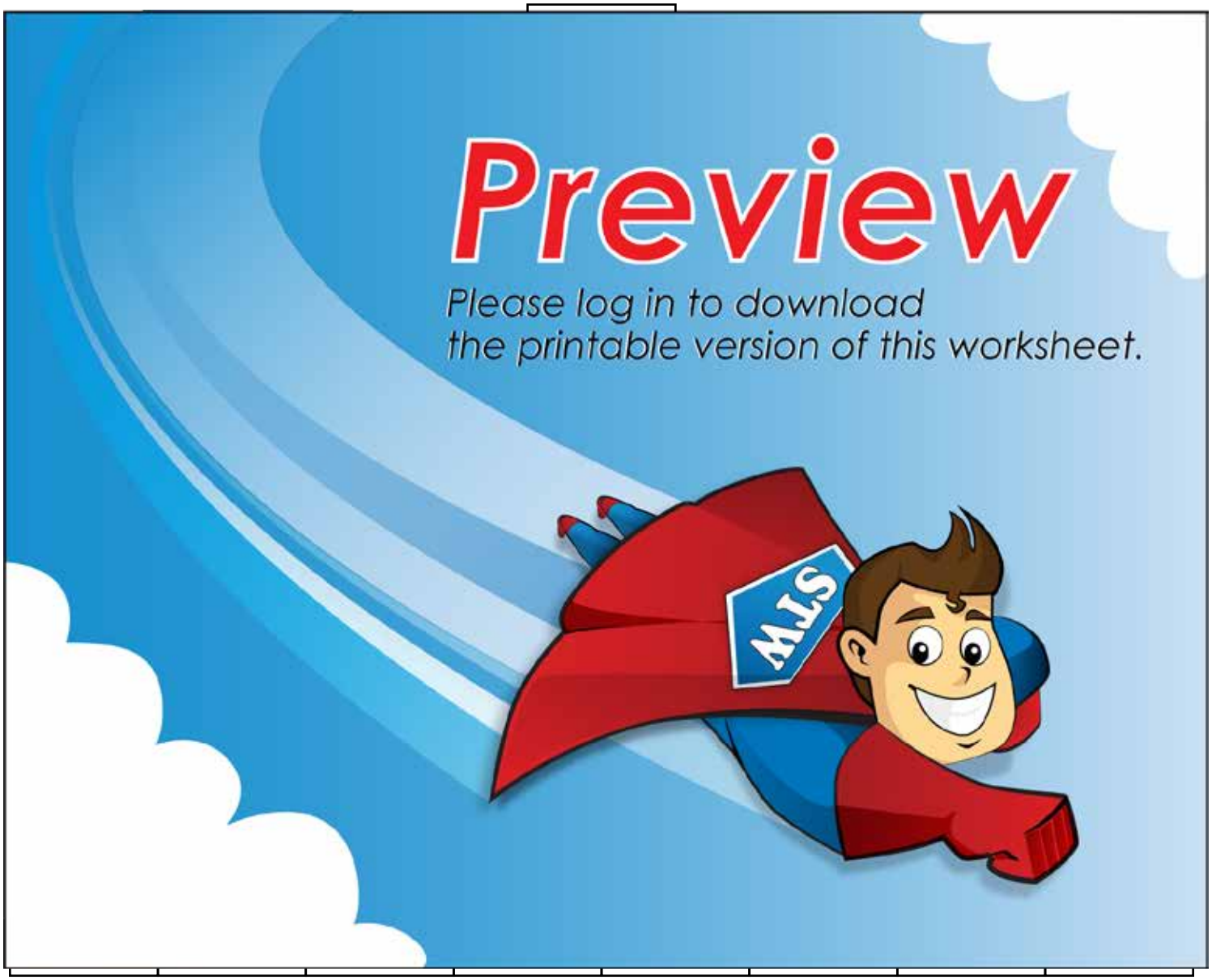

Each number in the pyramid is the sum of the two numbers directly below it.