Name: _____

Addition Squares

Level 2 - Puzzle Set 3

Fill in the squares so the sums are correct on the right side and on the bottom. The first one has been done for you.

4	4	8
3	6	9
7	10	

		11
		7
12	6	

		10
		11
8	13	

		14
		16
12	18	

ANSWER KEY

Note to Teacher: Occasionally there is more than one correct solution. Please check student papers carefully.

Addition Squares

Level 2 - Puzzle Set 3

Fill in the squares so the sums are correct on the right side and on the bottom. The first one has been done for you.

4	4	8
3	6	9
7	10	

9	2	11
3	4	7
12	6	

3	7	10
5	6	11
8	13	

5	9	14
7	9	16
12	18	

KH