Name:_____

Time: Nearest Minute
(No Numbers on the Clock Face)

# Telling Time

Write the time shown on each clock.

**a.**

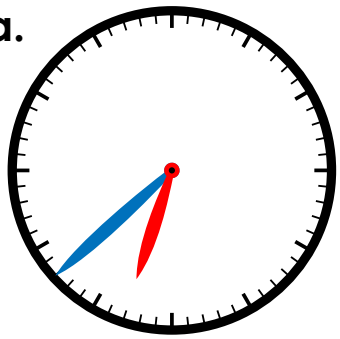

_____ : _____

**b.**

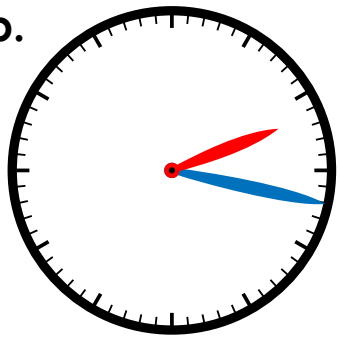

_____ : _____

**c.**

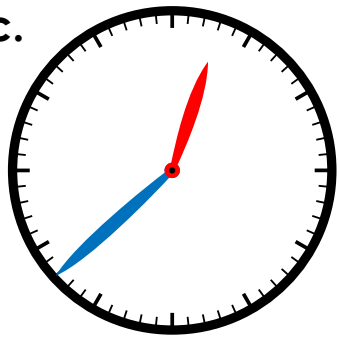

_____ : _____

**d.**

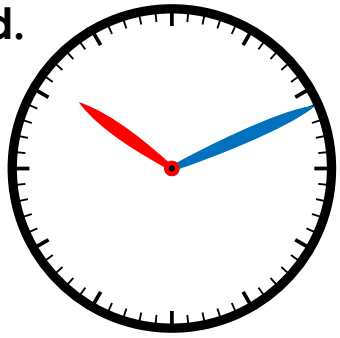

_____ : _____

**e.**

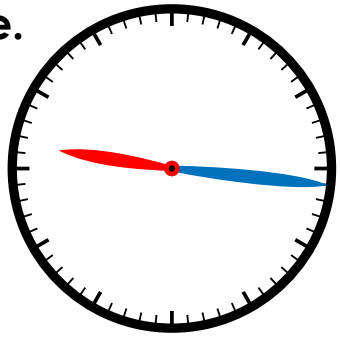

_____ : _____

**f.**

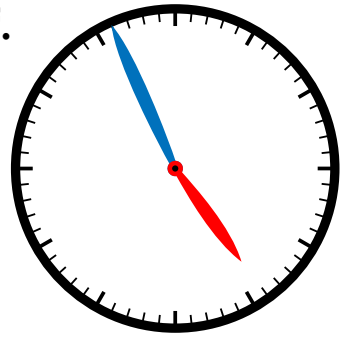

_____ : _____

**g.**

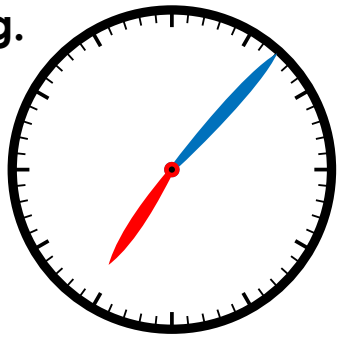

_____ : _____

**h.**

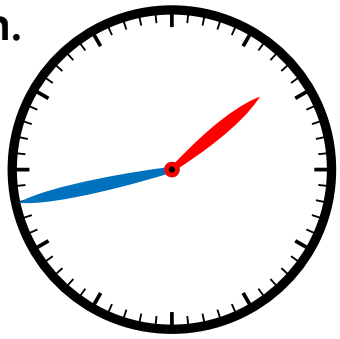

_____ : _____

**i.**

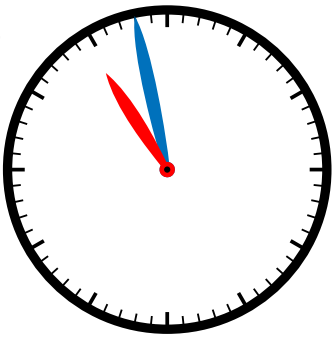

_____ : _____

**ANSWER KEY**

Time: Nearest Minute
(No Numbers on the Clock Face)

# Telling Time

Write the time shown on each clock.

a.

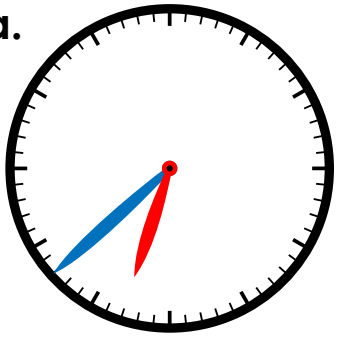

6:38

b.

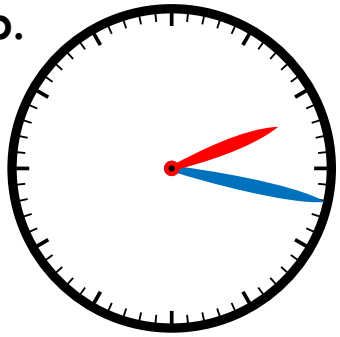

2:17

c.

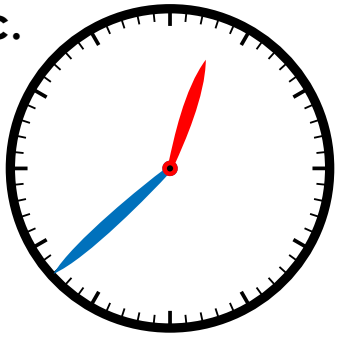

12:38

d.

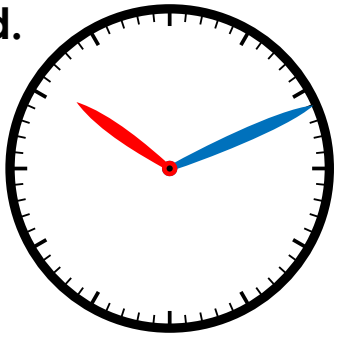

10:11

e.

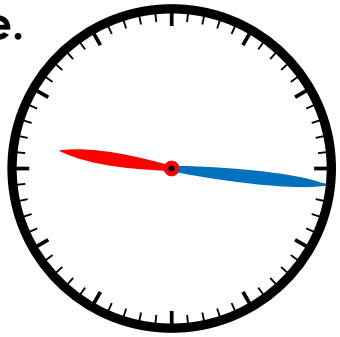

9:16

f.

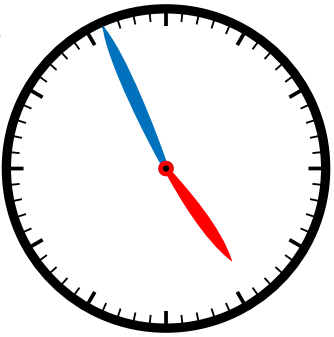

4:56

g.

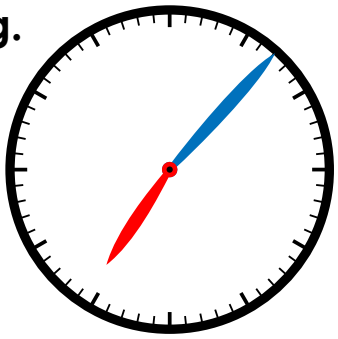

7:07

h.

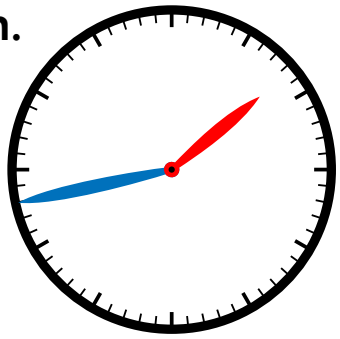

1:43

i.

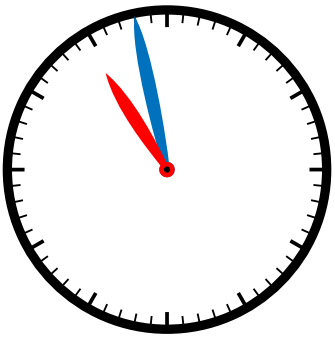

10:58