Name: _____

Elapsed Time

Complete the table by writing the time shown on the clocks and filling in the elapsed time.

Start Time	End Time	Elapsed Time
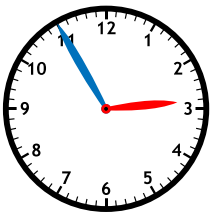 2:55	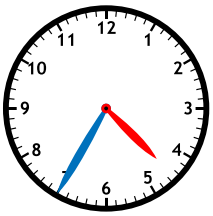 4:35	1 hour and 40 minutes
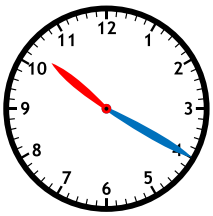	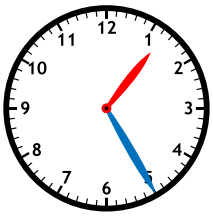	
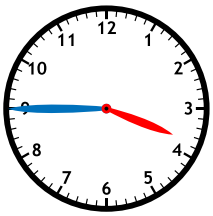	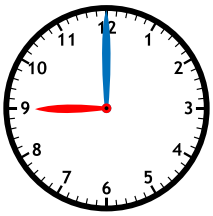	
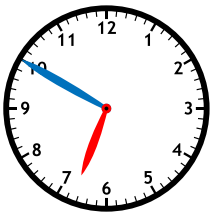	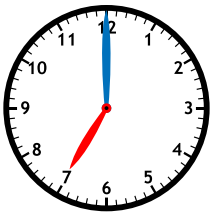	

ANSWER KEY

Elapsed Time

Complete the table by writing the time shown on the clocks and filling in the elapsed time.

Start Time	End Time	Elapsed Time
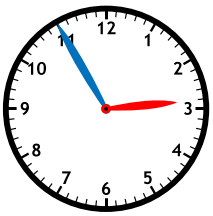 2:55	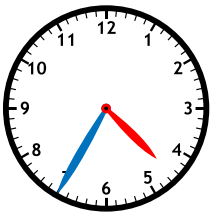 4:35	1 hour and 40 minutes
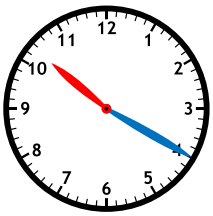 10:20	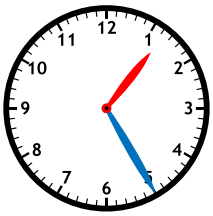 1:25	3 hours and 5 minutes
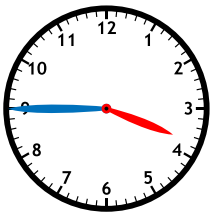 3:45	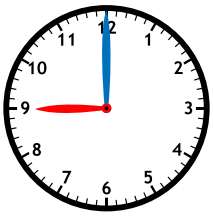 9:00	5 hours and 15 minutes
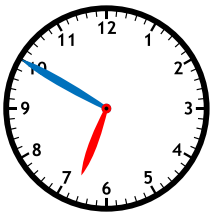 6:50	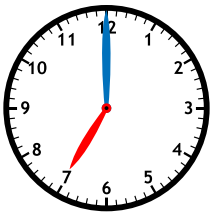 7:00	10 minutes