Name: _____

Subtraction

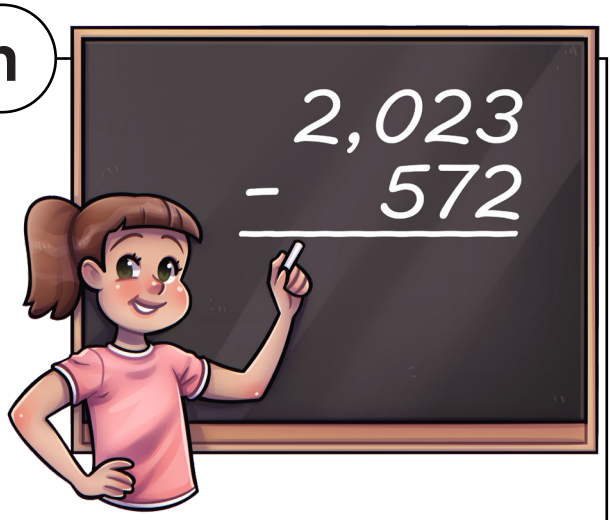

Subtract to find the differences.

a. 6,397 − 2,976

b. 3,880 − 2,926

c. 5,767 − 158

d. 9,403 − 5,133

e. 4,876 − 1,382

f. 8,172 − 963

g. 7,676 − 5,858

h. 8,074 − 4,508

i. 1,234 − 518

j. 5,555 − 295

k. There are 3,420 students in the Oak Tree School District. 1,911 students are girls. How many are boys? _____

l. There are 1,293 students at Oak Tree Elementary School. On Monday,134 of them were absent. How many students were in school on Monday? _____

300080

ANSWER KEY

Subtraction

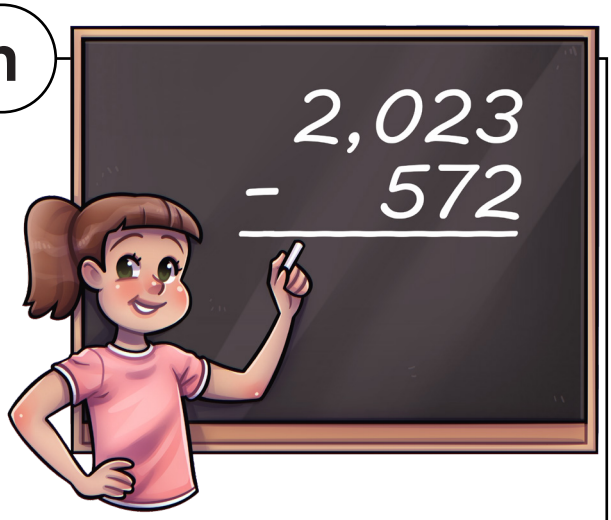

Subtract to find the differences.

a. 6,397 − 2,976 = 3,421

b. 3,880 − 2,926 = 954

c. 5,767 − 158 = 5,609

d. 9,403 − 5,133 = 4,270

e. 4,876 − 1,382 = 3,494

f. 8,172 − 963 = 7,209

g. 7,676 − 5,858 = 1,818

h. 8,074 − 4,508 = 3,566

i. 1,234 − 518 = 716

j. 5,555 − 295 = 5,260

k. There are 3,420 students in the Oak Tree School District. 1,911 students are girls. How many are boys?

1,509 are boys

l. There are 1,293 students at Oak Tree Elementary School. On Monday,134 of them were absent. How many students were in school on Monday?

1,159 students

300080