Name: _____

Measuring With a Ruler

Measure to the nearest $\frac{1}{2}$ inch using the ruler shown.

a.

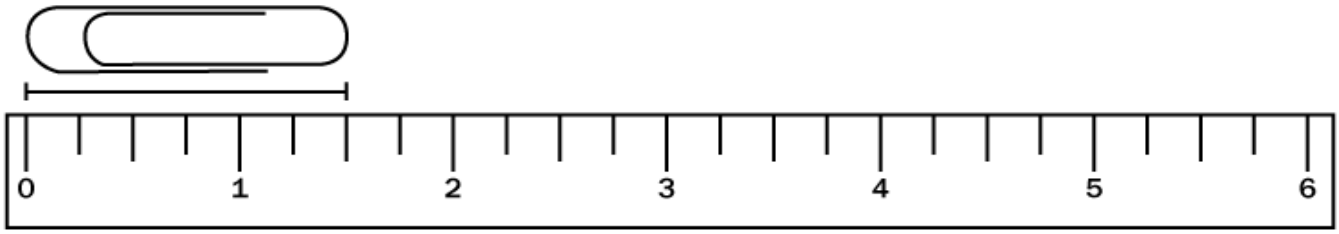

_____

b.

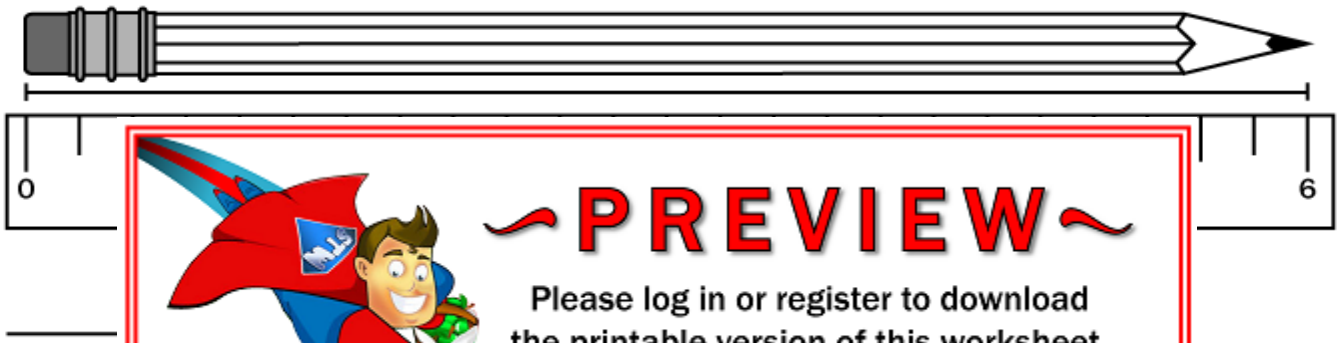

_____

c.

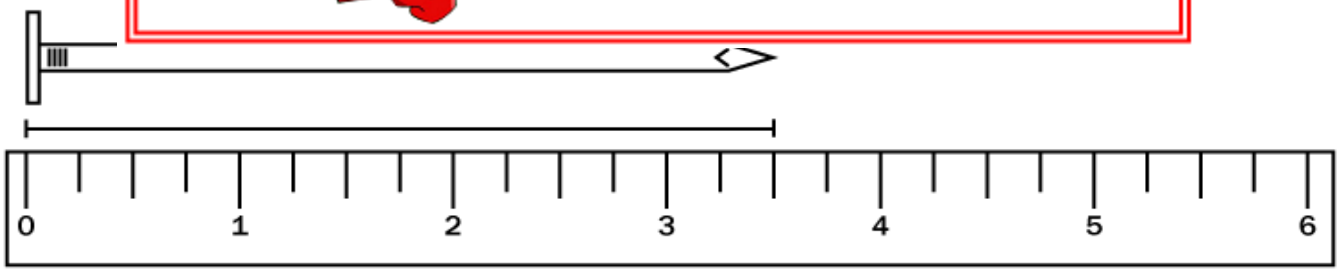

_____

d.

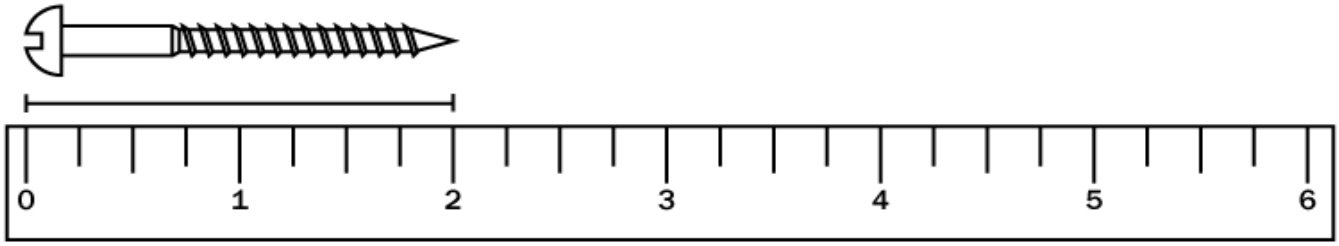

_____

ANSWER KEY

Measuring With a Ruler

Measure to the nearest $\frac{1}{2}$ inch using the ruler shown.

a.

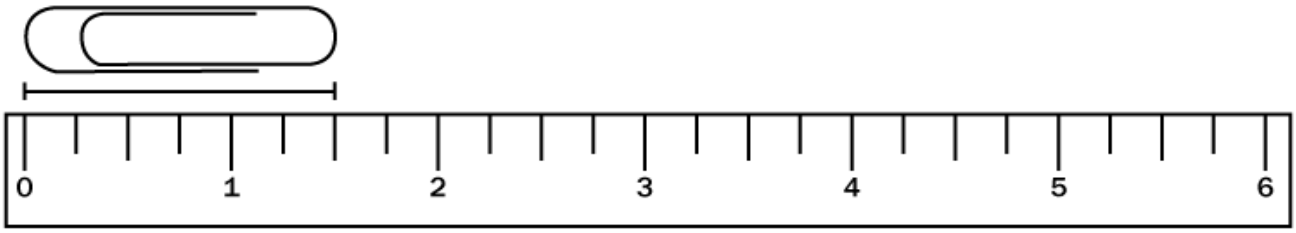

$1\frac{1}{2}$ inches

b.

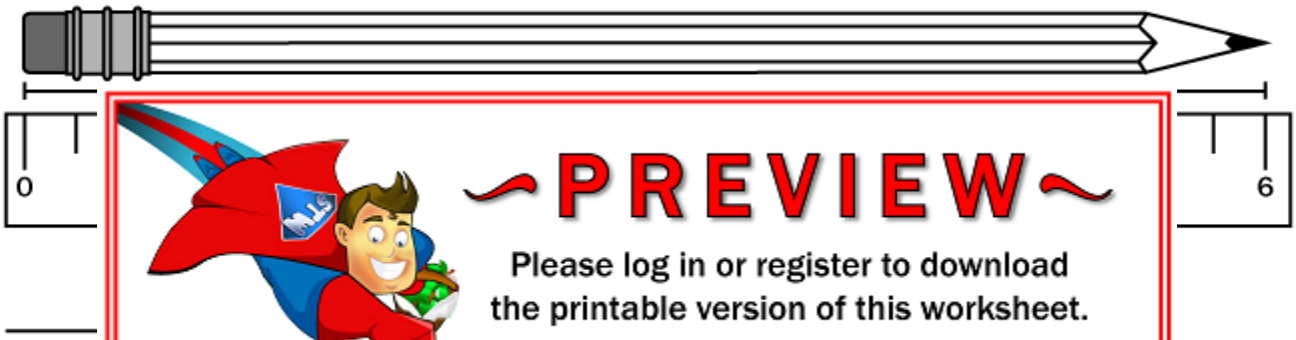

c.

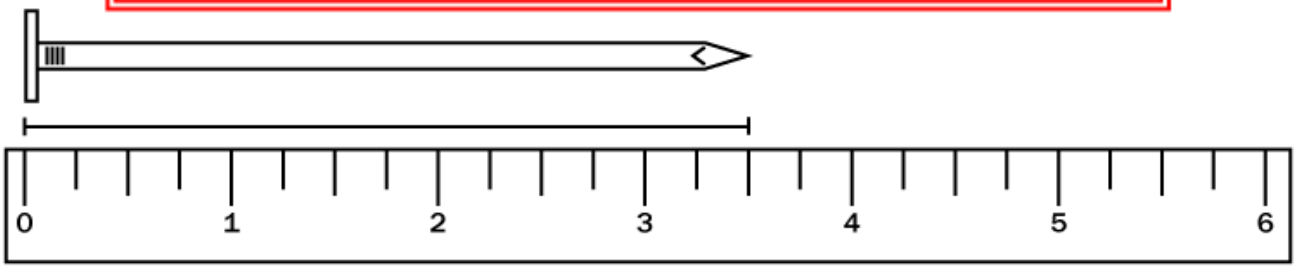

$3\frac{1}{2}$ inches

d.

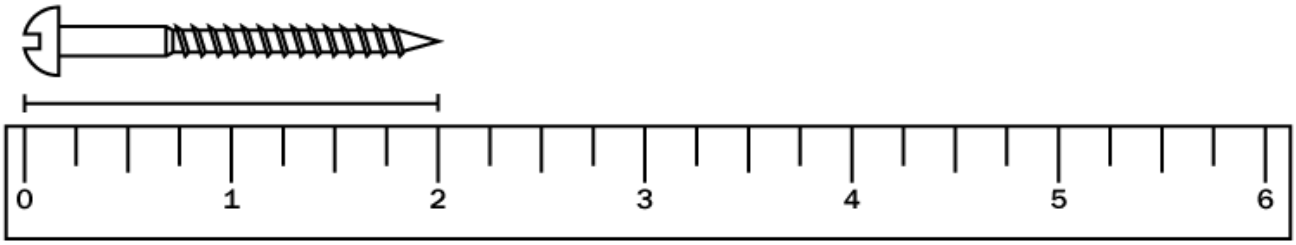

2 inches