Name: _____

Measuring to the Nearest Half Inch

Measure the length of each line segment to the nearest half inch.

a.

b.

c.

d.

e.

f.

g.

h.

i.

j.

k.

ANSWER KEY

Measuring to the Nearest Half Inch

Measure the length of each line segment to the nearest half inch.

Important note: *Answers will vary depending on your computer's printer settings. Measurements may not be the same as the answers below.*

a

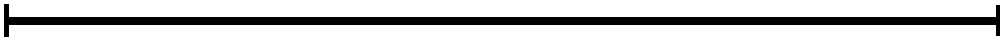

5 inches

b.

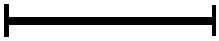

1 inch

c.

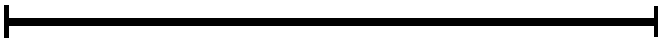

3.5 inches

d.

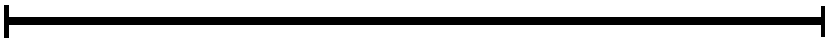

4.5 inches

e.

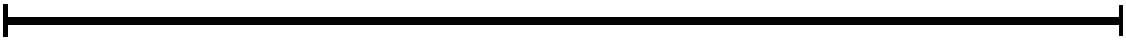

6 inches

f.

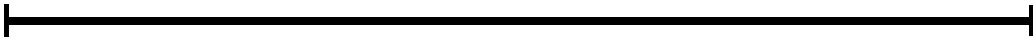

5.5 inches

g.

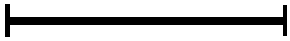

1.5 inches

h.

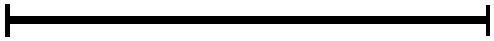

2.5 inches

i.

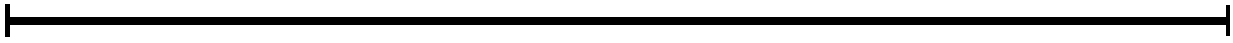

6.5 inches

j.

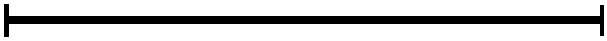

3 inches

k.

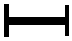

0.5 inches