Name: _____ Drawing Lines of Symmetry

Symmetry

Draw lines of symmetry on the shapes below. Some shapes may have more than one line of symmetry.

a.

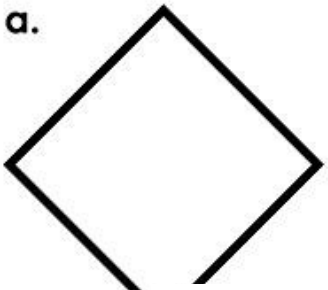

b.

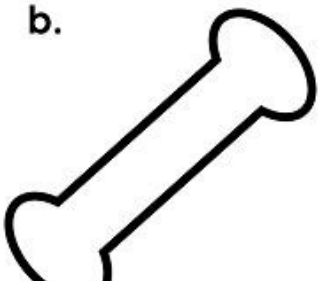

c.

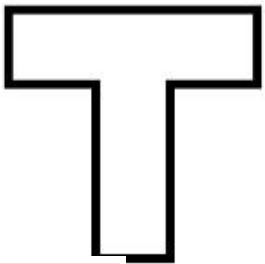

d.

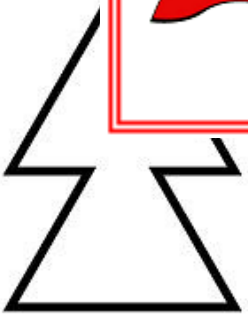

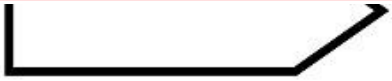

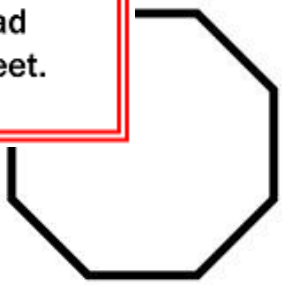

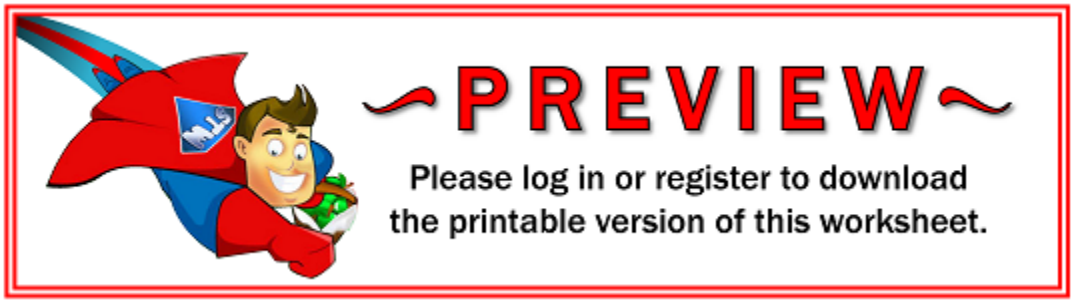

g.

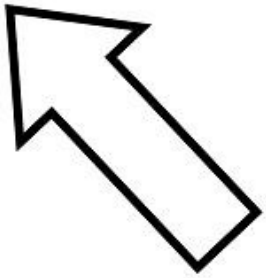

h.

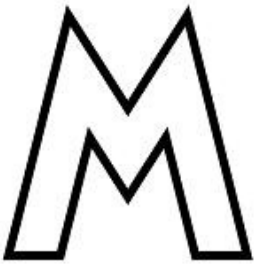

i.

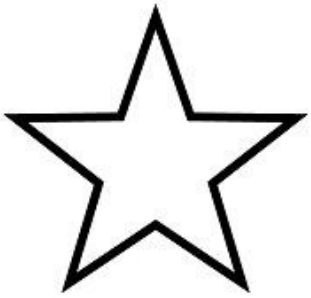

Name: _____ Drawing Lines of Symmetry

Symmetry - ANSWER KEY

Draw lines of symmetry on the shapes below. Some shapes may have more than one line of symmetry.

a.

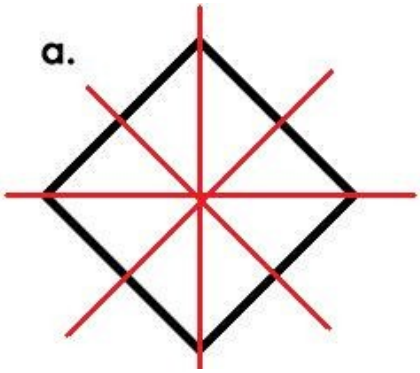

b.

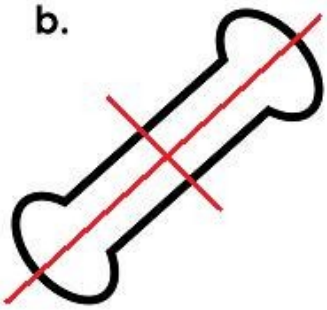

c.

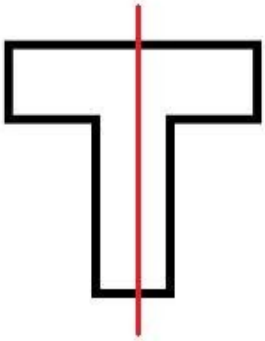

d.

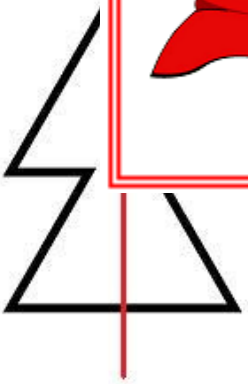

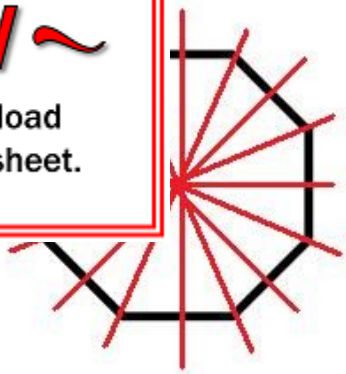

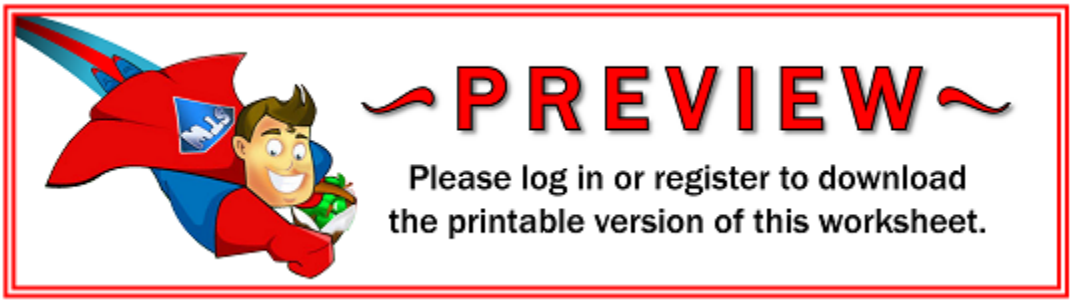

g.

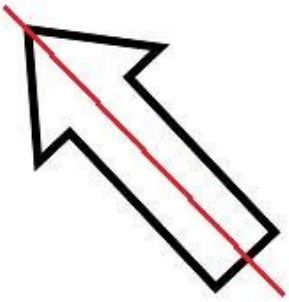

h.

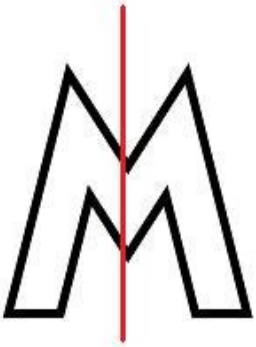

i.

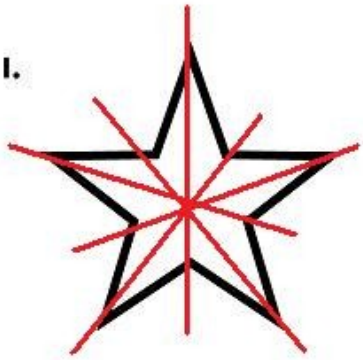