Name: _____

Geometry Questions

1. Explain how a line is different from a line segment.

_____

_____

_____

2.

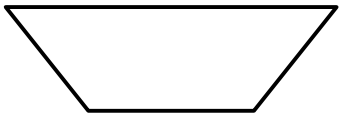

Use a red crayon to trace one pair of parallel lines in the trapezoid below.

3. Ho

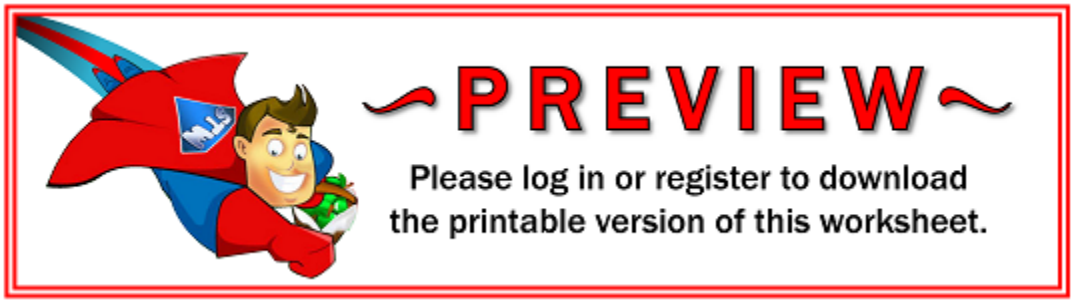

4.

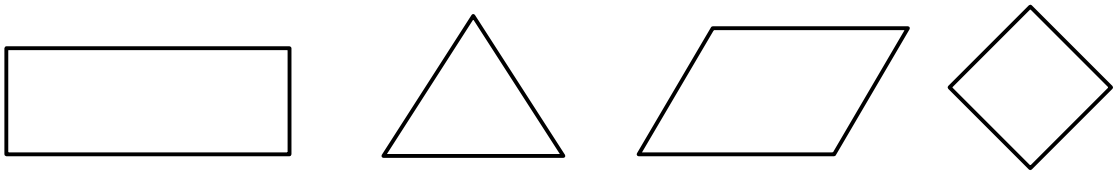

Color the shapes below that have perpendicular line segments.

5. Are the metal rails that make up train tracks an example of parallel lines, intersecting lines, or perpendicular lines? Explain.

_____

_____

_____

ANSWER KEY

Geometry Questions

1. Explain how a line is different from a line segment.

A line is a straight path that goes on forever in both directions. A line segment is a small part of a line with two endpoints.

2.

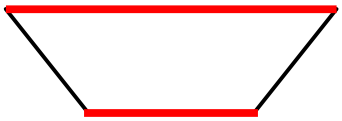

Use a red crayon to trace one pair of parallel lines in the trapezoid below.

3.

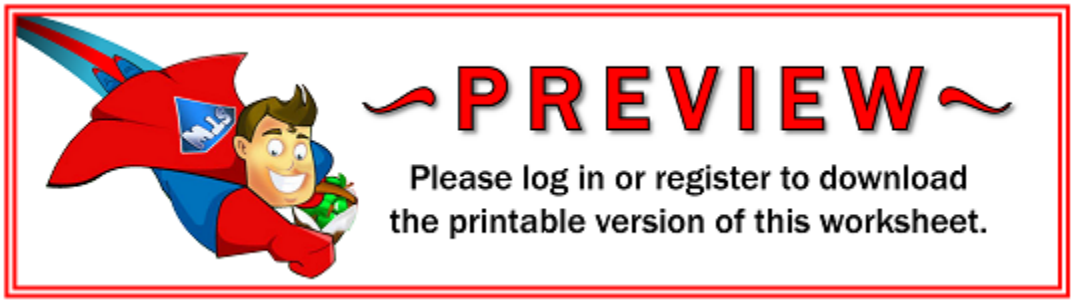

How are the sun's rays like mathematical rays?

M ... **rever. Th**

4. C

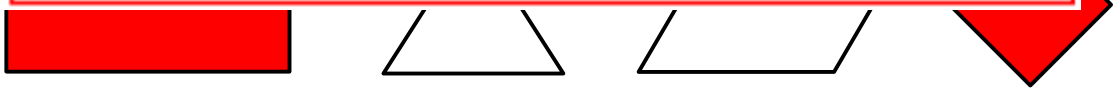

5. Are the metal rails that make up train tracks an example of parallel lines, intersecting lines, or perpendicular lines? Explain.

The metal rails on train tracks are parallel lines because they do not cross over each other.