Name: _____ Frames and Arrows: Money

Frames and Arrows

1. **Rule**

+ 6¢

$1.58	$1.64			

2. **Rule**

- 5¢

$3.95		$3.85		

3. **Rule**

$2.26	$2.36	$2.46		

4. **Rule**

$4.50	$4.25	$4.00		

Name: _____ Frames and Arrows: Money

Frames and Arrows

1. **Rule**: + 6¢

$1.58 → $1.64 → $1.70 → $1.76 → $1.82

2. **Rule**: - 5¢

$3.95 → $3.90 → $3.85 → $3.80 → $3.75

3. **Rule**: + 10¢

$2.26 → $2.36 → $2.46 → $2.56 → $2.66

4. **Rule**: - 25¢

$4.50 → $4.25 → $4.00 → $3.75 → $3.50