Name: _____ Frames and Arrows: Subtraction

Frames and Arrows

1. **Rule**

- 4

24		16		

2. **Rule**

-

3. **R**

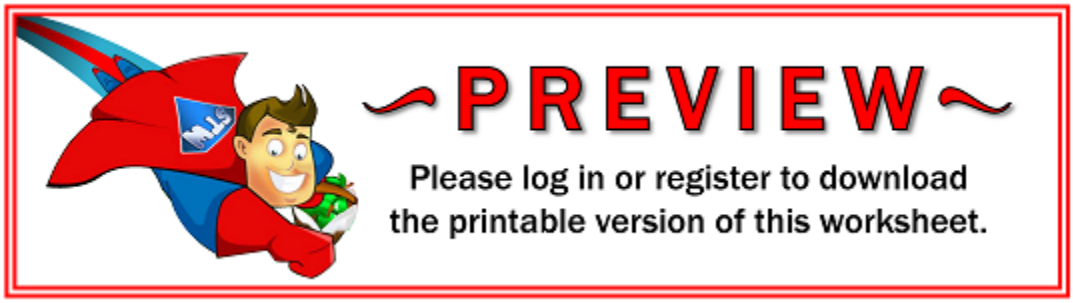

30	27		21	

4. **Rule**

71	62	53		

Name: _____ Frames and Arrows: Subtraction

Frames and Arrows

1. **Rule**: - 4

24 → 20 → 16 → 12 → 8

2. **Rule**: -

3. **R**: - 3

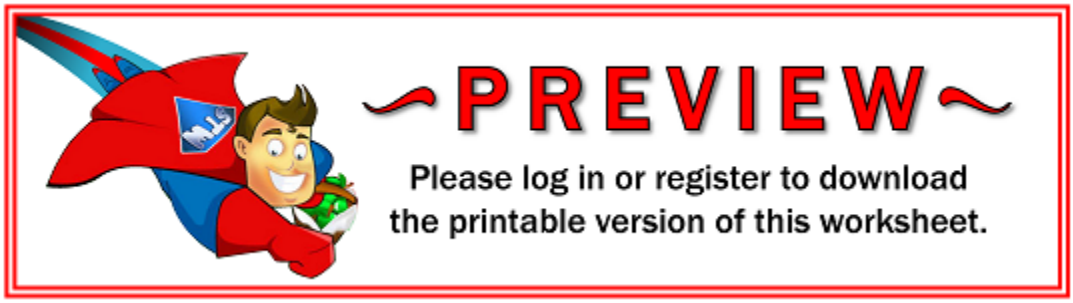

30 → 27 → 24 → 21 → 17

4. **Rule**: - 9

71 → 62 → 53 → 44 → 35