Name: _____

Fraction of a Group

Write the fraction of the shaded area in each group.

a.

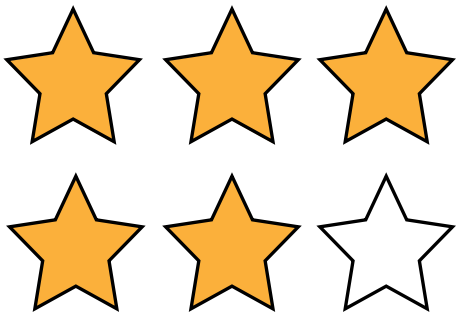

_____

b.

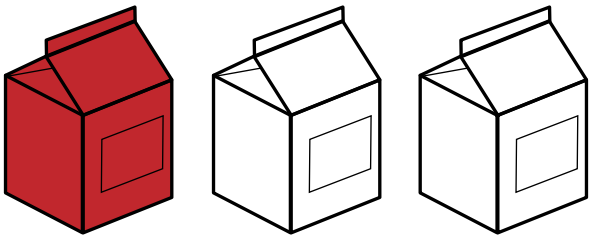

_____

c.

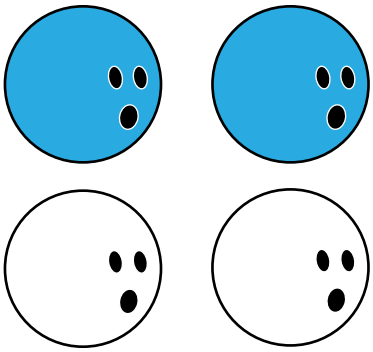

_____

d.

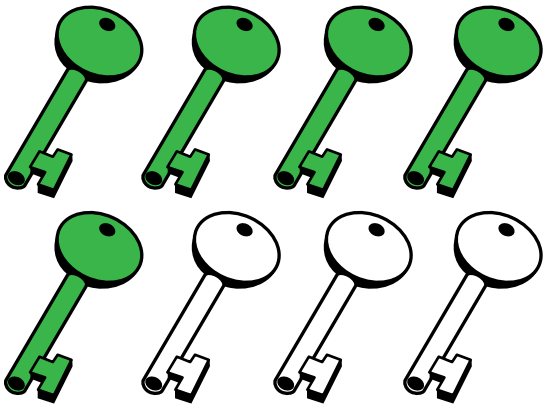

_____

e.

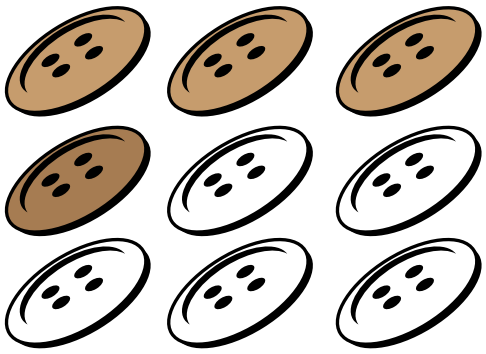

_____

f.

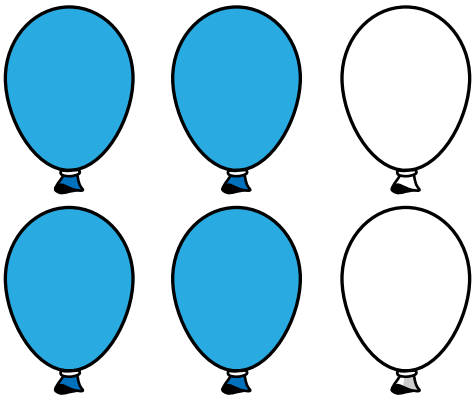

_____

ANSWER KEY

Fraction of a Group

Write the fraction of the shaded area in each group.

a.

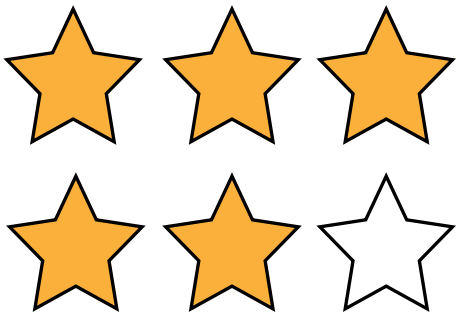

$\frac{5}{6}$

b.

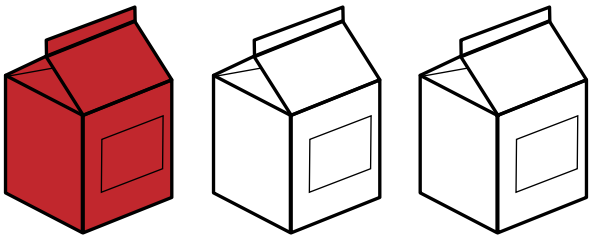

$\frac{1}{3}$

c.

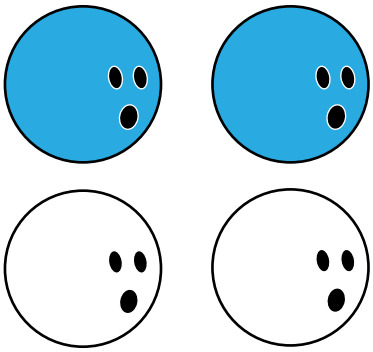

$\frac{1}{2}$

d.

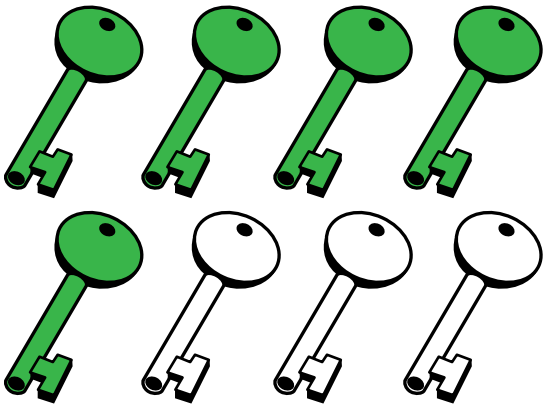

$\frac{5}{8}$

e.

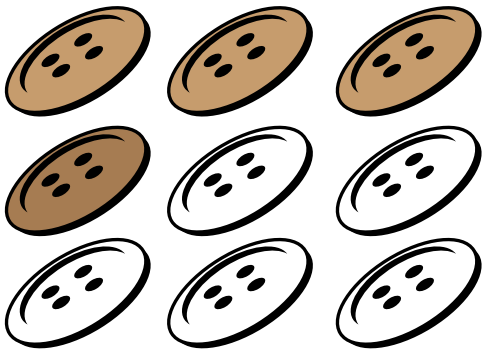

$\frac{4}{9}$

f.

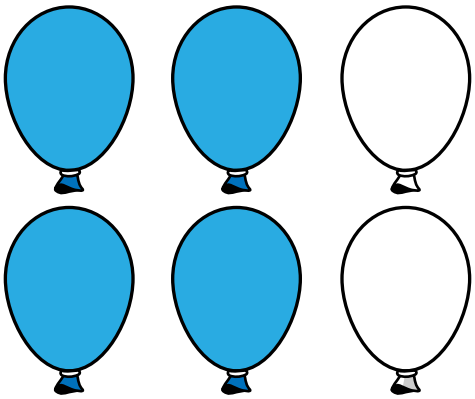

$\frac{4}{6}$