Name: _____

Comparing Fractions

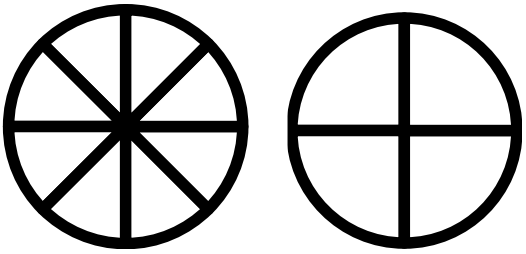

Circle 1 **Circle 2**

Step 1: Shade five-eighths of circle 1.

Step 2: Shade one-fourth of circle 2.

Step 3: Write the larger fraction below.

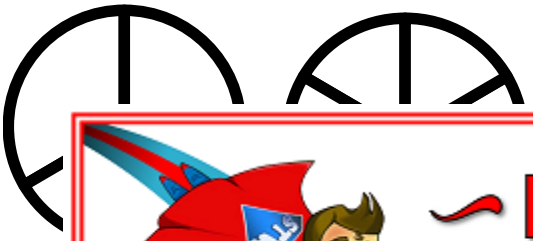

Circle 1 **Circle 2**

Step 1: Shade one-third of circle 1.

Step 2: Shade five-sixths of circle 2.

Step 3: Write the larger fraction below.

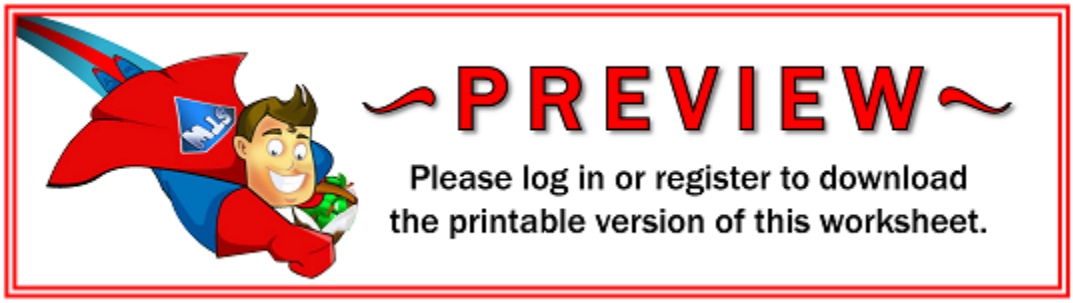

1.

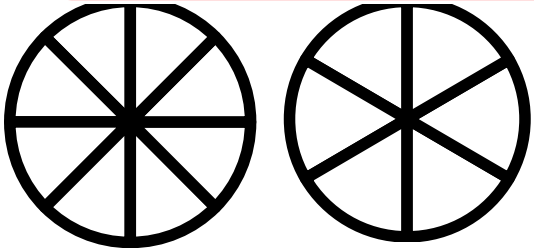

Step 2: Shade three-sixths of circle 2.

Step 3: Write the larger fraction below.

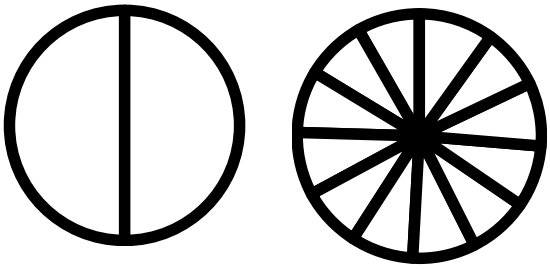

Circle 1 **Circle 2**

Step 1: Shade one-half of circle 1.

Step 2: Shade five-twelfths of circle 2.

Step 3: Write the larger fraction below.